DUNGEON REMODEL

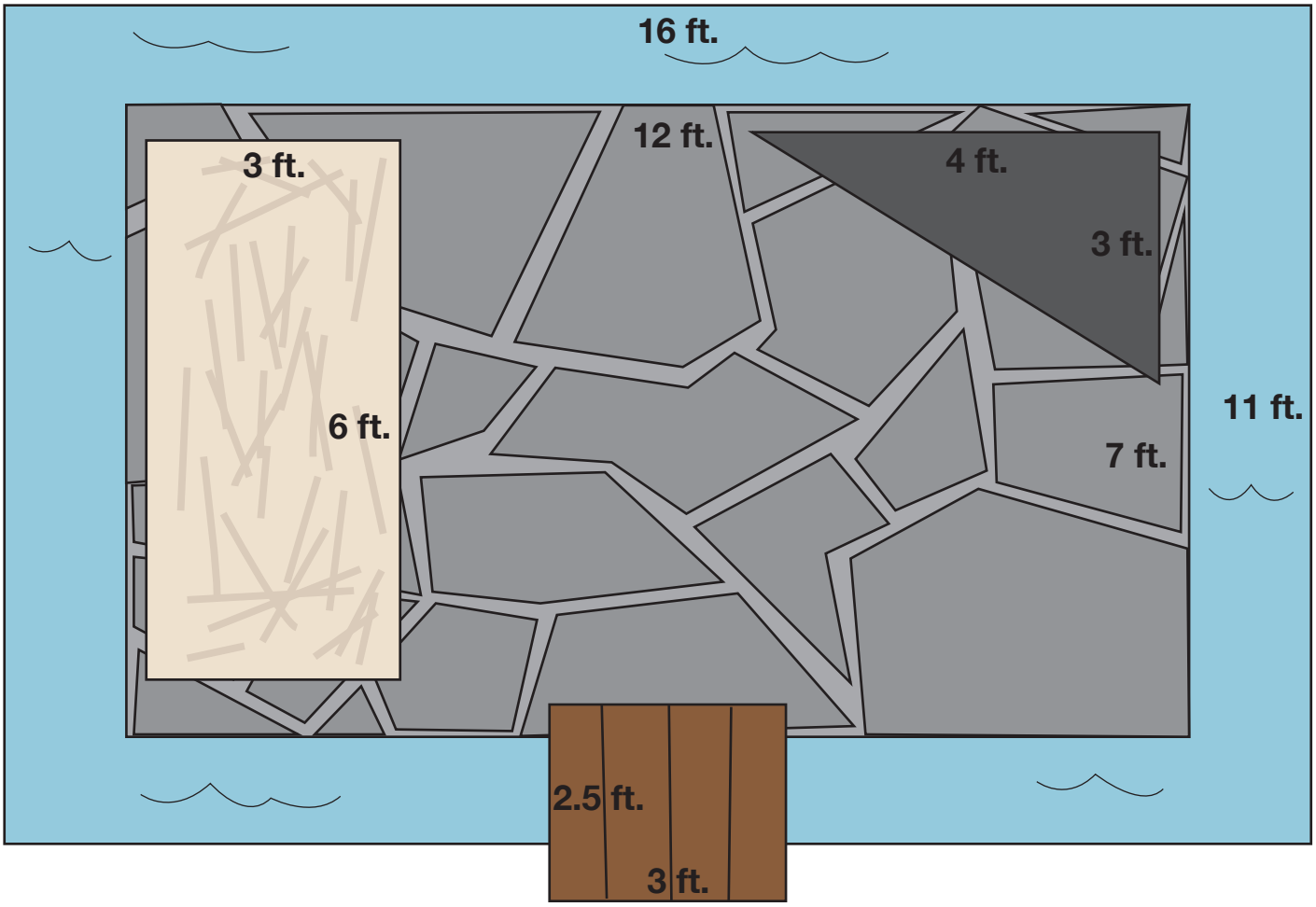

Count Calloway is remodeling his dungeon before his family comes to visit for Halloween. He wants it to be complete with a hay bed, a concrete bench, stone floor, wood bridge and a moat! Use the area formula to calculate how much the count will spend on his remodel and fill in the table below. (Remember, area = length x width.)

Material	Price/Sq.Ft.	Area	Price
hay	$3	18 sq. ft.	$54
concrete	$7	6 sq. ft.	$42
stone flooring	$12	84 sq. ft.	$1008
wood planks	$6	$7\frac{1}{2}$ sq. ft.	$45
moat	$9	92 sq. ft.	$828

Total = $1977

© ThuVienTiengAnh.Com