Answer Key

Calculating Elapsed Time

For each problem below, read both clocks and calculate how much time has elapsed.
Write your response on the lines provided.

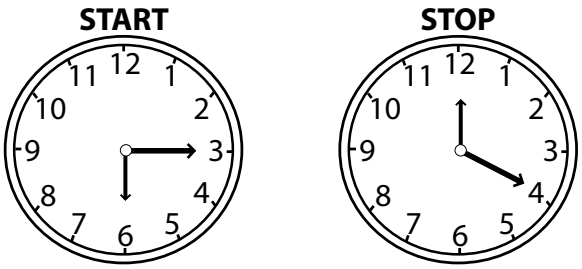

1. Elapsed Time: 6:05

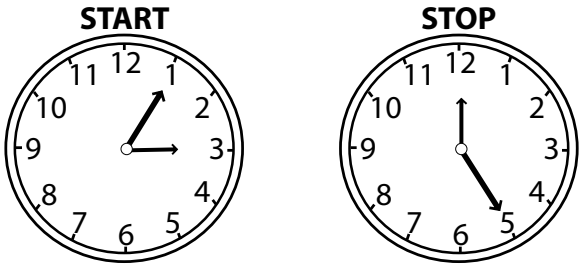

2. Elapsed Time: 9:20

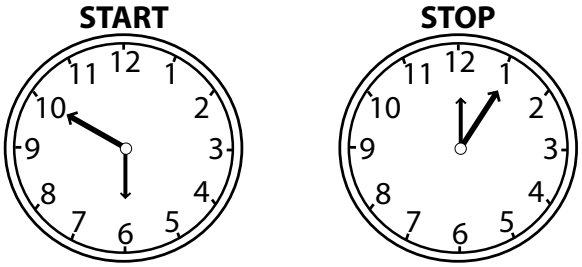

3. Elapsed Time: 6:15

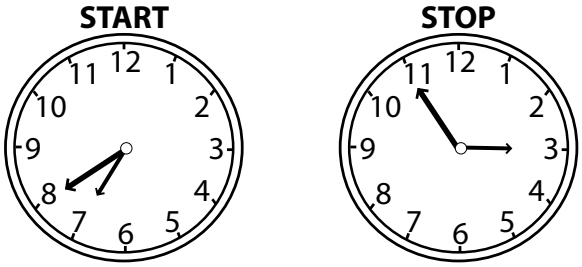

4. Elapsed Time: 8:15

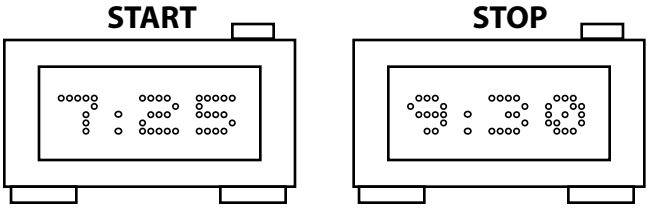

5. Elapsed Time: 2:05

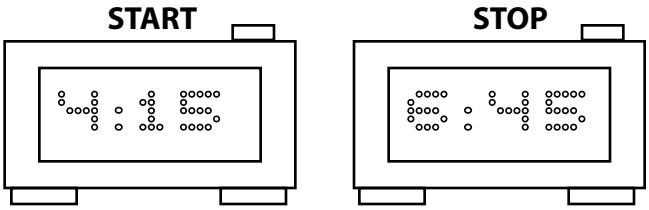

6. Elapsed Time: 2:30

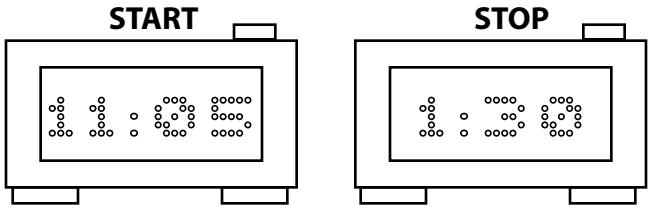

7. Elapsed Time: 2:25

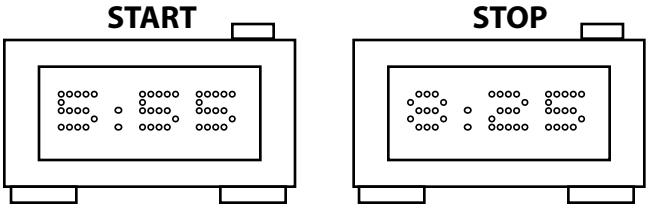

8. Elapsed Time: 2:30

© ThuVienTiengAnh.Com