Halves and Fourths

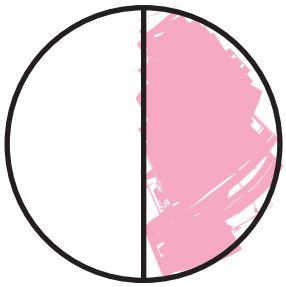

$\frac{1}{2}$ $\frac{\text{1 part is shaded}}{\text{2 parts in total}}$

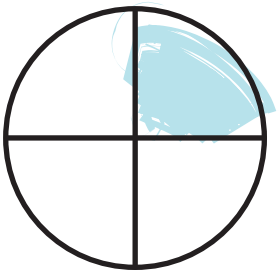

$\frac{1}{4}$ $\frac{\text{1 part is shaded}}{\text{4 parts in total}}$

Answer each question below with $\frac{1}{2}$ or $\frac{1}{4}$.

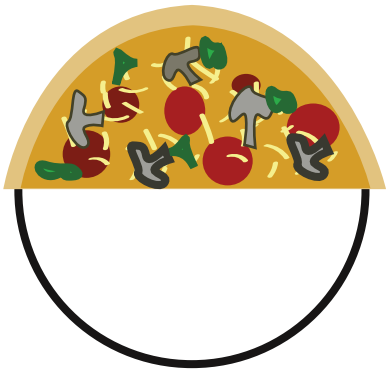

How much of the pizza is left?

$\frac{1}{2}$

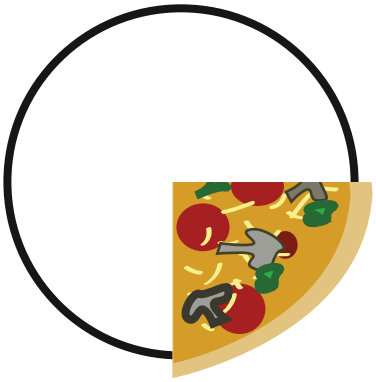

How much of the pizza is left?

$\frac{1}{4}$

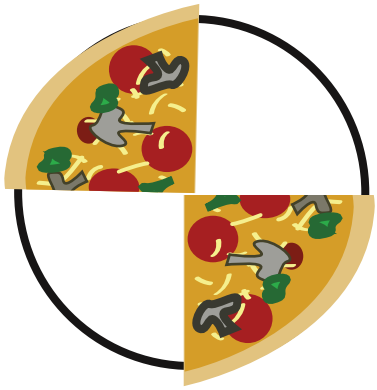

How much of the pizza is left?

$\frac{1}{2}$

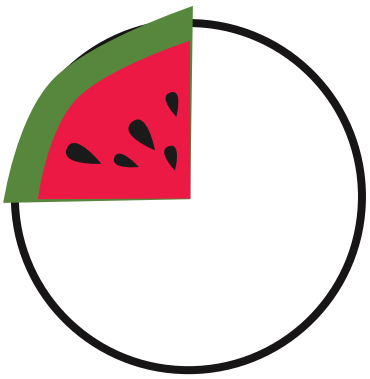

How much of the watermelon is left?

$\frac{1}{4}$

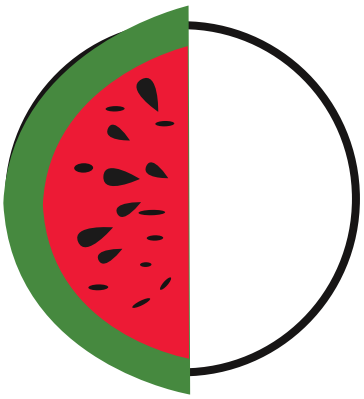

How much of the watermelon is left?

$\frac{1}{2}$

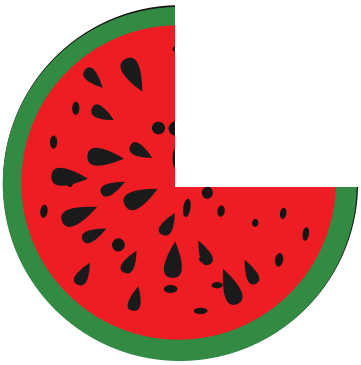

How much of the watermelon is eaten?

$\frac{1}{4}$

© ThuVienTiengAnh.Com