Basketball - What is Multiplication?

A basketball player can score either a 2 point shot or a 3 point shot. You will be figuring out how many points some of the players on the team score by filling in the chart.

Answers

Example:

Francisco shot 5 baskets. Each was worth 3 points. How many points did he score?

Commutative Property	Repeated Addition
5 x 3 = 15	5 + 5 + 5 = 15

3 x 5 = 15

Groups

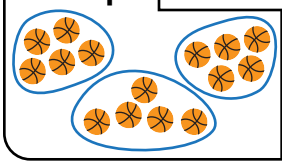

Array

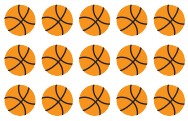

1. Heather shot 6 baskets. Each was worth 2 points. How many points did she score? Fill in the chart.

Commutative Property	Repeated Addition
2 x 6 = 12	2 + 2 + 2 + 2 + 2 + 2 = 12

6 x 2 = 12

Groups

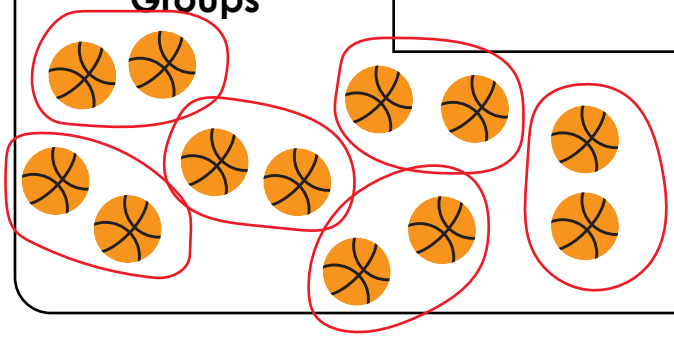

Array

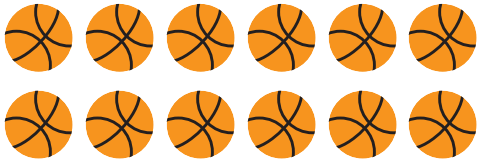

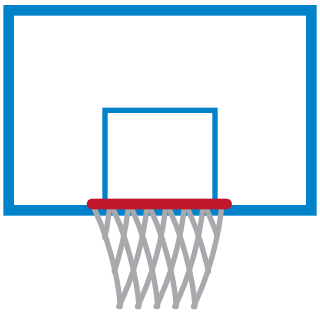

© ThuVienTiengAnh.Com

Basketball - What is Multiplication?

2. Gerald shot 7 baskets. Each was worth 3 points. How many points did he score? Fill in the chart.

Answers

Commutative Property	Repeated Addition
3 x 7 = 21	3 + 3 + 3 + 3 + 3 + 3 + 3 = 21

7 x 3 = 21

Groups	Array
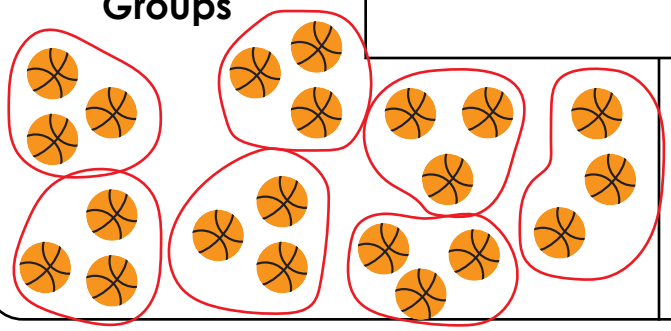	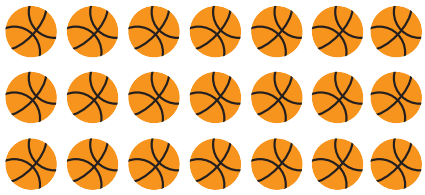

3. Cara shot 8 baskets. Each was worth 2 points. How many points did she score? Fill in the chart.

Commutative Property	Repeated Addition
2 x 8 = 16	2 + 2 + 2 + 2 + 2 + 2 + 2 + 2 = 16

8 x 2 = 16

Groups	Array
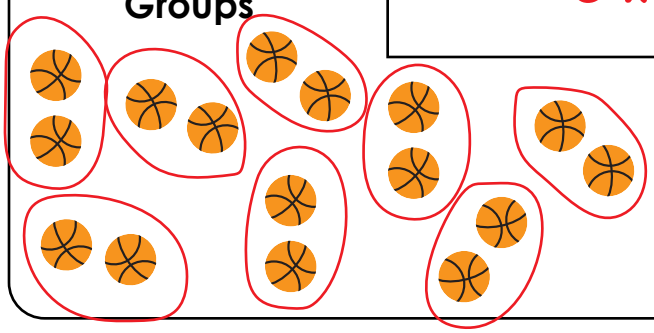	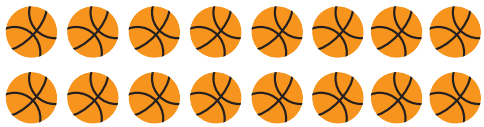

© ThuVienTiengAnh.Com