Area Robots

Calculate the area of the robot's square body. Be careful, they look like they are sizing each other up!

(answers)

Hint: a = w x h

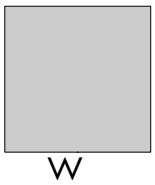

a = 5 x 5
a = 25

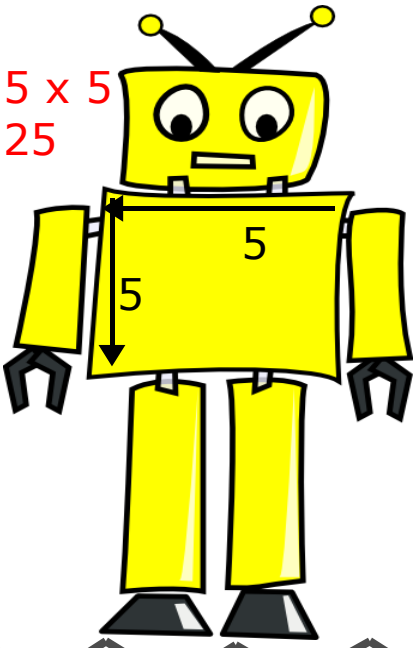

a = 6 x 6
a = 36

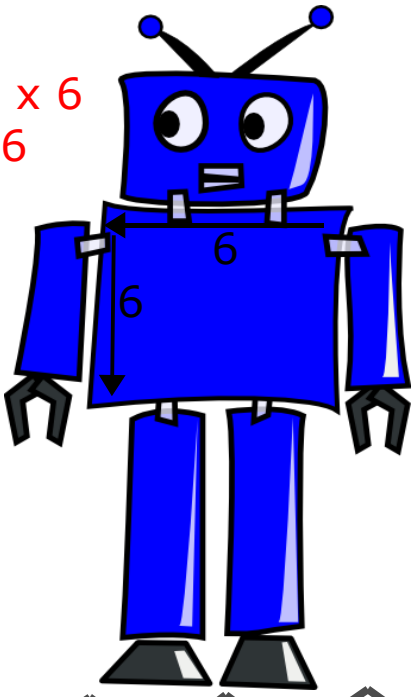

a = 9 x 9
a = 81

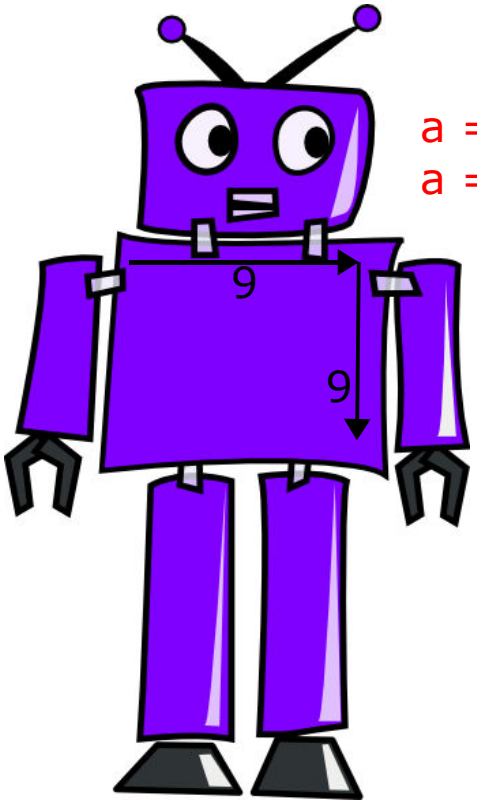

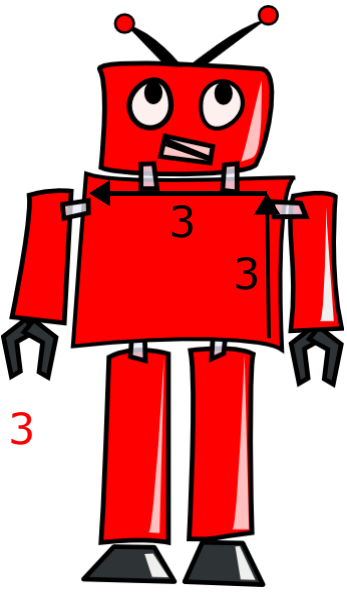

a = 3 x 3
a = 9

© ThuVienTiengAnh.Com