Area Reading

Answers

Reading materials come in all shapes and sizes. Calculate the area of each type of reading material.

Hint: a = w x h

a = 10 x 6 = 60

a = 6 x 3 = 18

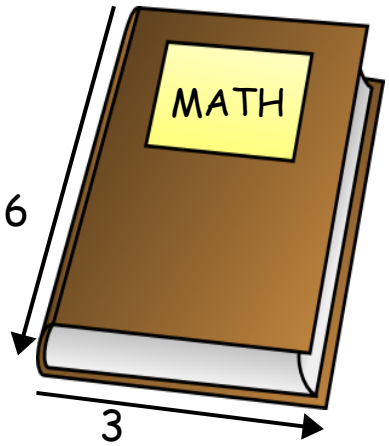

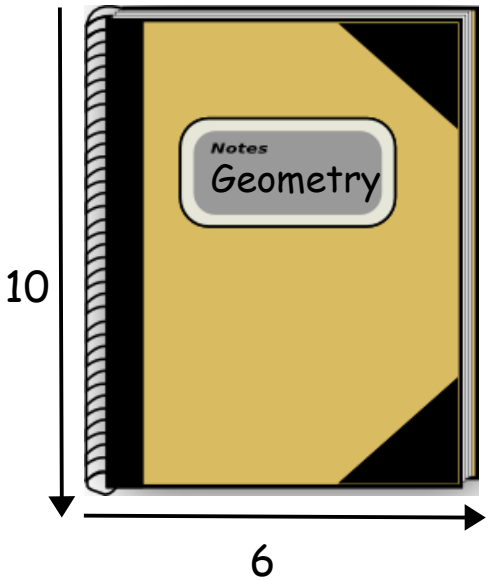

a = 11 x 8 = 88

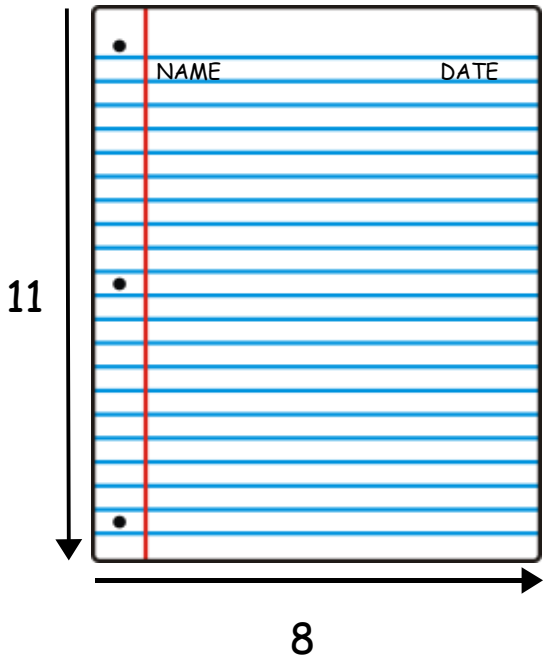

a = 9 x 4 = 36

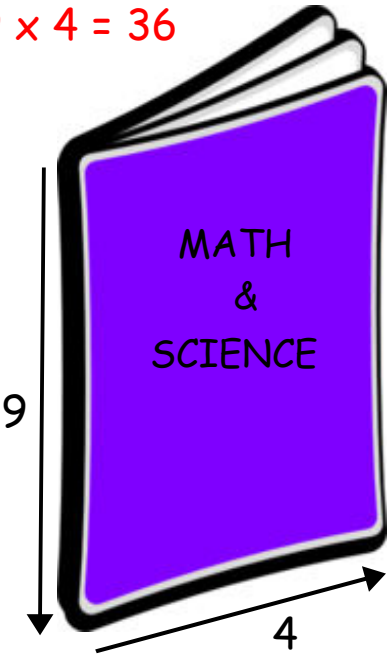

© ThuVienTiengAnh.Com