Answers

Falling Apples

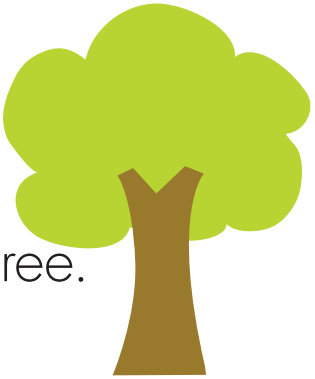

Count the apples that have fallen from the tree.
Count how many apples are eaten.
Subtract to tell how many are left.

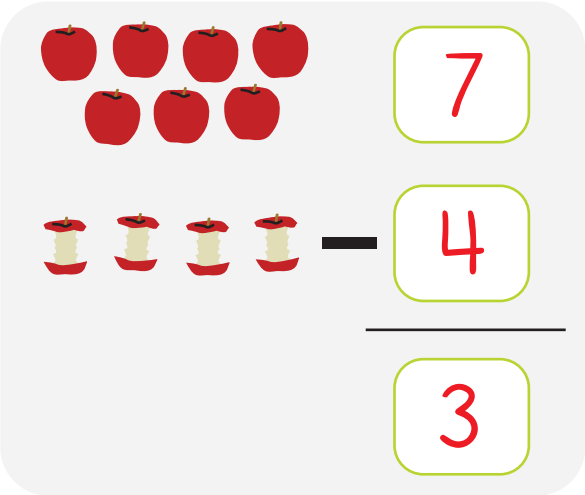

7 − 4 = 3

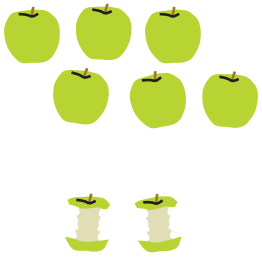

6 − 2 = 4

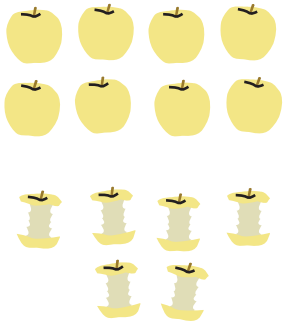

8 − 6 = 2

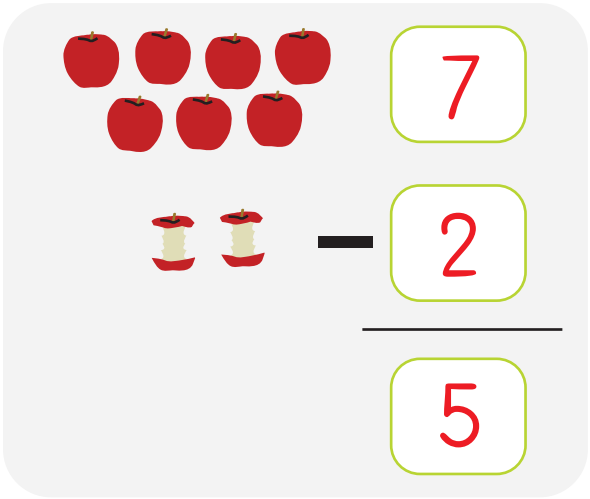

7 − 2 = 5

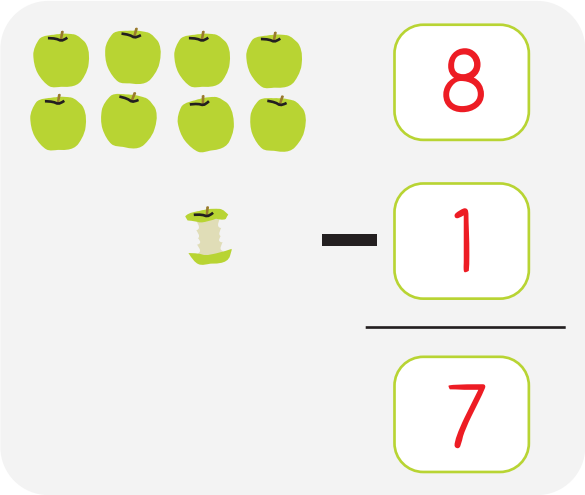

8 − 1 = 7

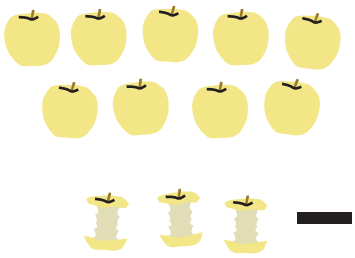

9 − 3 = 6

© ThuVienTiengAnh.Com