Name: _____ Date: _____

ANSWERS Angles in Two-Dimensional Shapes

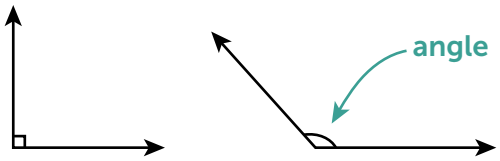

What is an **angle**? An angle is formed when two lines meet. They are measured in degrees.

Directions: *Circle the angles in the shapes below and record the total amount on the line.*

1.

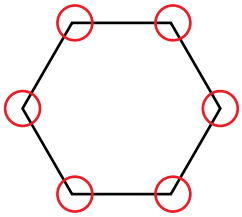

Angles: 6

2.

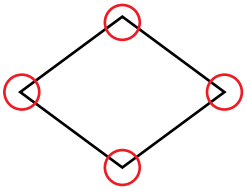

Angles: 4

3.

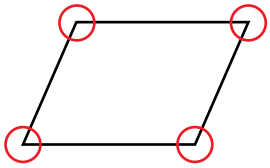

Angles: 4

4.

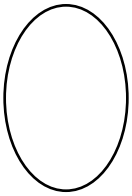

Angles: 0

5.

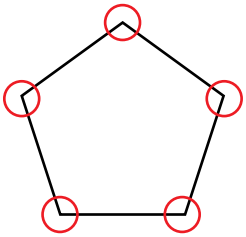

Angles: 5

6.

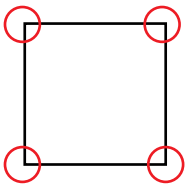

Angles: 4

7.

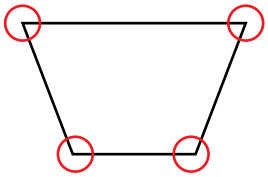

Angles: 4

8.

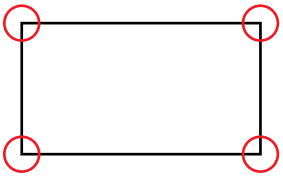

Angles: 4

9.

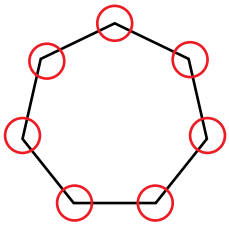

Angles: 7

10.

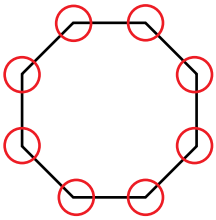

Angles: 8

11.

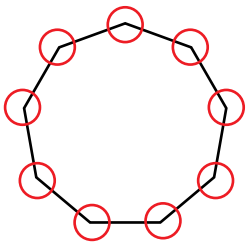

Angles: 9

12.

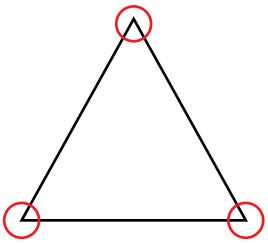

Angles: 3

© ThuVienTiengAnh.Com