medium

Answers

Veggie Math

How many of each picture do you see? Add them up and write the number in the box!

3

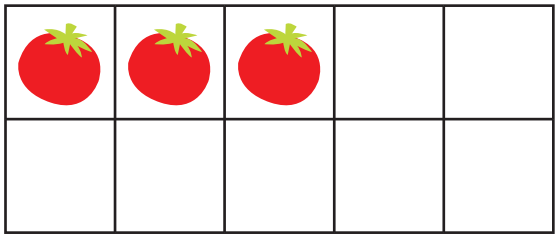

+

10

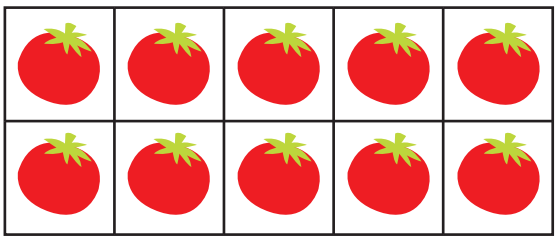

= 13

7

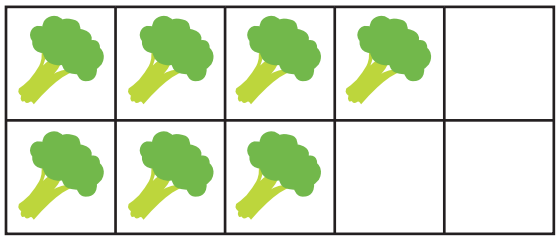

+

7

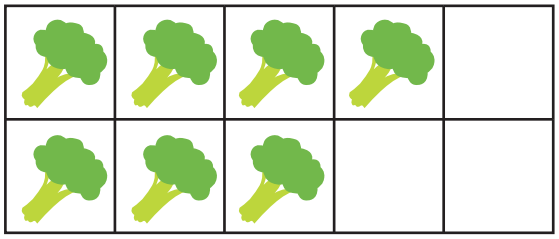

= 14

9

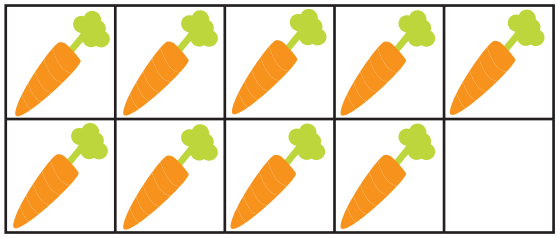

+

6

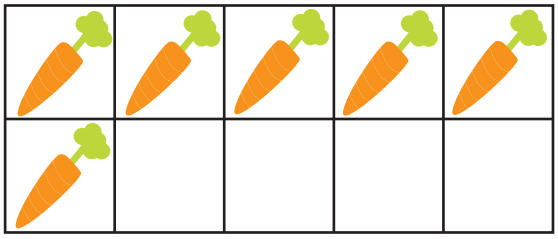

= 15

© ThuVienTiengAnh.Com