Name _____ Date Answer Key

SPORTS MATH

How many of each picture do you see?
Add them up and write the number in the box!

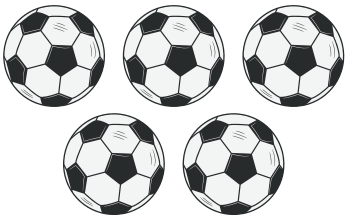

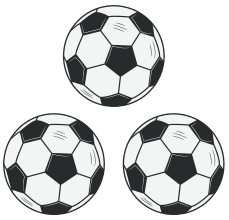

5 + 3 = 8

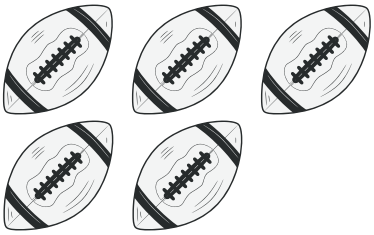

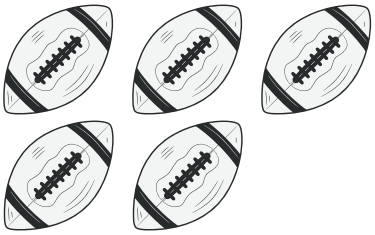

5 + 5 = 10

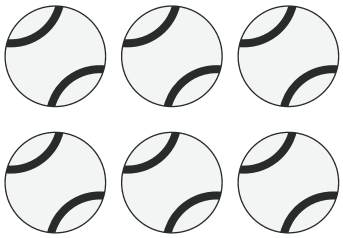

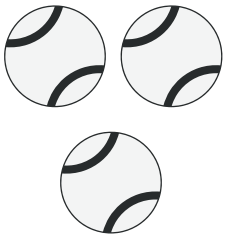

6 + 3 = 9

© ThuVienTiengAnh.Com