medium

Answers

Space Math

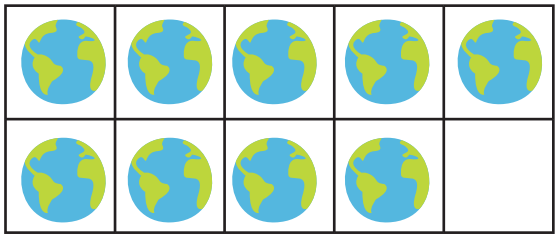

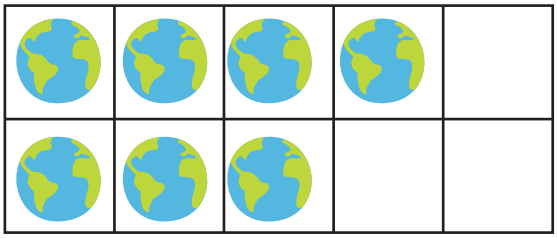

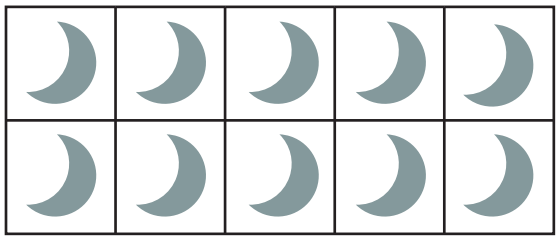

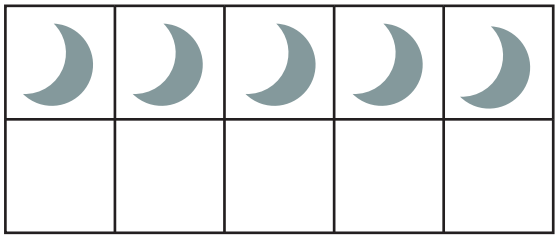

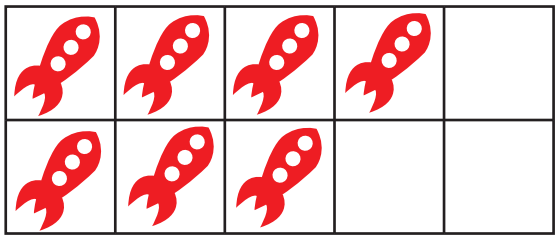

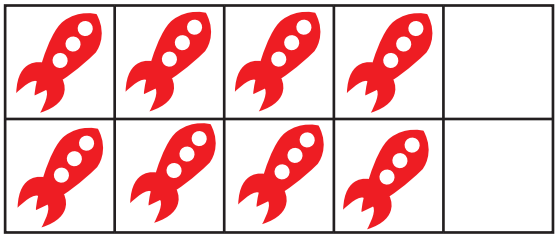

How many of each picture do you see? Add them up and write the number in the box!

9

+

7

= 16

10

+

5

= 15

7

+

8

= 15

© ThuVienTiengAnh.Com