Name _____ Date _____

Ocean Math

Answer Key

How many of each picture do you see? Add them up and write the number in the box!

3 + 2 = 5

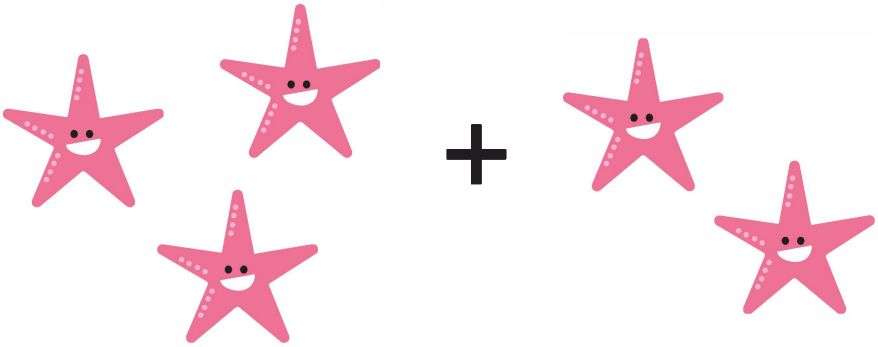

1 + 3 = 4

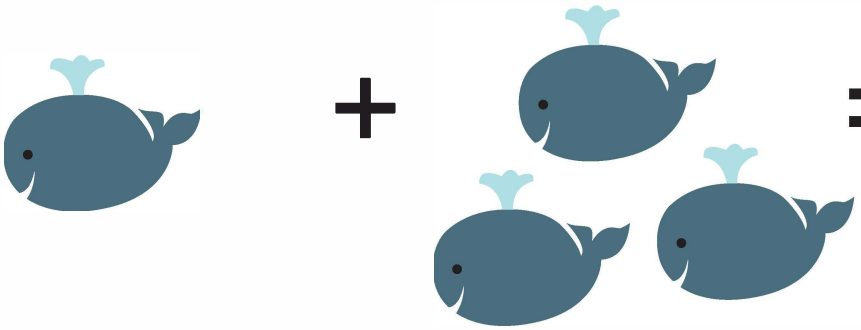

3 + 3 = 6

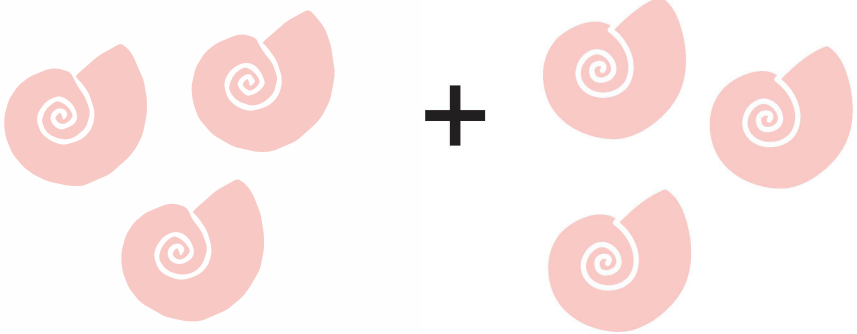

© ThuVienTiengAnh.Com