Math
Geometry

Answers

2-Dimensional Shapes

Draw or label each shape and write how many sides and corners it has in the table below.

Shape	Name	Number of Sides	Number of Corners
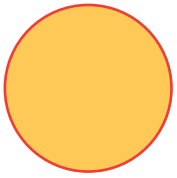	Circle	0	0
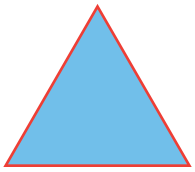	Triangle	3	3
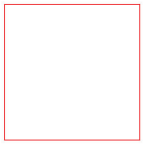	Square	4	4
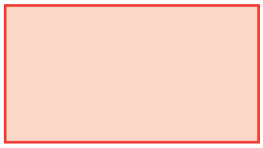	Rectangle	4	4
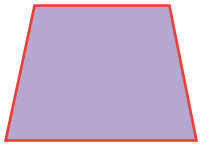	Trapezoid	4	4
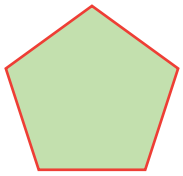	Pentagon	5	5
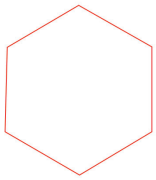	Hexagon	6	6

© ThuVienTiengAnh.Com