Subtraction:

Facts Practice

1st GRADE

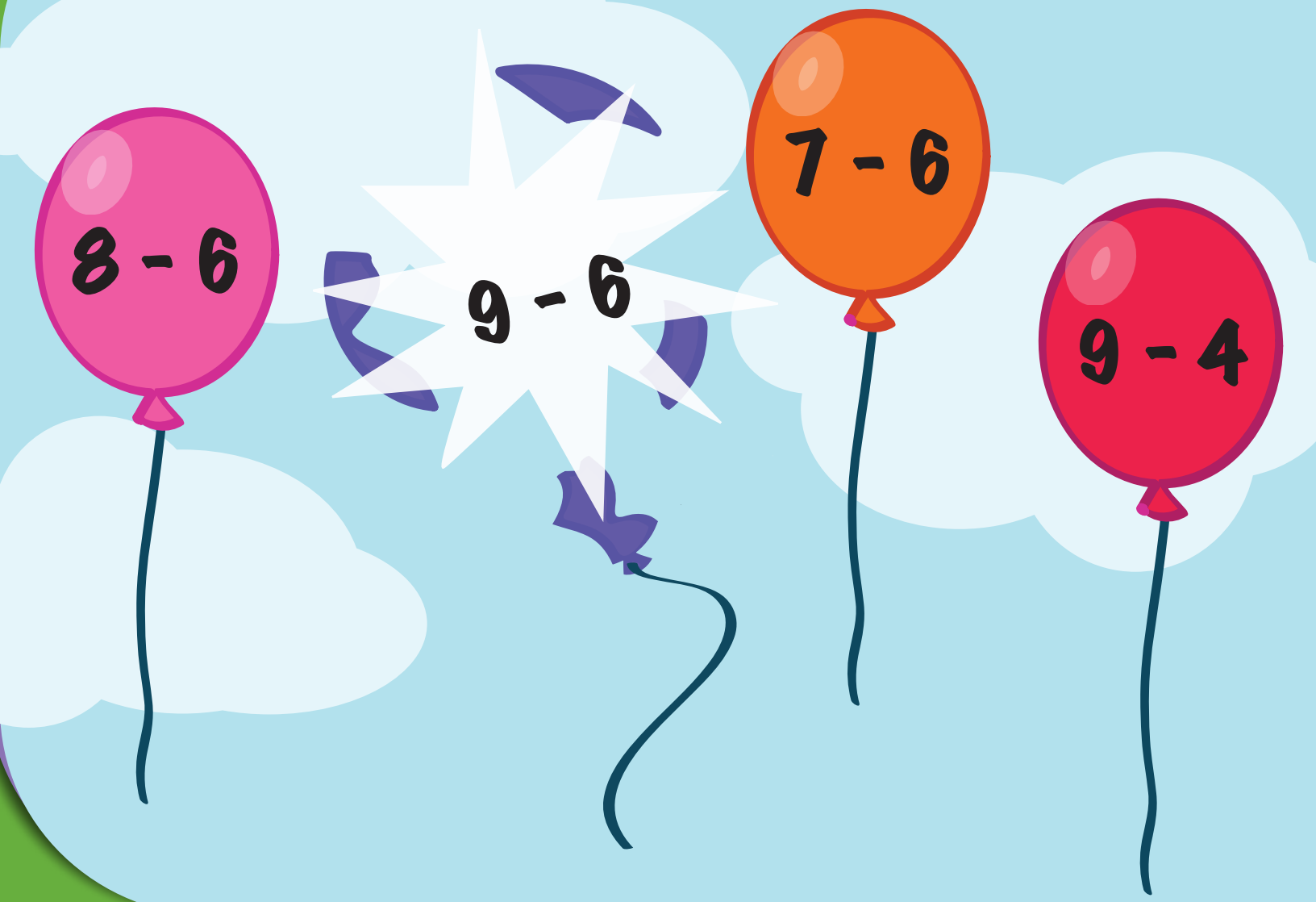

Draw an X to pop all the balloons that equal 3

© ThuVienTiengAnh.Com

Table of Contents

Subtraction: Facts Practice

Coloring Subtraction
Subtraction Surprise! #1
Find the Difference
Subtraction Surprise! #2
Fishing for Answers #1
Simple Subtraction: Two-Digit Subtraction #1
Fishing for Answers #2
Baseball Subtraction
Odd or Even? Practice Subtraction
Basketball Subtraction
Balloon Buster
Simple Subtraction: Two-Digit Subtraction #2
Problem Solving
Math-Go-Round: Subtraction

Certificate of Completion

© ThuVienTiengAnh.Com

Coloring Subtraction

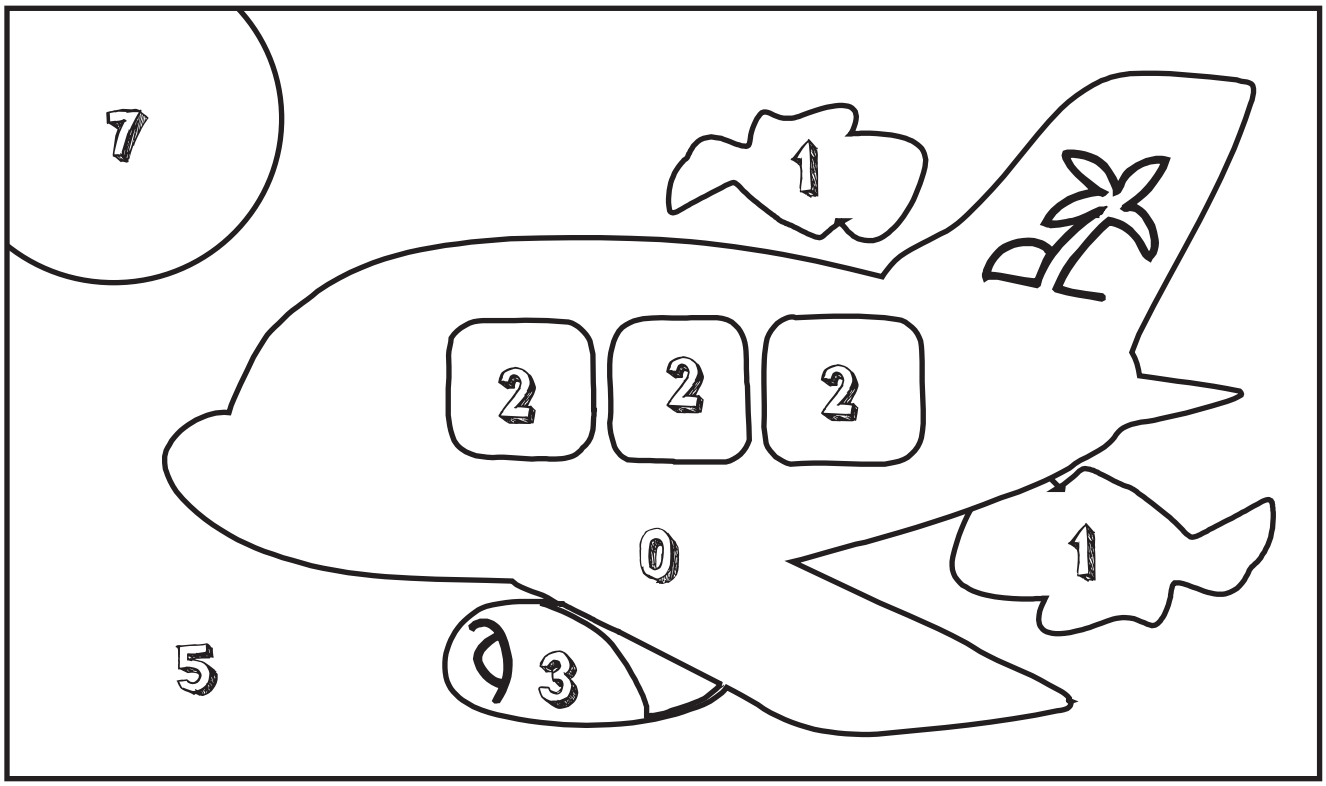

Find the answer to each problem, then use the numbers to color the picture.

8 - 1 = _____ orange

7 - 6 = _____ gray

9 - 4 = _____ blue

6 - 6 = _____ red

3 - 1 = _____ yellow

8 - 5 = _____ black

© ThuVienTiengAnh.Com

Subtraction Surprise! #24

Subtract the numbers in each box. Write the answer in the blank space. Then, show the answer in tally marks. See example 1.

First Grade

Example 1. 4 – 2 = 2 ||	2. 7 – 3 =__
3. 5 – 3 =__	4. 3 – 3 =__
5. 8 – 6 =__	6. 6 – 3 =__
7. 5 – 4 =__	8. 9 – 4 =__

© ThuVienTiengAnh.Com

Find the Difference

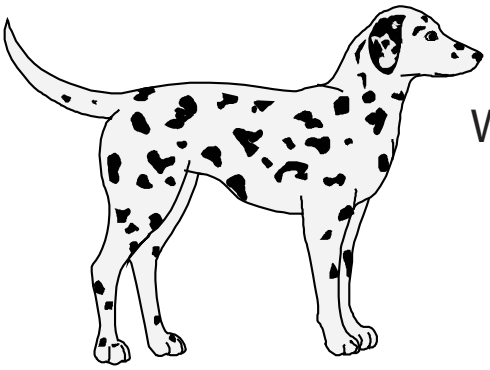

Subtract to find the answer to each problem. Then use the letters next to each equation to find out the answer to the question.

10 - 2 = ___ H	4 - 3 = ___ B	9 - 7 = ___ R	8 - 5 = ___ F	9 - 4 = ___ M
3 - 2 = ___ V	6 - 1 = ___ K	5 - 3 = ___ P	10 - 6 = ___ T	9 - 2 = ___ E
6 - 4 = ___ L	8 - 3 = ___ J	3 - 3 = ___ A	5 - 2 = ___ G	6 - 0 = ___ C

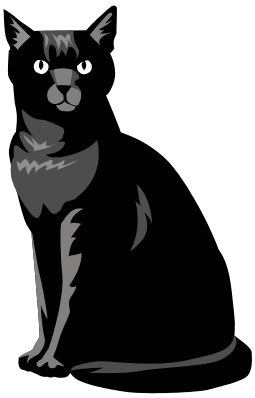

What animal always lands on its feet?

___ ___ ___ ___ ___ ___

4 8 7 6 0 4

© ThuVienTiengAnh.Com

Subtraction Surprise! #7

Subtract the numbers in each box. Write the answer in the blank space. Then, show the answer in tally marks. See example 1.

First Grade

Example 1. 6 - 1 = 5 𝍸	2. 4 - 1 =__
3. 5 - 4 =__	4. 9 - 8 =__
5. 4 - 2 =__	6. 7 - 4 =__
7. 8 - 4 =__	8. 6 - 5 =__

© ThuVienTiengAnh.Com

Fishing for Answers #17

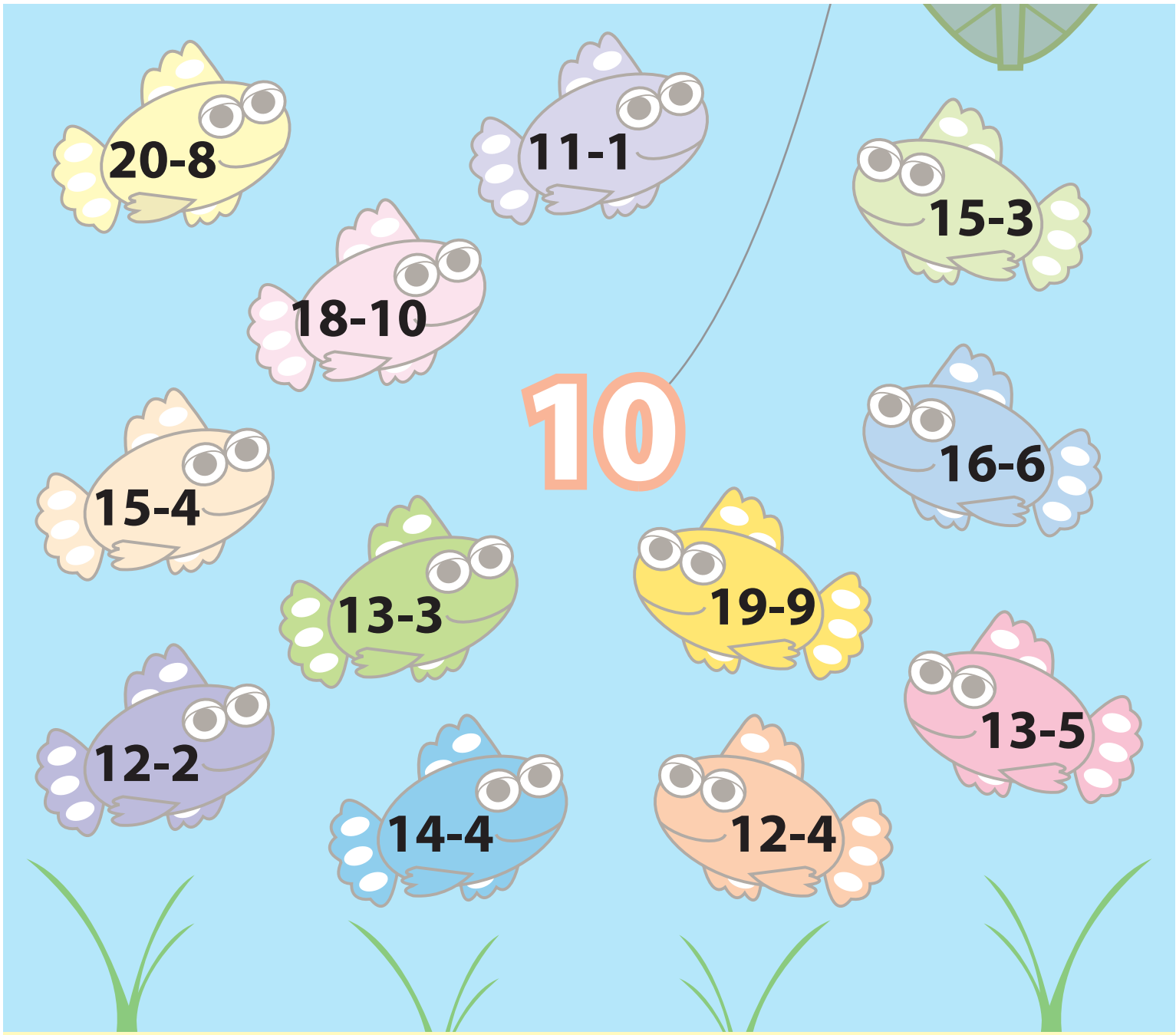

Circle the fish below that show ways of making 10.

© ThuVienTiengAnh.Com

SIMPLE SUBTRACTION

Two-Digit Subtraction

Subtract the numbers inside the eggplant and circle the ones that match up to the number on the top.

10

12-2
14-3
16-6
16-5

15

13-2
16-1
17-5
17-2

12

13-1
18-6
13-5
16-2

14

15-2
17-7
12-5
19-5

11

14-3
12-4
19-7
11-3

13

12-2
16-3
14-7
15-5

© ThuVienTiengAnh.Com

Fishing for Answers #21

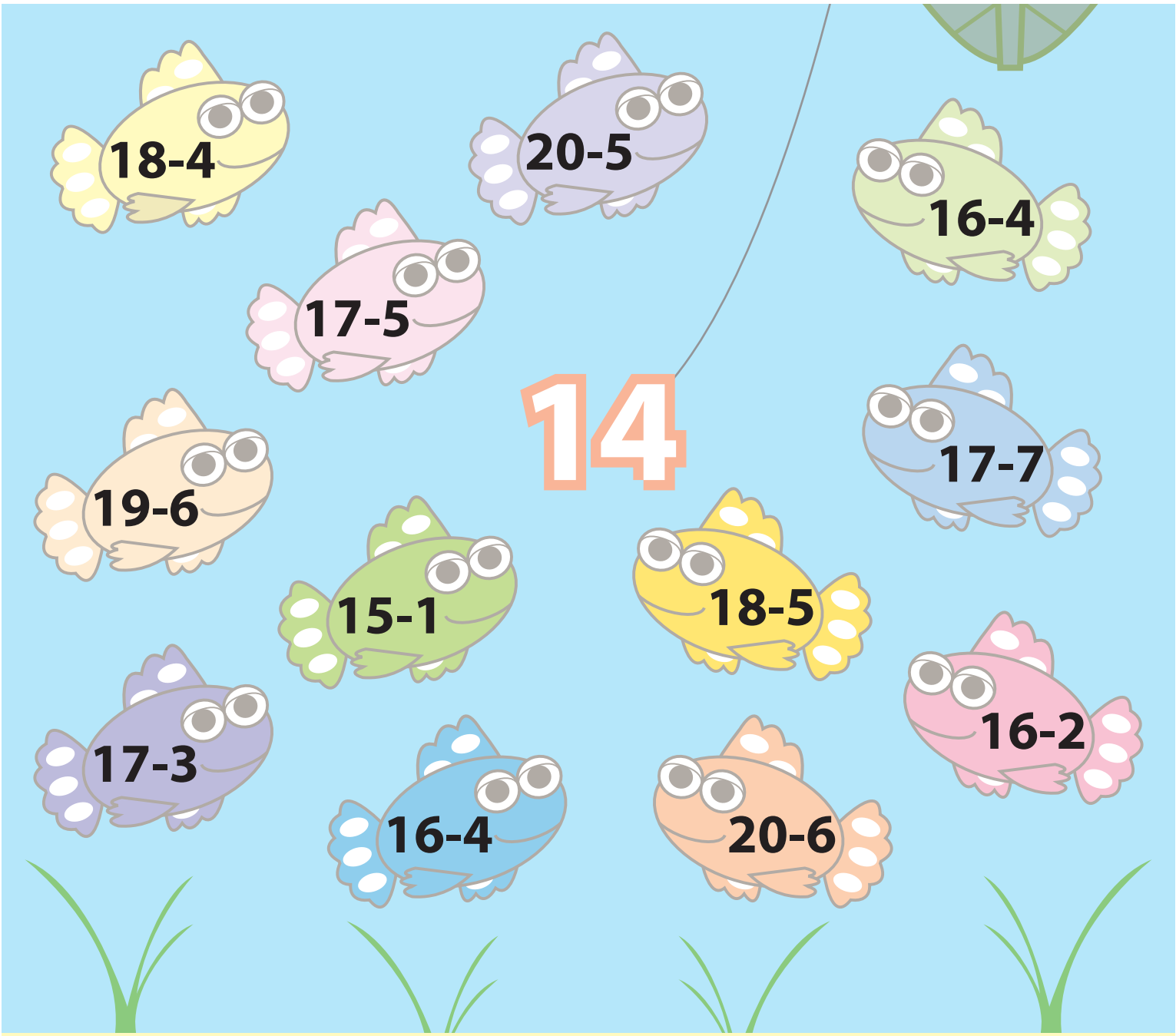

Circle the fish below that show ways of making 14.

© ThuVienTiengAnh.Com

BASEBALL SUBTRACTION #4

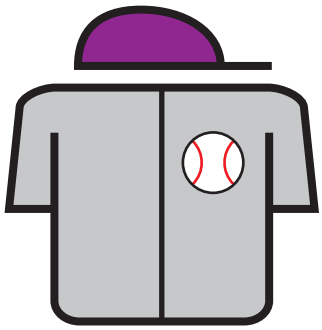

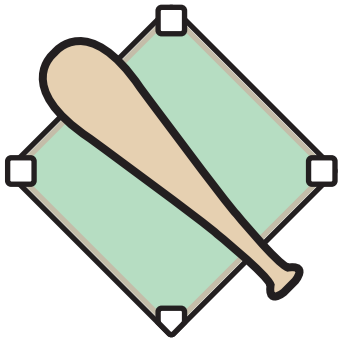

Batter up! Step up to the plate and swing for the fences. Solve the following subtraction problems and you'll be an All-Star!

12 - 7 = ___	11 - 2 = ___	20 - 13 = ___	7 - 4 = ___
14 - 4 = ___	24 - 9 = ___	16 - 5 = ___	8 - 6 = ___
18 - 3 = ___	5 - 2 = ___	15 - 8 = ___	9 - 3 = ___

© ThuVienTiengAnh.Com

Odd or Even?: Practice Subtraction

Tell whether the numbers are odd or even. Then find the answer. Is the difference odd or even?

6 - 1 = Even - Odd = 5. 5 is an odd number.

7 - 4 = _____ = _____. _____ is an _____ number.

8 - 2 = _____ = _____. _____ is an _____ number.

9 - 7 = _____ = _____. _____ is an _____ number.

4 - 3 = _____ = _____. _____ is an _____ number.

5 - 1 = _____ = _____. _____ is an _____ number.

3 - 2 = _____ = _____. _____ is an _____ number.

10 - 4 = _____ = _____. _____ is an _____ number.

18 - 8 = _____ = _____. _____ is an _____ number.

12 - 3 = _____ = _____. _____ is an _____ number.

20 - 13 = _____ = _____. _____ is an _____ number.

25 - 7 = _____ = _____. _____ is an _____ number.

Do you notice a pattern? What happens when you subtract an even number from an odd number? Is the answer always odd?

© ThuVienTiengAnh.Com

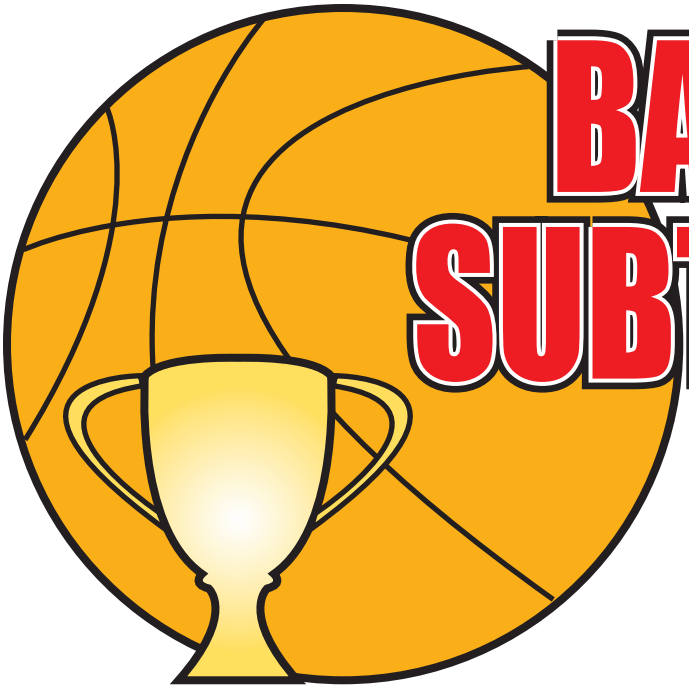

BASKETBALL SUBTRACTION #1

Ready to take the court and run a fast break to learning? Solve the following subtraction problems and you'll be an All-Star!

20 - 10 = ___

15 - 2 = ___

8 - 3 = ___

18 - 7 = ___

9 - 4 = ___

13 - 5 = ___

21 - 14 = ___

16 - 4 = ___

12 - 8 = ___

5 - 3 = ___

11 - 6 = ___

7 - 3 = ___

© ThuVienTiengAnh.Com

BALLOON BUSTER #15

Draw an **X** to pop all the balloons that equal **15**.

21 – 6	8 + 5	25 – 7	10 + 4	19 – 4
2 + 12	15 – 0	3 + 8	20 – 5	7 + 8
18 – 3	6 + 6	22 – 6	4 + 11	24 – 9
7 + 7	23 – 8	5 + 10	20 – 4	2 + 14
18 – 8	14 + 1	17 – 4	9 + 6	25 – 6

© ThuVienTiengAnh.Com

SIMPLE SUBTRACTION

Two-Digit Subtraction

Subtract the numbers inside the pumpkin and circle the ones that match up to the number on the top.

14

19-5 15-3

17-2 12-1

13

17-7 15-2

14-1 13-1

17

19-3 18-1

15-4 19-2

10

11-1 13-4

15-5 12-3

16

19-3 14-2

16-6 17-1

18

19-2 18-1

17-3 20-2

© ThuVienTiengAnh.Com

Problem Solving

Read each story problem and solve.

There are 3 fish in a group.
2 more fish joined them.
How many are all together now?

_____ fish

2 jellyfish are pink.
1 is purple.
How many jellyfish in all?

_____ jellyfish

There are 4 starfish.
2 hid behind the seaweed.
How many are left?

_____ starfish

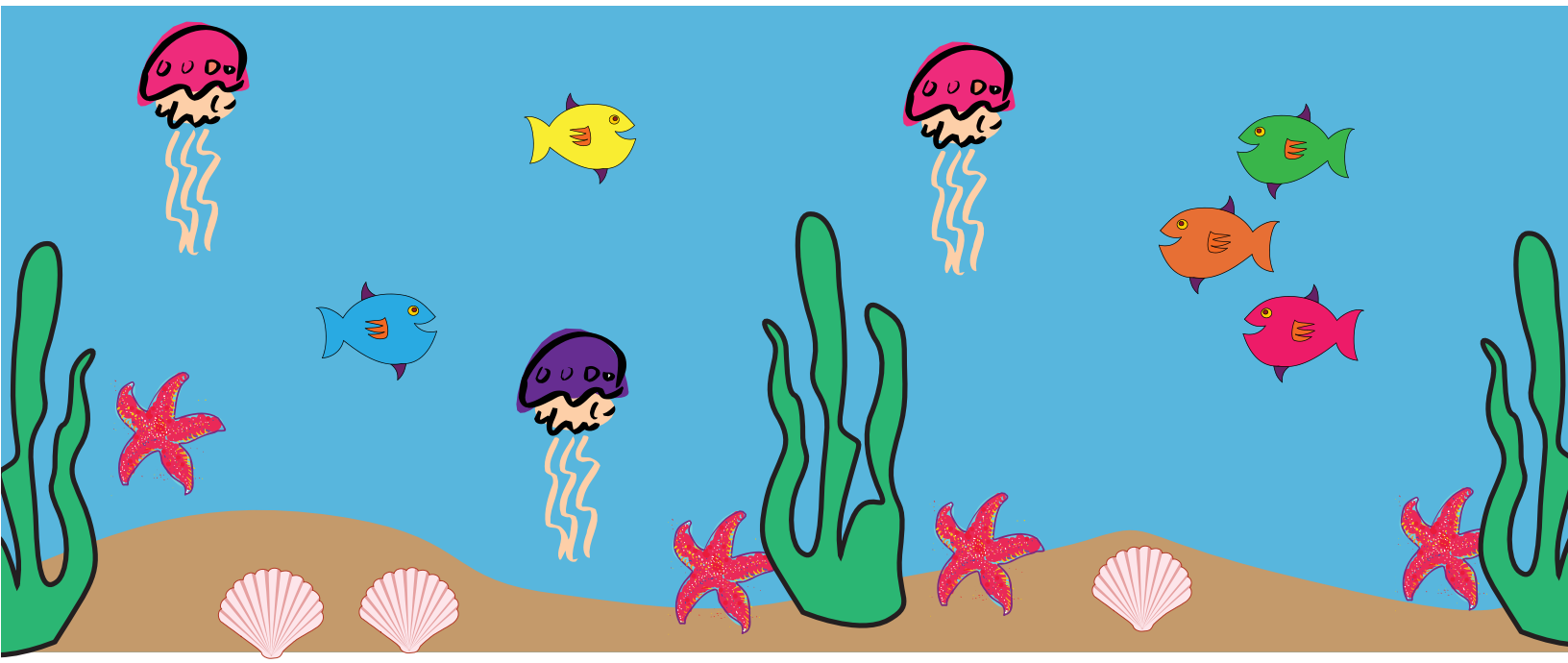

There were 8 shells.
A diver took 5 of them.
How many shells are left?

_____ shells

© ThuVienTiengAnh.Com

Math-Go-Round

Subtraction | Difficulty: ★★★☆

Find a friend and practice your subtraction skills. Find two coins or game pieces and place them on the square labeled **START**. Choose one of the problems to solve and move your game piece clockwise around the board to that problem's answer.

Keep track of the number of corners you go around on each move. For each one, give yourself a point. The player with the most points at the end is the winner.

Keep score with the table below.

	Player 1	Player 2
Round 1		
Round 2		
Round 3		
Round 4		
Round 5		
Round 6		
Round 7		
Round 8		
Total	____	____

START +1 Point

146 488 389 174

+1 Point

357 — 145 - 76 — 425 - 68 — 272 - 98 — 349 - 83 — 357

446 — 514 - 68 — 260 - 72 — 341 - 69 — 506 - 18 — 188

272 — 352 - 95 — 431 - 76 — 132 - 68 — 233 - 87 — 64

257 — 486 - 97 — 242 - 93 — 312 - 44 — 180 - 91 — 149

+1 Point

268 355 89 69

+1 Point

© ThuVienTiengAnh.Com

Great job!

_____

is an ThuVienTiengAnh.Com math superstar