Get Clock-Wise

1st GRADE

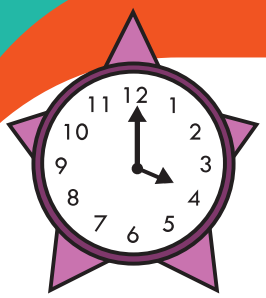

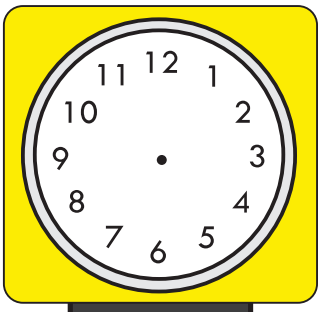

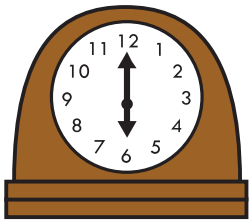

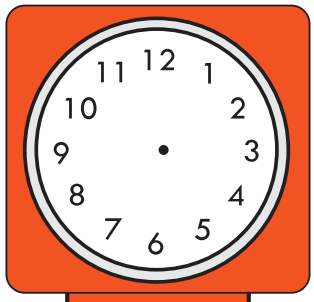

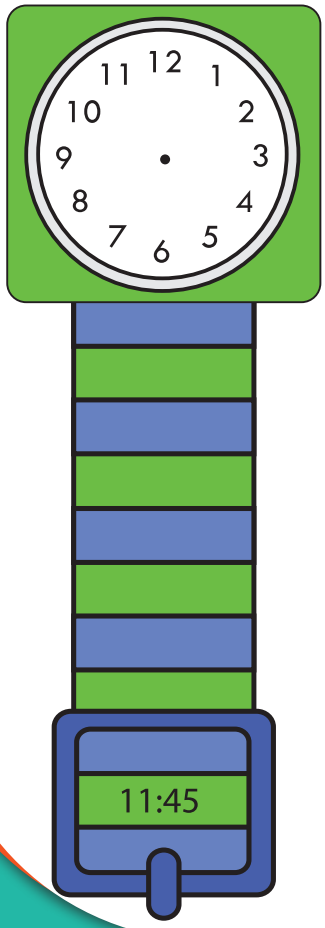

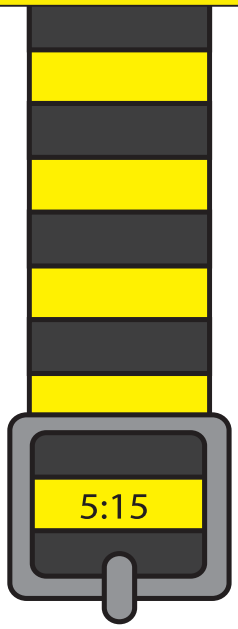

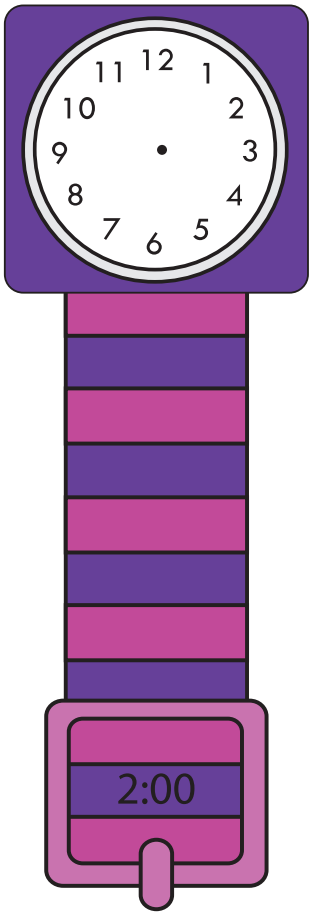

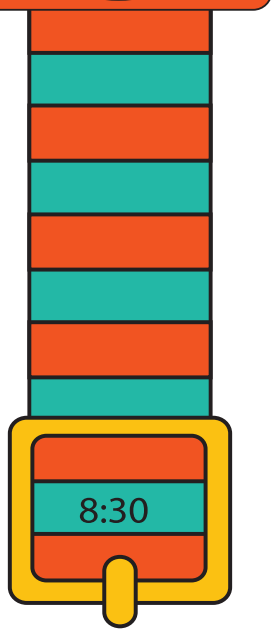

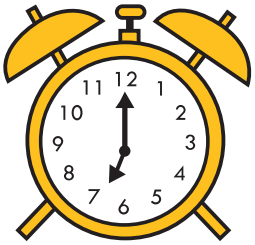

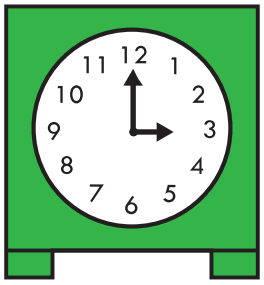

3 o'clock

© ThuVienTiengAnh.Com

Table of Contents

Get Clock-Wise

Telling Time
Circle the Correct Time
Draw the Hour Hand
Be on Time
Match the Time
Ticking Clock
Silly Clocks
Time Mix-Up
Showtime
On the Half Hour
Draw the Half Hour
Half-Hour Match Up
Telling Time to the Quarter Hour
Reading Clocks: Cut-n-Paste
15 Minute Match Up
What Time Is It?
Reading Clocks
Learning to Tell Time
Time Word Problems
Draw the Time

Certificate of Completion

© ThuVienTiengAnh.Com

Telling Time

The 12 hour clock (or am/pm) splits the 24-hour day into two halves, known as "am" and "pm". The *am* stands for *ante meridiem*, or "before mid-day". The *pm* stands for *post meridiem*, or "after mid-day". The am hours are from midnight to 11:59 am. The pm hours are from noon to 11:59 pm.

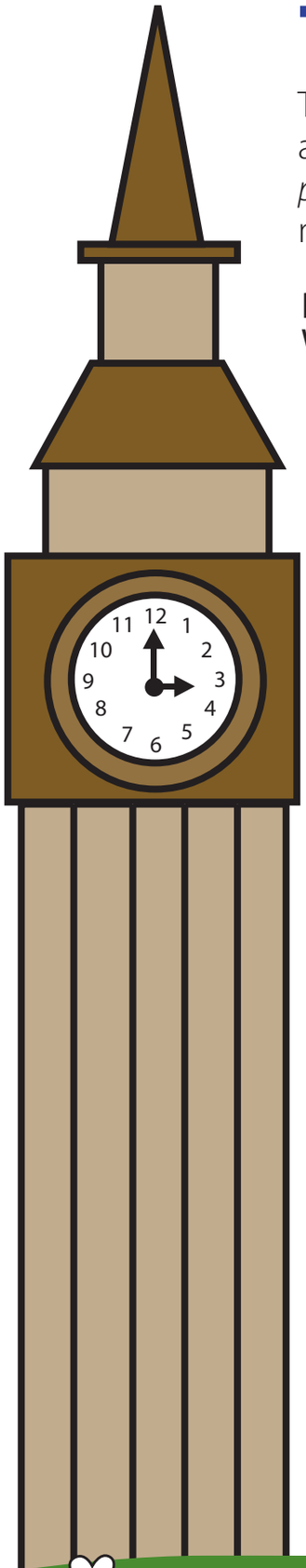

Read the sentences below. When would the event take place? Write in "am" or "pm" in the blank space.

1. John ate eggs and toast for breakfast. _ _ _ _ _ _
2. Dad read us a bedtime story tonight. _ _ _ _ _ _
3. Grandpa picked me up from school this afternoon. _ _ _ _ _ _
4. Mary roasted marshmallows over the bonfire while we were camping. _ _ _ _ _ _
5. Mark is coming by to play after school. _ _ _ _ _ _
6. There were no clouds in the sky this morning. _ _ _ _ _ _
7. I am always tired after having lunch. _ _ _ _ _ _

© ThuVienTiengAnh.Com

Circle the Correct Time

The clocks are all showing different times. Which time listed below is correct?
Circle the correct answer.

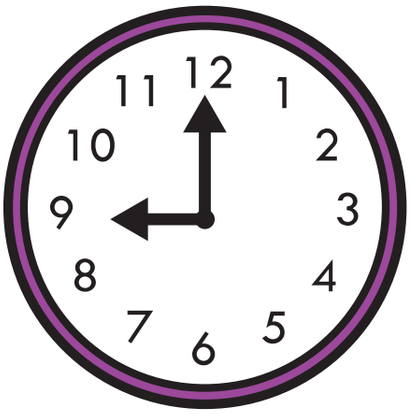

11:00 9:00

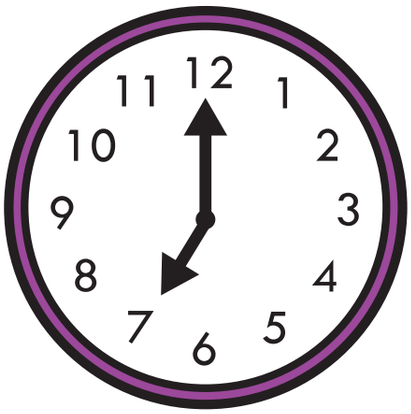

2:00 7:00

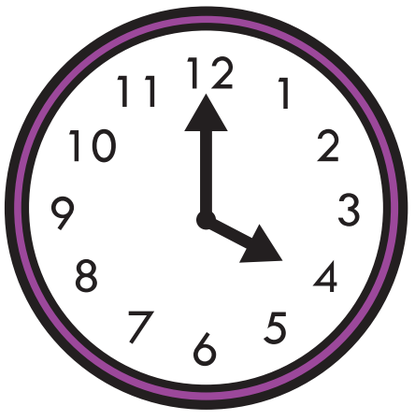

8:00 4:00

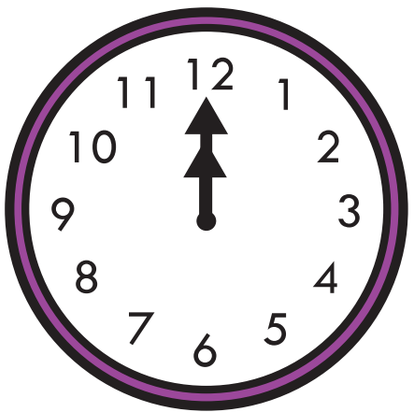

12:00 1:00

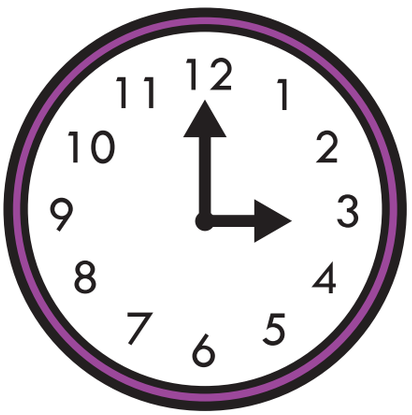

4:00 3:00

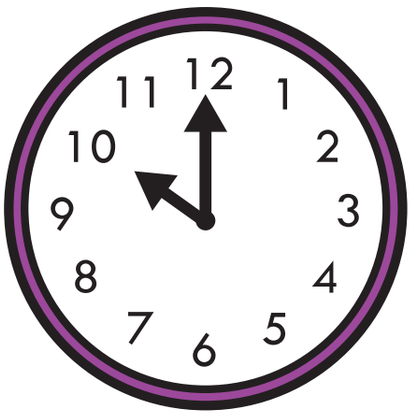

10:00 8:00

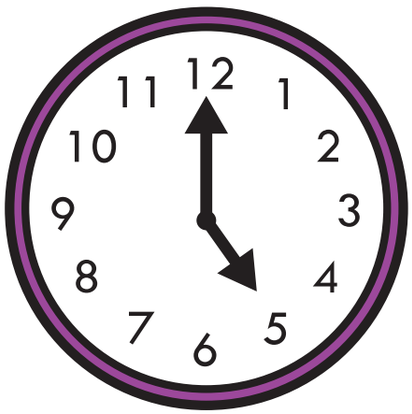

4:00 5:00

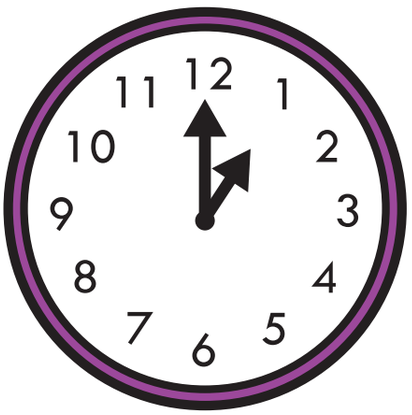

1:00 11:00

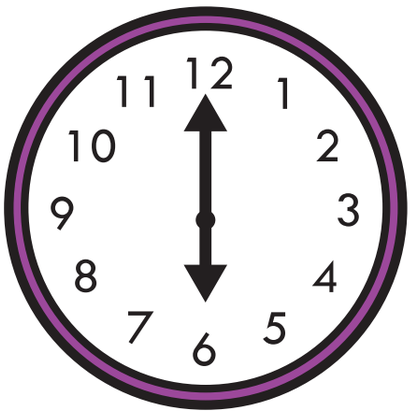

6:00 12:00

© ThuVienTiengAnh.Com

Draw the Hour Hand

The clocks are missing their hour hands! View the times below.
Draw the hands on the clock to show the correct time.

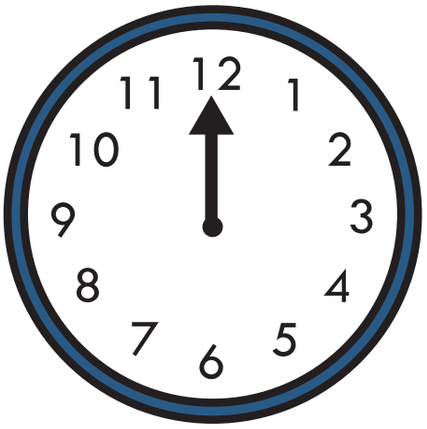

9:00

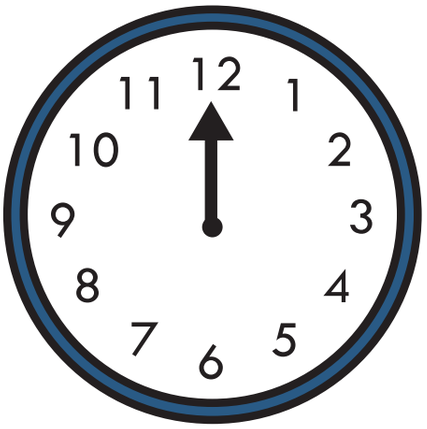

5:00

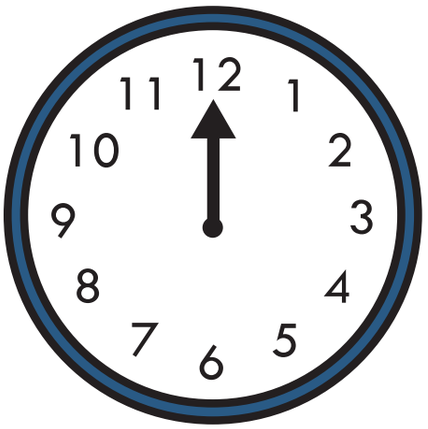

2:00

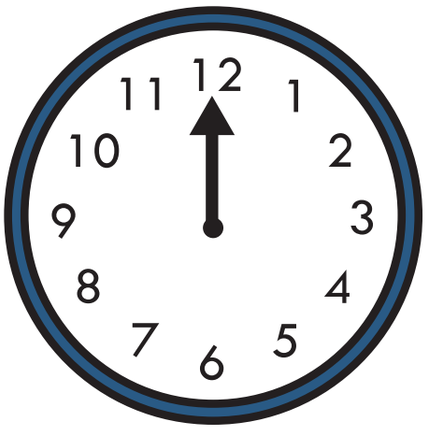

4:00

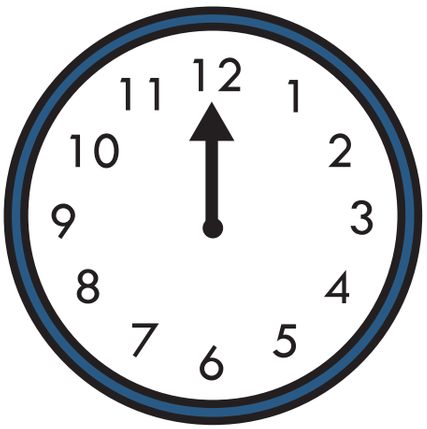

11:00

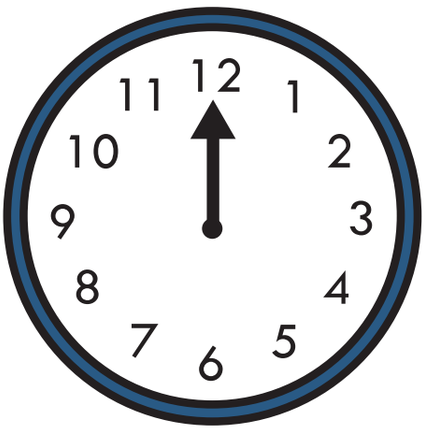

8:00

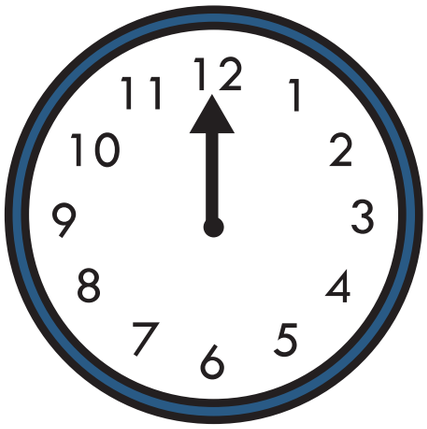

7:00

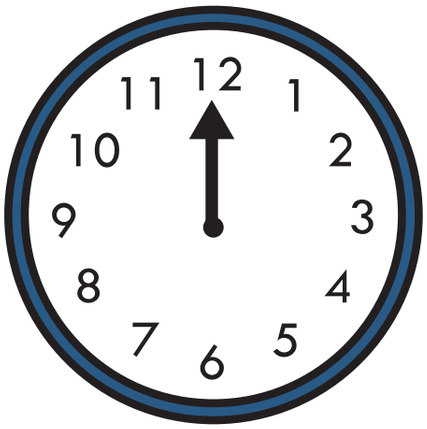

1:00

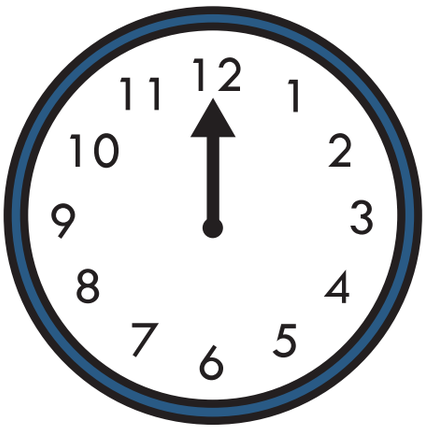

10:00

© ThuVienTiengAnh.Com

Be on Time

Help the bees deliver honey on time! Write the digital time for each analog clock below. **The hour hand is in red** and **the minute hand is in black**.

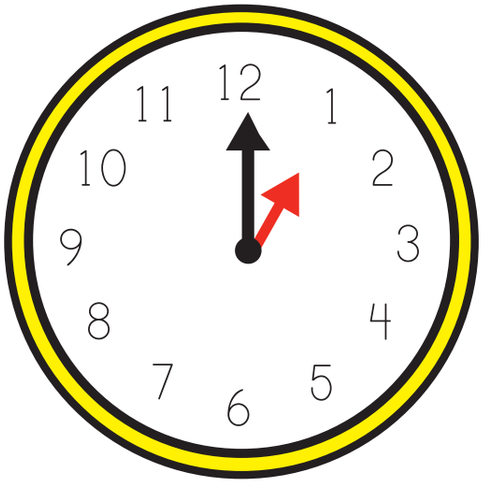

1 : 0 0

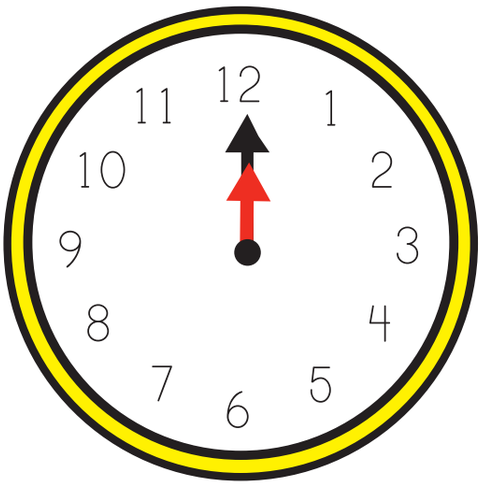

___ : ___ ___

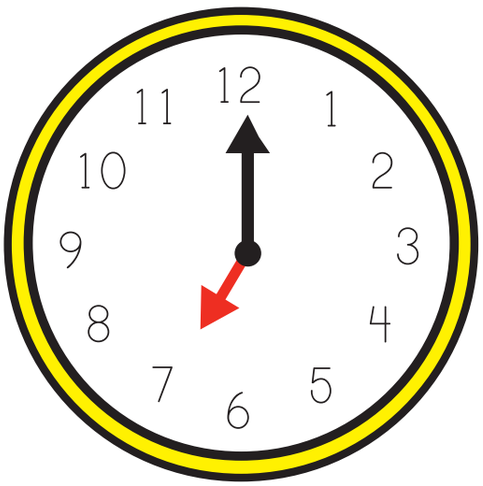

___ : ___ ___

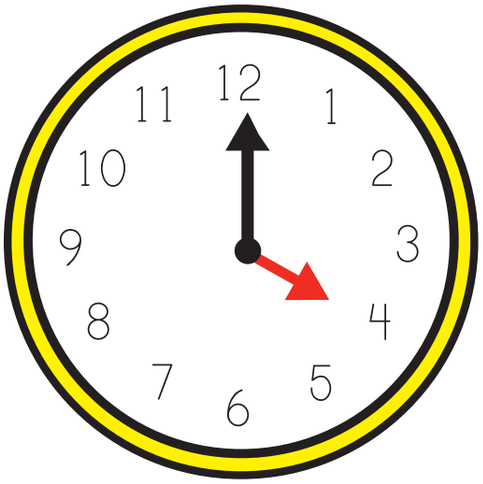

___ : ___ ___

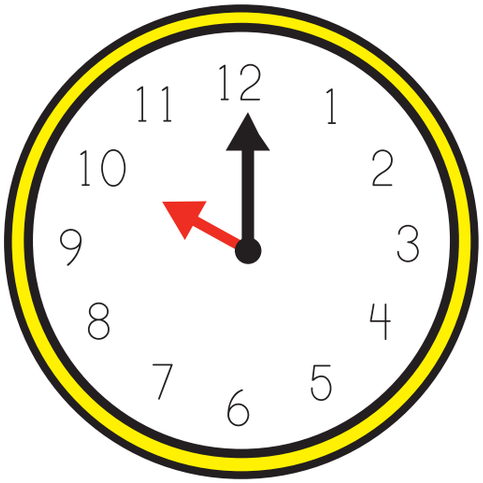

___ : ___ ___

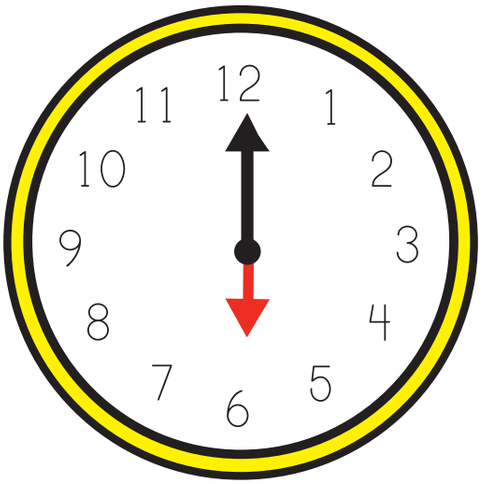

___ : ___ ___

© ThuVienTiengAnh.Com

Match the Time

View the time on the clocks. Draw a line from the time to the correct time on the clock.

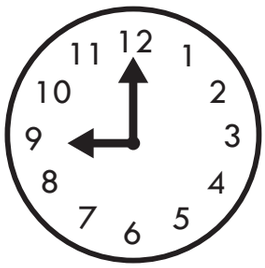

3 o'clock

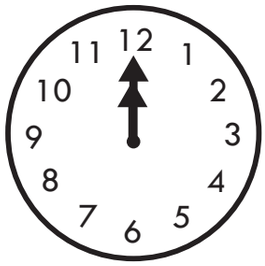

7 o'clock

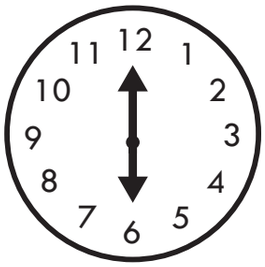

6 o'clock

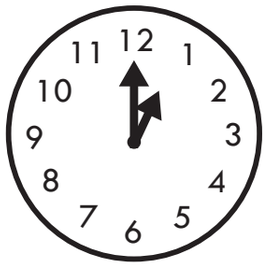

10 o'clock

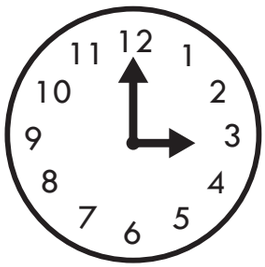

4 o'clock

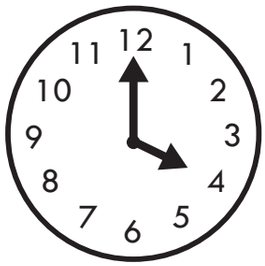

9 o'clock

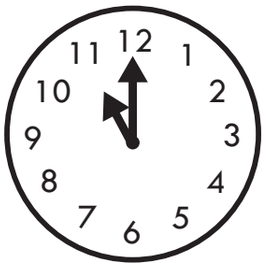

12 o'clock

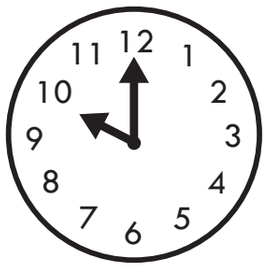

2 o'clock

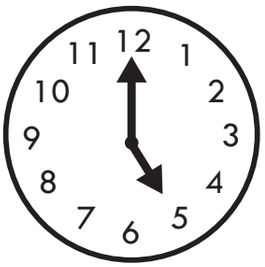

11 o'clock

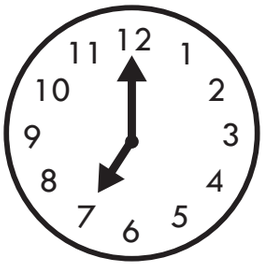

5 o'clock

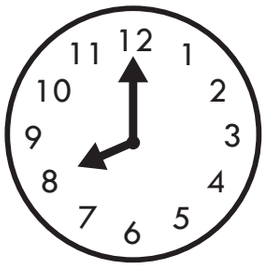

1 o'clock

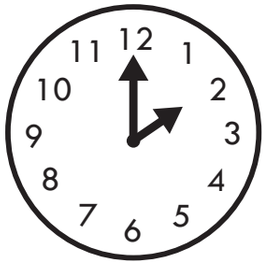

8 o'clock

© ThuVienTiengAnh.Com

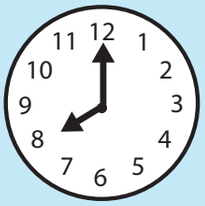

eight o'clock

Ticking Clock

Telling Time to the Hour 1

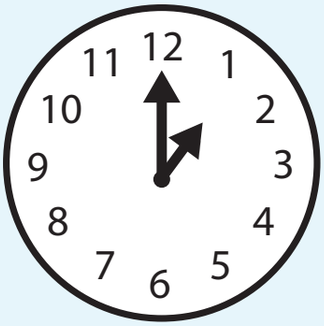

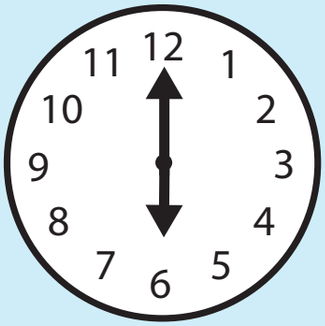

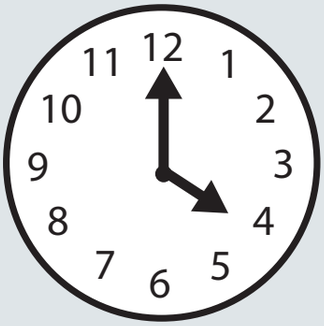

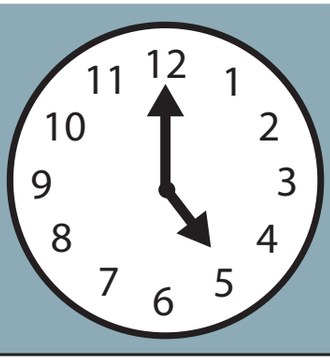

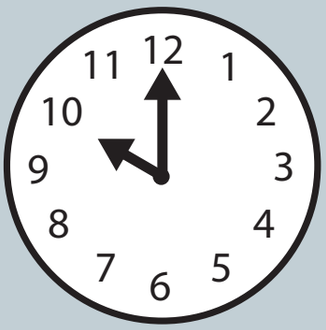

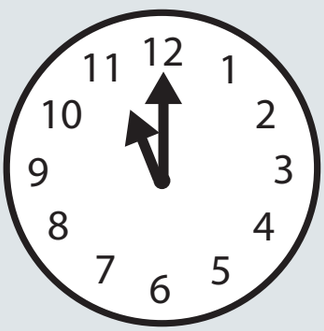

Below each clock, write our the time shown using words, not numbers. Use the example on the left as a guide.

© ThuVienTiengAnh.Com

Silly Clocks

Telling Time to the Hour 2

Below each clock, write the time to the hour using numbers and words. Use the example below as a guide.

Example:

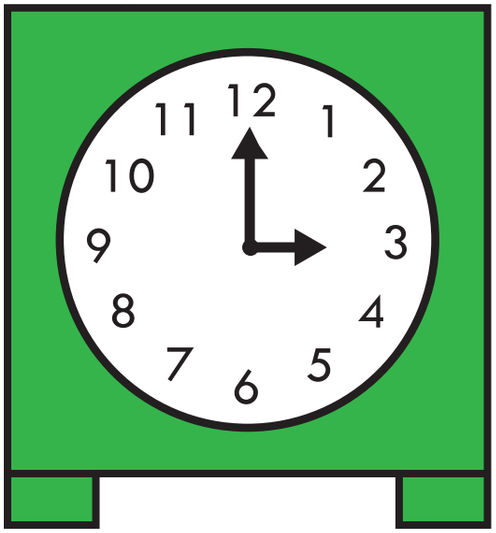

3 o'clock

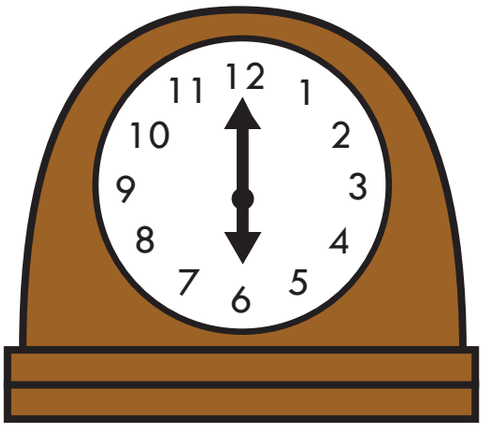

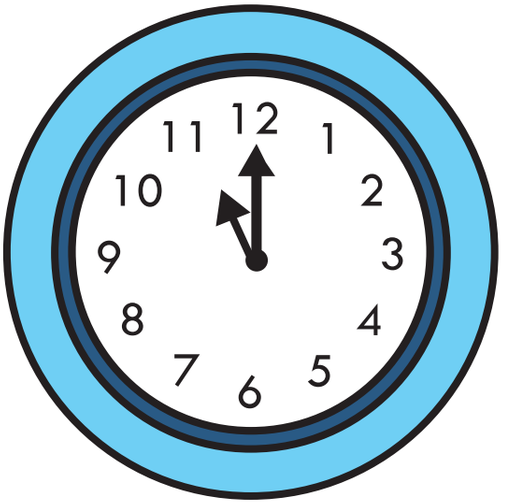

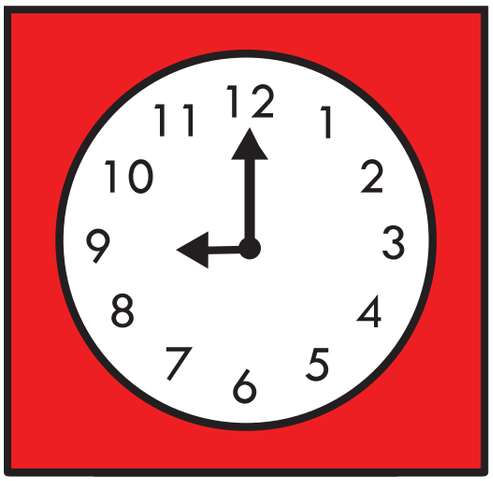

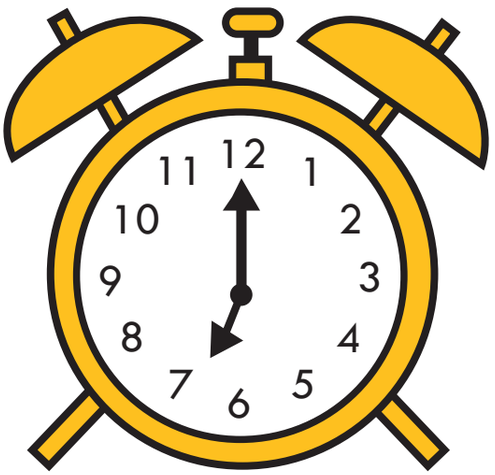

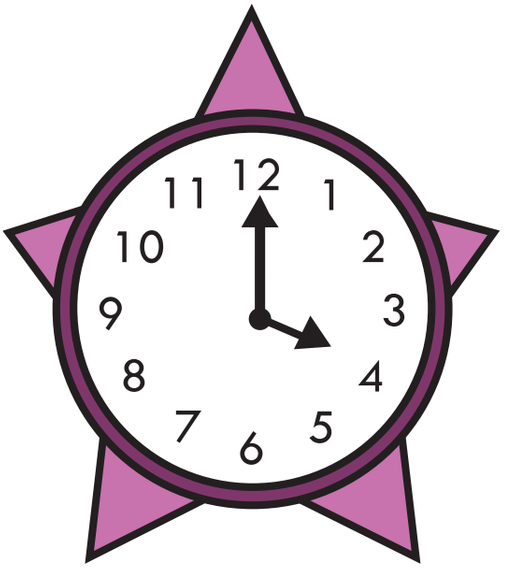

© ThuVienTiengAnh.Com

Time Mix-Up

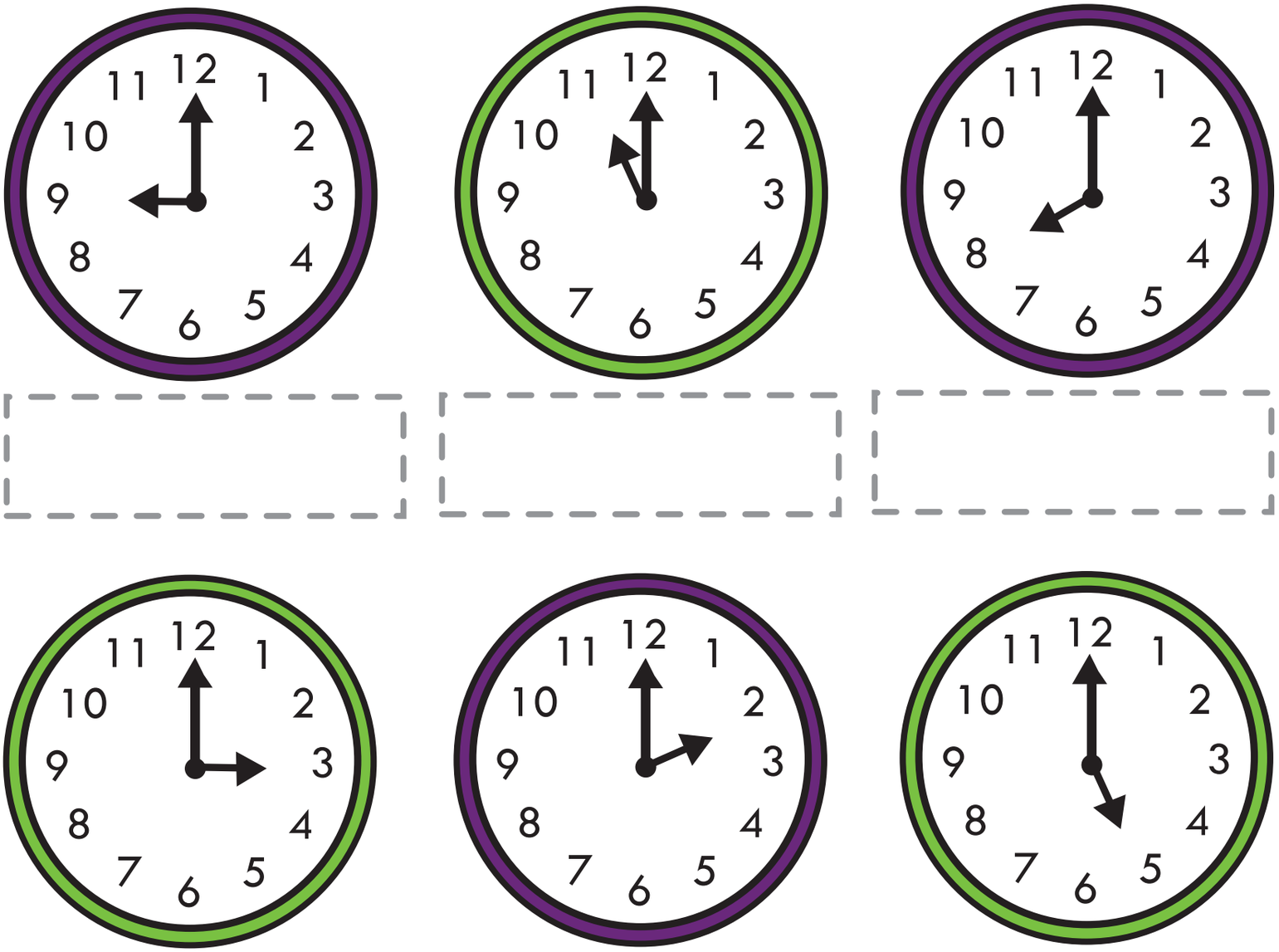

The times are mixed up! Cut out the times below.
Paste them under the correct time.

9:00	5:00	3:00
2:00	8:00	11:00

© ThuVienTiengAnh.Com

Showtime

Draw in the hour and minute hands on each analog clock below to show the matching digital time.

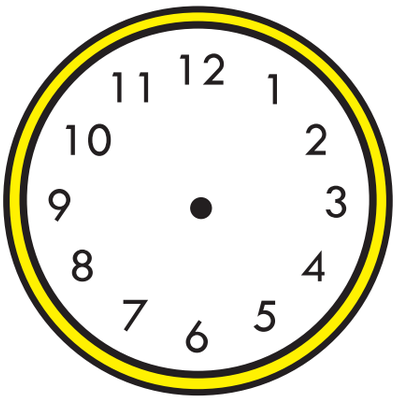

4:00

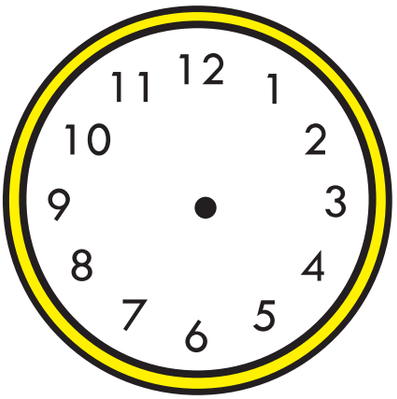

10:00

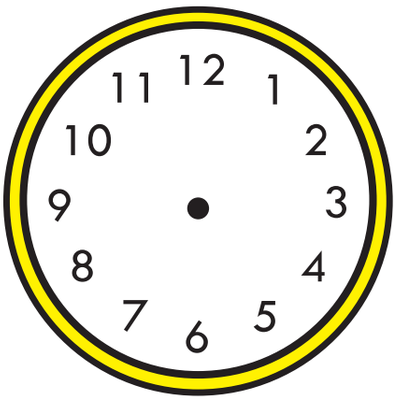

1:00

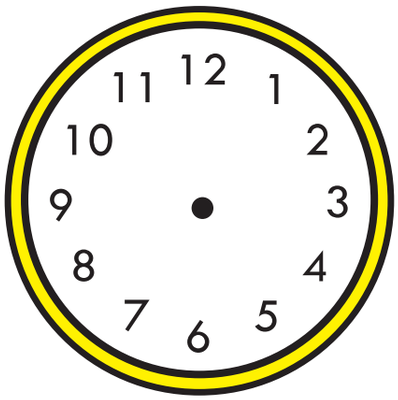

12:00

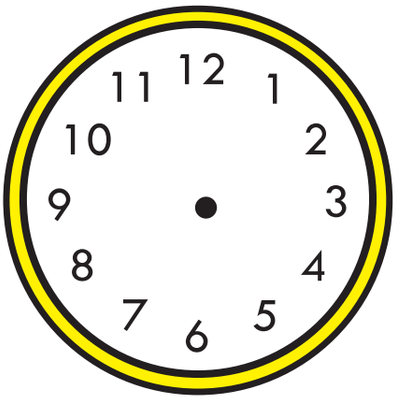

5:00

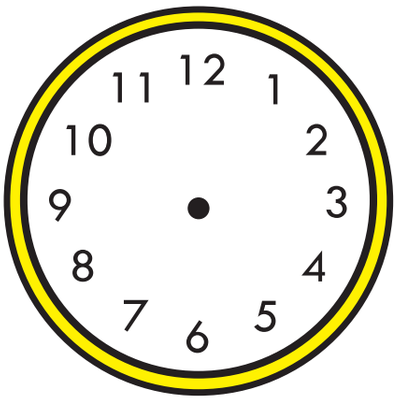

11:00

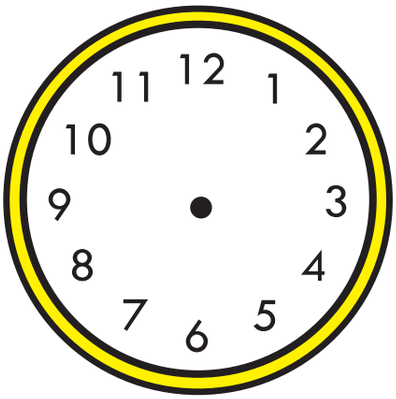

2:00

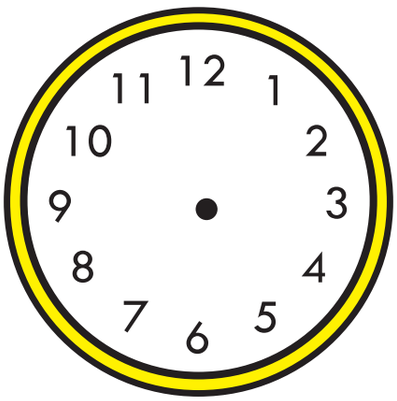

7:00

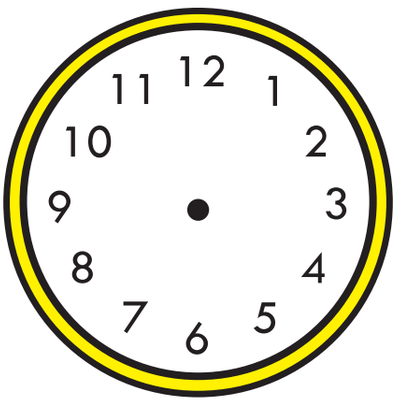

3:00

© ThuVienTiengAnh.Com

On the Half Hour

Write in the missing time in word form. Use the word bank below to fill in the missing numbers.

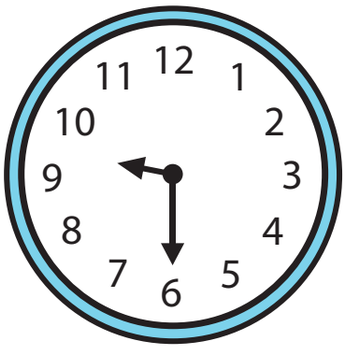

_____-thirty

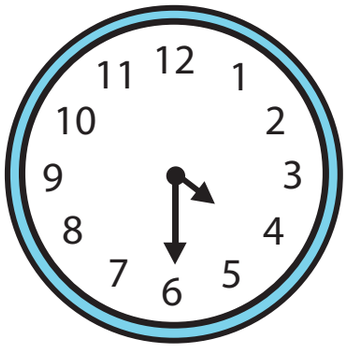

_____-thirty

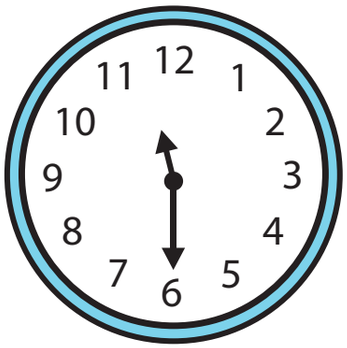

_____-thirty

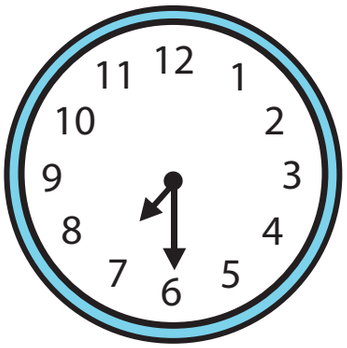

_____-thirty

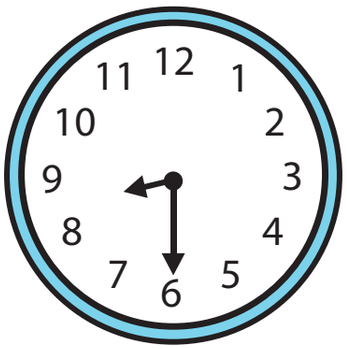

_____-thirty

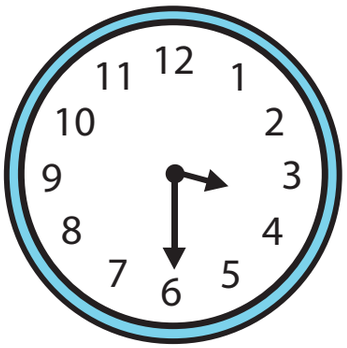

_____-thirty

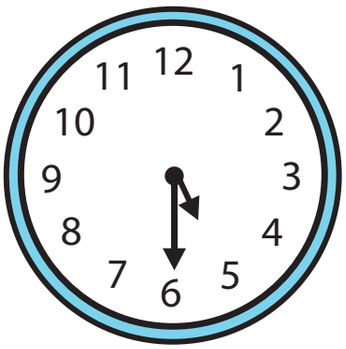

_____-thirty

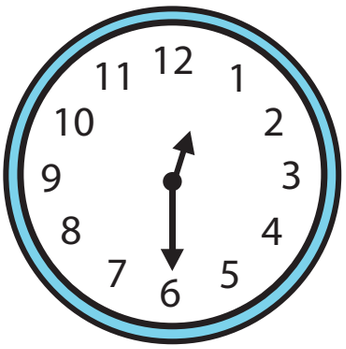

_____-thirty

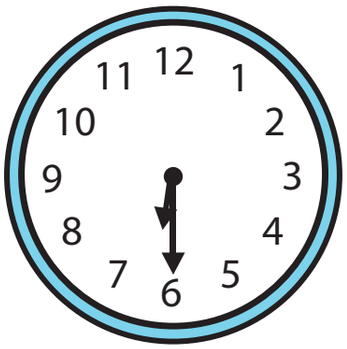

_____-thirty

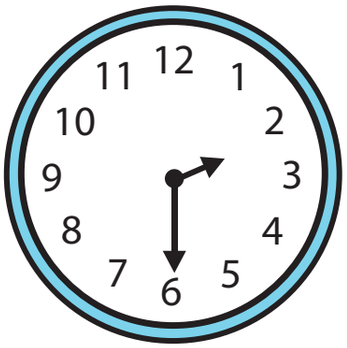

_____-thirty

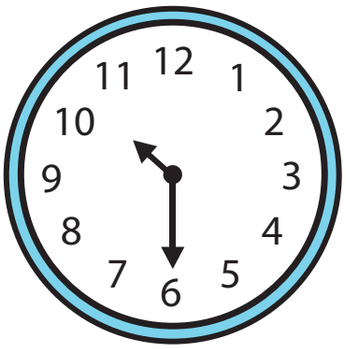

_____-thirty

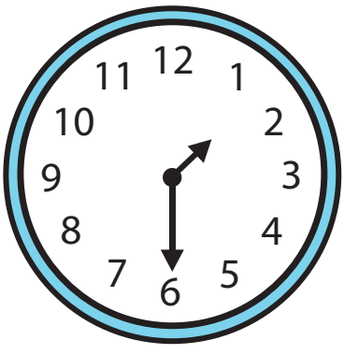

_____-thirty

nine	one	eight	four
three	five	two	six
seven	ten	eleven	twelve

© ThuVienTiengAnh.Com

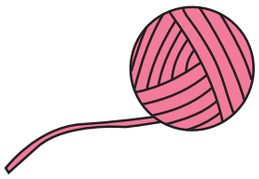

Draw the Half Hour

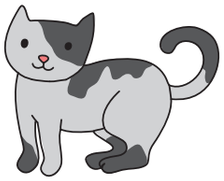

The kitten has knocked out all of the hour hands! Read the times below. Draw in the missing hour hands.

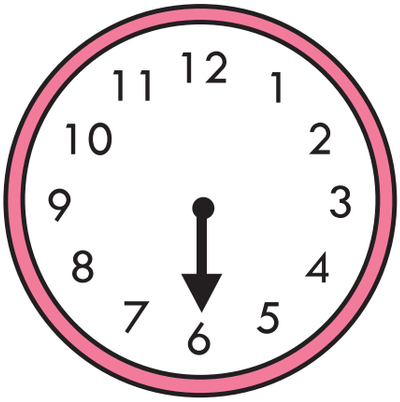

12:30

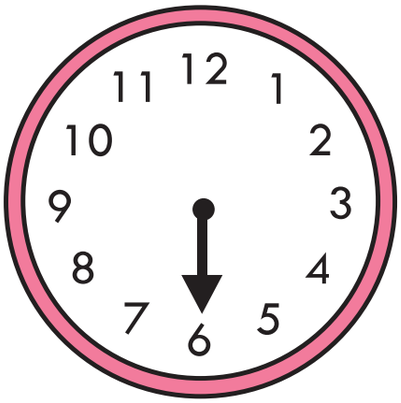

7:30

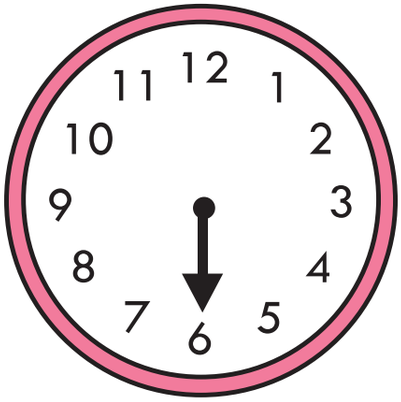

3:30

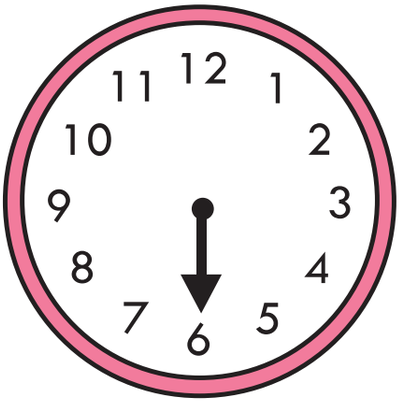

8:30

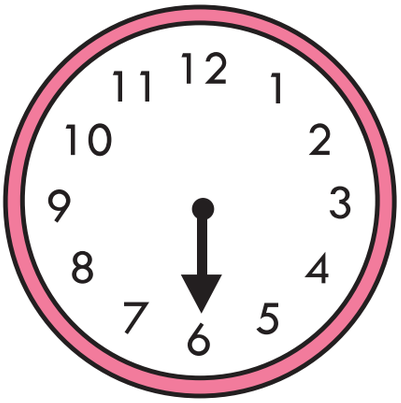

4:30

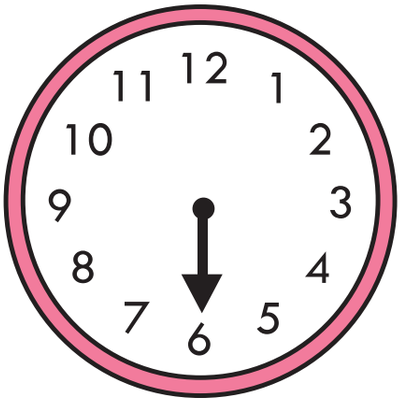

10:30

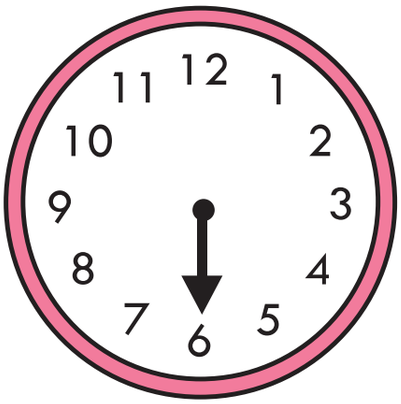

9:30

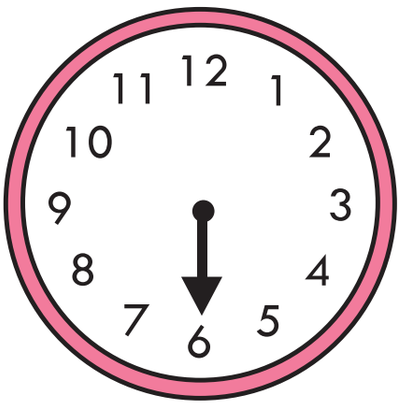

2:30

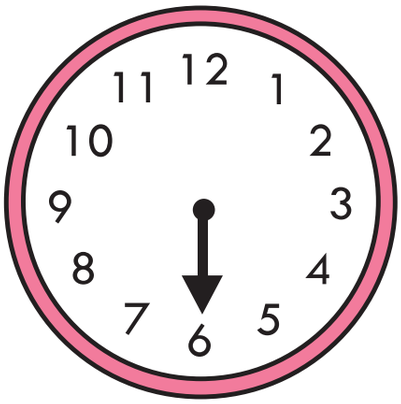

5:30

© ThuVienTiengAnh.Com

Half-Hour Match Up

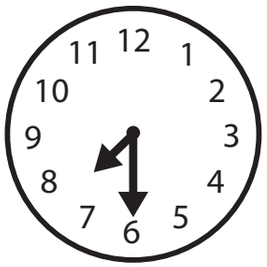

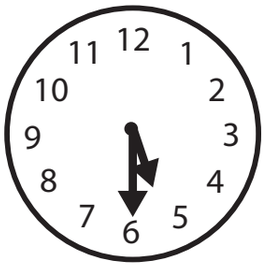

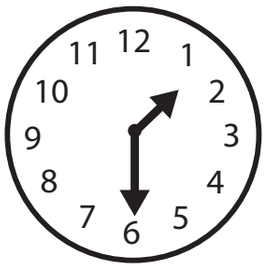

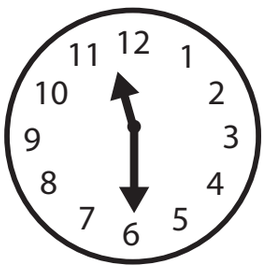

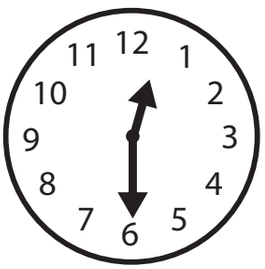

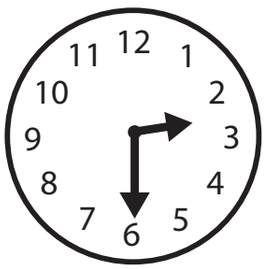

View the time on the clocks. Draw a line from the time to the correct time on the clock.

11:30

2:30

4:30

7:30

12:30

3:30

9:30

5:30

1:30

8:30

10:30

6:30

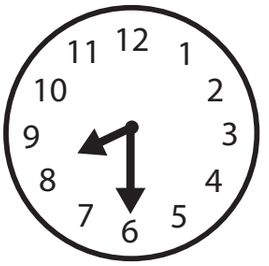
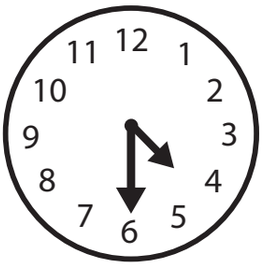
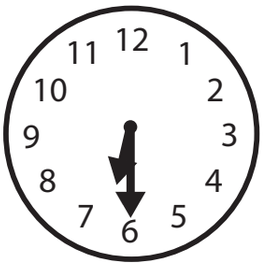
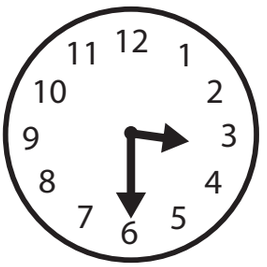
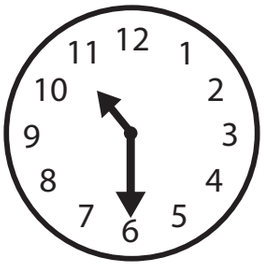
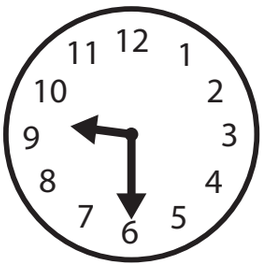

© ThuVienTiengAnh.Com

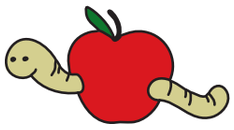

Telling Time to the Quarter Hour

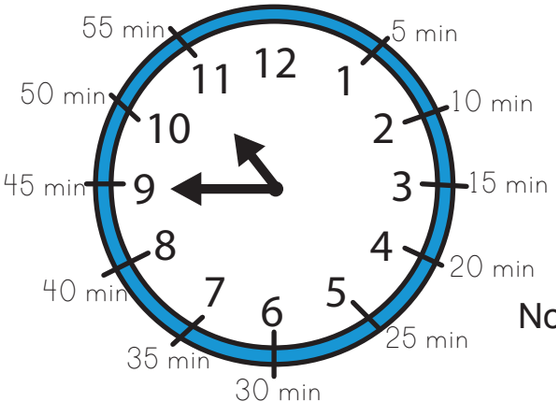

The hour hand on a clock counts the hours 1-12. The minute hand counts the minutes 1-60. Each number on the clock stands for 5 minutes. This means that the ***3*** on a clock stands for 15 minutes and the ***9*** on a clock stands for 45 minutes.

10:45

This clock shows that it is 10:45.

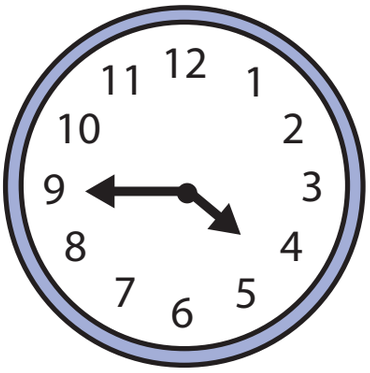

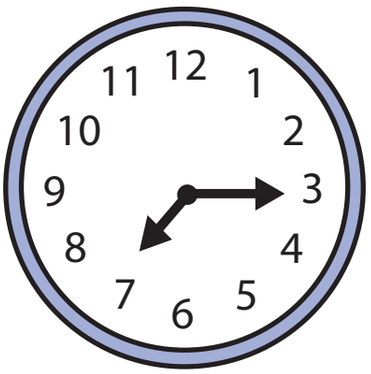

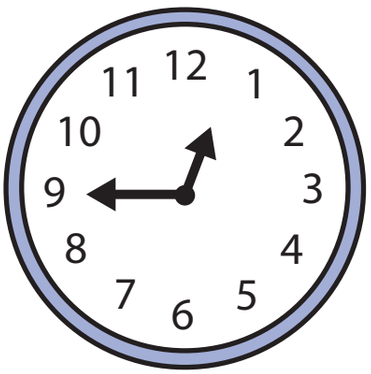

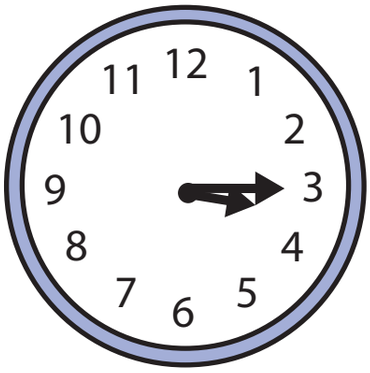

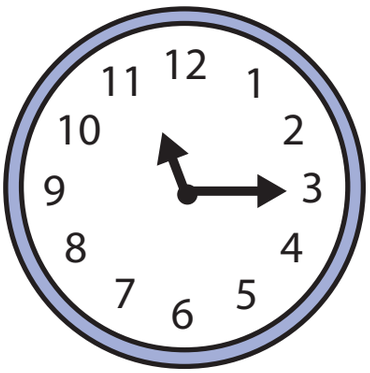

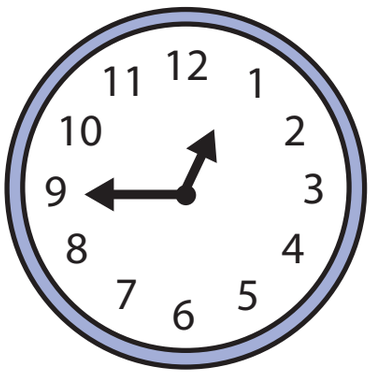

Now you practice telling time to the quarter hour!

© ThuVienTiengAnh.Com

Reading Clocks: Cut-n-Paste

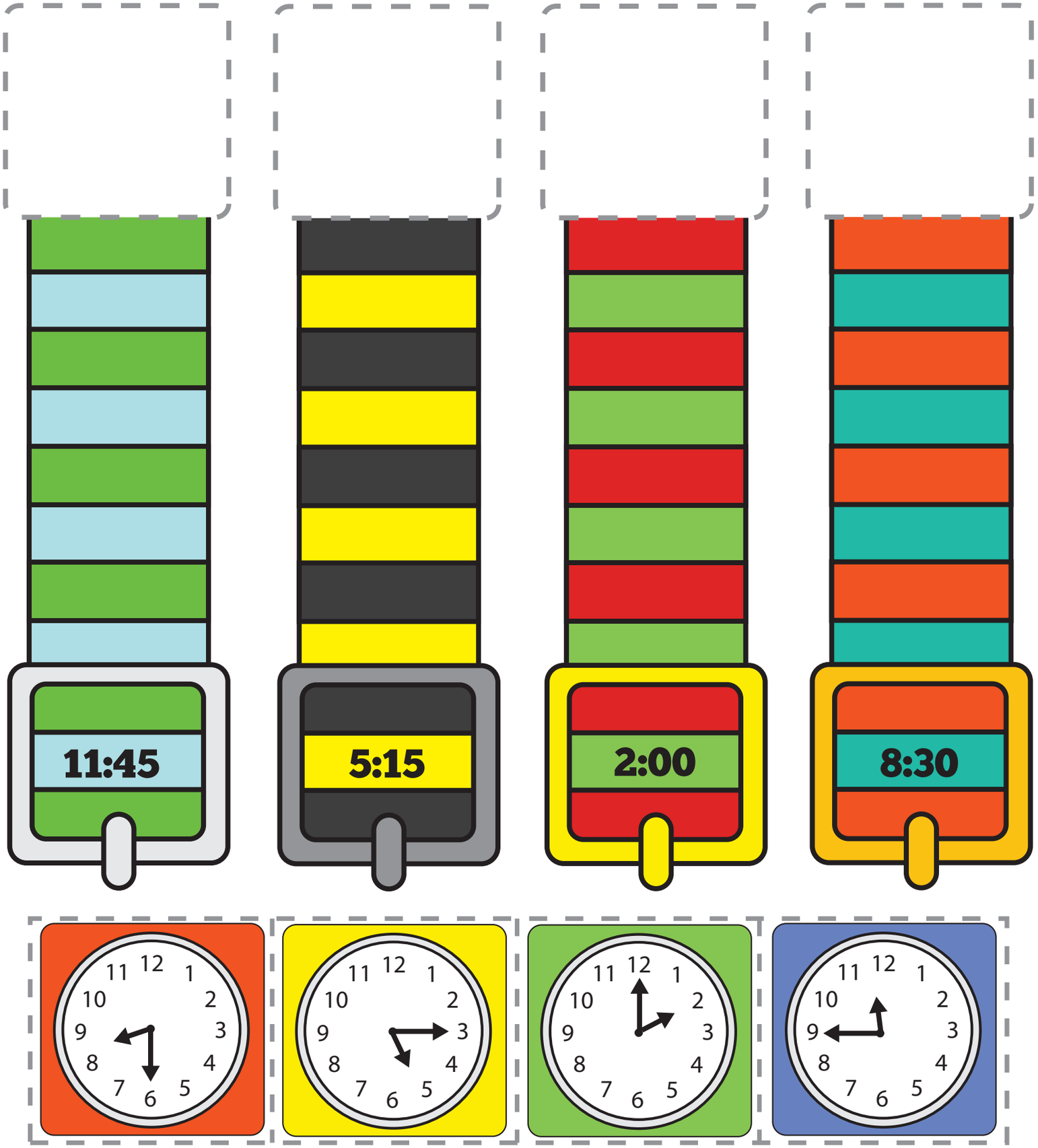

Cut out the clock faces at the bottom of the page.
Then paste the clock faces to the correct wristband.

© ThuVienTiengAnh.Com

15 Minute Match Up

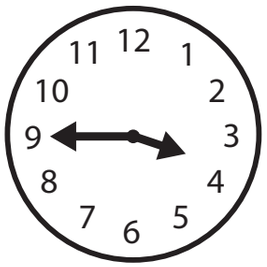

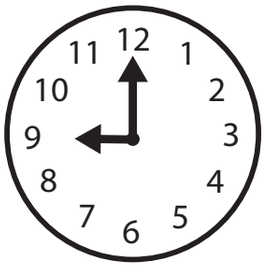

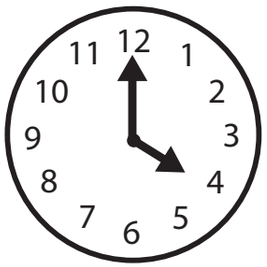

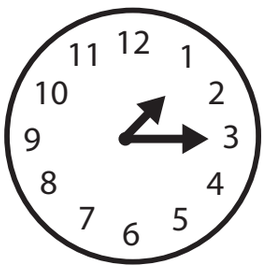

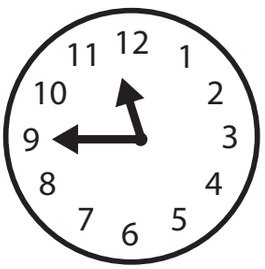

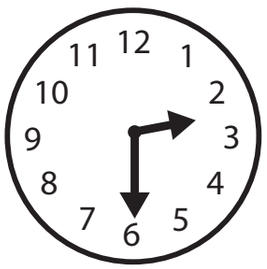

View the time on the clocks. Draw a line from the digital time to the correct time on the clock.

7:15

2:30

11:45

9:00

1:15

5:30

12:45

4:00

6:15

10:30

3:45

8:00

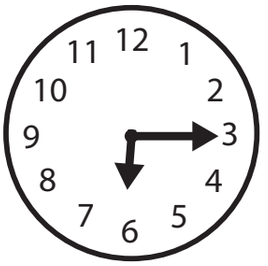

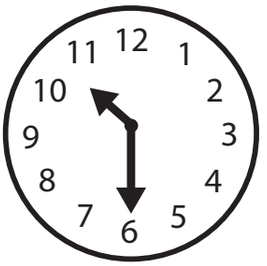

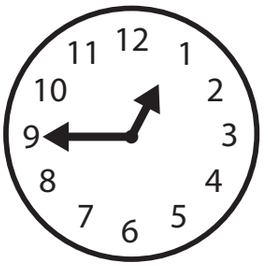

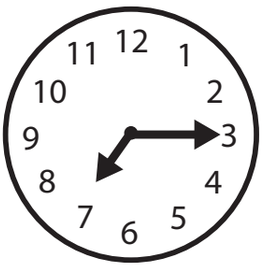

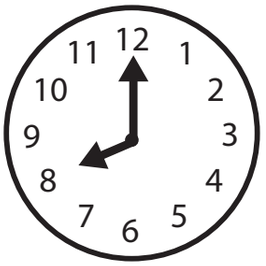

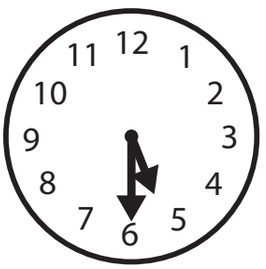

© ThuVienTiengAnh.Com

What Time Is It?

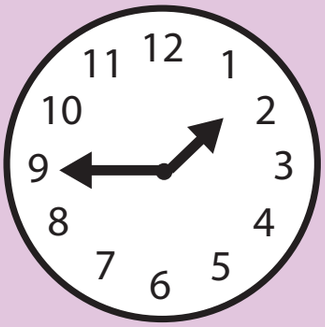

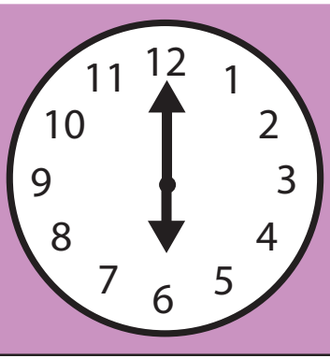

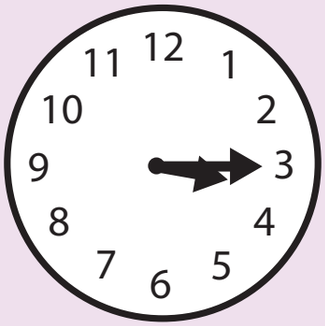

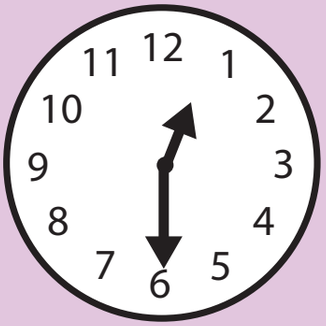

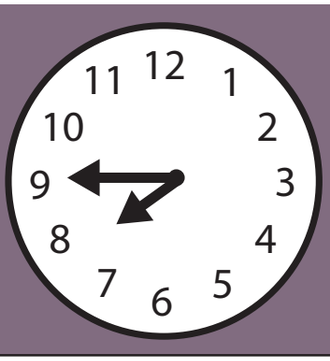

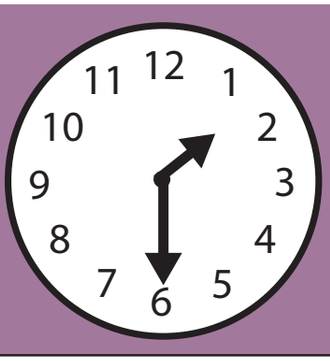

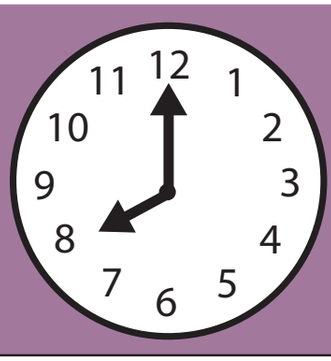

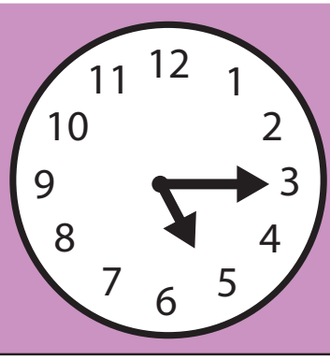

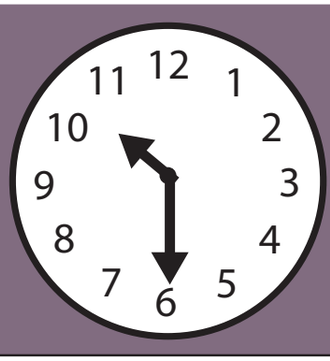

Write the time that each clock shows.

© ThuVienTiengAnh.Com

What Time is It?

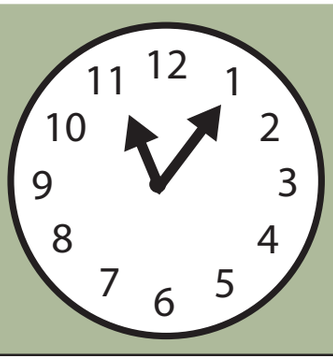

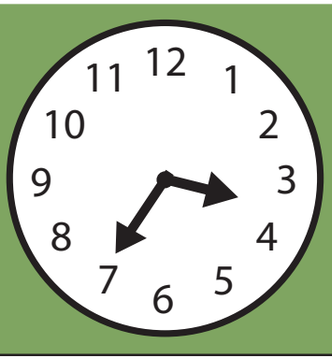

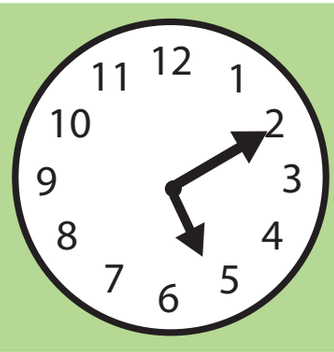

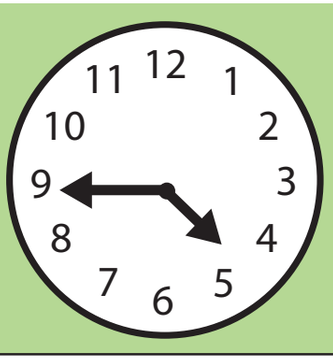

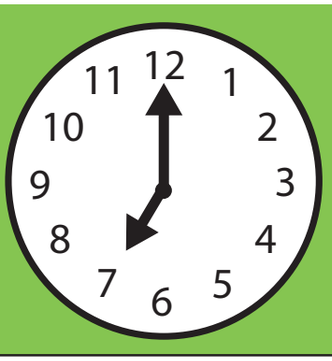

Write the digital time that each clock shows.

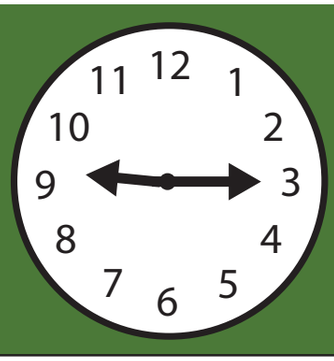

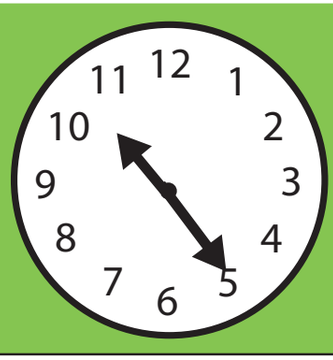

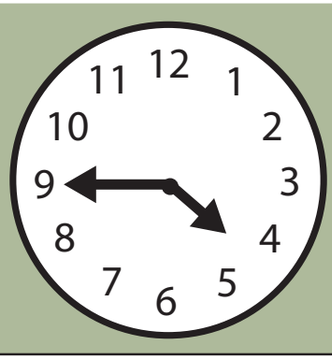

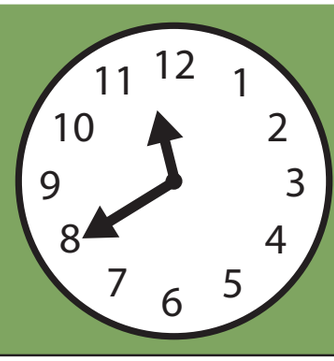

© ThuVienTiengAnh.Com

Reading Clocks

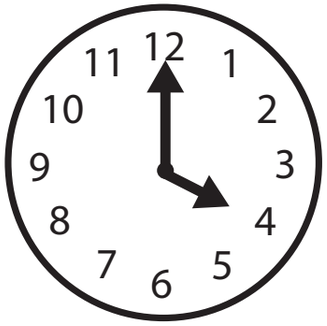

Write the time that each clock shows.

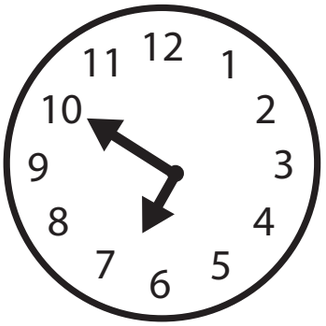

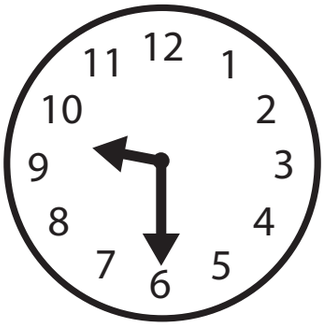

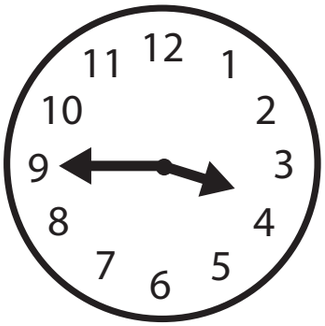

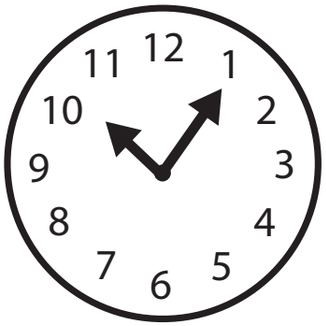

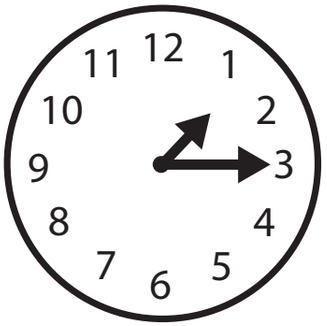

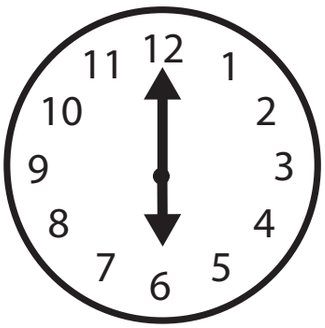

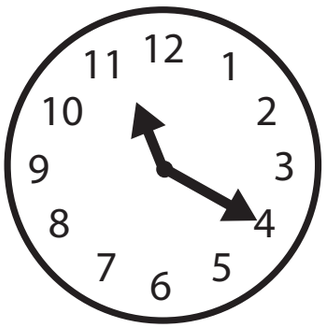

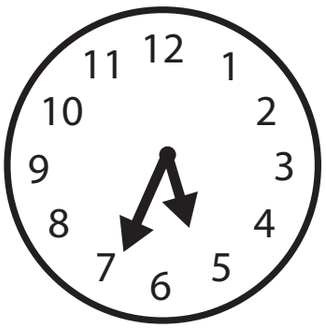

© ThuVienTiengAnh.Com

Learning to Tell Time

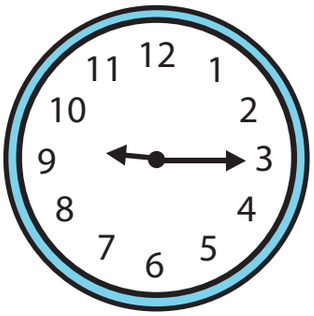

Write the time under the first set of clocks. The first one has been done for you.

9:15

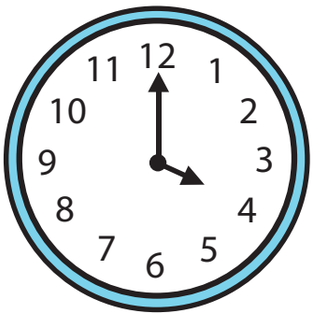

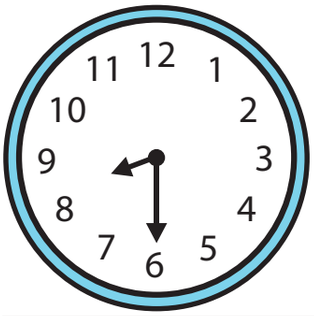

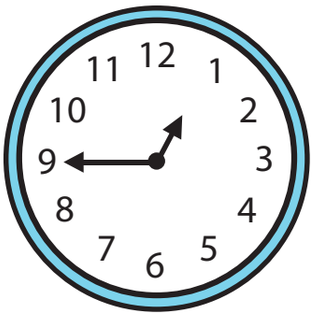

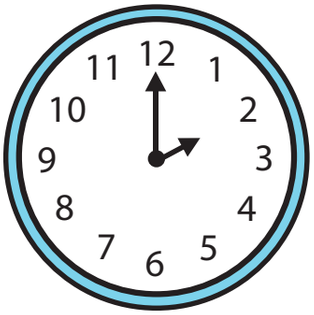

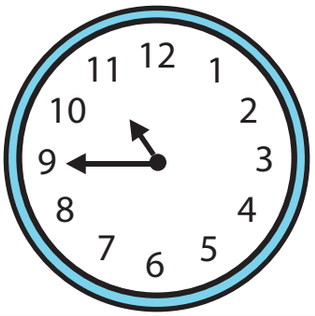

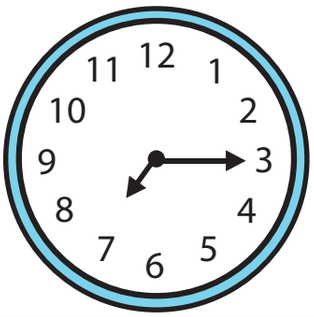

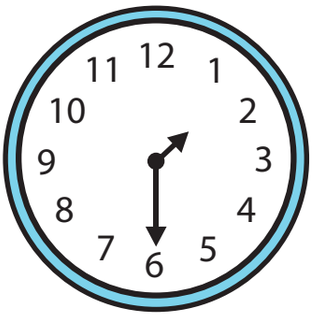

Now draw the hands on these analog clock faces to match the digital time already given.
The first one has been done for you.

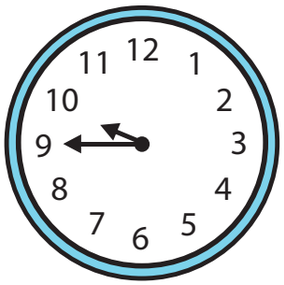

9:45

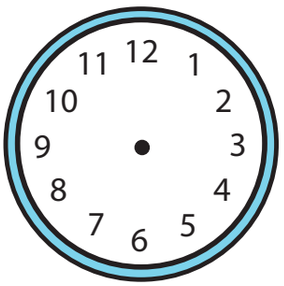

12:15

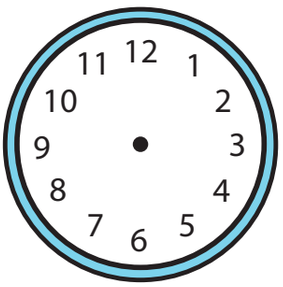

3:30

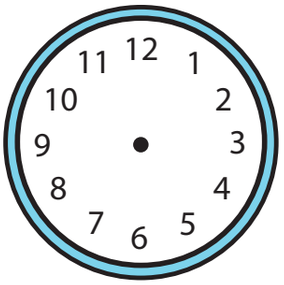

7:00

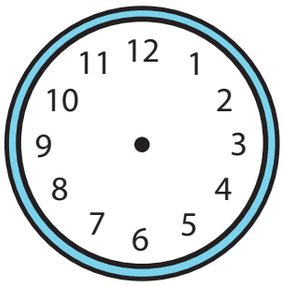

10:15

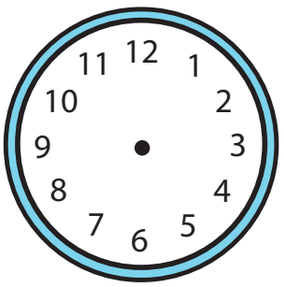

6:00

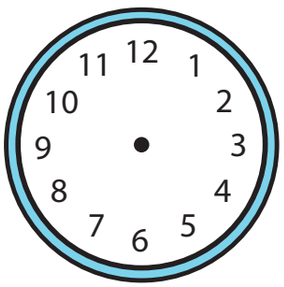

5:15

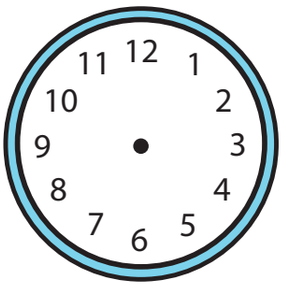

11:00

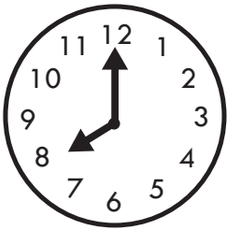

© ThuVienTiengAnh.Com

Time Word Problems

Practicing Elapsed Time 1

Read the problems below. Write your answer in the space below.

1. Tanya wakes up at 6:00 am. Her brother Tim wakes up 2 hours later. What time does Tim wake up?

2. Dad put a cake in the oven at 4:30 pm. It takes 45 minutes to bake. What time will the cake be finished?

3. The movie started at 1:45 pm. The movie was 1 hour and 30 minutes long. What time was the movie over?

4. The cat fell asleep at 3:15 pm. She slept for 30 minutes. What time did the cat wake up?

5. Mom left for work at 6:30 am. She came home at 1:30 pm. How long was Mom at work?

6. The football game starts at 7:30 pm. It will last 2 hours. What time will the game be over?

© ThuVienTiengAnh.Com

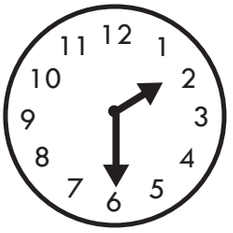

Time Word Problems

Practicing Elapsed Time 2

Read the problems below. Write your answer in the space below.

1. Grandma visited at 5:20 pm. She stayed for 30 minutes. What time did Grandma leave?

2. My sister and I went to the library at 10:35 am. We left at 11:30 am. How long did we stay?

3. School starts at 7:30 am and ends at 2:30 pm. How long is the school day?

4. The birthday party was at 11:05 am. It lasted 2 hours and 45 minutes. What time was the party over?

5. The plumber arrived at 9:45 am. He worked for 3 hours and then left. What time did the plumber leave?

6. Geoff started his homework at 4:00 pm. It took him 55 minutes to finish. What time did Geoff finish?

© ThuVienTiengAnh.Com

Draw the Time

The clocks are missing their hands! View the times below.
Draw the hands on the clock to show the correct time.

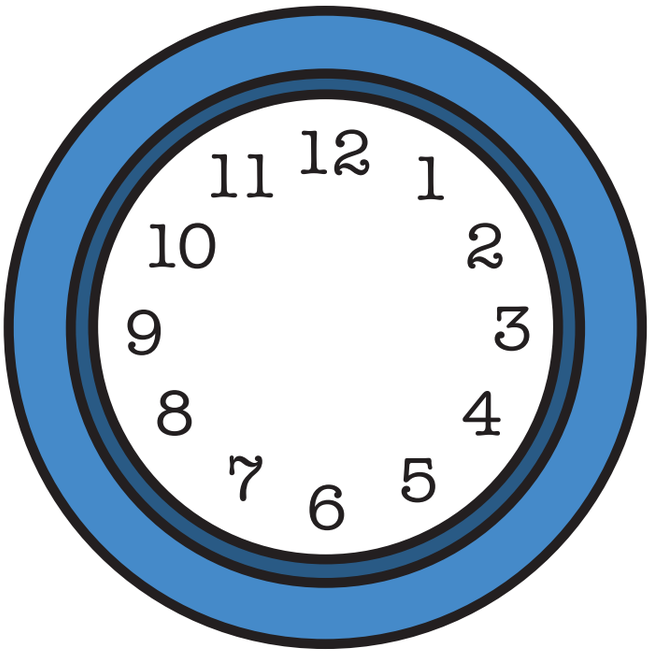

11:15

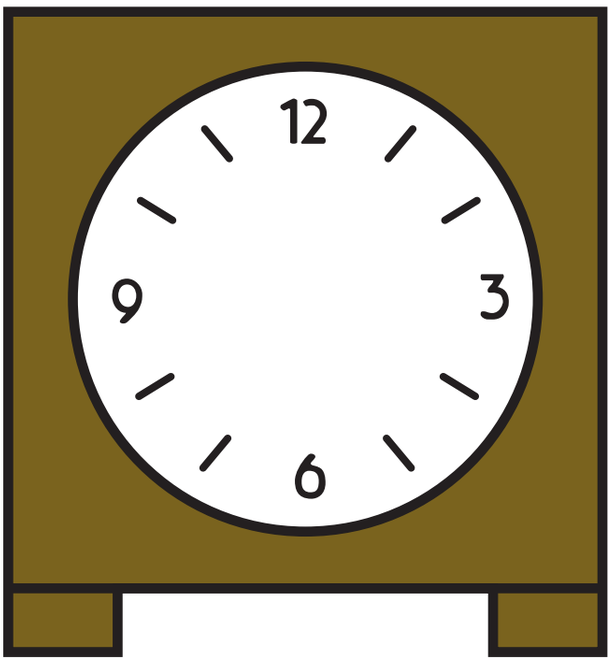

6:45

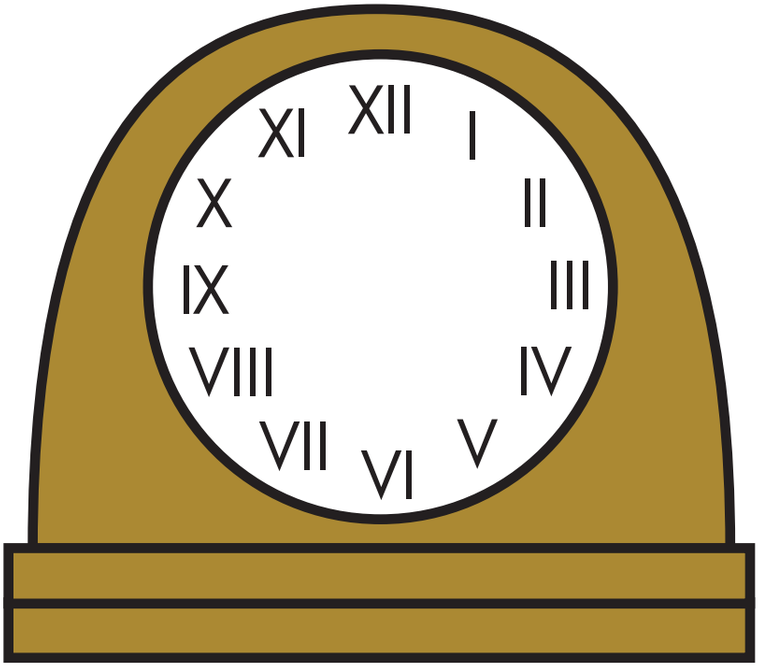

2:30

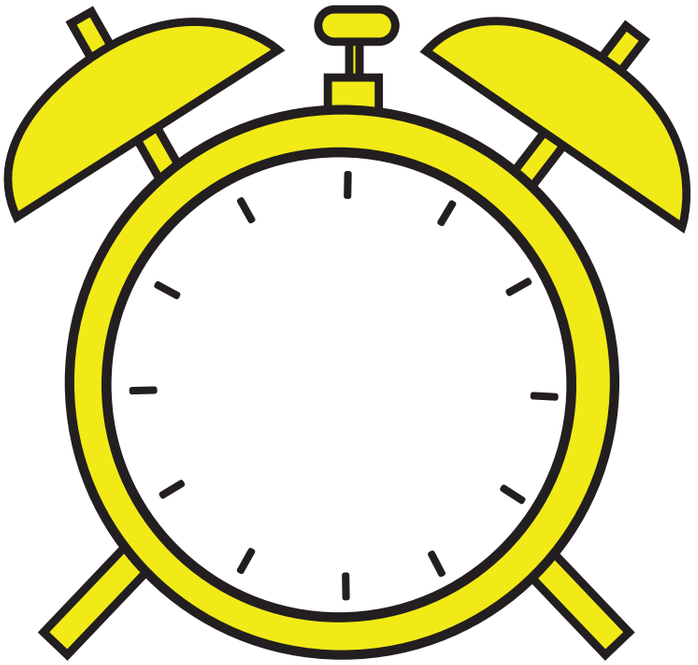

8:00

© ThuVienTiengAnh.Com

Great job!

_____

is an ThuVienTiengAnh.Com math superstar