Fundamentals of Division

3rd Grade

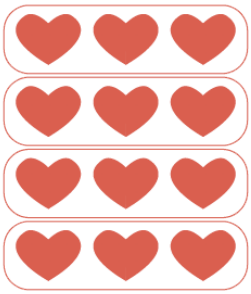

_____ ÷ _____ = _____

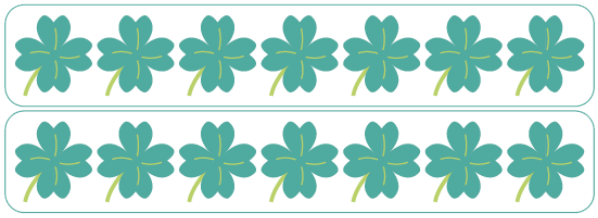

_____ ÷ _____ = _____

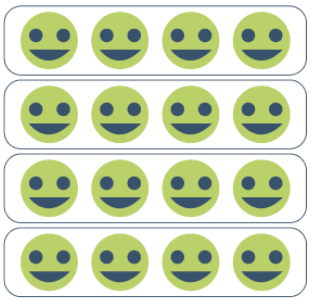

_____ ÷ _____ = _____

© ThuVienTiengAnh.Com

Table of Contents

Fundamentals of Division

Division: Find the Total Number of Groups *
Division: Find the Total Number of Objects *
Division: Equal Groups (Part One) *
Division: Equal Groups (Part Two) *
Division: Factor Fun *
Division: Repeated Subtraction (Part One) *
Division: Repeated Subtraction (Part Two) *
Division: Arrays for Division (Part One) *
Division: Arrays for Division (Part Two) *
Division: Hop to the Quotient! *
Division: Skip-Count to the Quotient *
Division: Dividing Cupcakes into Unequal Groups
Division: Dividing Gummy Bears into Equal Groups *
Division: Word Problems (Part One) *
Division: Word Problems (Part Two) *
Division: Make a Match *
Division: Key Terms and Strategies
Certificate of Completion
Answer Sheets

** Includes Answer Sheet*

© ThuVienTiengAnh.Com

Division :

Find the Total Number of Groups

Directions: You can also use division to find the total number of groups.

1.

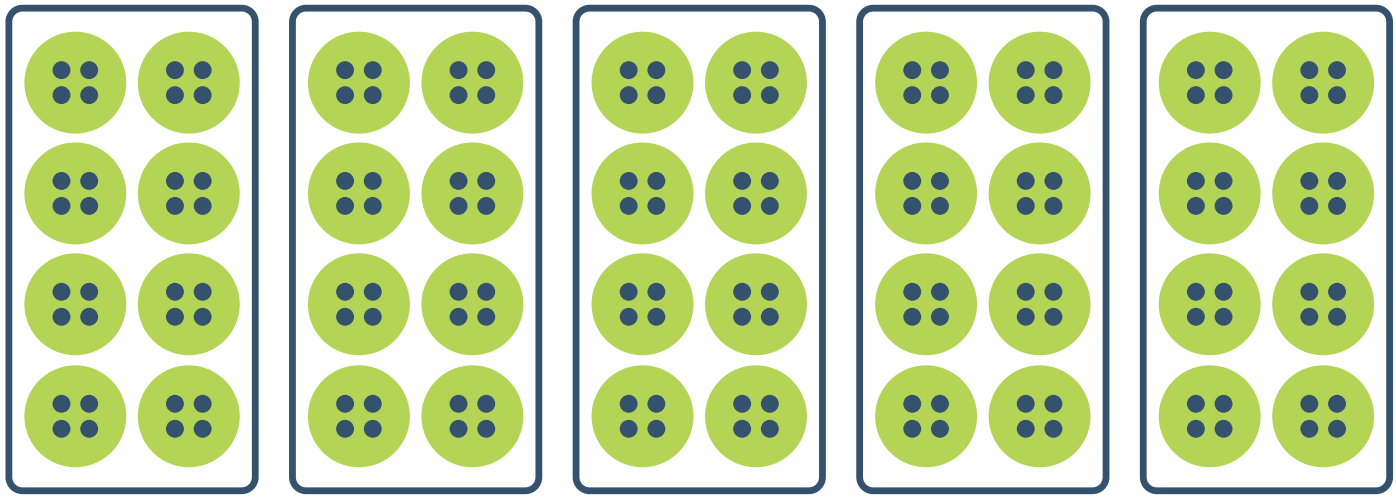

Divide 40 buttons into groups of 8.
   How many groups of button are there?

$40 \div 8 =$ _____

2.

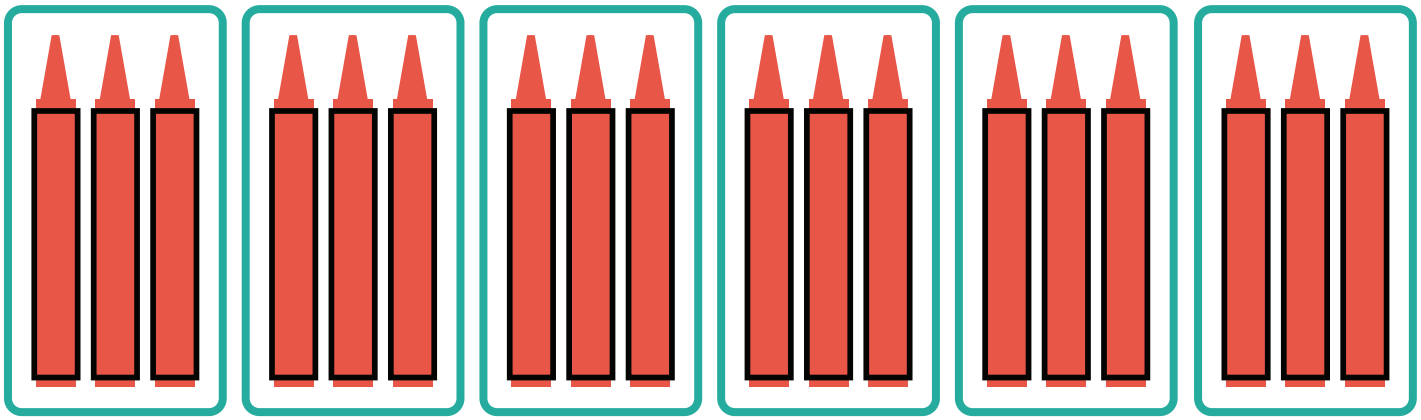

Divide the 18 crayons into groups of 3.
   How many groups of crayons are there?

$18 \div 3 =$ _____

© ThuVienTiengAnh.Com

Division :

Find the Total Number of Objects

Directions: You can use division to find the number of objects in each group.

1.

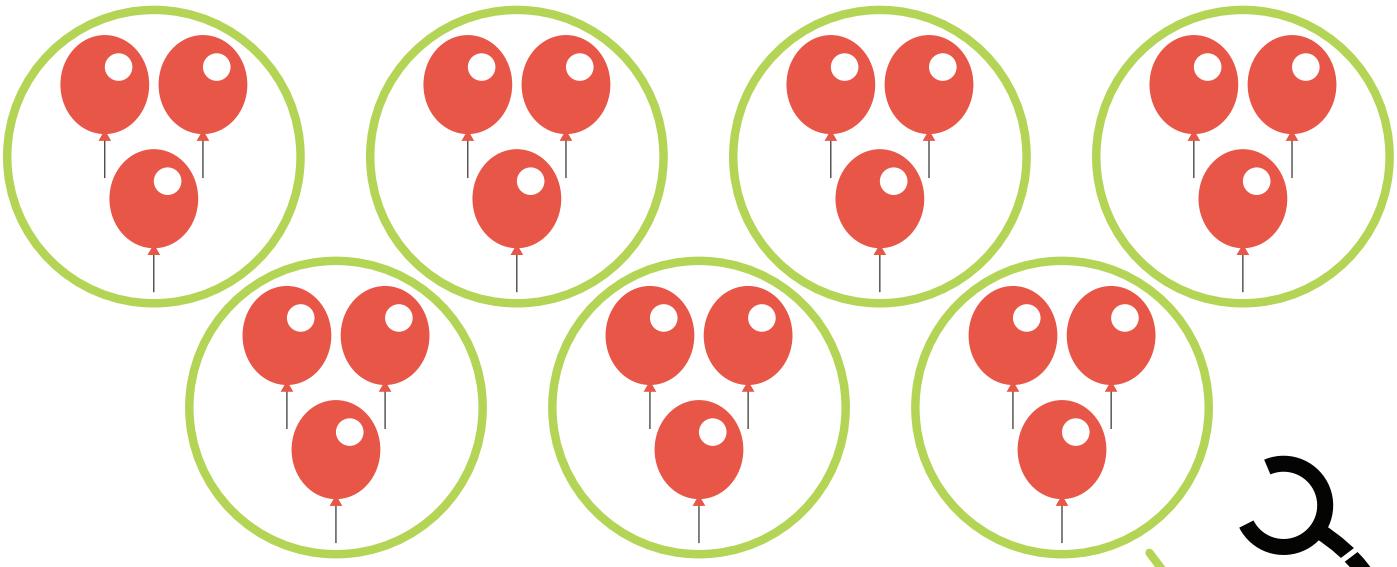

Divide 21 total balloons into 7 equal groups.
   How many balloons are there in each group?

$21 \div 7 =$ 3

2.

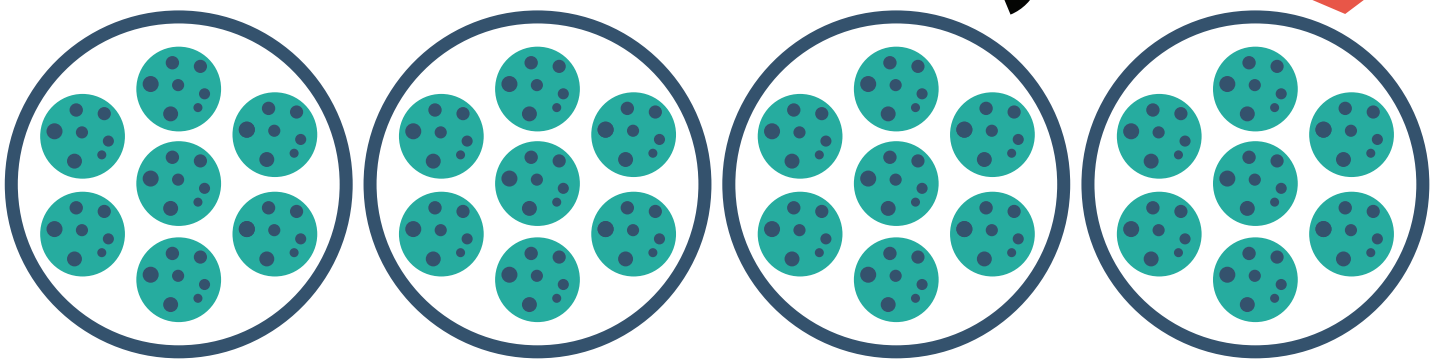

Divide 28 total cookies into 4 equal groups.
   How many balloons are there in each group?

$28 \div 4 =$ 7

© ThuVienTiengAnh.Com

Division :

Equal Groups: Division

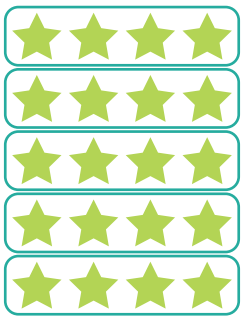

In this drawing there are 5 equal groups of stars with 4 stars in each group. There are a total of 20 stars.

This division sentence shows how the 20 stars are divided into equal groups.

DIVIDEND QUOTIENT

$20 \div 5 = 4$

DIVISOR

Dividend: total number of objects
Divisor: Number of equal groups
Quotient: Number of objects in each group

Directions: Now you try! Write a division sentence to represent each drawing.

1.

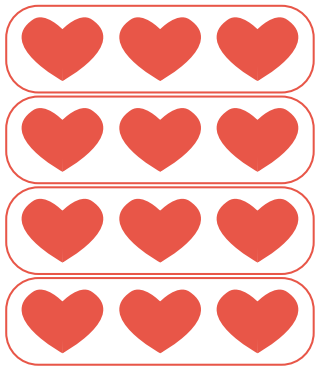

12 ÷ 4 = 3

2.

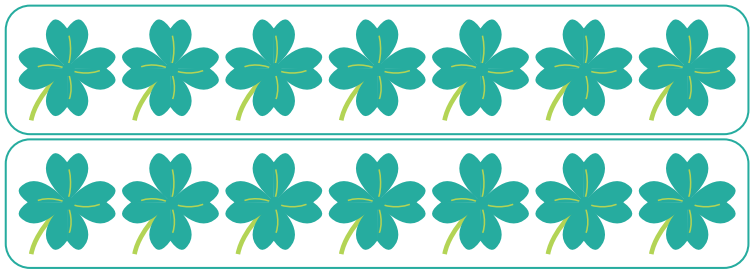

14 ÷ 2 = 7

3.

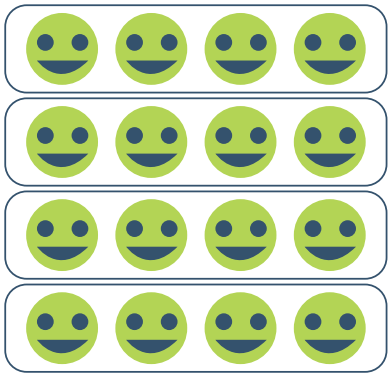

16 ÷ 4 = 4

© ThuVienTiengAnh.Com

Division :

Equal Groups: Division 2

Directions: Make equal groups. Then write a division sentence for each picture and solve.

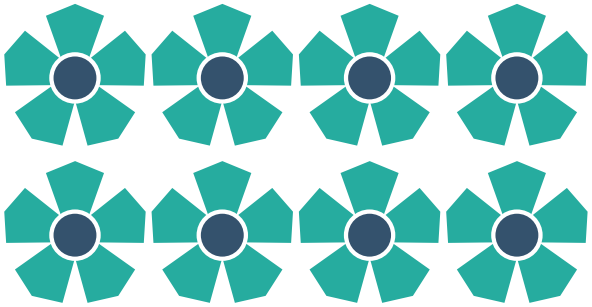

There are 8 flowers. Make groups of 4.

_____ ÷ _____ = _____

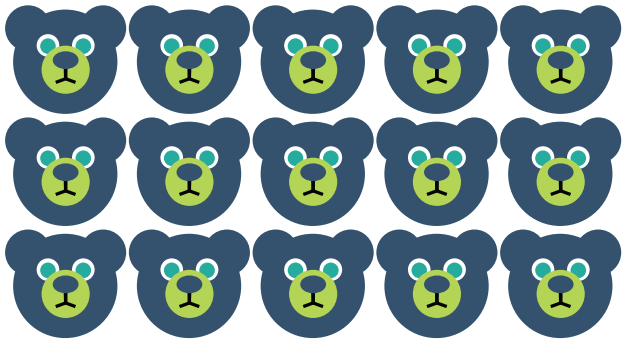

There are 15 bears. Make groups of 3.

_____ ÷ _____ = _____

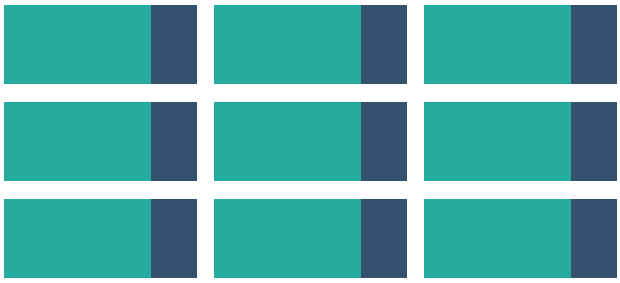

There are 9 bricks. Make groups of 3.

_____ ÷ _____ = _____

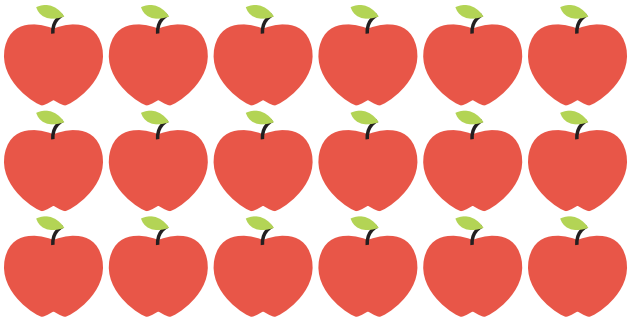

There are 18 apples. Make groups of 2.

_____ ÷ _____ = _____

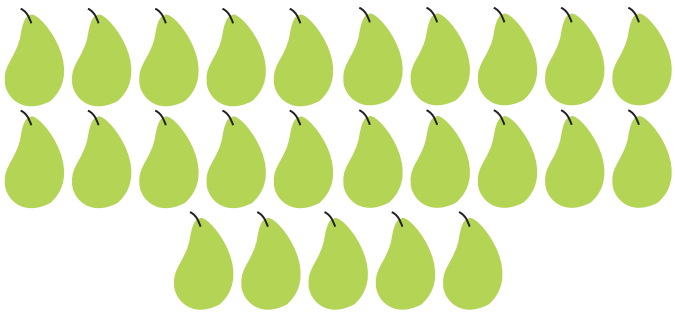

There are 25 pears. Make groups of 5.

_____ ÷ _____ = _____

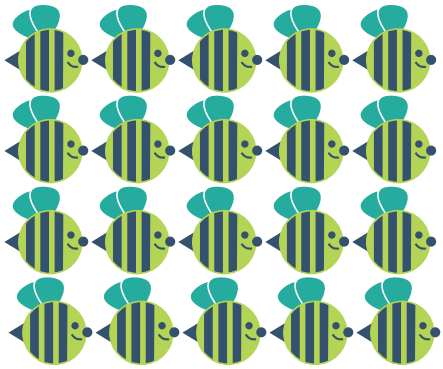

There are 20 bees. Make groups of 4.

_____ ÷ _____ = _____

© ThuVienTiengAnh.Com

Division :

Factor Fun

When you read a division question, ask yourself a multiplication question!

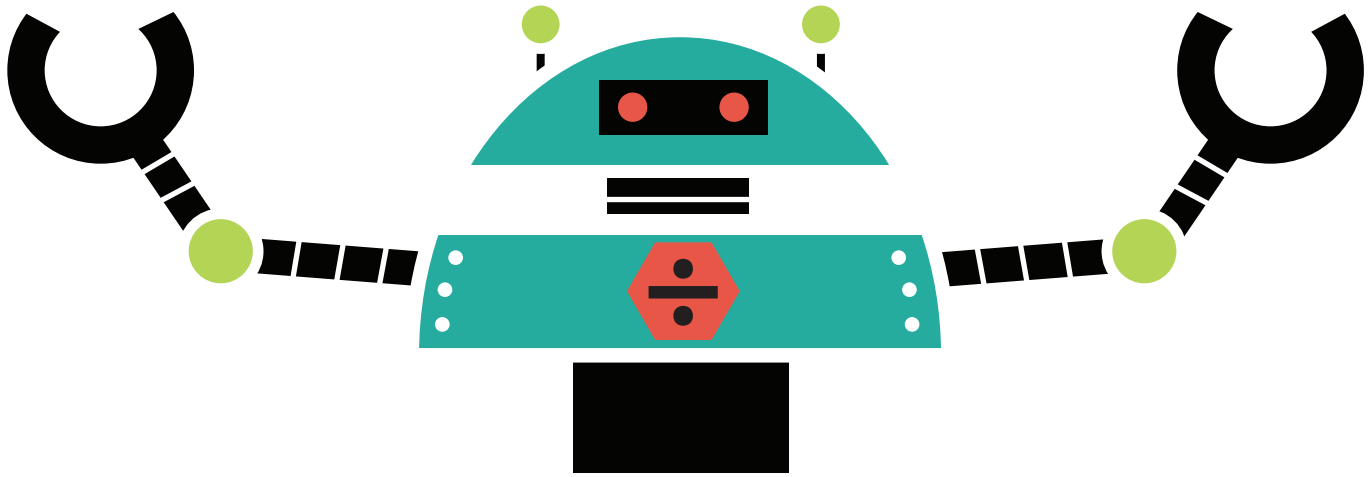

20 ÷ 5 = ?

Ask yourself

5 x ? = 20

Five multiplied by what, equals 20?

30 ÷ 6 = _____ because 6 x _____ = 30

60 ÷ 10 = _____ because 10 x _____ = 60

63 ÷ 9 = _____ because 9 x _____ = 63

49 ÷ 7 = _____ because 7 x _____ = 49

48 ÷ 12 = _____ because 12 x _____ = 48

© ThuVienTiengAnh.Com

Division :

Repeated Subtraction

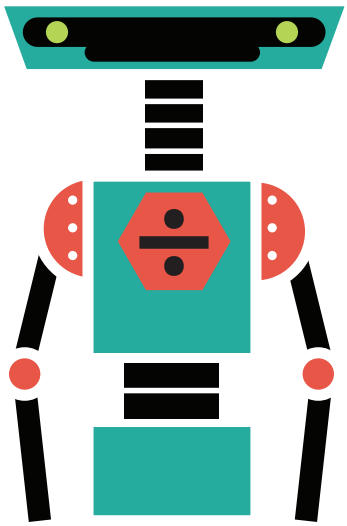

Review the diagram!

DIVIDEND QUOTIENT

$15 \div 5 = 3$

DIVISOR

How to perform repeated subtraction:

- Subtract the divisor from the dividend until you reach zero.
- Count up how many times you subtracted.
- The number of times you subtracted equals the quotient!

Directions: Match the repeated subtraction on the left with the correct division sentence on the right.

$21 \div 7$

$16 \div 8$

$16 \div 4$

$18 \div 6$

$20 \div 4$

20	16	12	8	4
- 4	- 4	- 4	- 4	- 4
16	12	8	4	0

18	12	6
- 6	- 6	- 6
12	6	0

21	14	7
- 7	- 7	- 7
14	7	0

16	12	8	4
- 4	- 4	- 4	- 4
12	8	4	0

16	8
- 8	- 8
8	0

It's your Turn!
Use repeated subtraction to solve $20 \div 5$.
Show your work in the space provided.
Write the quotient on the answer line:

$20 \div 5 =$ _____

© ThuVienTiengAnh.Com

Division :

Repeated Subtraction 2

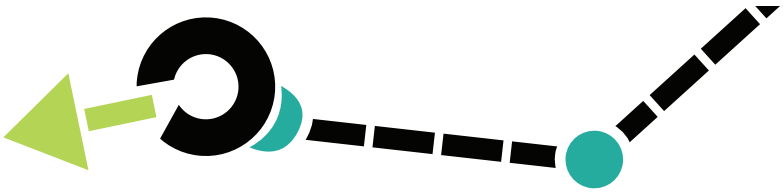

Directions: Represent each division problem with repeated subtraction.

12 ÷ 6 = __	15 ÷ 5 = __	24 ÷ 8 = __
18 ÷ 3 = __	30 ÷ 5 = __	27 ÷ 3 = __

What division fact does the repeated subtraction number sentence represent?

12 - 6 - 6	24 - 8 - 8 - 8	10 - 5 - 5

© ThuVienTiengAnh.Com

Division :

Arrays for Division

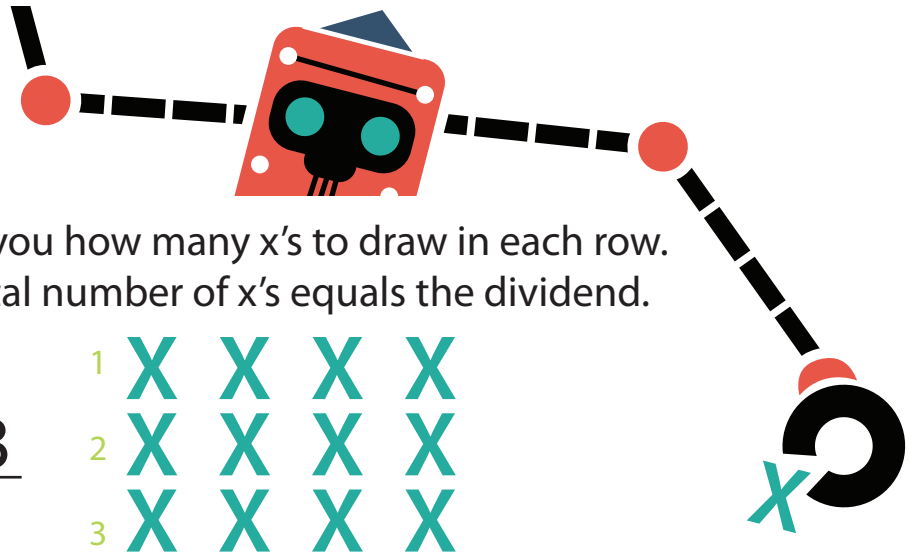

Directions: The divisor tells you how many x's to draw in each row. Draw rows of x's until the total number of x's equals the dividend.

Example: $12 \div 4 = \underline{3}$

1 X X X X
2 X X X X
3 X X X X

Now you try! Draw an array for each division problem and record the quotient on the answer line.

28 ÷ 7 = ___	16 ÷ 4 = ___	18 ÷ 2 = ___
10 ÷ 5 = ___	12 ÷ 3 = ___	20 ÷ 5 = ___

What division problems do the arrays represent?

X X X X X X X X _____	X X X X X X X X X X X X X X X X X X _____	X X X X X X X X X X X X X X _____

© ThuVienTiengAnh.Com

Division :

Arrays for Division 2

Directions: The divisor tells you how many x's to draw in each row. Draw rows of x's until the total number of x's equals the dividend.

Example: $12 \div 4 = \underline{3}$

1 X X X X
2 X X X X
3 X X X X

Now you try! Draw an array for each division problem and record the quotient on the answer line.

30 ÷ 6 = ___	16 ÷ 2 = ___	20 ÷ 10 = ___
9 ÷ 3 = ___	12 ÷ 4 = ___	11 ÷ 1 = ___

What division problems do the arrays represent?

X X X X X X X X X X X X X X X X X X X X X _____	X X X X X X X X X X X X X X X X X X _____	X X X X X X X X X X X X X X _____

© ThuVienTiengAnh.Com

Division :

Hop to the Quotient!

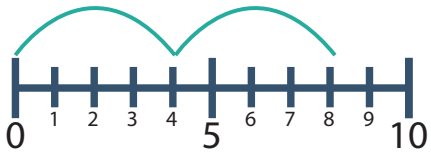

Hoppy the frog hopped down this number line to solve 8 ÷ 4:

Example:

8 ÷ 4 = 2

Directions: Hop down each number line to find the quotient (answer). Write your answer on the blank space.

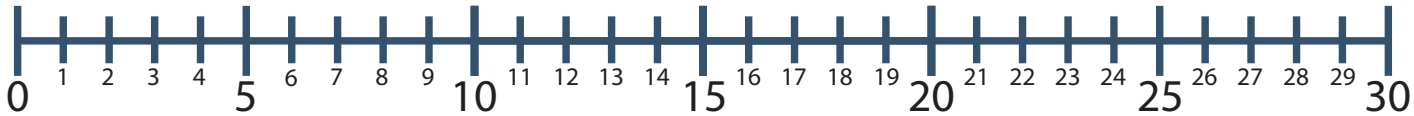

1. 21 ÷ 3 = ____

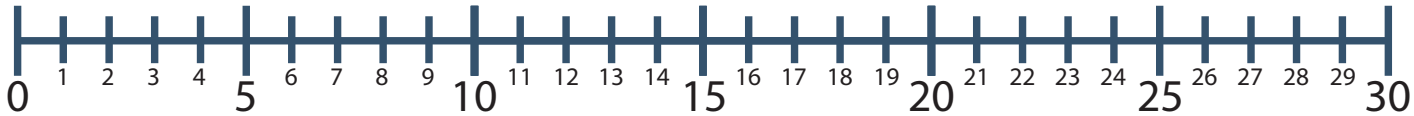

2. 15 ÷ 3 = _____

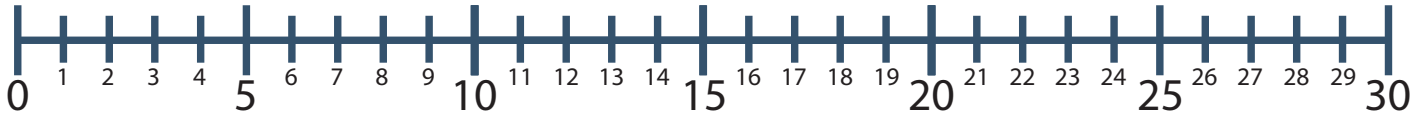

3. 25 ÷ 5 = _____

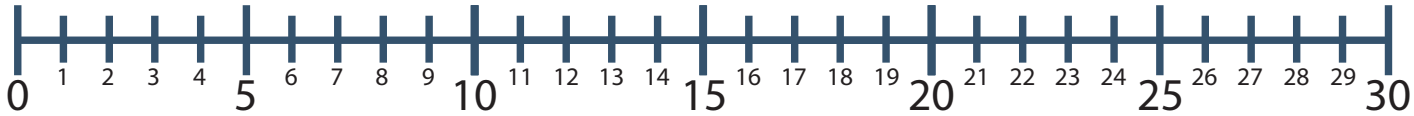

4. 10 ÷ 2 = _____

© ThuVienTiengAnh.Com

Division :

Skip-Count to the Quotient

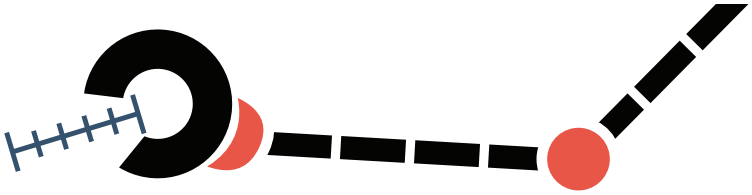

How many times do you skip down the number line to find the quotient?

The divisor tells you how many numbers to count down the number line.

Example:

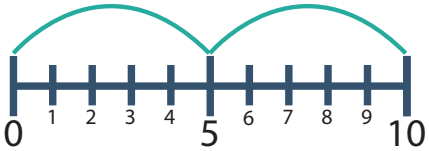

$10 \div 5 = \underline{2}$

The divisor is 5, so you skip count by 5's down the number line. Since you hopped down the number line 2 times, the quotient is 2.

1.

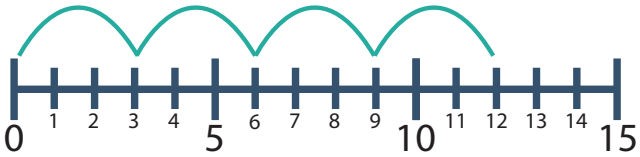

$12 \div 3 =$ ____

2.

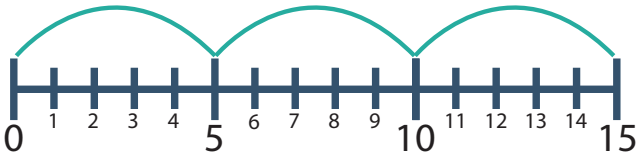

$15 \div 5 =$ ____

Match each number line with the correct division sentence.

3.

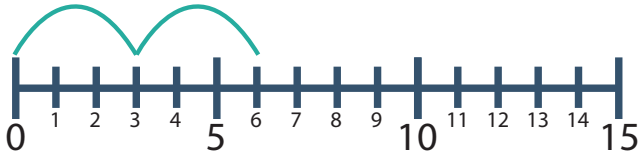

4.

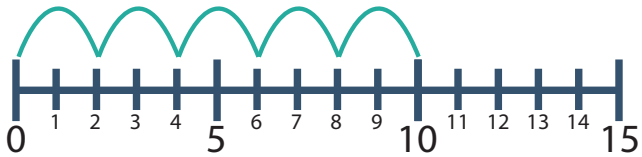

5.

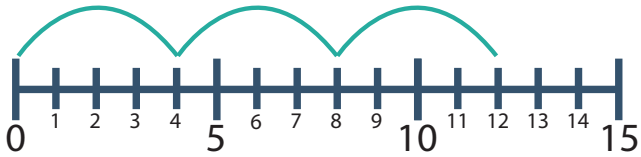

6.

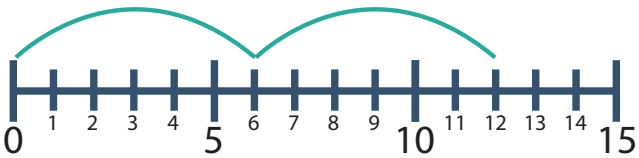

a. $12 \div 4 =$ ____ b. $6 \div 3 =$ ____ c. $10 \div 2 =$ ____ d. $12 \div 2 =$ ____

7.

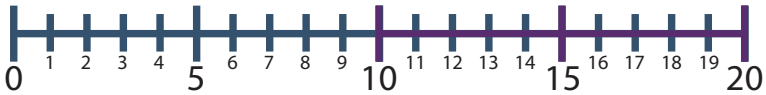

Now you try! Show how you skip count on the number line below.

- First, draw how you hop down the number line.
- Then, write the quotient on the answer line.

$18 \div 6 =$ ____

© ThuVienTiengAnh.Com

Division :

Dividing Cupcakes into Unequal Groups

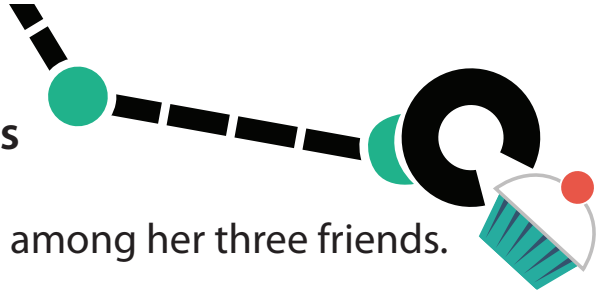

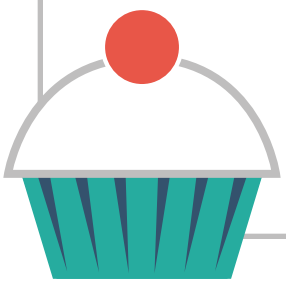

Jane has 10 cupcakes that she wants to divide among her three friends.

Draw a picture to show how Jane can share the 10 cupcakes among her three friends.

Were you able to divide the 10 cupcakes into equal groups? _____

_____

Did you come up with one or more than one way to divide the 10 cupcakes?

_____

_____

© ThuVienTiengAnh.Com

Division :

Dividing Gummy Bears into Equal Groups

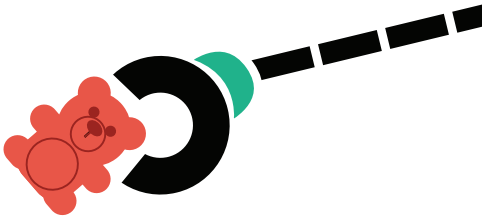

There are 20 gummy bears in Kimmie's candy jar.

Step 1: For each problem below draw a picture to show how 20 gummy bears are divided among the Kimmie's friends. You can use an "x" or other symbol to represent gummy bears in your drawing.

Step 2: Write a division sentence and solve.

Drawing:

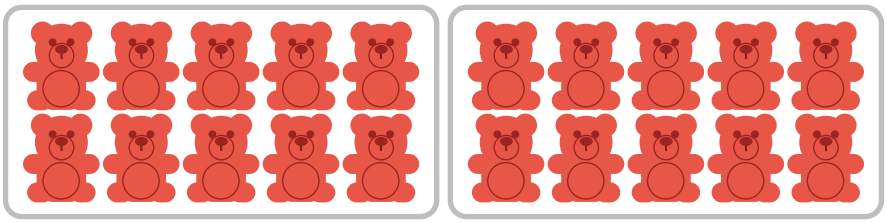

Example: 2 best friends eat the 20 gummy bears.

Division sentence: 20 ÷ 2 = 10

Kimmie's 4 friends eat the 20 gummy bears.

_____ ÷ _____ = _____

Kimmie's 10 friends eat the 20 gummy bears.

_____ ÷ _____ = _____

Kimmie's 5 friends eat the 20 gummy bears.

_____ ÷ _____ = _____

Who ended up eating the most gummy bears?

1. Kimmie's 4 friends.
2. Kimmie's 5 friends.
3. Kimmie's 10 friends.

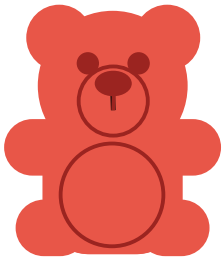

© ThuVienTiengAnh.Com

Division :

Division Word Problems

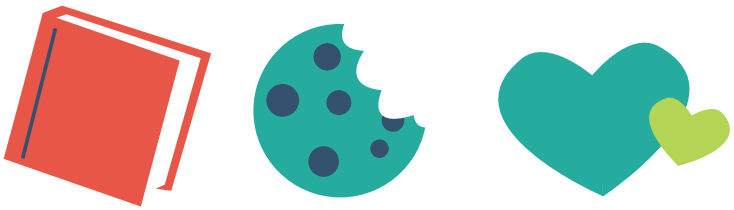

Use one of the following strategies when solving the following word problems:

- Draw an array
- Draw Equal Groups
- Repeated Subtraction
- Multiplication Sentence

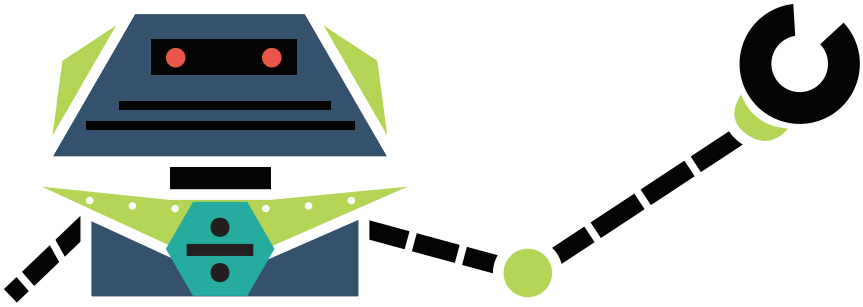

Write the strategy you used on the line provided and show your work.

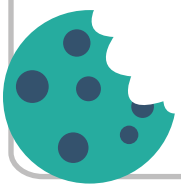

James Has 15 cookies. He wants to divide them and give an equal number to his 3 friends. How many cookies should he give each friend?

_____ ÷ _____ = _____

_____ cookies

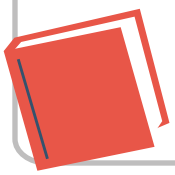

Samantha has 28 books. She wants to divide them and make 4 equal stacks to lend to her friends. How many books should she put in each stack?

_____ ÷ _____ = _____

_____ books

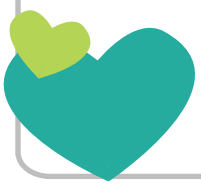

Mary is throwing a party. She has 20 soap hearts and wants to divide them equally into 5 party favor bags. How many soap hearts should she put in each bag?

_____ ÷ _____ = _____

_____ soap hearts

© ThuVienTiengAnh.Com

Division :

Division Word Problems 2

Use one of the following strategies when solving the following word problems:

- Draw an array
- Draw Equal Groups
- Repeated Subtraction
- Multiplication Sentence

Write the strategy you used on the line provided and show your work.

Kenny has 14 juice boxes. He wants to divide them and give an equal number to his 7 friends. How many juice boxes should he give each friend?

_____ ÷ _____ = _____

_____ juice boxes

Chris has 8 bouncy balls. He wants to divide them and give an equal number to his 8 friends. How many bouncy balls should he give each friend?

_____ ÷ _____ = _____

_____ bouncy balls

Ada is bringing balloons to the class party. She has 30 balloons and wants to divide them equally among the 10 students in her class. How many balloons should each student get?

_____ ÷ _____ = _____

_____ balloons

© ThuVienTiengAnh.Com

Division :

Make a Match

Directions: Draw a line from the word or phrase on the left side of the page to the phrase that best describes that word or phrase on the right side of the page.

Dividend	Count by the divisor until you get the dividend and then count up your rows.
Quotient	Count backwards by the value of the divisor.
Draw an Array	Subtract the divisor until you reach 0.
Skip Count	The number of groups that the dividend is being separated into.
Repeated Subtraction	The larger number that is being divided into smaller groups.
Divisor	The answer to a division problem.

© ThuVienTiengAnh.Com

Division :

Your Guide to Key Terms & Strategies

DIVIDEND QUOTIENT

$15 \div 5 = 3$

DIVISOR

Directions: Use this mini-poster as your guide to solving the division problems in this workbook!

Skip-Count on a number line

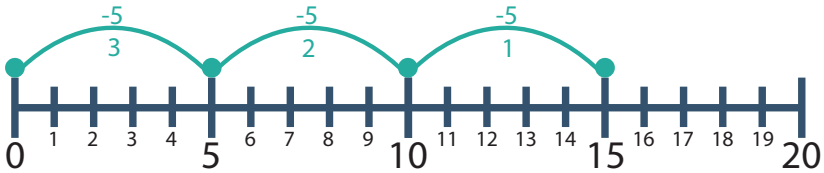

Skip-count (backwards) by the value of the divisor.

3 hops of 5 lands on 0, so $15 \div 5 = 3$.

Repeated Subtraction

$15 - 5 = 10 \rightarrow 10 - 5 = 5 \rightarrow 5 - 5 = 0$

- Write the value of the dividend (in this example, write the number 15).
- Then, subtract the value of the divisor (in this example, subtract 5).
- Continue to subtract the value of the divisor until the difference equals 0.
- The number of times you subtracted the divisor in the repeated subtraction problem equals the answer to the division problem (quotient).

Fact Family

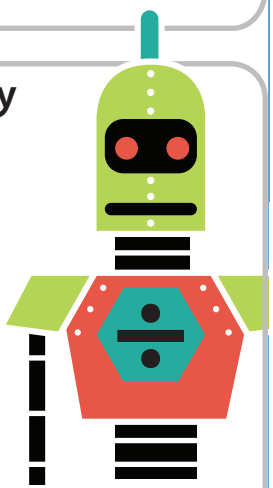

$15 \div 5 = 3$

$15 \div 3 = 5$

$3 \times 5 = 15$

$5 \times 3 = 15$

- A group of multiplication and division facts that share the same three numbers.

Array

- The value of the divisor tells you how many x's to draw in each row of the array.

1 X X X X X
2 X X X X X
3 X X X X X

- In this example, the value of the divisor is 5 and the dividend is 15, so you draw 5 x's in each row until the total number of x's in the array equals 15.
- The total number of rows in the array equals the answer to the division problem (quotient). In this example, since you have three rows of x's, the quotient is 3.

Equal Groups

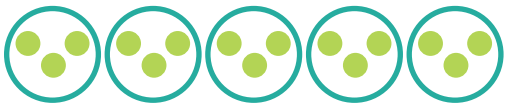

- The value of the divisor equals the number of circles you should draw.
- Once you draw your circles, draw one dot in each circle. Keep drawing one dot in each circle until the total number of dots is equal to the value of the dividend.
- The number of dots in each circle is the answer to the division problem, the quotient.

Division: splitting something into equal groups
Dividend: the larger number that is being split into smaller groups
Divisor: the number of groups that the dividend is being separated into
Quotient: the answer to a division problem

© ThuVienTiengAnh.Com

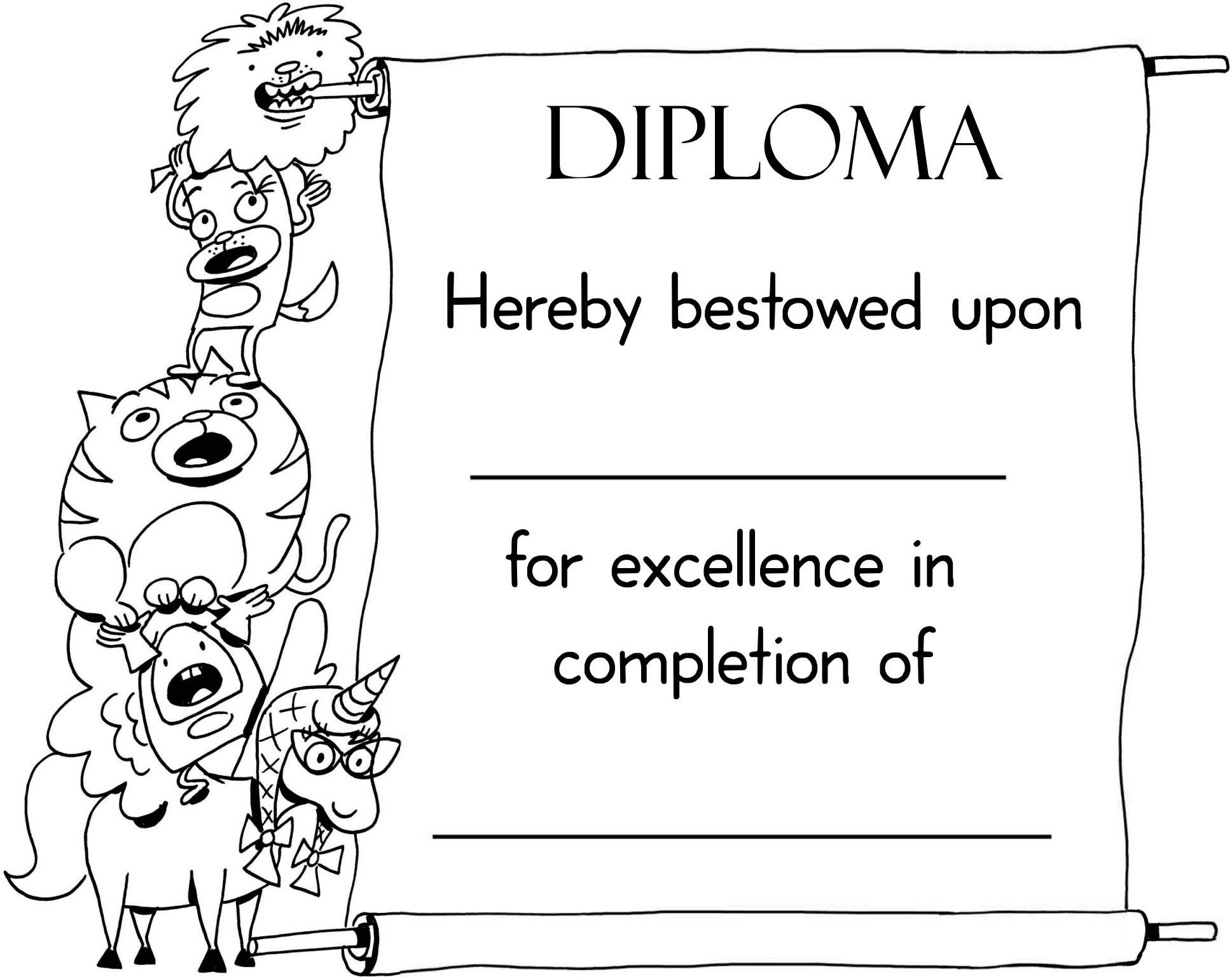

© ThuVienTiengAnh.Com

Answer Sheets

Fundamentals of Division

Division: Find the Total Number of Groups
Division: Find the Total Number of Objects
Division: Equal Groups (Part One)
Division: Equal Groups (Part Two)
Division: Factor Fun
Division: Repeated Subtraction (Part One)
Division: Repeated Subtraction (Part Two)
Division: Arrays for Division (Part One)
Division: Arrays for Division (Part Two)
Division: Hop to the Quotient!
Division: Skip-Count to the Quotient
Division: Dividing Gummy Bears into Equal Groups
Division: Word Problems (Part One)
Division: Word Problems (Part Two)
Division: Make a Match

© ThuVienTiengAnh.Com

Answer Sheet

Division :

Find the Total Number of Groups

Directions: You can also use division to find the total number of groups.

1.

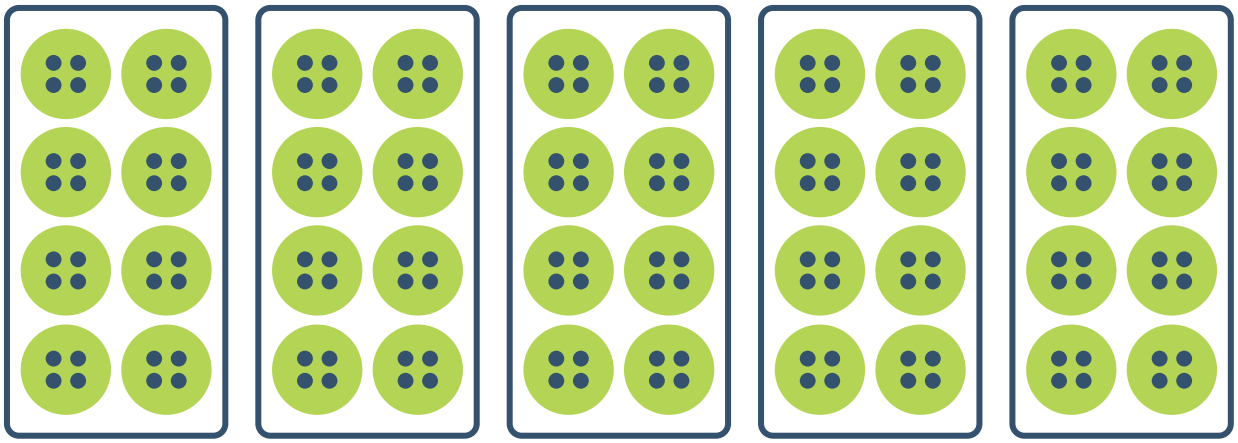

Divide 40 buttons into groups of 8.
   How many groups of button are there?

$40 \div 8 =$ 5

2.

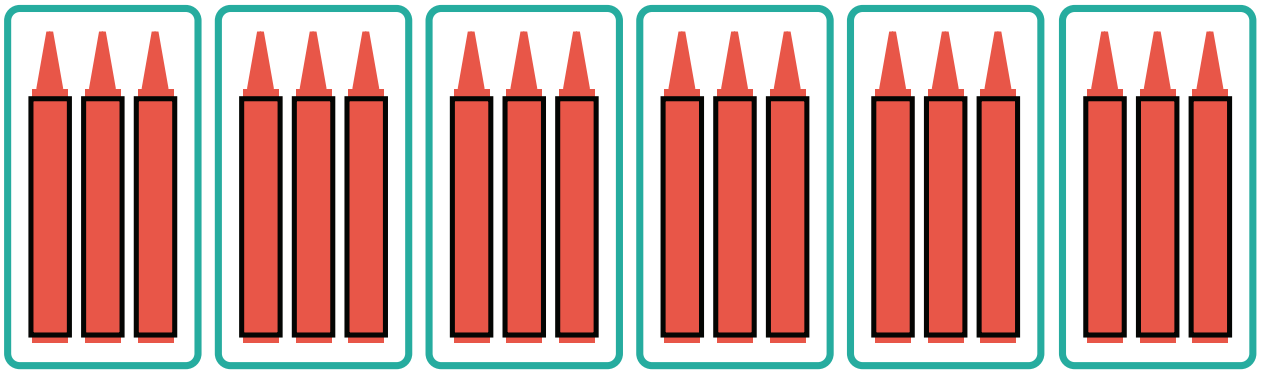

Divide the 18 crayons into groups of 3.
   How many groups of crayons are there?

$18 \div 3 =$ 6

© ThuVienTiengAnh.Com

Answer Sheet

Division :

Find the Total Number of Objects

Directions: You can use division to find the number of objects in each group.

1.

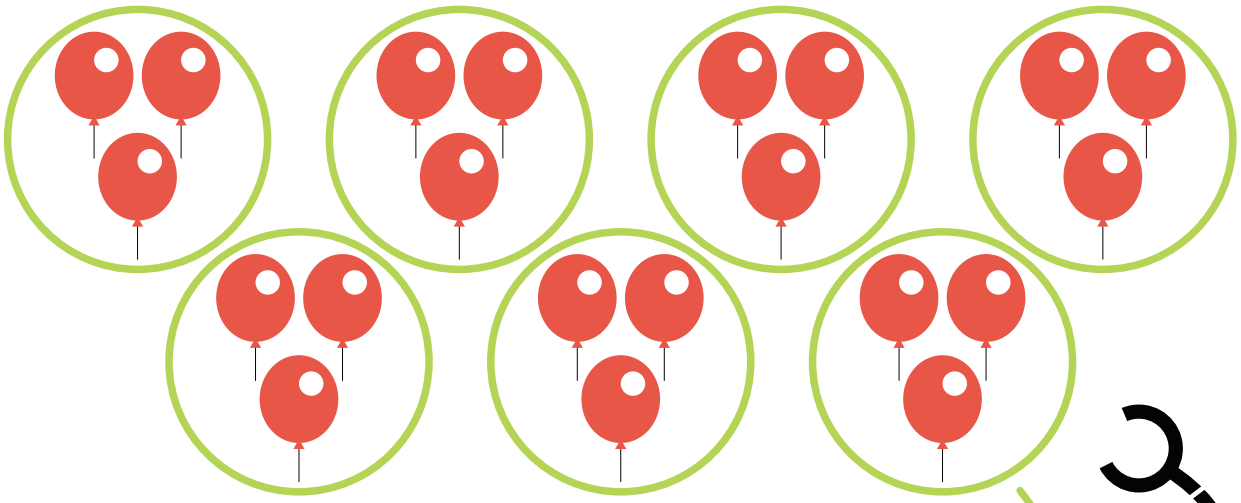

Divide 21 total balloons into 7 equal groups.
   How many balloons are there in each group?

$21 \div 7 =$ 3

2.

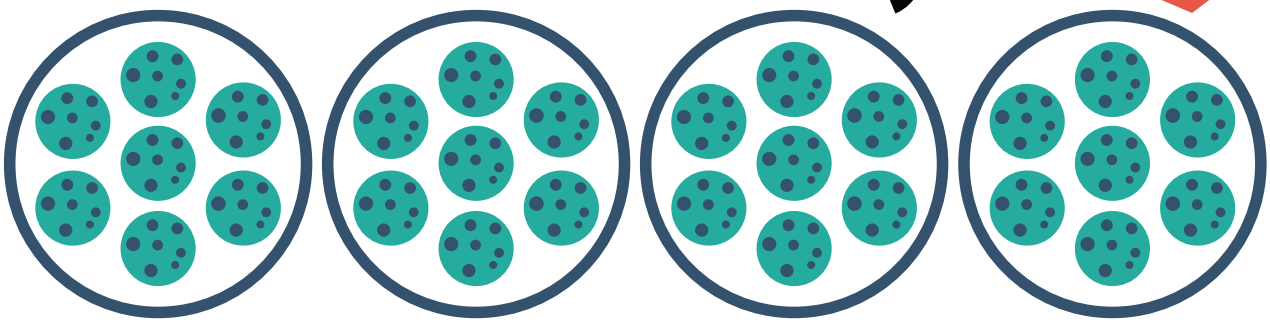

Divide 28 total cookies into 4 equal groups.
   How many balloons are there in each group?

$28 \div 4 =$ 7

© ThuVienTiengAnh.Com

Answer Sheet

Division :

Equal Groups: Division

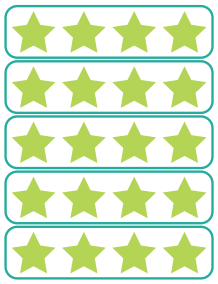

In this drawing there are 5 equal groups of stars with 4 stars in each group. There are a total of 20 stars.

This division sentence shows how the 20 stars are divided into equal groups.

DIVIDEND QUOTIENT

$20 \div 5 = 4$

DIVISOR

Dividend: total number of objects
Divisor: Number of equal groups
Quotient: Number of objects in each group

Directions: Now you try! Write a division sentence to represent each drawing.

1.

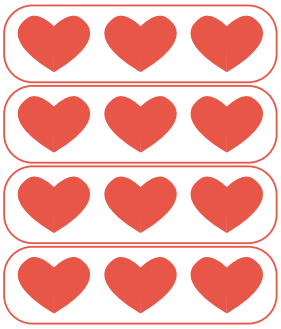

12 ÷ 4 = 3

2.

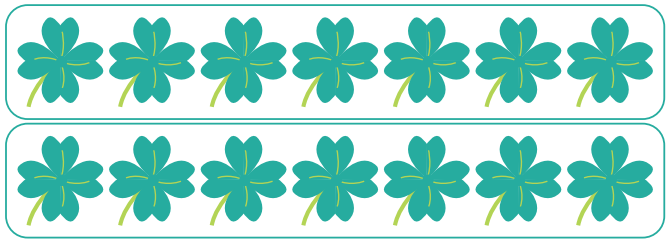

14 ÷ 2 = 7

3.

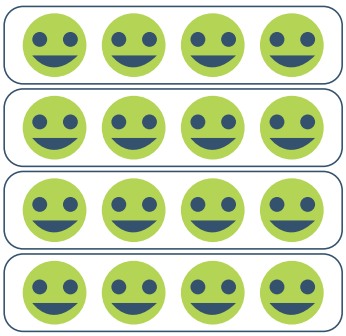

16 ÷ 4 = 4

© ThuVienTiengAnh.Com

Answer Sheet

Division :

Equal Groups: Division 2

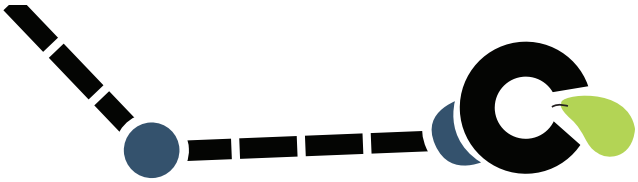

Directions: Make equal groups. Then write a division sentence for each picture and solve.

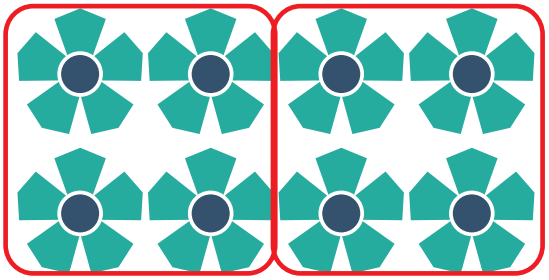

There are 8 flowers. Make groups of 4.

8 ÷ 4 = 2

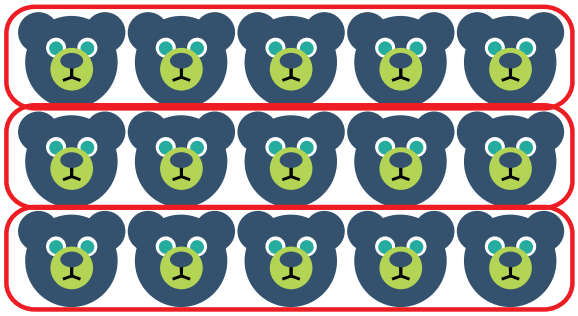

There are 15 bears. Make groups of 3.

15 ÷ 5 = 3

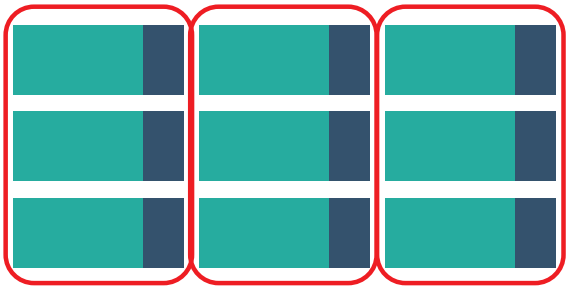

There are 9 bricks. Make groups of 3.

9 ÷ 3 = 3

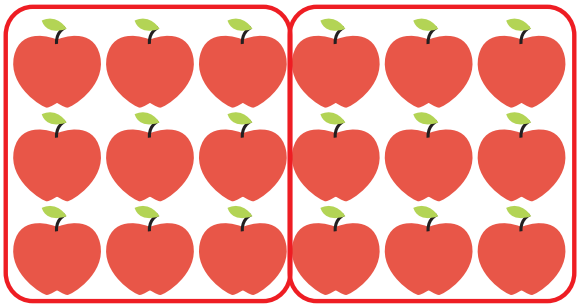

There are 18 apples. Make groups of 2.

18 ÷ 2 = 9

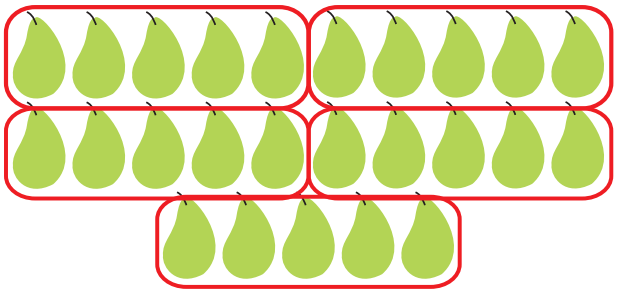

There are 25 pears. Make groups of 5.

25 ÷ 5 = 5

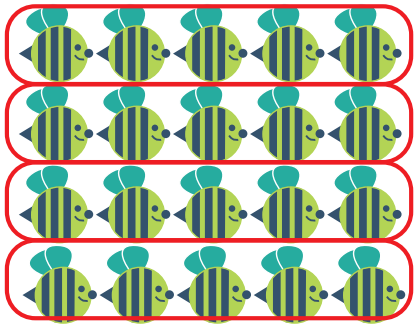

There are 20 bees. Make groups of 4.

20 ÷ 5 = 4

© ThuVienTiengAnh.Com

Answer Sheet

Division :

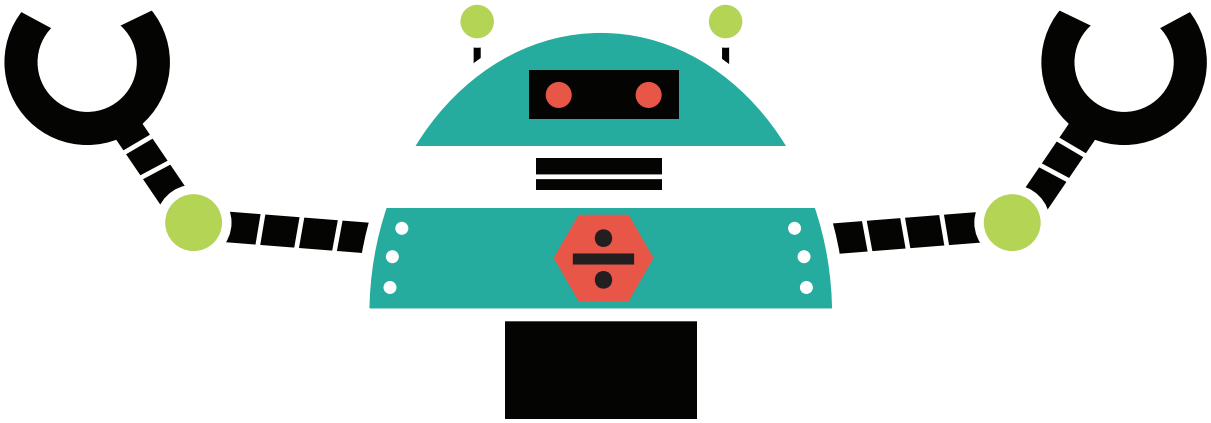

Factor Fun

When you read a division question, ask yourself a multiplication question!

20 ÷ 5 = ?

Ask yourself

5 x ? = 20

Five multiplied by what, equals 20?

30 ÷ 6 = 5 because 6 x 5 = 30

60 ÷ 10 = 6 because 10 x 6 = 60

63 ÷ 9 = 7 because 9 x 7 = 63

49 ÷ 7 = 7 because 7 x 7 = 49

48 ÷ 12 = 4 because 12 x 4 = 48

© ThuVienTiengAnh.Com

Answer Sheet

Division :

Repeated Subtraction

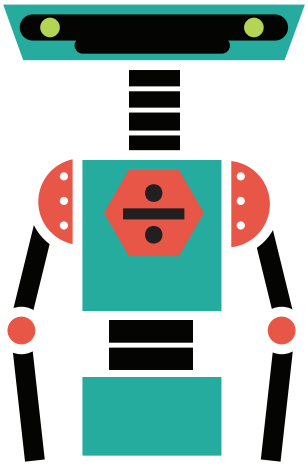

Review the diagram!

DIVIDEND QUOTIENT

$15 \div 5 = 3$

DIVISOR

How to perform repeated subtraction:

- Subtract the divisor from the dividend until you reach zero.
- Count up how many times you subtracted.
- The number of times you subtracted equals the quotient!

Directions: Match the repeated subtraction on the left with the correct division sentence on the right.

$21 \div 7$

$16 \div 8$

$16 \div 4$

$18 \div 6$

$20 \div 5$

20	15	10	5
- 5	- 5	- 5	- 5
15	10	5	0

18	12	6
- 6	- 6	- 6
12	6	0

21	14	7
- 7	- 7	- 7
14	7	0

16	12	8	4
- 4	- 4	- 4	- 4
12	8	4	0

16	8
- 8	- 8
8	0

It's your Turn!
Use repeated subtraction to solve $20 \div 5$.
Show your work in the space provided.
Write the quotient on the answer line:

$20 \div 5 =$ 4

16	12	8	4
-4	-4	-4	-4
12	8	4	0

© ThuVienTiengAnh.Com

Answer Sheet

Division :

Repeated Subtraction 2

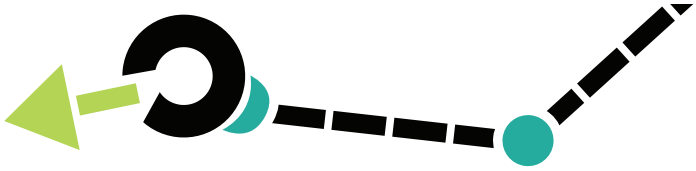

Directions: Represent each division problem with repeated subtraction.

12 ÷ 6 = __

12 - 6 = 6
6 - 6 = 0

15 ÷ 5 = __

15 - 5 = 10
10 - 5 = 5
5 - 5 = 0

24 ÷ 8 = __

24 - 8 = 16
16 - 8 = 8
8 - 8 = 0

18 ÷ 3 = __

18 - 3 = 15
15 - 3 = 12
12 - 3 = 9
9 - 3 = 6
6 - 3 = 3
3 - 3 = 0

30 ÷ 5 = __

30 - 5 = 25
25 - 5 = 20
20 - 5 = 15
15 - 5 = 10
10 - 5 = 5
5 - 5 = 0

27 ÷ 3 = __

27 - 3 = 24
24 - 3 = 21
21 - 3 = 18
18 - 3 = 15
15 - 3 = 12
12 - 3 = 9
9 - 3 = 6
6 - 3 = 3
3 - 3 = 0

What division fact does the repeated subtraction number sentence represent?

12 - 6 - 6

12 ÷ 6 = 2

24 - 8 - 8 - 8

24 ÷ 8 = 3

10 - 5 - 5

10 ÷ 5 = 2

© ThuVienTiengAnh.Com

Answer Sheet

Division :

Arrays for Division

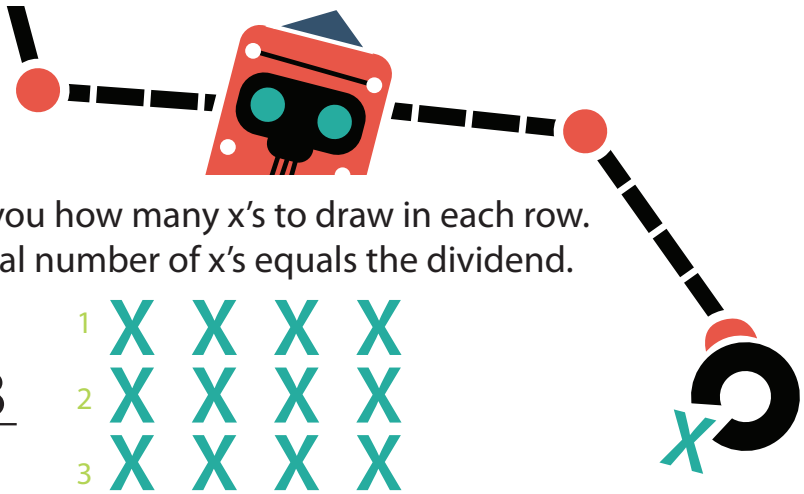

Directions: The divisor tells you how many x's to draw in each row. Draw rows of x's until the total number of x's equals the dividend.

Example: 12 ÷ 4 = 3

1 X X X X
2 X X X X
3 X X X X

Now you try! Draw an array for each division problem and record the quotient on the answer line.

28 ÷ 7 = 4

X X X X X X X
X X X X X X X
X X X X X X X
X X X X X X X

16 ÷ 4 = 4

X X X X
X X X X
X X X X
X X X X

18 ÷ 2 = 9

X X
X X
X X
X X
X X
X X
X X
X X
X X

10 ÷ 5 = 2

X X X X X
X X X X X

12 ÷ 3 = 4

X X X
X X X
X X X
X X X

20 ÷ 5 = 4

X X X X X
X X X X X
X X X X X
X X X X X

What division problems do the arrays represent?

X X X X
X X X X

8 ÷ 4 = 2

X X X X X X
X X X X X X
X X X X X X

18 ÷ 6 = 3

X X
X X
X X
X X
X X
X X
X X

14 ÷ 2 = 7

© ThuVienTiengAnh.Com

Answer Sheet

Division :

Arrays for Division 2

Directions: The divisor tells you how many x's to draw in each row. Draw rows of x's until the total number of x's equals the dividend.

Example: 12 ÷ 4 = 3

1 X X X X
2 X X X X
3 X X X X

Now you try! Draw an array for each division problem and record the quotient on the answer line.

30 ÷ 6 = 5

X X X X X X
X X X X X X
X X X X X X
X X X X X X
X X X X X X

16 ÷ 2 = 8

X X
X X
X X
X X
X X
X X
X X
X X

20 ÷ 10 = 2

X X X X X X X X X X
X X X X X X X X X X

9 ÷ 3 = 3

X X X
X X X
X X X

12 ÷ 4 = 3

X X X X
X X X X
X X X X

11 ÷ 1 = 11

X
X
X
X
X
X
X
X
X
X
X

What division problems do the arrays represent?

X X X X X X X
X X X X X X X
X X X X X X X

21 ÷ 7 = 3

X X X
X X X
X X X
X X X
X X X
X X X

18 ÷ 3 = 6

X X X X X X X
X X X X X X X

14 ÷ 7 = 2

© ThuVienTiengAnh.Com

Answer Sheet

Division :

Hop to the Quotient!

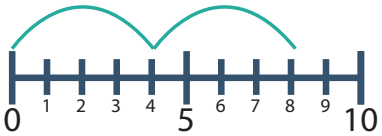

Hoppy the frog hopped down this number line to solve 8 ÷ 4:

Example:

8 ÷ 4 = 2

Directions: Hop down each number line to find the quotient (answer). Write your answer on the blank space.

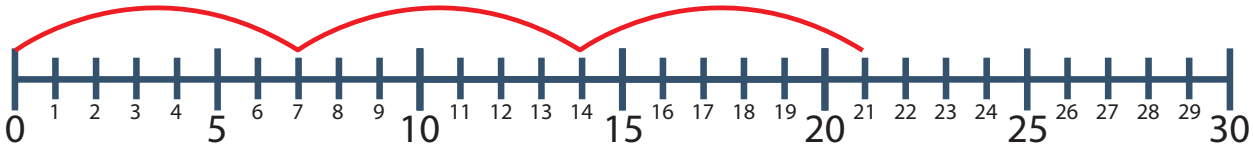

1. 21 ÷ 7 = 3

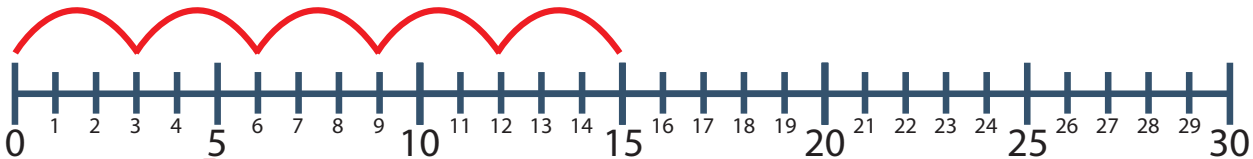

2. 15 ÷ 3 = 5

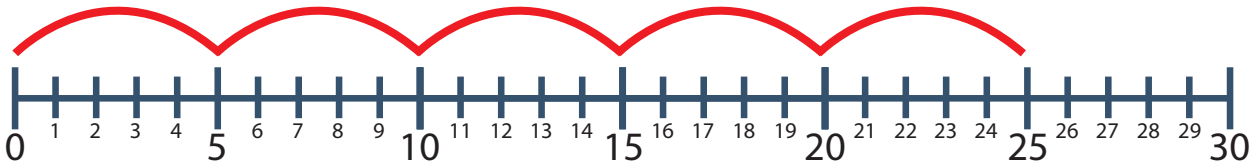

3. 25 ÷ 5 = 5

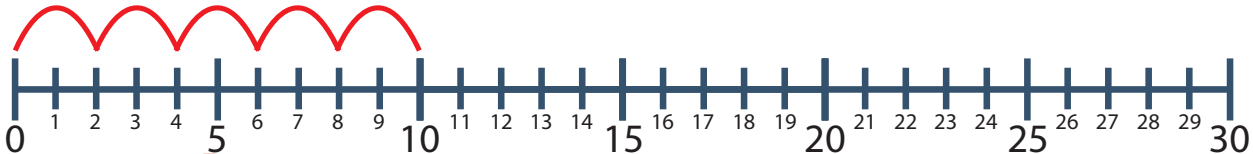

4. 10 ÷ 2 = 5

© ThuVienTiengAnh.Com

Answer Sheet

Division :

Skip-Count to the Quotient

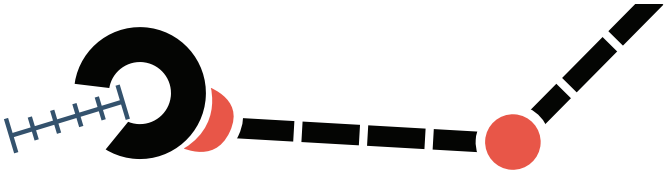

How many times do you skip down the number line to find the quotient?

The divisor tells you how many numbers to count down the number line.

Example:

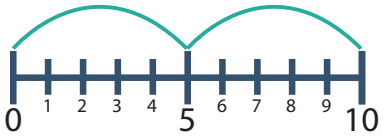

10 ÷ 5 = 2

The divisor is 5, so you skip count by 5's down the number line. Since you hopped down the number line 2 times, the quotient is 2.

1.

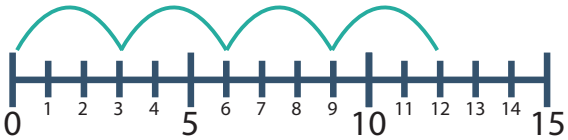

12 ÷ 3 = 4

2.

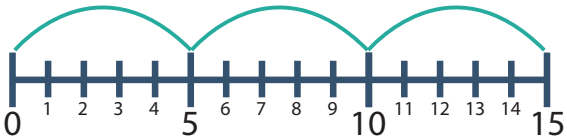

15 ÷ 5 = 3

Match each number line with the correct division sentence.

3.

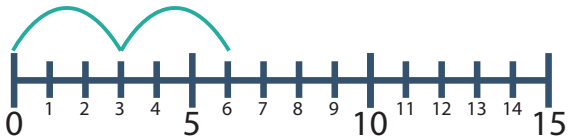

4.

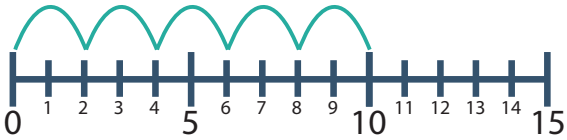

5.

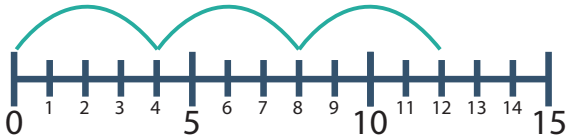

6.

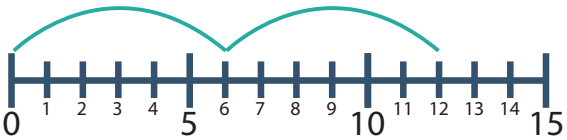

a. 12 ÷ 4 = 3 #5 b. 6 ÷ 3 = 2 #3 c. 10 ÷2 = 5 #4 d. 12 ÷ 2 = 6 #6

7.

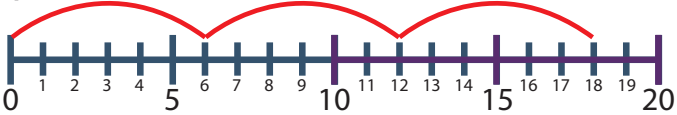

Now you try! Show how you skip count on the number line below.

- First, draw how you hop down the number line.
- Then, write the quotient on the answer line.

18 ÷ 6 = 3

© ThuVienTiengAnh.Com

Answer Sheet

Division :

Dividing Gummy Bears into Equal Groups

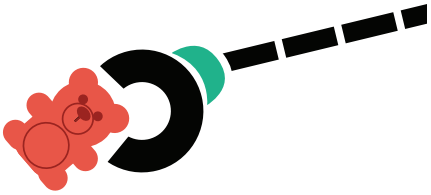

There are 20 gummy bears in Kimmie's candy jar.

Step 1: For each problem below draw a picture to show how 20 gummy bears are divided among the Kimmie's friends. You can use an "x" or other symbol to represent gummy bears in your drawing.

Step 2: Write a division sentence and solve.

Drawing:

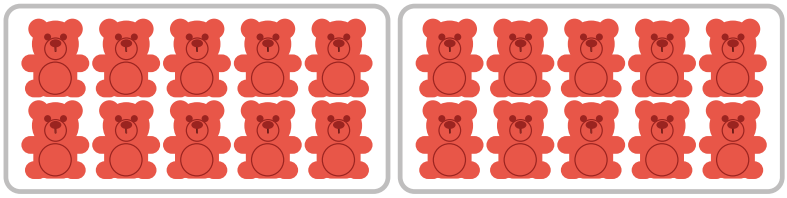

Example: 2 best friends eat the 20 gummy bears.

Division sentence: 20 ÷ 2 = 10

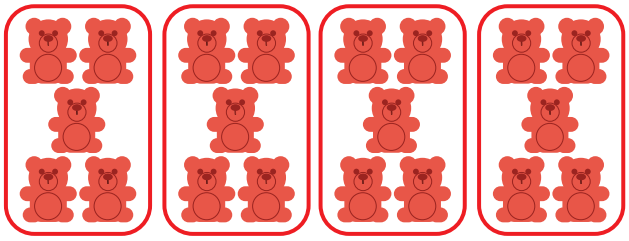

Kimmie's 4 friends eat the 20 gummy bears.

20 ÷ 4 = 5

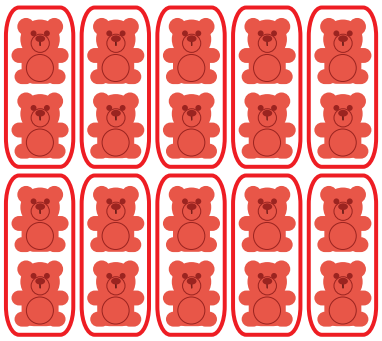

Kimmie's 10 friends eat the 20 gummy bears.

20 ÷ 10 = 2

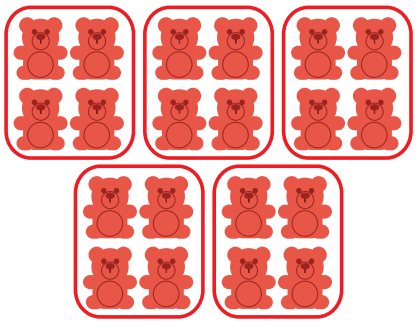

Kimmie's 5 friends eat the 20 gummy bears.

20 ÷ 5 = 4

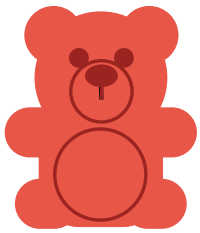

Who ended up eating the most gummy bears?

1. Kimmie's 4 friends.
2. Kimmie's 5 friends.
3. Kimmie's 10 friends.

© ThuVienTiengAnh.Com

Answer Sheet

Division :

Division Word Problems

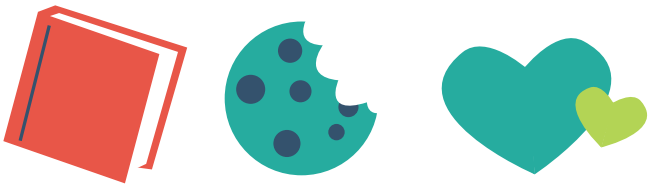

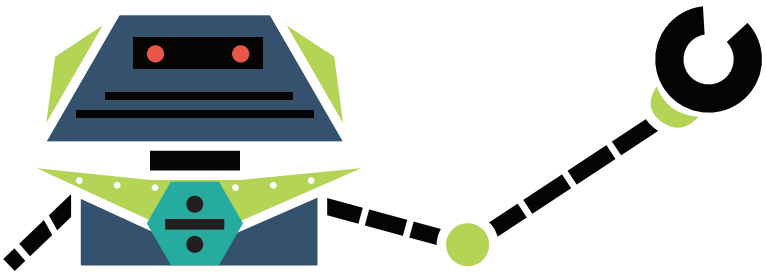

Use one of the following strategies when solving the following word problems:

- Draw an array
- Draw Equal Groups
- Repeated Subtraction
- Multiplication Sentence

Write the strategy you used on the line provided and show your work.

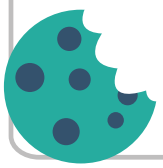

James Has 15 cookies. He wants to divide them and give an equal number to his 3 friends. How many cookies should he give each friend?

15 ÷ 3 = 5

5 cookies

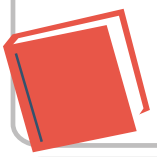

Samantha has 28 books. She wants to divide them and make 4 equal stacks to lend to her friends. How many books should she put in each stack?

28 ÷ 4 = 7

7 books

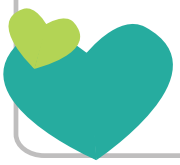

Mary is throwing a party. She has 20 soap hearts and wants to divide them equally into 5 party favor bags. How many soap hearts should she put in each bag?

20 ÷ 5 = 4

4 soap hearts

© ThuVienTiengAnh.Com

Answer Sheet

Division :

Division Word Problems 2

Use one of the following strategies when solving the following word problems:

- Draw an array
- Draw Equal Groups
- Repeated Subtraction
- Multiplication Sentence

Write the strategy you used on the line provided and show your work.

Kenny has 14 juice boxes. He wants to divide them and give an equal number to his 7 friends. How many juice boxes should he give each friend?

14 ÷ 7 = 2

2 juice boxes

Chris has 8 bouncy balls. He wants to divide them and give an equal number to his 8 friends. How many bouncy balls should he give each friend?

8 ÷ 8 = 1

1 bouncy balls

Ada is bringing balloons to the class party. She has 30 balloons and wants to divide them equally among the 10 students in her class. How many balloons should each student get?

30 ÷ 10 = 3

3 balloons

© ThuVienTiengAnh.Com

Answer Sheet

Division :

Make a Match

Directions: Draw a line from the word or phrase on the left side of the page to the phrase that best describes that word or phrase on the right side of the page.

Dividend	Count by the divisor until you get the dividend and then count up your rows.
Quotient	Count backwards by the value of the divisor.
Draw an Array	Subtract the divisor until you reach 0.
Skip Count	The number of groups that the dividend is being separated into.
Repeated Subtraction	The larger number that is being divided into smaller groups.
Divisor	The answer to a division problem.

© ThuVienTiengAnh.Com