DIVIDE
and Conquer

3RD Grade

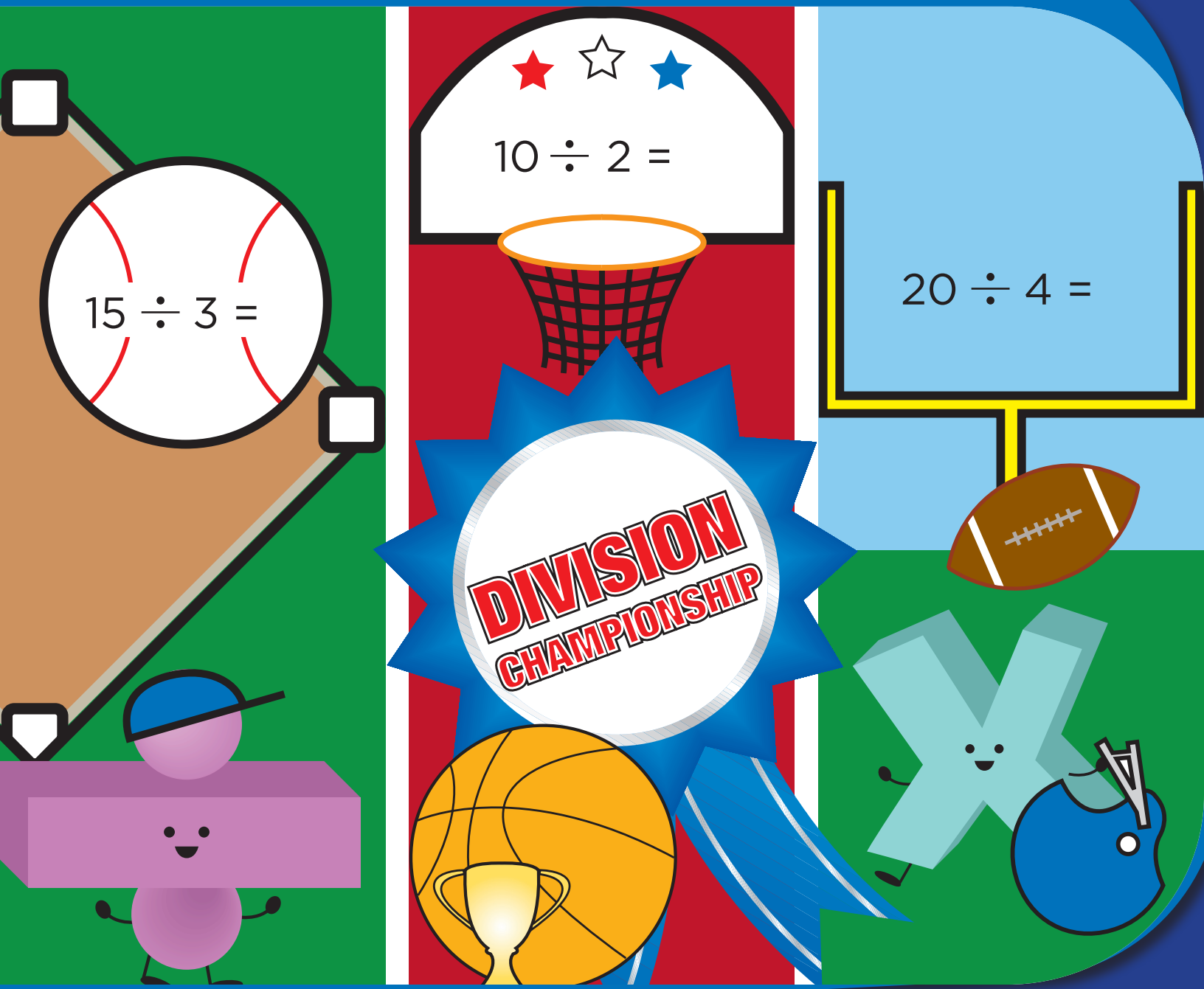

© ThuVienTiengAnh.Com

Table of Contents

Divide and Conquer

Finding the Quotient! *
Baseball Division #1 *
Baseball Division #2 *
Baseball Division #3 *
Baseball Division #4 *
Baseball Division #5 *
Basketball Division #1 *
Basketball Division #2 *
Basketball Division #3 *
Basketball Division #4 *
Basketball Division #5 *
Football Division #1 *
Football Division #2 *
Football Division #3 *
Football Division #4 *
Football Division #5 *
Donut Division *
Snail Division *
Mushroom Math *
Picnicking Signs *
Beach Math *
Let's Be Fair *
Divide 'Em Up *
Math-Go-Round #1
Math-Go-Round #2
Math-Go-Round #3
Math-Go-Round #4

Certificate of Completion
Answer Sheets

** Has an Answer Sheet*

© ThuVienTiengAnh.Com

Finding the Quotient!

Divide to find the **quotient**.

Division is the process of finding how many times one number will fit into another number. Division is the opposite, or inverse, operation of multiplication.

$$12 \div 2 = 6$$

dividend divisor quotient

$$\begin{array}{r} 6 \\ 2\overline{)12} \end{array}$$

quotient

divisor → 2) 12 ← dividend

The number you are dividing is the dividend.
The number you are dividing by is the divisor.
The answer to a division problem is the quotient.

$16 \div 2 =$ 8

$$\begin{array}{r} 8 \\ 2\overline{)16} \end{array}$$

HINT:
Use your multiplication facts to help you find the answer.

$2 \times$? $= 16$

The answer is 8 .

$12 \div 4 =$ ____

$$\begin{array}{r} \_\_ \\ 4\overline{)12} \end{array}$$

$15 \div 3 =$ ____

$$\begin{array}{r} \_\_ \\ 3\overline{)15} \end{array}$$

$9 \div 3 =$ ____

$$\begin{array}{r} \_\_ \\ 3\overline{)9} \end{array}$$

$10 \div 5 =$ ____

$$\begin{array}{r} \_\_ \\ 5\overline{)10} \end{array}$$

© ThuVienTiengAnh.Com

BASEBALL DIVISION #1

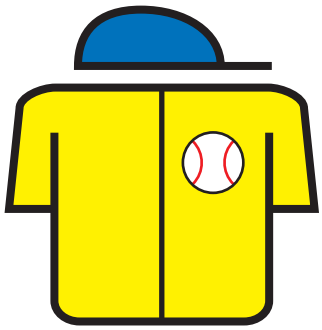

Batter up! Step up to the plate and swing for the fences. Solve the following division problems and you'll be an All-Star!

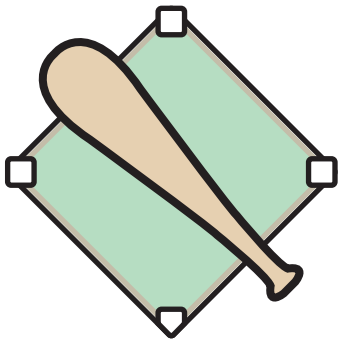

40 ÷ 8 = ___	21 ÷ 7 = ___	18 ÷ 3 = ___	27 ÷ 3 = ___
8 ÷ 4 = ___	44 ÷ 11 = ___	72 ÷ 9 = ___	12 ÷ 6 = ___
10 ÷ 2 = ___	9 ÷ 3 = ___	28 ÷ 7 = ___	8 ÷ 2 = ___

© ThuVienTiengAnh.Com

BASEBALL DIVISION #2

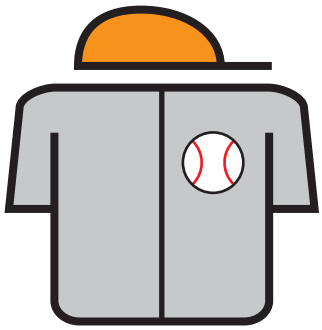

Batter up! Step up to the plate and swing for the fences. Solve the following division problems and you'll be an All-Star!

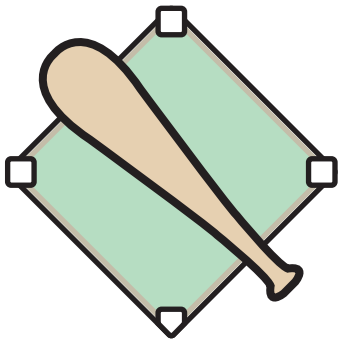

10 ÷ 1 = ___	25 ÷ 5 = ___	48 ÷ 8 = ___	21 ÷ 3 = ___
6 ÷ 3 = ___	36 ÷ 3 = ___	9 ÷ 1 = ___	30 ÷ 5 = ___
12 ÷ 3 = ___	20 ÷ 2 = ___	36 ÷ 9 = ___	9 ÷ 3 = ___

© ThuVienTiengAnh.Com

BASEBALL DIVISION #3

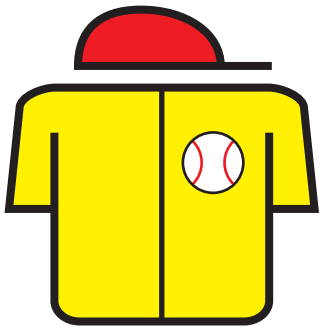

Batter up! Step up to the plate and swing for the fences. Solve the following division problems and you'll be an All-Star!

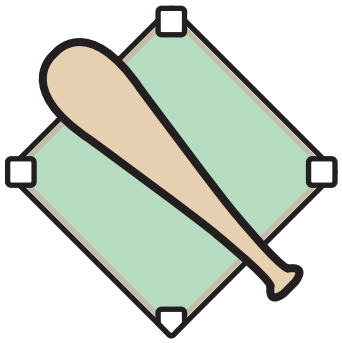

42 ÷ 7 = ___	20 ÷ 4 = ___	18 ÷ 6 = ___	16 ÷ 4 = ___
36 ÷ 6 = ___	24 ÷ 2 = ___	6 ÷ 2 = ___	10 ÷ 5 = ___
24 ÷ 8 = ___	8 ÷ 4 = ___	45 ÷ 9 = ___	7 ÷ 1 = ___

© ThuVienTiengAnh.Com

BASEBALL DIVISION #4

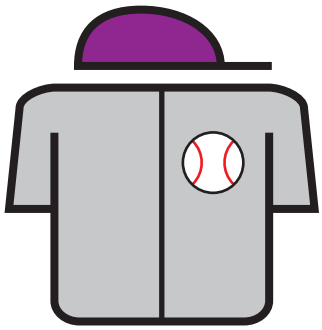

Batter up! Step up to the plate and swing for the fences. Solve the following division problems and you'll be an All-Star!

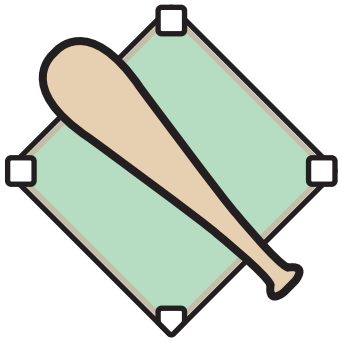

10 ÷ 1 = ___

14 ÷ 7 = ___

18 ÷ 9 = ___

20 ÷ 5 = ___

56 ÷ 8 = ___

16 ÷ 4 = ___

28 ÷ 7 = ___

9 ÷ 9 = ___

12 ÷ 4 = ___

4 ÷ 2 = ___

10 ÷ 5 = ___

30 ÷ 5 = ___

© ThuVienTiengAnh.Com

BASEBALL DIVISION #5

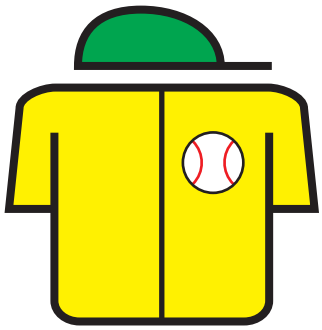

Batter up! Step up to the plate and swing for the fences. Solve the following division problems and you'll be an All-Star!

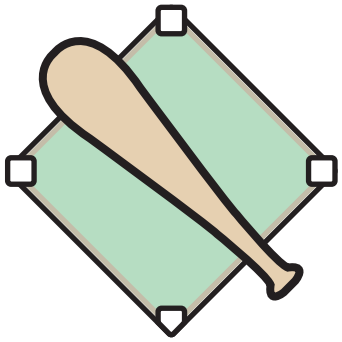

18 ÷ 9 = ___	30 ÷ 3 = ___	16 ÷ 8 = ___	14 ÷ 2 = ___
49 ÷ 7 = ___	15 ÷ 3 = ___	6 ÷ 2 = ___	12 ÷ 3 = ___
6 ÷ 1 = ___	54 ÷ 6 = ___	12 ÷ 6 = ___	28 ÷ 4 = ___

© ThuVienTiengAnh.Com

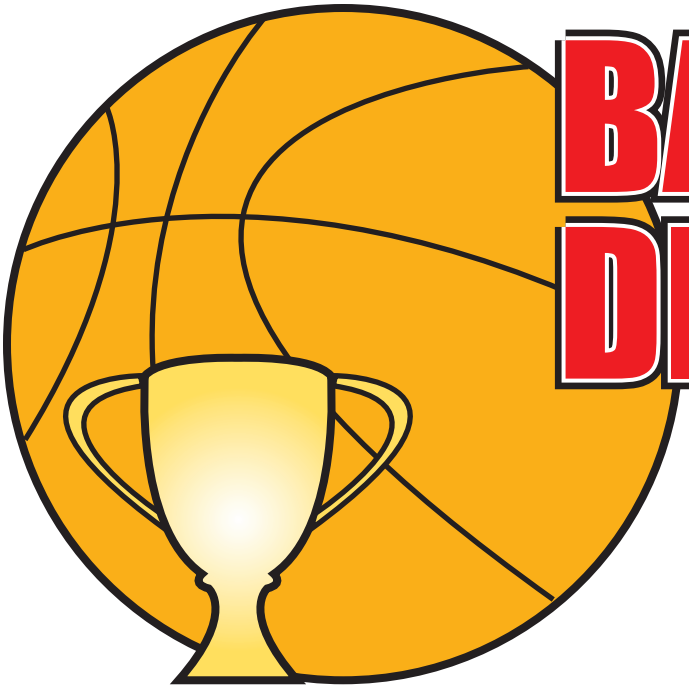

BASKETBALL DIVISION #1

Ready to take the court and run a fast break to learning? Solve the following division problems and you'll be an All-Star!

8 ÷ 8 = ___

20 ÷ 2 = ___

48 ÷ 6 = ___

12 ÷ 6 = ___

15 ÷ 3 = ___

21 ÷ 7 = ___

18 ÷ 3 = ___

14 ÷ 2 = ___

10 ÷ 2 = ___

6 ÷ 1 = ___

20 ÷ 4 = ___

40 ÷ 5 = ___

© ThuVienTiengAnh.Com

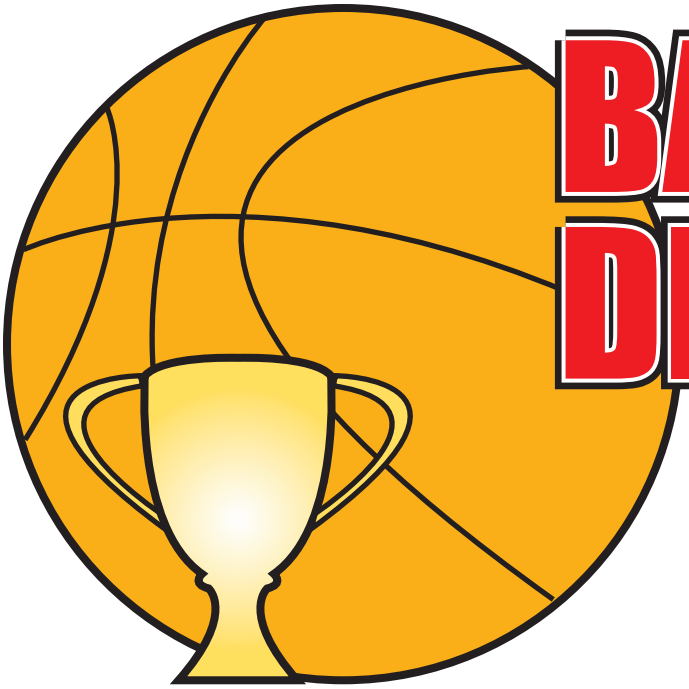

BASKETBALL DIVISION #2

Ready to take the court and run a fast break to learning? Solve the following division problems and you'll be an All-Star!

6 ÷ 3 = ___

10 ÷ 1 = ___

35 ÷ 7 = ___

12 ÷ 6 = ___

27 ÷ 3 = ___

25 ÷ 5 = ___

14 ÷ 7 = ___

21 ÷ 3 = ___

12 ÷ 3 = ___

3 ÷ 1 = ___

48 ÷ 8 = ___

9 ÷ 3 = ___

© ThuVienTiengAnh.Com

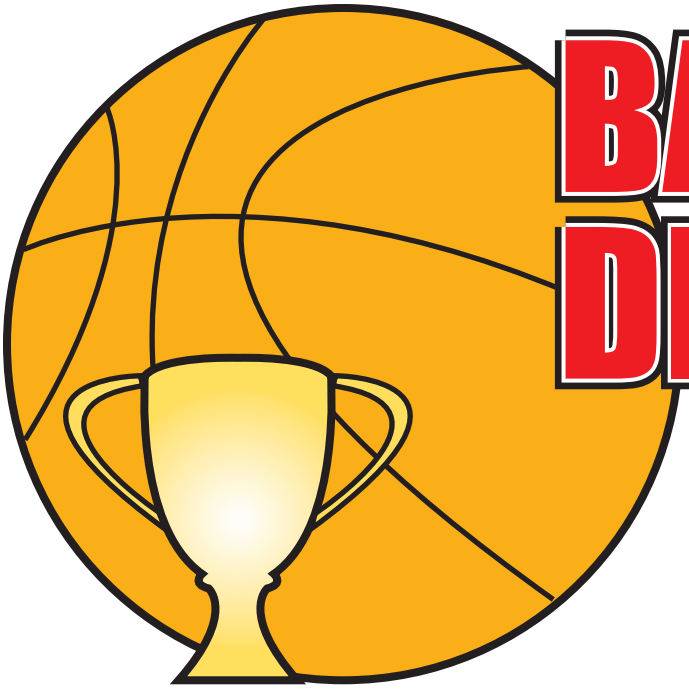

BASKETBALL DIVISION #3

Ready to take the court and run a fast break to learning? Solve the following division problems and you'll be an All-Star!

9 ÷ 3 = ___

16 ÷ 8 = ___

36 ÷ 6 = ___

10 ÷ 2 = ___

36 ÷ 9 = ___

20 ÷ 4 = ___

18 ÷ 6 = ___

42 ÷ 7 = ___

24 ÷ 8 = ___

8 ÷ 4 = ___

40 ÷ 4 = ___

7 ÷ 1 = ___

© ThuVienTiengAnh.Com

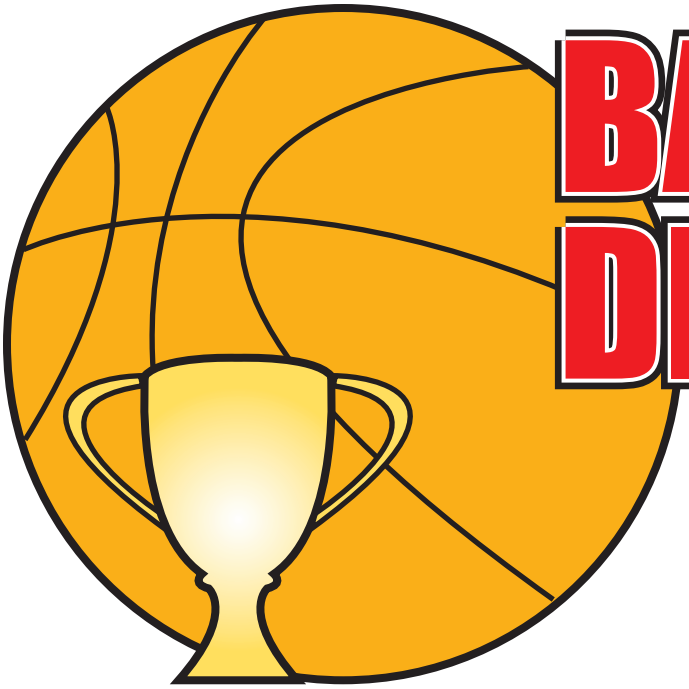

BASKETBALL DIVISION #4

Ready to take the court and run a fast break to learning? Solve the following division problems and you'll be an All-Star!

6 ÷ 3 = ___

16 ÷ 4 = ___

30 ÷ 3 = ___

12 ÷ 6 = ___

22 ÷ 2 = ___

14 ÷ 7 = ___

49 ÷ 7 = ___

35 ÷ 7 = ___

12 ÷ 4 = ___

4 ÷ 2 = ___

10 ÷ 5 = ___

8 ÷ 2 = ___

© ThuVienTiengAnh.Com

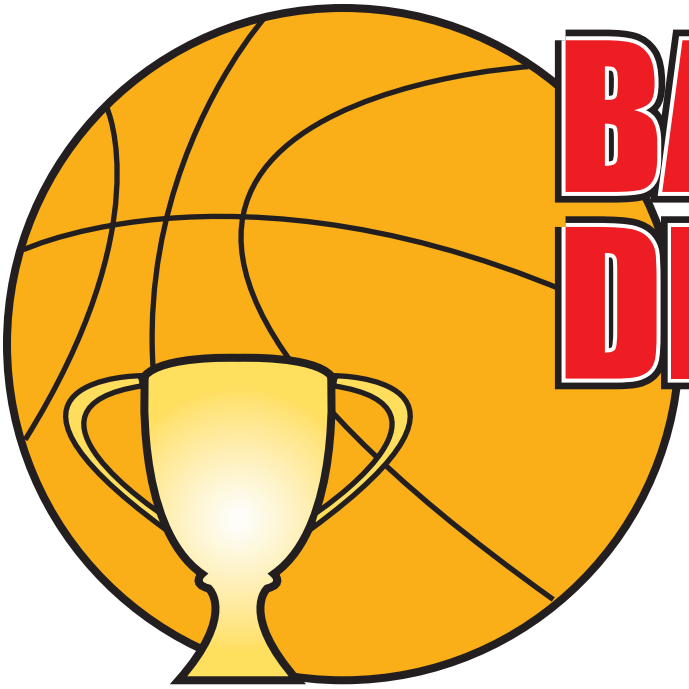

BASKETBALL DIVISION #5

Ready to take the court and run a fast break to learning? Solve the following division problems and you'll be an All-Star!

10 ÷ 1 = ___

15 ÷ 3 = ___

6 ÷ 2 = ___

32 ÷ 8 = ___

18 ÷ 9 = ___

24 ÷ 4 = ___

16 ÷ 8 = ___

14 ÷ 2 = ___

33 ÷ 3 = ___

8 ÷ 2 = ___

12 ÷ 6 = ___

45 ÷ 5 = ___

© ThuVienTiengAnh.Com

FOOTBALL DIVISION #1

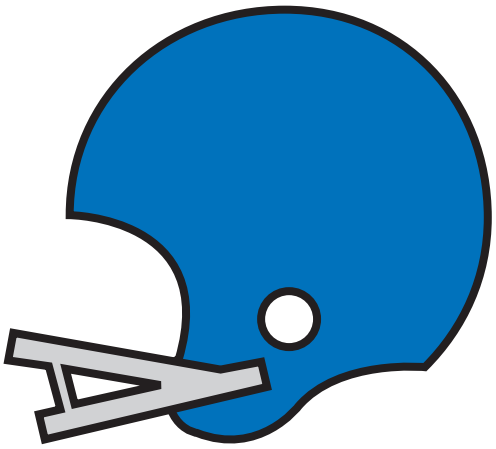

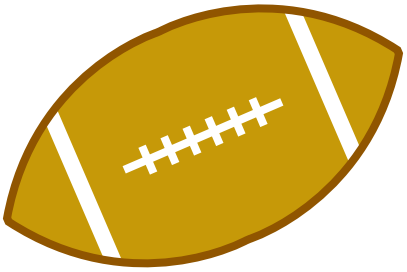

Kick off! Time to take the field and score a touchdown for the home team. Solve the following division problems and you'll be an All-Pro!

10 ÷ 2 = ___

9 ÷ 3 = ___

20 ÷ 4 = ___

8 ÷ 2 = ___

15 ÷ 3 = ___

21 ÷ 7 = ___

18 ÷ 3 = ___

14 ÷ 2 = ___

8 ÷ 4 = ___

16 ÷ 4 = ___

6 ÷ 2 = ___

12 ÷ 6 = ___

© ThuVienTiengAnh.Com

FOOTBALL DIVISION #2

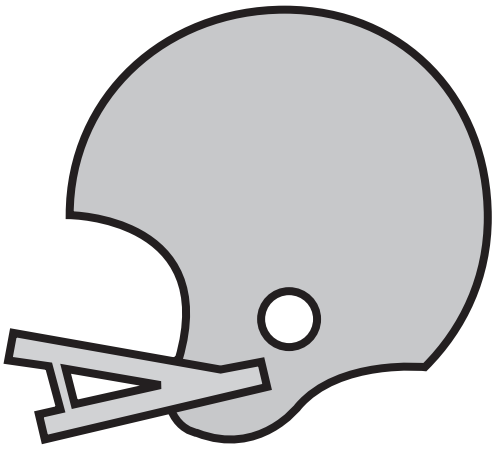

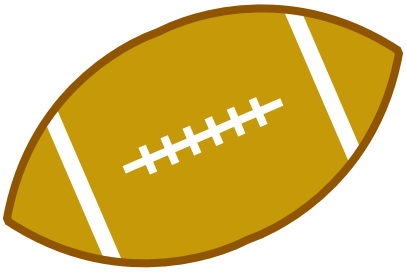

Kick off! Time to take the field and score a touchdown for the home team. Solve the following division problems and you'll be an All-Pro!

12 ÷ 3 = ___

5 ÷ 1 = ___

15 ÷ 5 = ___

9 ÷ 3 = ___

16 ÷ 4 = ___

25 ÷ 5 = ___

14 ÷ 7 = ___

21 ÷ 3 = ___

6 ÷ 3 = ___

10 ÷ 2 = ___

8 ÷ 2 = ___

12 ÷ 6 = ___

© ThuVienTiengAnh.Com

FOOTBALL DIVISION #3

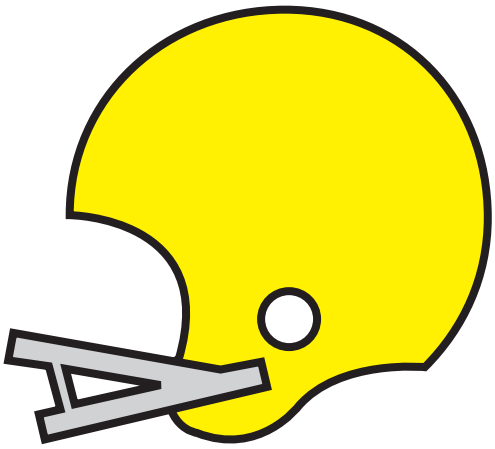

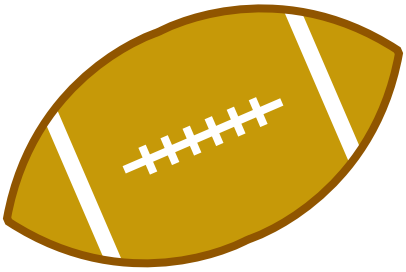

Kick off! Time to take the field and score a touchdown for the home team. Solve the following division problems and you'll be an All-Pro!

24 ÷ 8 = ___

8 ÷ 4 = ___

12 ÷ 4 = ___

7 ÷ 1 = ___

15 ÷ 3 = ___

20 ÷ 4 = ___

18 ÷ 6 = ___

16 ÷ 4 = ___

9 ÷ 3 = ___

16 ÷ 8 = ___

6 ÷ 2 = ___

10 ÷ 5 = ___

© ThuVienTiengAnh.Com

FOOTBALL DIVISION #4

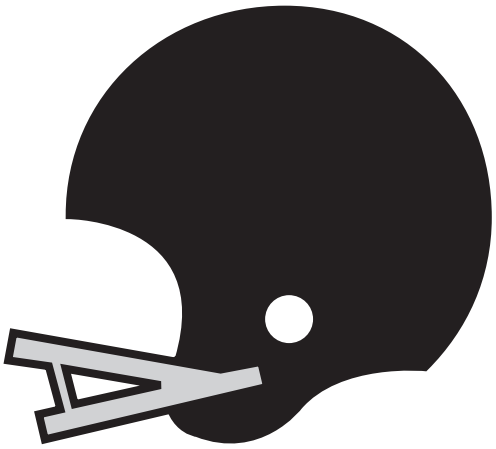

Kick off! Time to take the field and score a touchdown for the home team. Solve the following division problems and you'll be an All-Pro!

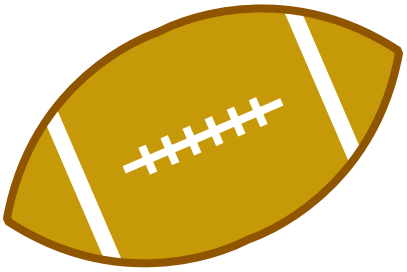

12 ÷ 4 = ___

4 ÷ 2 = ___

10 ÷ 5 = ___

8 ÷ 2 = ___

22 ÷ 2 = ___

14 ÷ 7 = ___

18 ÷ 9 = ___

20 ÷ 5 = ___

6 ÷ 3 = ___

16 ÷ 4 = ___

4 ÷ 1 = ___

12 ÷ 6 = ___

© ThuVienTiengAnh.Com

FOOTBALL DIVISION #5

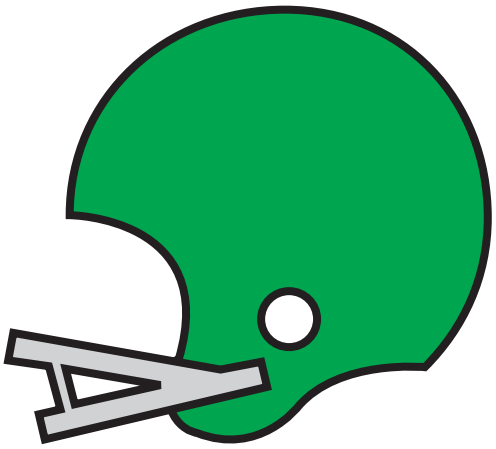

Kick off! Time to take the field and score a touchdown for the home team. Solve the following division problems and you'll be an All-Pro!

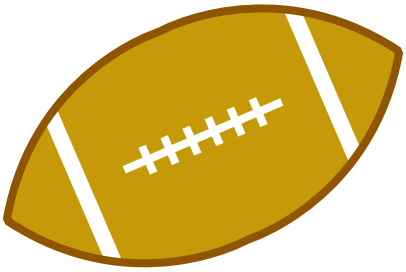

10 ÷ 5 = ___	8 ÷ 2 = ___	12 ÷ 6 = ___	4 ÷ 2 = ___
18 ÷ 9 = ___	24 ÷ 4 = ___	16 ÷ 8 = ___	14 ÷ 2 = ___
9 ÷ 3 = ___	15 ÷ 3 = ___	6 ÷ 2 = ___	12 ÷ 3 = ___

© ThuVienTiengAnh.Com

Donut Division!

Find the **quotient**.

$4\overline{)16}$	$2\overline{)18}$	$9\overline{)27}$	$6\overline{)54}$
$8\overline{)8}$	$3\overline{)21}$	$4\overline{)20}$	$8\overline{)64}$
$2\overline{)10}$	$3\overline{)12}$	$6\overline{)48}$	$7\overline{)28}$
$7\overline{)49}$	$8\overline{)56}$	$6\overline{)24}$	$5\overline{)25}$
$3\overline{)18}$	$9\overline{)63}$	$7\overline{)70}$	$11\overline{)66}$

© ThuVienTiengAnh.Com

Snail Division

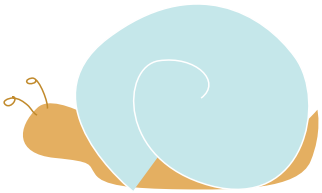

Find the **quotient**.

$3\overline{)9}$	$5\overline{)15}$	$4\overline{)4}$	$2\overline{)14}$
$5\overline{)40}$	$2\overline{)22}$	$3\overline{)18}$	$9\overline{)36}$
$3\overline{)24}$	$7\overline{)21}$	$2\overline{)8}$	$8\overline{)32}$
$4\overline{)16}$	$6\overline{)36}$	$3\overline{)30}$	$4\overline{)12}$
$2\overline{)10}$	$3\overline{)27}$	$1\overline{)5}$	$6\overline{)24}$

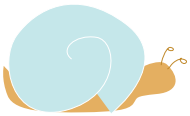

© ThuVienTiengAnh.Com

Mushroom Math

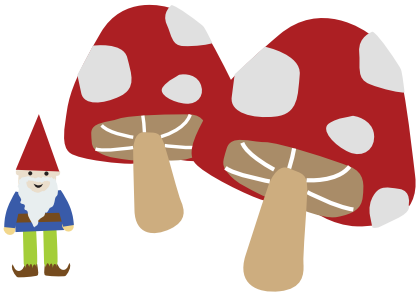

Multiply or divide.

$\square$) 14 (2	5 × 4 =	$\square$) 42 (7	6 × 8 =
$\square$) 72 (8	9 × 4 =	7 × 3 =	$\square$) 15 (3
$\square$) 21 (7	2 × 8 =	$\square$) 24 (6	6 × 6 =
7 × 5 =	$\square$) 64 (8	10 × 2 =	$\square$) 18 (3
62 × 4 =	$\square$) 44 (11	$\square$) 50 (10	33 × 5 =

© ThuVienTiengAnh.Com

Picnicking Signs

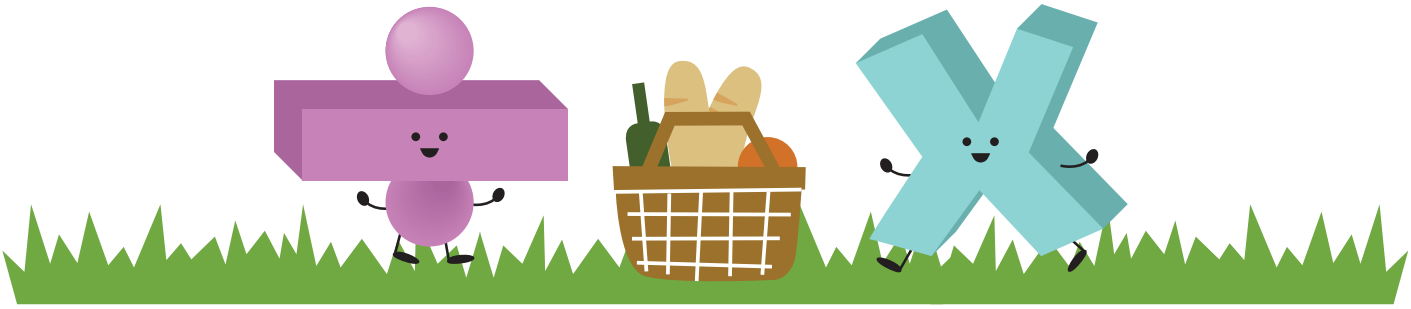

The multiplication and division signs are having a picnic. While they're gone, it's up to you to fill in the missing **multiplication** or **division sign** in each equation.

8	☐	2 = 16	7	☐	9 = 63	40	☐	8 = 5
3	☐	7 = 21	64	☐	8 = 8	56	☐	7 = 8
24	☐	4 = 6	36	☐	4 = 9	30	☐	5 = 6
4	☐	4 = 16	4	☐	5 = 20	6	☐	3 = 18
54	☐	6 = 9	21	☐	7 = 3	5	☐	6 = 30
12	☐	3 = 4	2	☐	9 = 18	49	☐	7 = 7
9	☐	3 = 27	8	☐	4 = 32	2	☐	6 = 12

© ThuVienTiengAnh.Com

Beach Math

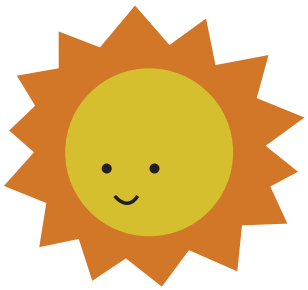

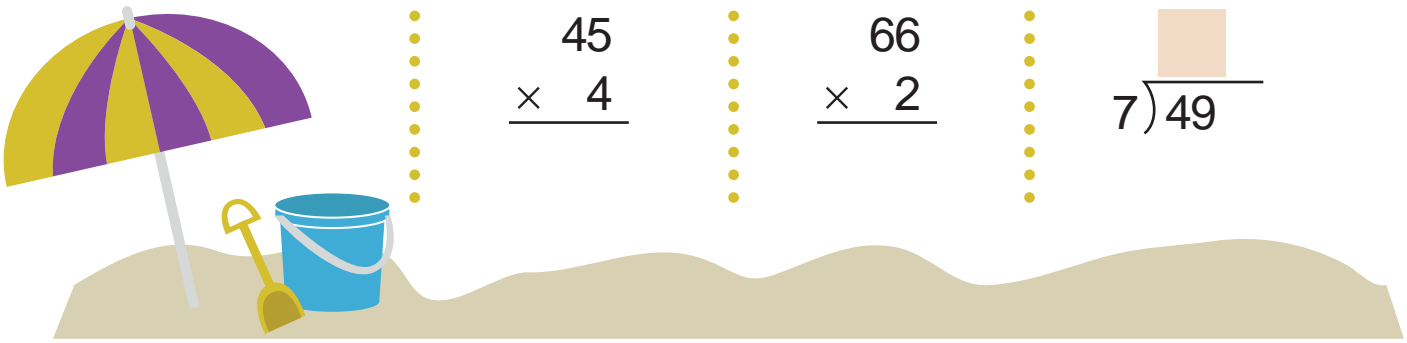

Multiply or divide.

8×3	$4 \overline{)24}$	6×7	$9 \overline{)45}$
$3 \overline{)27}$	9×6	3×4	$5 \overline{)25}$
$9 \overline{)81}$	$3 \overline{)12}$	$7 \overline{)28}$	7×8
2×7	5×5	8×8	$8 \overline{)32}$
	45×4	66×2	$7 \overline{)49}$

© ThuVienTiengAnh.Com

Let's Be Fair

Read each word problem and find the **quotient**.

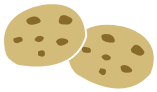

James has 15 cookies.
He wants to divide them and give an equal number to his 3 friends.
How many cookies should he give each friend?

15 ÷ 3 = 5

_____ cookies

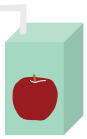

Kenny has 14 juice boxes.
He wants to divide them and give an equal number to his 7 friends.
How many juice boxes should he give each friend?

_____ ÷ _____ = _____

_____ juice boxes

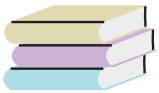

Samantha has 28 books.
She wants to divide them and make 4 equal stacks to lend to her friends. How many books should she put in each stack?

_____ ÷ _____ = _____

_____ books

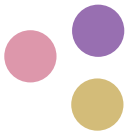

Chris has 8 bouncy balls.
He wants to divide them and give an equal number to his 8 friends.
How many bouncy balls should he give each friend?

_____ ÷ _____ = _____

_____ bouncy balls

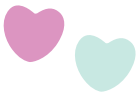

Mary is throwing a party.
She has 20 soap hearts and wants to divide them equally into 5 party favor bags. How many soap hearts should she put in each bag?

_____ ÷ _____ = _____

_____ soap hearts

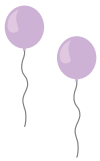

Ada is bringing balloons to the class party. She has 30 balloons and wants to divide them equally among the 10 students in her class. How many balloons should each student get?

_____ ÷ _____ = _____

_____ balloons

© ThuVienTiengAnh.Com

Divide ‘Em Up

Solve each **division word problem**. Show your work!

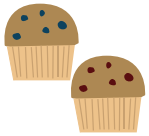

Ms. Bran brought 4 evenly divided boxes of muffins to class. There are 36 muffins altogether. How many muffins are in each box?

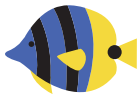

Pookie’s Pet Store has 24 tropical fish. They keep 3 fish in each tank. How many fish tanks are there?

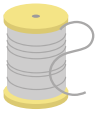

Sally divided her 48 spools of thread evenly into 6 boxes. How many spools of thread did she put in each box?

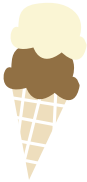

Ivan scooped 16 scoops of ice cream evenly onto 8 cones. How many scoops of ice cream are on each cone?

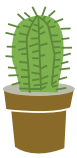

Chris has 28 cactus plants. He keeps his cactus plants in even rows of 7. How many cactus plants are in each row?

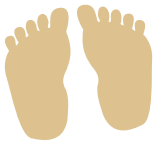

There are 50 toes in the swimming pool. Each person has 10 toes. How many people are in the pool?

© ThuVienTiengAnh.Com

Math-Go-Round

Division | Difficulty: ★☆☆☆

Find a friend and practice your division skills. Find two coins or game pieces and place them on the square labeled **START**. Choose one of the problems to solve and move your game piece clockwise around the board to that problem's answer.

Keep track of the number of corners you go around on each move. For each one, give yourself a point. The player with the most points at the end is the winner.

Keep score with the table below.

	Player 1	Player 2
Round 1		
Round 2		
Round 3		
Round 4		
Round 5		
Round 6		
Round 7		
Round 8		
Total	____	____

START +1 Point	33	23	13	11	+1 Point
24	$2\overline{)46}$	$3\overline{)93}$	$5\overline{)55}$	$2\overline{)28}$	14
31	$4\overline{)48}$	$3\overline{)63}$	$5\overline{)50}$	$3\overline{)39}$	12
41	$2\overline{)48}$	$4\overline{)88}$	$3\overline{)99}$	$2\overline{)82}$	22
20	$3\overline{)96}$	$4\overline{)80}$	$2\overline{)84}$	$2\overline{)68}$	34
+1 Point	21	42	10	32	+1 Point

© ThuVienTiengAnh.Com

Math-Go-Round

Division | Difficulty: ★★☆☆

Find a friend and practice your division skills. Find two coins or game pieces and place them on the square labeled **START**. Choose one of the problems to solve and move your game piece clockwise around the board to that problem's answer.

Keep track of the number of corners you go around on each move. For each one, give yourself a point. The player with the most points at the end is the winner.

Keep score with the table below.

	Player 1	Player 2
Round 1		
Round 2		
Round 3		
Round 4		
Round 5		
Round 6		
Round 7		
Round 8		
Total	____	____

START +1 Point

13	16	14	9	+1 Point
37	$4\overline{)96}$	$5\overline{)65}$	$3\overline{)45}$	$4\overline{)68}$	18
24	$6\overline{)48}$	$5\overline{)70}$	$2\overline{)74}$	$2\overline{)56}$	19
8	$8\overline{)80}$	$4\overline{)72}$	$7\overline{)84}$	$6\overline{)96}$	15
12	$9\overline{)81}$	$2\overline{)58}$	$5\overline{)95}$	$3\overline{)78}$	10
+1 Point	29	17	26	28	+1 Point

© ThuVienTiengAnh.Com

Math-Go-Round

Division | Difficulty: ★★★☆

Find a friend and practice your division skills. Find two coins or game pieces and place them on the square labeled **START**. Choose one of the problems to solve and move your game piece clockwise around the board to that problem's answer.

Keep track of the number of corners you go around on each move. For each one, give yourself a point. The player with the most points at the end is the winner.

Keep score with the table below.

	Player 1	Player 2
Round 1		
Round 2		
Round 3		
Round 4		
Round 5		
Round 6		
Round 7		
Round 8		
Total	____	____

START +1 Point

	37	62	61	73
19	$5\overline{)180}$	$6\overline{)270}$	$9\overline{)171}$	$2\overline{)164}$
36	$3\overline{)186}$	$7\overline{)511}$	$8\overline{)144}$	$7\overline{)245}$
38	$9\overline{)432}$	$6\overline{)222}$	$8\overline{)216}$	$9\overline{)522}$
45	$3\overline{)114}$	$4\overline{)284}$	$7\overline{)364}$	$6\overline{)366}$
	27	52	35	48

+1 Point

+1 Point

+1 Point

© ThuVienTiengAnh.Com

Math-Go-Round

Division | Difficulty: ★★★★

Find a friend and practice your division skills. Find two coins or game pieces and place them on the square labeled **START**. Choose one of the problems to solve and move your game piece clockwise around the board to that problem's answer.

Keep track of the number of corners you go around on each move. For each one, give yourself a point. The player with the most points at the end is the winner.

Keep score with the table below.

	Player 1	Player 2
Round 1		
Round 2		
Round 3		
Round 4		
Round 5		
Round 6		
Round 7		
Round 8		
Total	____	____

START +1 Point	26 R23	35 R3	35 R17	12 R12	+1 Point
53 R11	14)621	21)527	27)962	19)308	16 R14
80 R7	12)967	11)152	34)455	16)270	44 R5
16 R4	25)673	26)324	14)458	15)806	24 R1
32 R10	13)638	32)863	23)553	11)388	13 R9
+1 Point	25 R2	26 R31	48 R1	13 R13	+1 Point

© ThuVienTiengAnh.Com

Great job!

_____

is an ThuVienTiengAnh.Com math superstar

Answer Sheets

Divide and Conquer

Finding the Quotient!
Baseball Division #1
Baseball Division #2
Baseball Division #3
Baseball Division #4
Baseball Division #5
Basketball Division #1
Basketball Division #2
Basketball Division #3
Basketball Division #4
Basketball Division #5
Football Division #1
Football Division #2
Football Division #3
Football Division #4
Football Division #5
Donut Division
Snail Division
Mushroom Math
Picnicking Signs
Beach Math
Let's Be Fair
Divide 'Em Up

© ThuVienTiengAnh.Com

Answer Sheet

Finding the Quotient!

Divide to find the **quotient**.

Division is the process of finding how many times one number will fit into another number. Division is the opposite, or inverse, operation of multiplication.

$12 \div 2 = 6$

dividend divisor quotient

$$\begin{array}{r} 6 \\ 2\overline{)12} \end{array}$$

quotient

divisor → 2) 12 ← dividend

The number you are dividing is the dividend.
The number you are dividing by is the divisor.
The answer to a division problem is the quotient.

$16 \div 2 = 8$ $\quad \begin{array}{r} 8 \\ 2\overline{)16} \end{array}$

HINT:
Use your multiplication facts to help you find the answer.
$2 \times ? = 16$
The answer is 8.

$12 \div 4 = 3$ $\quad \begin{array}{r} 3 \\ 4\overline{)12} \end{array}$

$15 \div 3 = 5$ $\quad \begin{array}{r} 5 \\ 3\overline{)15} \end{array}$

$9 \div 3 = 3$ $\quad \begin{array}{r} 3 \\ 3\overline{)9} \end{array}$

$10 \div 5 = 2$ $\quad \begin{array}{r} 2 \\ 5\overline{)10} \end{array}$

© ThuVienTiengAnh.Com

Answer Sheet

BASEBALL DIVISION #1

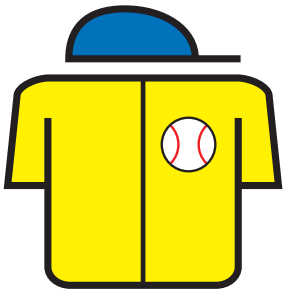

Batter up! Step up to the plate and swing for the fences. Solve the following division problems and you'll be an All-Star!

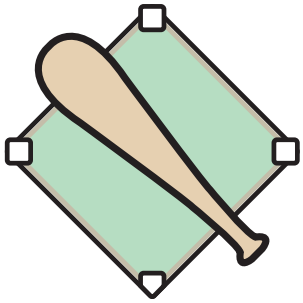

40 ÷ 8 = 5	21 ÷ 7 = 3	18 ÷ 3 = 6	27 ÷ 3 = 9
8 ÷ 4 = 2	44 ÷ 11 = 4	72 ÷ 9 = 8	12 ÷ 6 = 2
10 ÷ 2 = 5	9 ÷ 3 = 3	28 ÷ 7 = 4	8 ÷ 2 = 4

© ThuVienTiengAnh.Com

Answer Sheet

BASEBALL DIVISION #2

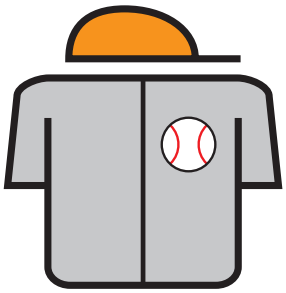

Batter up! Step up to the plate and swing for the fences. Solve the following division problems and you'll be an All-Star!

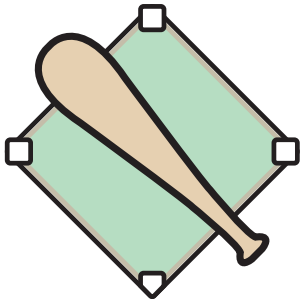

10 ÷ 1 = 10	25 ÷ 5 = 5	48 ÷ 8 = 6	21 ÷ 3 = 7
6 ÷ 3 = 2	36 ÷ 3 = 12	9 ÷ 1 = 9	30 ÷ 5 = 6
12 ÷ 3 = 4	20 ÷ 2 = 10	36 ÷ 9 = 4	9 ÷ 3 = 3

© ThuVienTiengAnh.Com

Answer Sheet

BASEBALL DIVISION #3

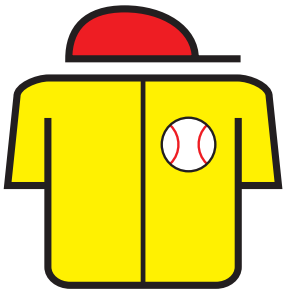

Batter up! Step up to the plate and swing for the fences. Solve the following division problems and you'll be an All-Star!

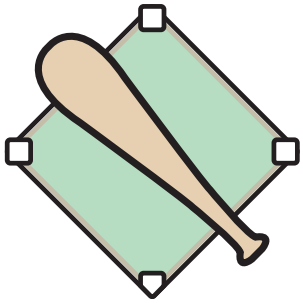

42 ÷ 7 = 6	20 ÷ 4 = 5	18 ÷ 6 = 3	16 ÷ 4 = 4
36 ÷ 6 = 6	24 ÷ 2 = 12	6 ÷ 2 = 3	10 ÷ 5 = 2
24 ÷ 8 = 3	8 ÷ 4 = 2	45 ÷ 9 = 5	7 ÷ 1 = 7

© ThuVienTiengAnh.Com

Answer Sheet

BASEBALL DIVISION #4

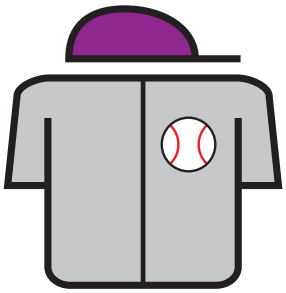

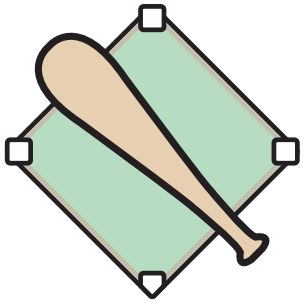

Batter up! Step up to the plate and swing for the fences. Solve the following division problems and you'll be an All-Star!

10 ÷ 1 = 11	14 ÷ 7 = 2	18 ÷ 9 = 2	20 ÷ 5 = 4
56 ÷ 8 = 7	16 ÷ 4 = 4	28 ÷ 7 = 4	9 ÷ 9 = 1
12 ÷ 4 = 3	4 ÷ 2 = 2	10 ÷ 5 = 2	30 ÷ 5 = 6

© ThuVienTiengAnh.Com

Answer Sheet

BASEBALL DIVISION #5

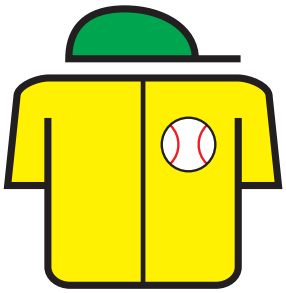

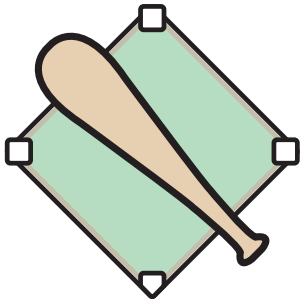

Batter up! Step up to the plate and swing for the fences. Solve the following division problems and you'll be an All-Star!

18 ÷ 9 = 2	30 ÷ 3 = 10	16 ÷ 8 = 2	14 ÷ 2 = 7
49 ÷ 7 = 7	15 ÷ 3 = 5	6 ÷ 2 = 3	12 ÷ 3 = 4
6 ÷ 1 = 6	54 ÷ 6 = 9	12 ÷ 6 = 2	28 ÷ 4 = 7

© ThuVienTiengAnh.Com

Answer Sheet

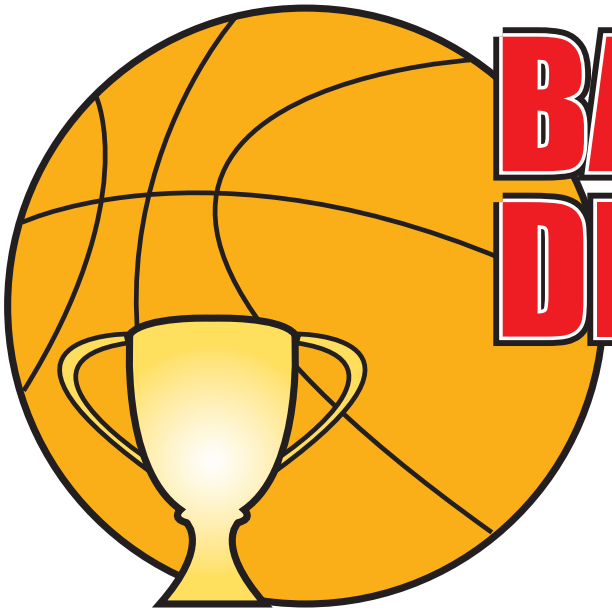

BASKETBALL DIVISION #1

Ready to take the court and run a fast break to learning? Solve the following division problems and you'll be an All-Star!

8 ÷ 8 = 1	20 ÷ 2 = 10	48 ÷ 6 = 8	12 ÷ 6 = 2
15 ÷ 3 = 5	21 ÷ 7 = 3	18 ÷ 3 = 6	14 ÷ 2 = 7
10 ÷ 2 = 5	6 ÷ 1 = 6	20 ÷ 4 = 5	40 ÷ 5 = 8

© ThuVienTiengAnh.Com

Answer Sheet

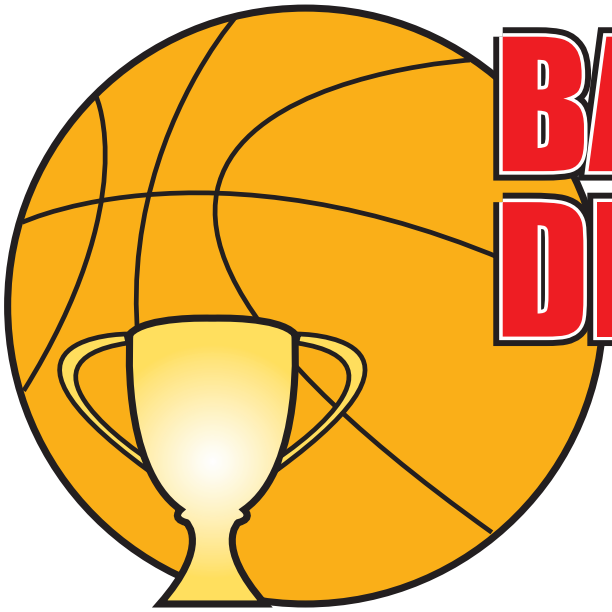

BASKETBALL DIVISION #2

Ready to take the court and run a fast break to learning? Solve the following division problems and you'll be an All-Star!

6 ÷ 3 = 2	10 ÷ 1 = 10	35 ÷ 7 = 5	12 ÷ 6 = 2
27 ÷ 3 = 9	25 ÷ 5 = 5	14 ÷ 7 = 2	21 ÷ 3 = 7
12 ÷ 3 = 4	3 ÷ 1 = 3	48 ÷ 8 = 6	9 ÷ 3 = 3

© ThuVienTiengAnh.Com

Answer Sheet

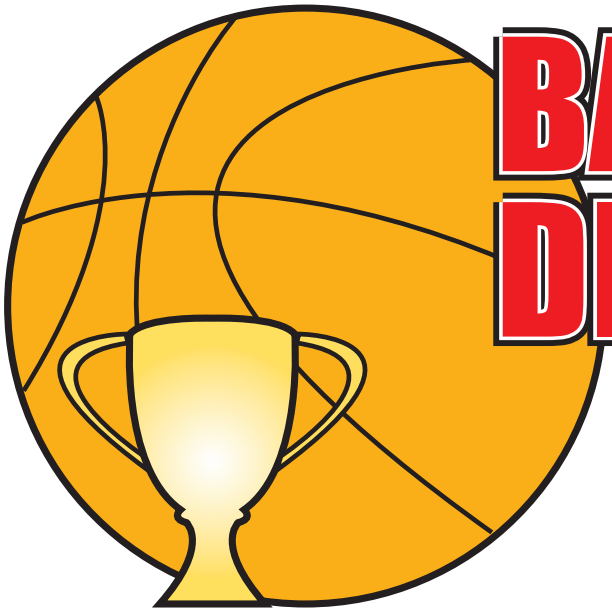

BASKETBALL DIVISION #3

Ready to take the court and run a fast break to learning? Solve the following division problems and you'll be an All-Star!

9 ÷ 3 = 3	16 ÷ 8 = 2	36 ÷ 6 = 6	10 ÷ 2 = 5
36 ÷ 9 = 4	20 ÷ 4 = 5	18 ÷ 6 = 2	42 ÷ 7 = 6
24 ÷ 8 = 3	8 ÷ 4 = 2	40 ÷ 4 = 10	7 ÷ 1 = 7

© ThuVienTiengAnh.Com

Answer Sheet

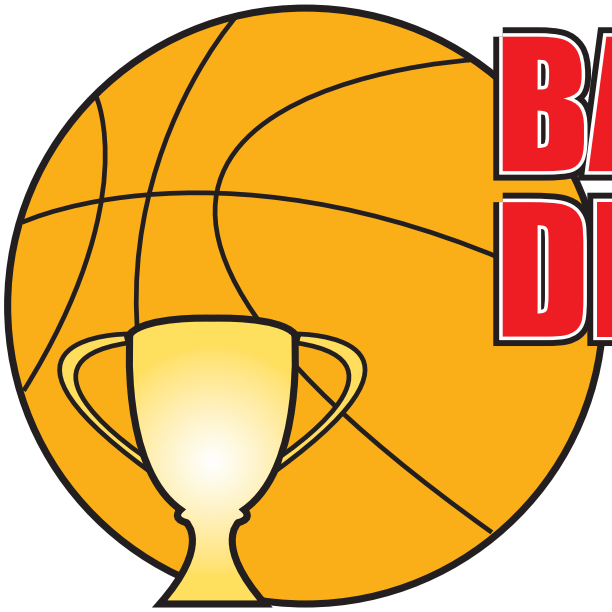

BASKETBALL DIVISION #4

Ready to take the court and run a fast break to learning? Solve the following division problems and you'll be an All-Star!

6 ÷ 3 = 2	16 ÷ 4 = 4	30 ÷ 3 = 10	12 ÷ 6 = 2
22 ÷ 2 = 11	14 ÷ 7 = 2	49 ÷ 7 = 7	35 ÷ 7 = 5
12 ÷ 4 = 3	4 ÷ 2 = 2	10 ÷ 5 = 2	8 ÷ 2 = 4

© ThuVienTiengAnh.Com

Answer Sheet

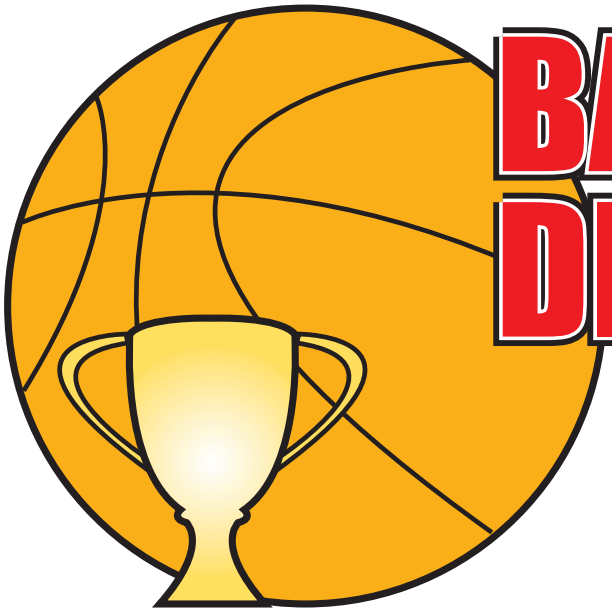

BASKETBALL DIVISION #5

Ready to take the court and run a fast break to learning? Solve the following division problems and you'll be an All-Star!

10 ÷ 1 = 10	15 ÷ 3 = 5	6 ÷ 2 = 3	32 ÷ 8 = 4
18 ÷ 9 = 2	24 ÷ 4 = 6	16 ÷ 8 = 2	14 ÷ 2 = 7
33 ÷ 3 = 11	8 ÷ 2 = 4	12 ÷ 6 = 2	45 ÷ 5 = 9

© ThuVienTiengAnh.Com

Answer Sheet

FOOTBALL DIVISION #1

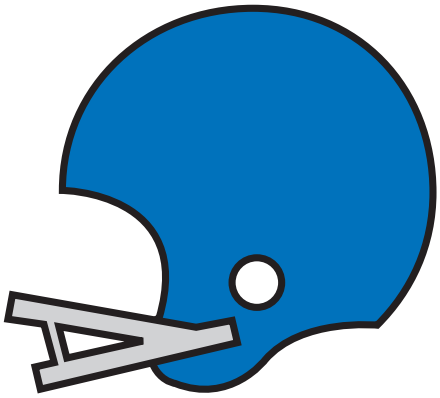

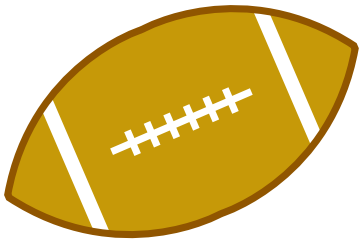

Kick off! Time to take the field and score a touchdown for the home team. Solve the following division problems and you'll be an All-Pro!

10 ÷ 2 = 5

9 ÷ 3 = 3

20 ÷ 4 = 5

8 ÷ 2 = 4

15 ÷ 3 = 5

21 ÷ 7 = 3

18 ÷ 3 = 6

14 ÷ 2 = 7

8 ÷ 4 = 2

16 ÷ 4 = 4

6 ÷ 2 = 3

12 ÷ 6 = 3

© ThuVienTiengAnh.Com

Answer Sheet

FOOTBALL DIVISION #2

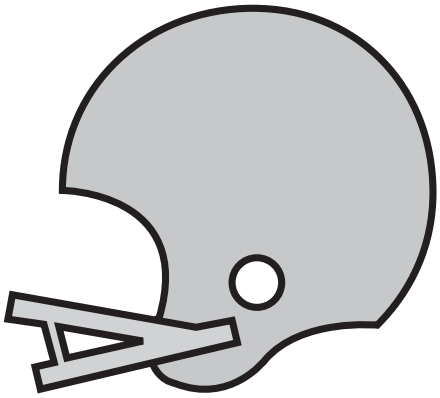

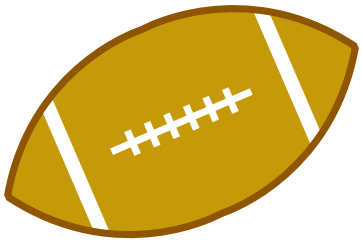

Kick off! Time to take the field and score a touchdown for the home team. Solve the following division problems and you'll be an All-Pro!

12 ÷ 3 = 4	5 ÷ 1 = 5	15 ÷ 5 = 3	9 ÷ 3 = 3
16 ÷ 4 = 4	25 ÷ 5 = 5	14 ÷ 7 = 2	21 ÷ 3 = 7
6 ÷ 3 = 3	10 ÷ 2 = 5	8 ÷ 2 = 4	12 ÷ 6 = 2

© ThuVienTiengAnh.Com

Answer Sheet

FOOTBALL DIVISION #3

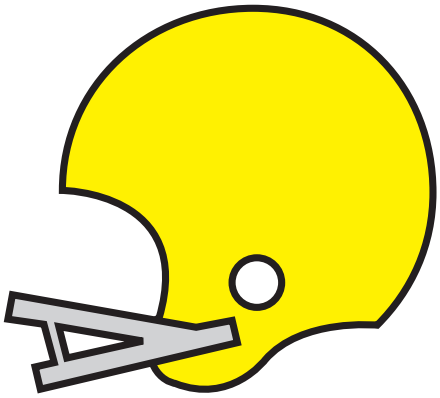

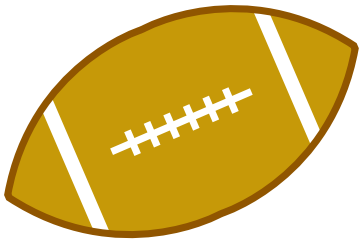

Kick off! Time to take the field and score a touchdown for the home team. Solve the following division problems and you'll be an All-Pro!

24 ÷ 8 = 3	8 ÷ 4 = 2	12 ÷ 4 = 3	7 ÷ 1 = 7
15 ÷ 3 = 5	20 ÷ 4 = 5	18 ÷ 6 = 2	16 ÷ 4 = 4
9 ÷ 3 = 3	16 ÷ 8 = 2	6 ÷ 2 = 3	10 ÷ 5 = 2

© ThuVienTiengAnh.Com

Answer Sheet

FOOTBALL DIVISION #4

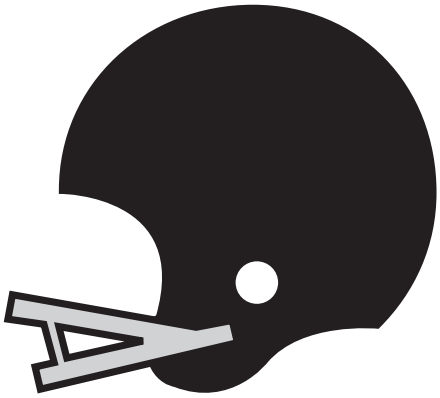

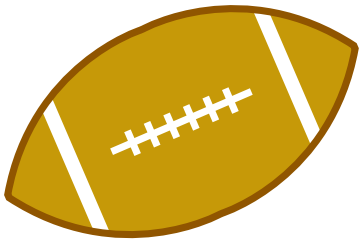

Kick off! Time to take the field and score a touchdown for the home team. Solve the following division problems and you'll be an All-Pro!

12 ÷ 4 = 3	4 ÷ 2 = 2	10 ÷ 5 = 2	8 ÷ 2 = 4
22 ÷ 2 = 11	14 ÷ 7 = 2	18 ÷ 9 = 2	20 ÷ 5 = 4
6 ÷ 3 = 2	16 ÷ 4 = 4	4 ÷ 1 = 4	12 ÷ 6 = 2

© ThuVienTiengAnh.Com

Answer Sheet

FOOTBALL DIVISION #5

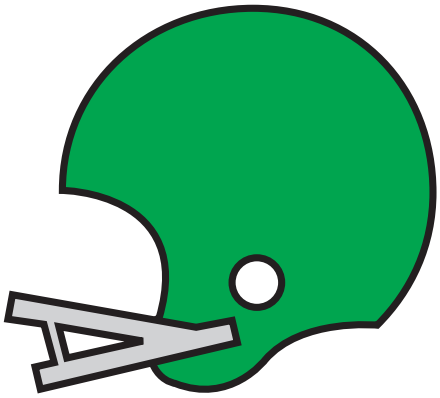

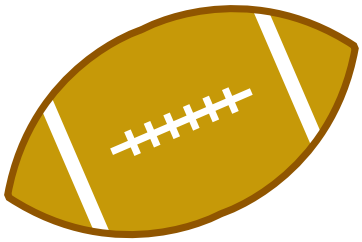

Kick off! Time to take the field and score a touchdown for the home team. Solve the following division problems and you'll be an All-Pro!

10 ÷ 5 = 2	8 ÷ 2 = 4	12 ÷ 6 = 2	4 ÷ 2 = 2
18 ÷ 9 = 2	24 ÷ 4 = 6	16 ÷ 8 = 2	14 ÷ 2 = 7
9 ÷ 3 = 3	15 ÷ 3 = 5	6 ÷ 2 = 3	12 ÷ 3 = 4

© ThuVienTiengAnh.Com

Answer Sheet

Donut Division!

Find the **quotient**.

4) 16	9) 18	3) 27	9) 54
1) 8	7) 21	5) 20	8) 64
5) 10	4) 12	8) 48	4) 28
7) 49	7) 56	4) 24	5) 25
6) 18	7) 63	10) 70	6) 66

© ThuVienTiengAnh.Com

Answer Sheet

Snail Division

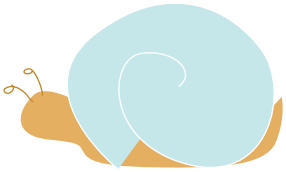

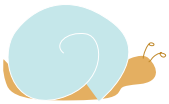

Find the **quotient**.

3) 9 = **3**	5) 15 = **3**	4) 4 = **1**	2) 14 = **7**
5) 40 = **8**	2) 22 = **1**	3) 18 = **6**	9) 36 = **4**
3) 24 = **8**	7) 21 = **3**	2) 8 = **4**	8) 32 = **4**
4) 16 = **4**	6) 36 = **6**	3) 30 = **1**	4) 12 = **3**
2) 10 = **5**	3) 27 = **9**	1) 5 = **5**	6) 24 = **4**

© ThuVienTiengAnh.Com

Answer Sheet

Mushroom Math

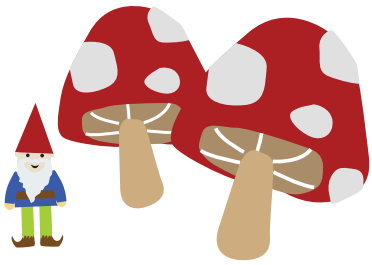

Multiply or divide.

7 2)14	5 × 4 20	6 7)42	6 × 8 48
9 8)72	9 × 4 36	7 × 3 21	5 3)15
3 7)21	2 × 8 16	4 6)24	6 × 6 36
7 × 5 35	8 8)64	10 × 2 20	6 3)18
62 × 4 248	4 11)44	5 10)50	33 × 5 165

© ThuVienTiengAnh.Com

Answer Sheet

Picnicking Signs

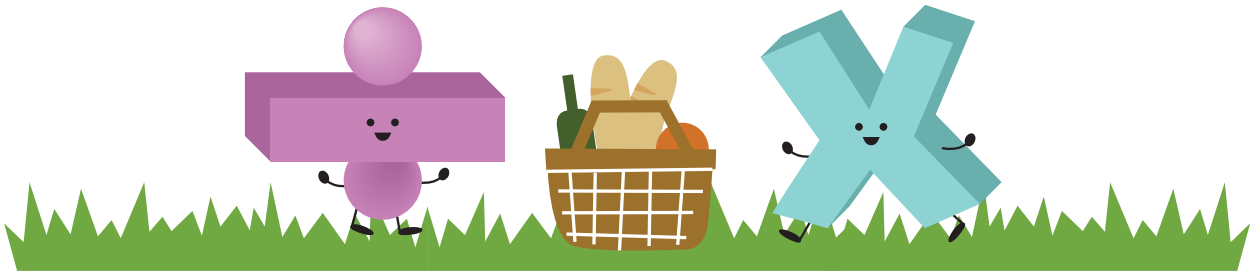

The multiplication and division signs are having a picnic. While they're gone, it's up to you to fill in the missing **multiplication** or **division sign** in each equation.

8 × 2 = 16	7 × 9 = 63	40 ÷ 8 = 5
3 × 7 = 21	64 ÷ 8 = 8	56 ÷ 7 = 8
24 ÷ 4 = 6	36 ÷ 4 = 9	30 ÷ 5 = 6
4 × 4 = 16	4 × 5 = 20	6 × 3 = 18
54 ÷ 6 = 9	21 ÷ 7 = 3	5 × 6 = 30
12 ÷ 3 = 4	2 × 9 = 18	49 ÷ 7 = 7
9 × 3 = 27	8 × 4 = 32	2 × 6 = 12

© ThuVienTiengAnh.Com

Answer Sheet

Beach Math

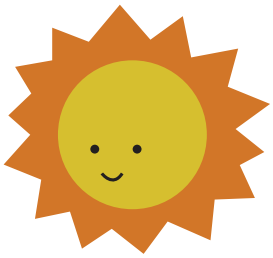

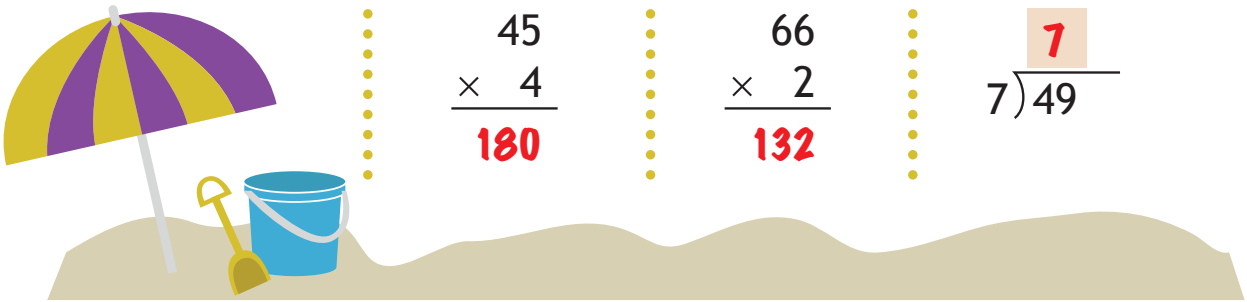

Multiply or divide.

$8 \times 3 = 24$	$4\overline{)24} = 6$	$6 \times 7 = 42$	$9\overline{)45} = 5$
$3\overline{)27} = 9$	$9 \times 6 = 54$	$3 \times 4 = 12$	$5\overline{)25} = 5$
$9\overline{)81} = 9$	$3\overline{)12} = 4$	$7\overline{)28} = 4$	$7 \times 8 = 56$
$2 \times 7 = 14$	$5 \times 5 = 25$	$8 \times 8 = 64$	$8\overline{)32} = 4$
	$45 \times 4 = 180$	$66 \times 2 = 132$	$7\overline{)49} = 7$

© ThuVienTiengAnh.Com

Answer Sheet

Let's Be Fair

Read each word problem and find the **quotient**.

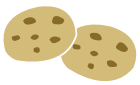

James has 15 cookies.
He wants to divide them and give an equal number to his 3 friends.
How many cookies should he give each friend?

15 ÷ 3 = 5

5 cookies

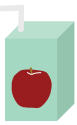

Kenny has 14 juice boxes.
He wants to divide them and give an equal number to his 7 friends.
How many juice boxes should he give each friend?

14 ÷ 7 = 2

2 juice boxes

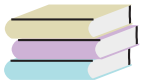

Samantha has 28 books.
She wants to divide them and make 4 equal stacks to lend to her friends. How many books should she put in each stack?

28 ÷ 4 = 7

7 books

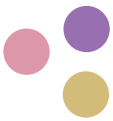

Chris has 8 bouncy balls.
He wants to divide them and give an equal number to his 8 friends.
How many bouncy balls should he give each friend?

8 ÷ 8 = 1

1 bouncy balls

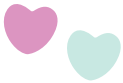

Mary is throwing a party.
She has 20 soap hearts and wants to divide them equally into 5 party favor bags. How many soap hearts should she put in each bag?

20 ÷ 5 = 4

4 soap hearts

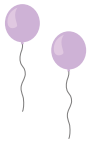

Ada is bringing balloons to the class party. She has 30 balloons and wants to divide them equally among the 10 students in her class. How many balloons should each student get?

30 ÷ 10 = 3

3 balloons

© ThuVienTiengAnh.Com

Answer Sheet

Divide 'Em Up

Solve each **division word problem**. Show your work!

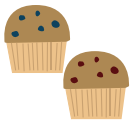

Ms. Bran brought 4 evenly divided boxes of muffins to class. There are 36 muffins altogether. How many muffins are in each box?

36÷4=9
There are 9 muffins in each box.

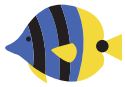

Pookie's Pet Store has 24 tropical fish. They keep 3 fish in each tank. How many fish tanks are there?

24÷3=8
There are 8 tropical fish in each tank.

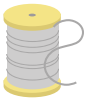

Sally divided her 48 spools of thread evenly into 6 boxes. How many spools of thread did she put in each box?

48÷6=8
There are 8 spools in each box.

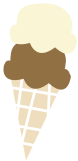

Ivan scooped 16 scoops of ice cream evenly onto 8 cones. How many scoops of ice cream are on each cone?

16÷8=2
There are 2 scoops on each cone.

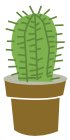

Chris has 28 cactus plants. He keeps his cactus plants in even rows of 7. How many cactus plants are in each row?

28÷7=4
There are 4 cactus plants in each row.

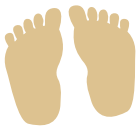

There are 50 toes in the swimming pool. Each person has 10 toes. How many people are in the pool?

50÷10=5
There are 5 people in the pool.

© ThuVienTiengAnh.Com