Categorize and Count

P
Preschool

How Many?

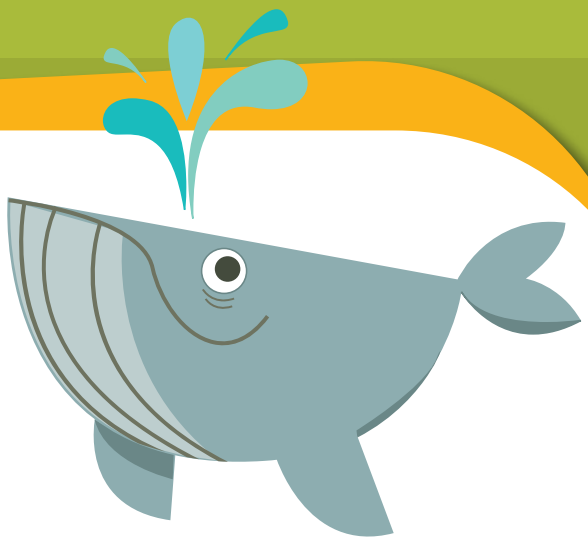

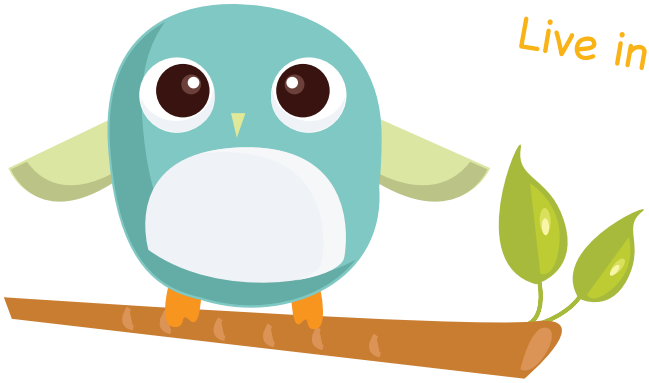

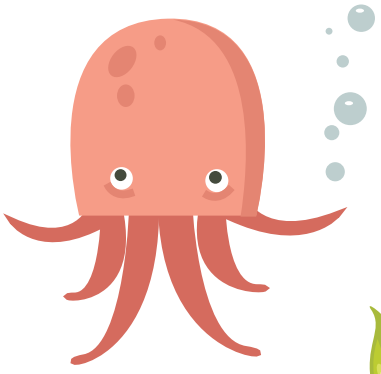

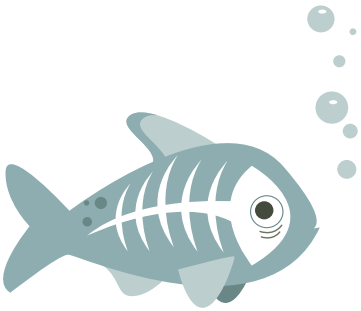

Live in the water?

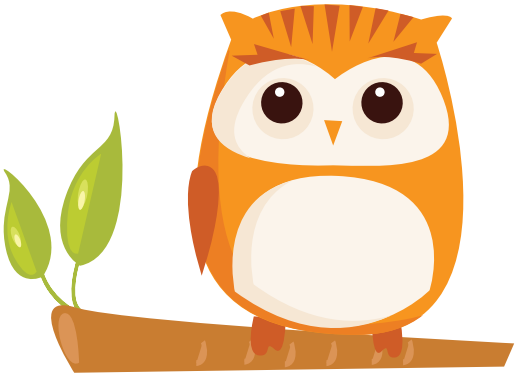

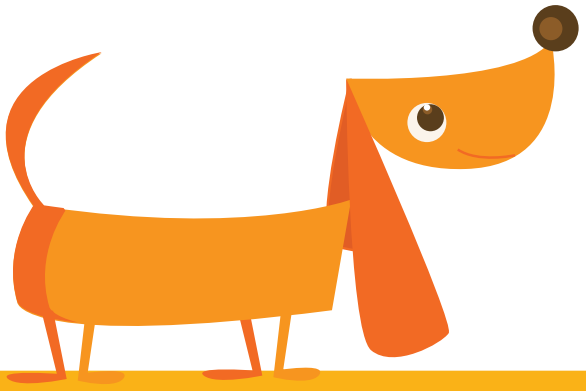

Can fly?

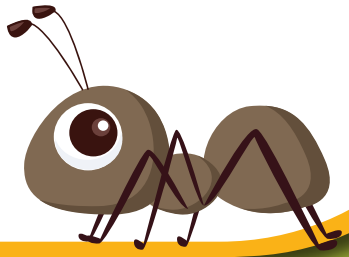

Are pets?

© ThuVienTiengAnh.Com

Table of Contents

Categorize and Count

Fruits and Veggies
Animals and Insects
Farm Travel Match
City Travel Match
What's on the Farm
Hot and Cold
My Coin Sorting Graph
Count and Classify! #1
Count and Classify! #2
Count and Classify! #3
Count and Classify! #4
Count and Classify! #5
Count and Classify! #6
Count and Classify! #7
Amy's Sweet Shop
Traffic Jam!
Ski Shop Challenge
Beach Shop Challenge
Sort and Count at the Party
Animal Jumble

Certificate of Completion

© ThuVienTiengAnh.Com

Fruits and Veggies

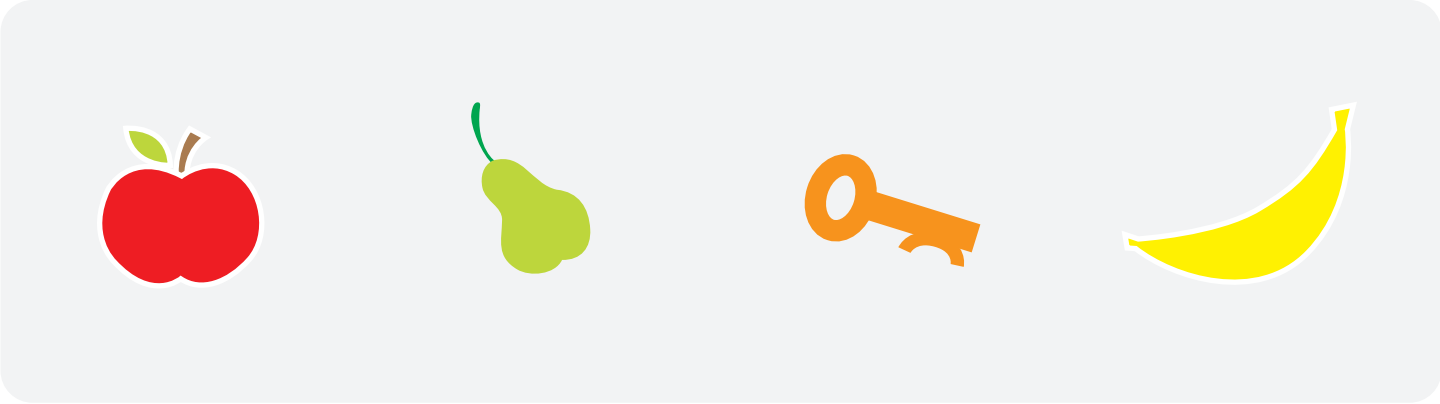

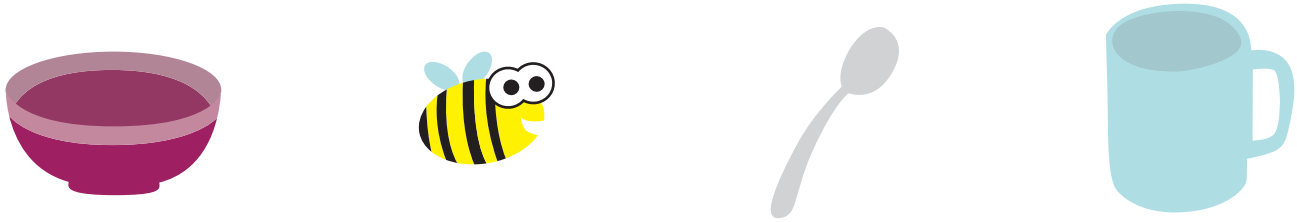

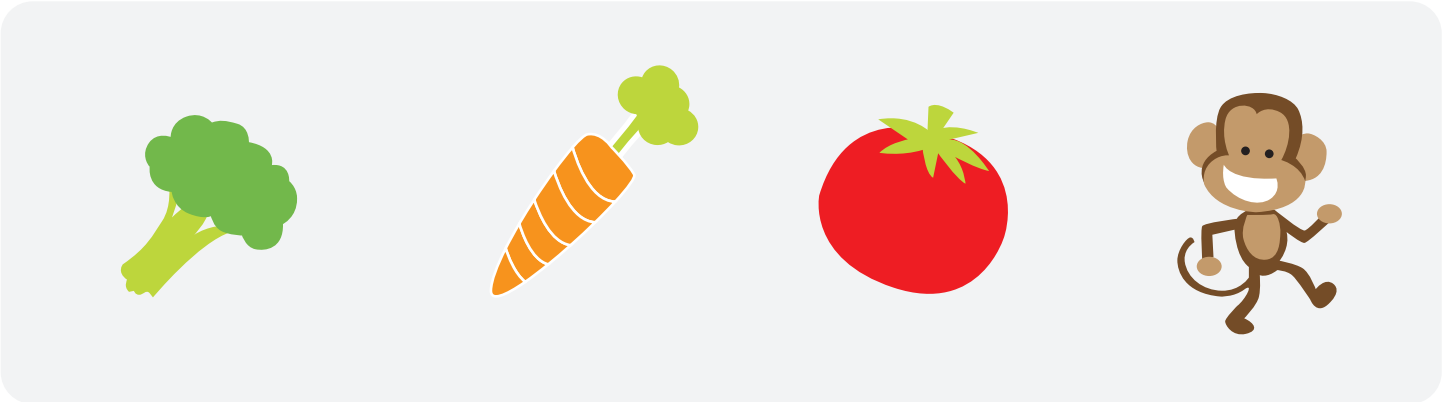

Some of these things don't belong with the others. Can you find them? Say the name of each picture. Circle the one that doesn't belong.

© ThuVienTiengAnh.Com

Animals and Insects

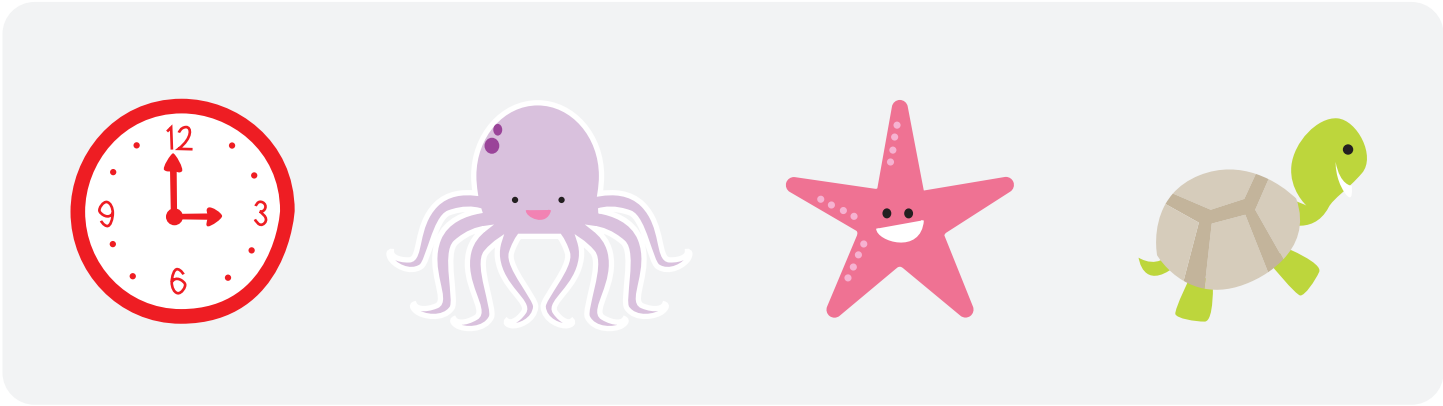

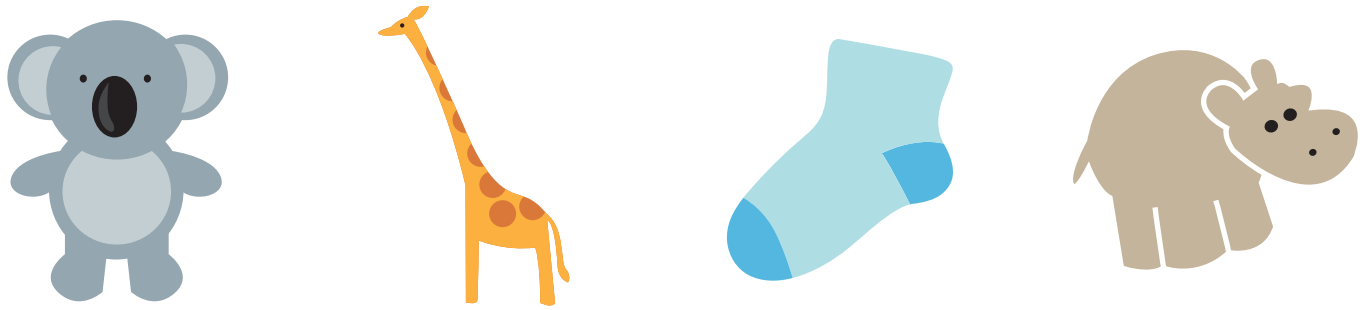

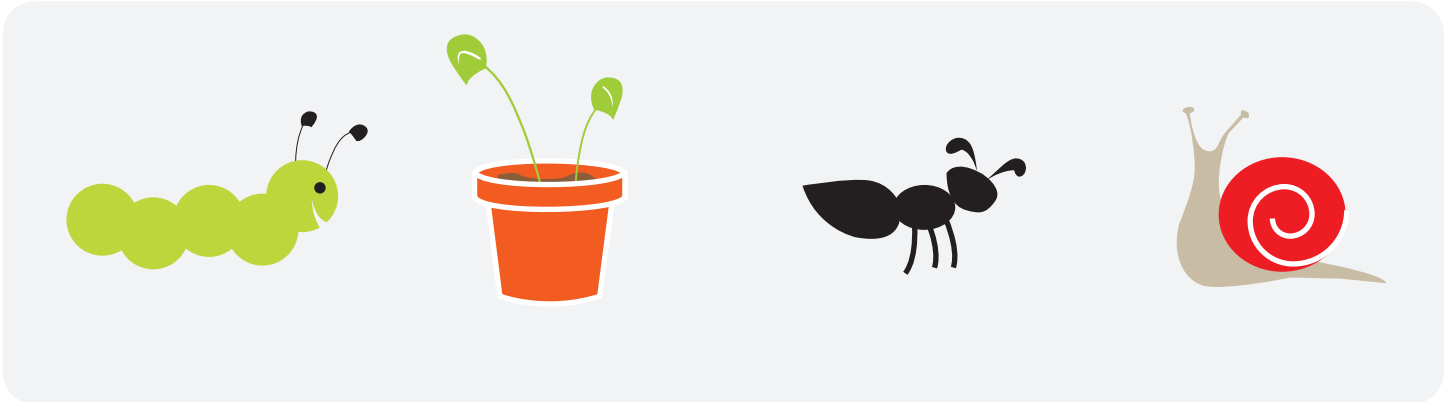

Some of these things don't belong with the others. Can you find them? Say the name of each picture. Circle the one that doesn't belong.

© ThuVienTiengAnh.Com

Farm Travel Match

In each of these groups, one object is not like the others.
Circle the thing that doesn't belong.

Example:

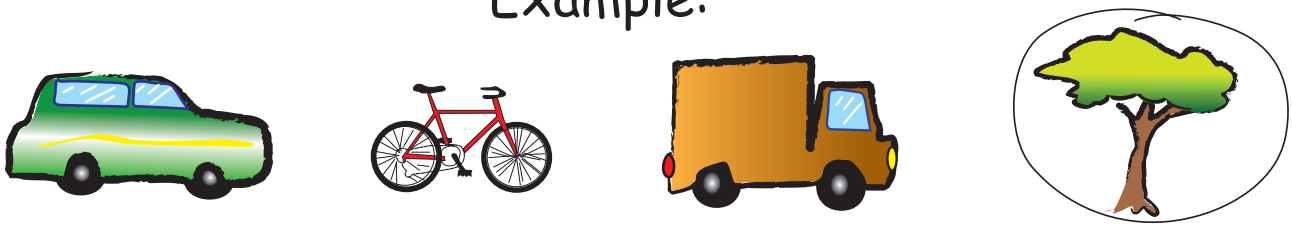

1.

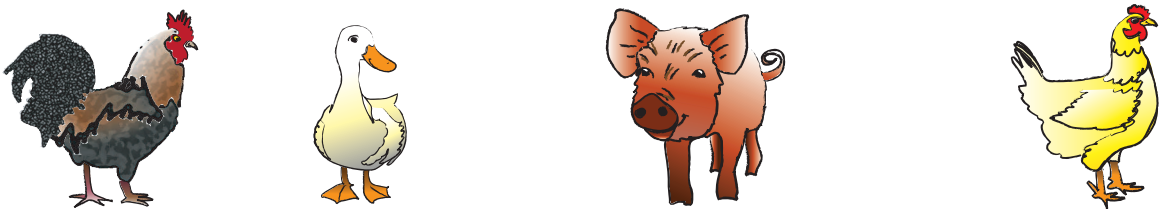

2.

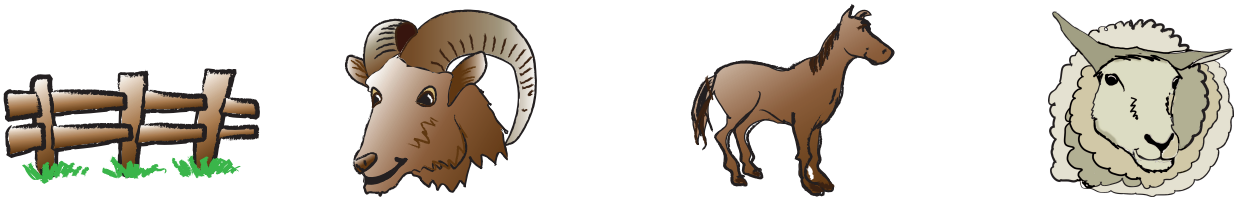

3.

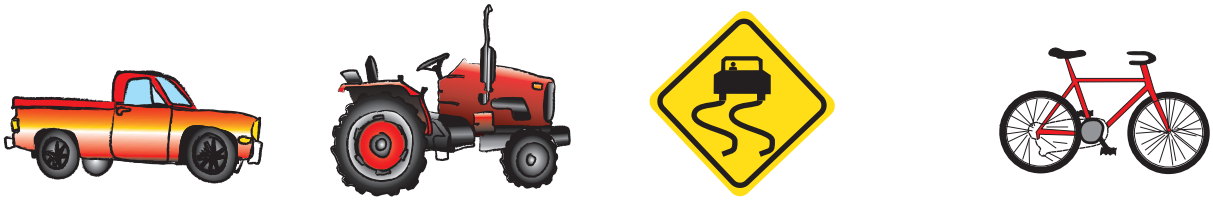

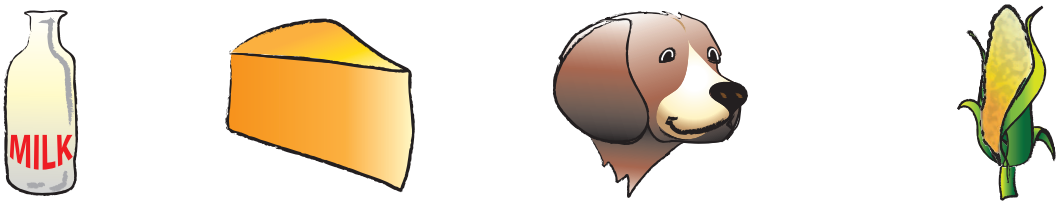

Now make your own challenge.
Draw a group of pictures where one item does not belong.

© ThuVienTiengAnh.Com

CITY TRAVEL MATCH

In each of these groups, one object is not like the others.
Circle the thing that doesn't belong.

Example:

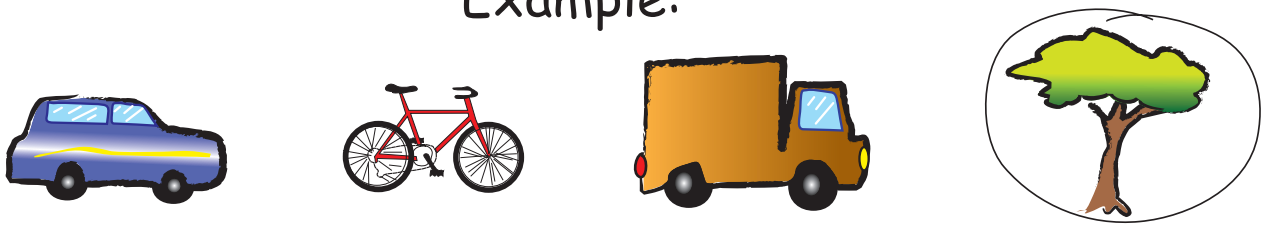

1.

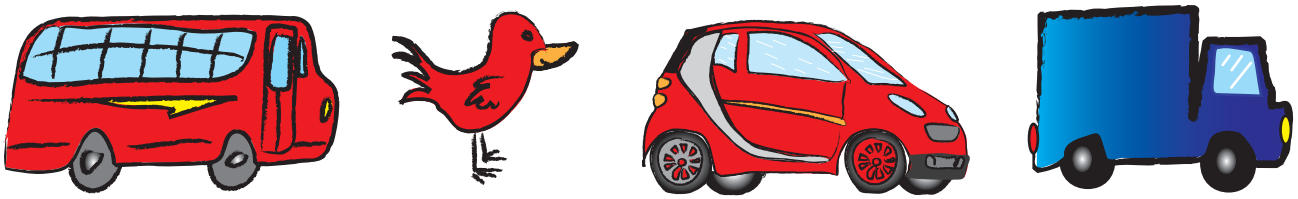

2.

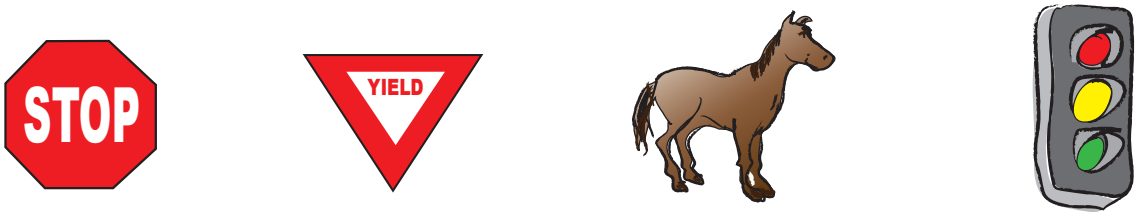

3.

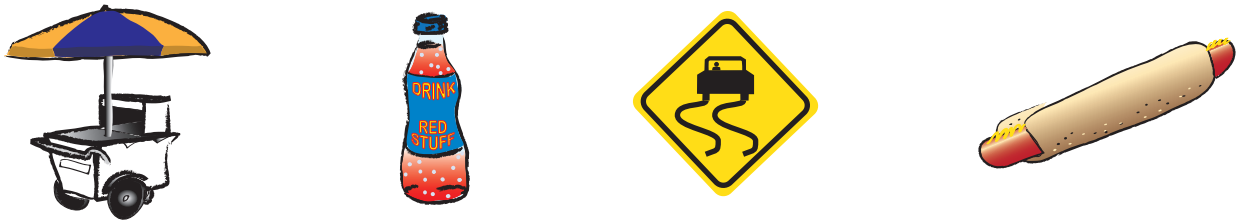

4.

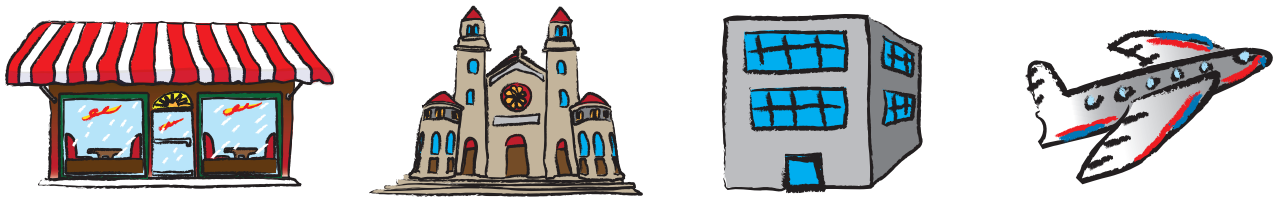

Now make your own challenge.
Draw a group of pictures where one item does not belong.

© ThuVienTiengAnh.Com

Preschool

Sorting Practice

What's On The Farm?

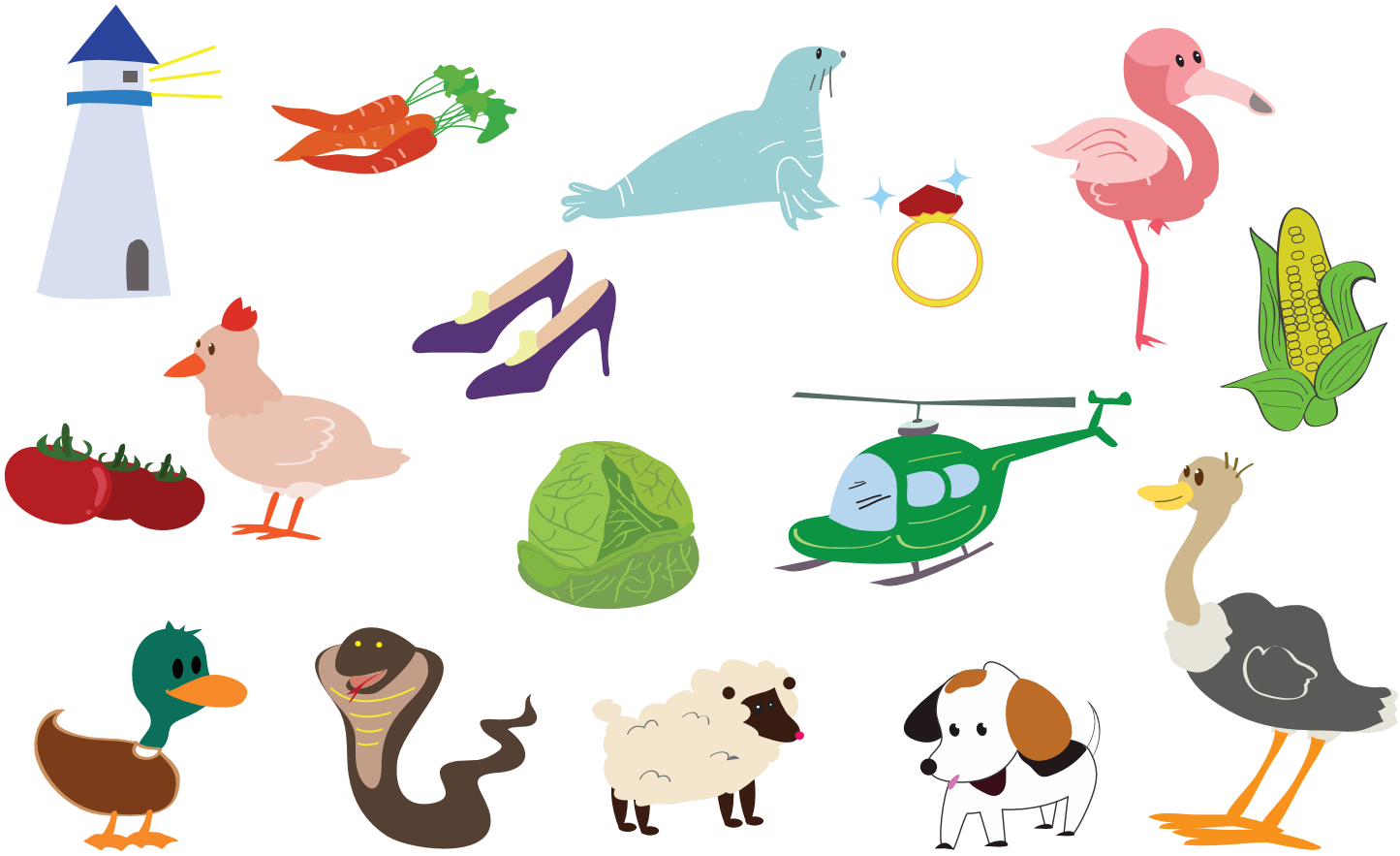

Cross out what should not be in the farm.

What else could be on the farm? Draw it!

© ThuVienTiengAnh.Com

Preschool

Science Hot and Cold

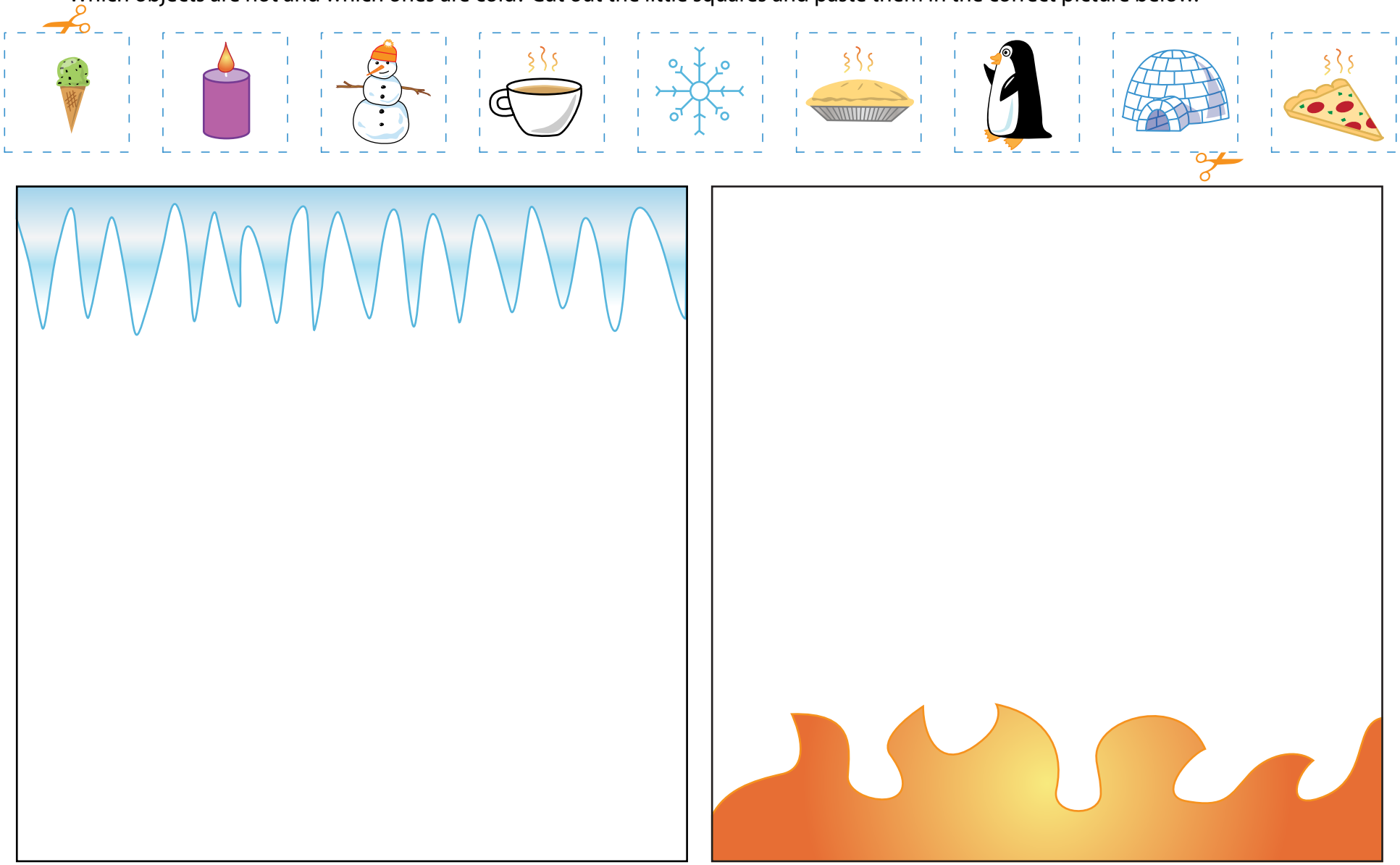

Which objects are hot and which ones are cold? Cut out the little squares and paste them in the correct picture below.

© ThuVienTiengAnh.Com

My Coin Sorting Graph

Look at all the coins the piggy bank has!
Will you help sort all of the different coins?
Cut out the coins on this page and paste
them in the correct column on the graph
on the next page.

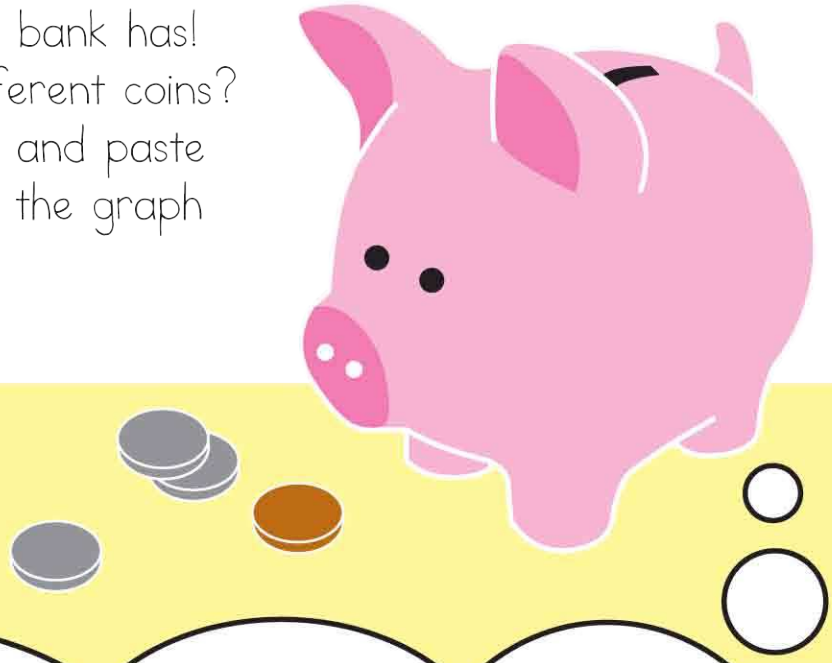

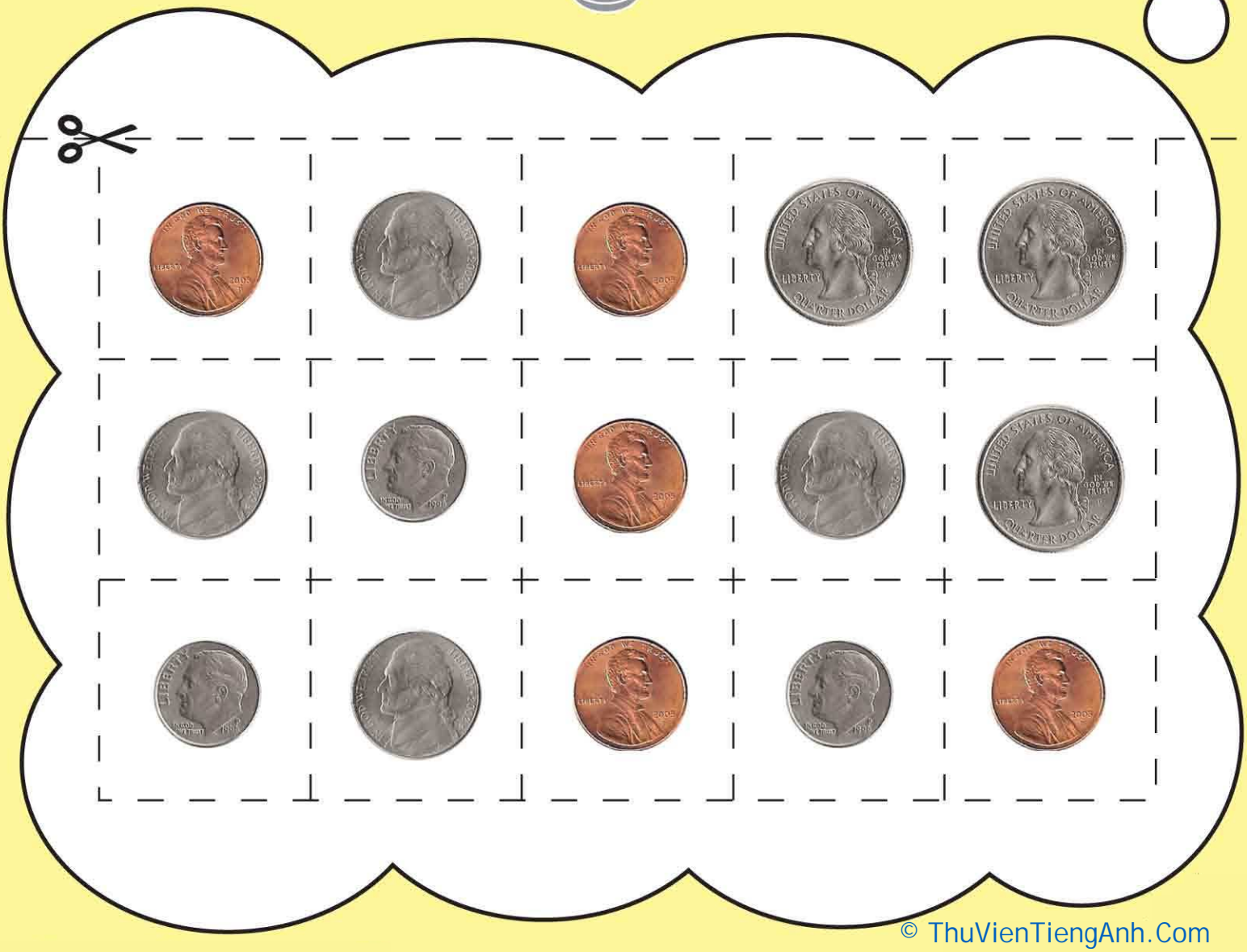

© ThuVienTiengAnh.Com

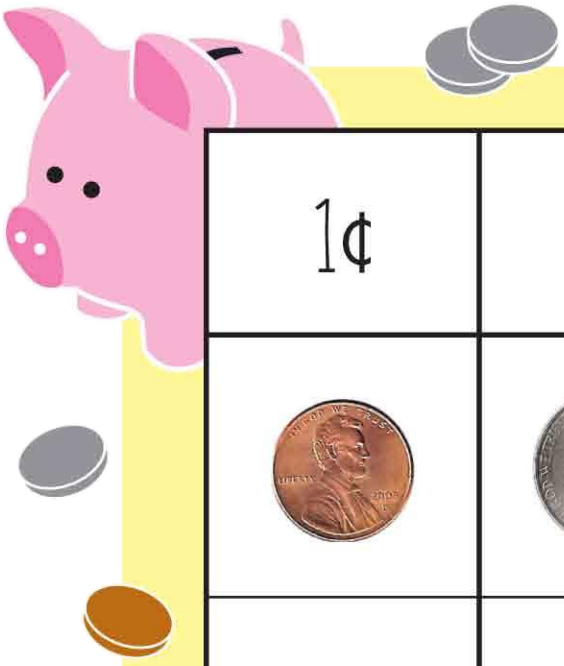

1¢	5¢	10¢	25¢
	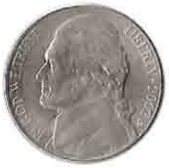	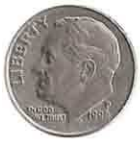	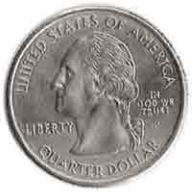

© ThuVienTiengAnh.Com

Count and Classify!

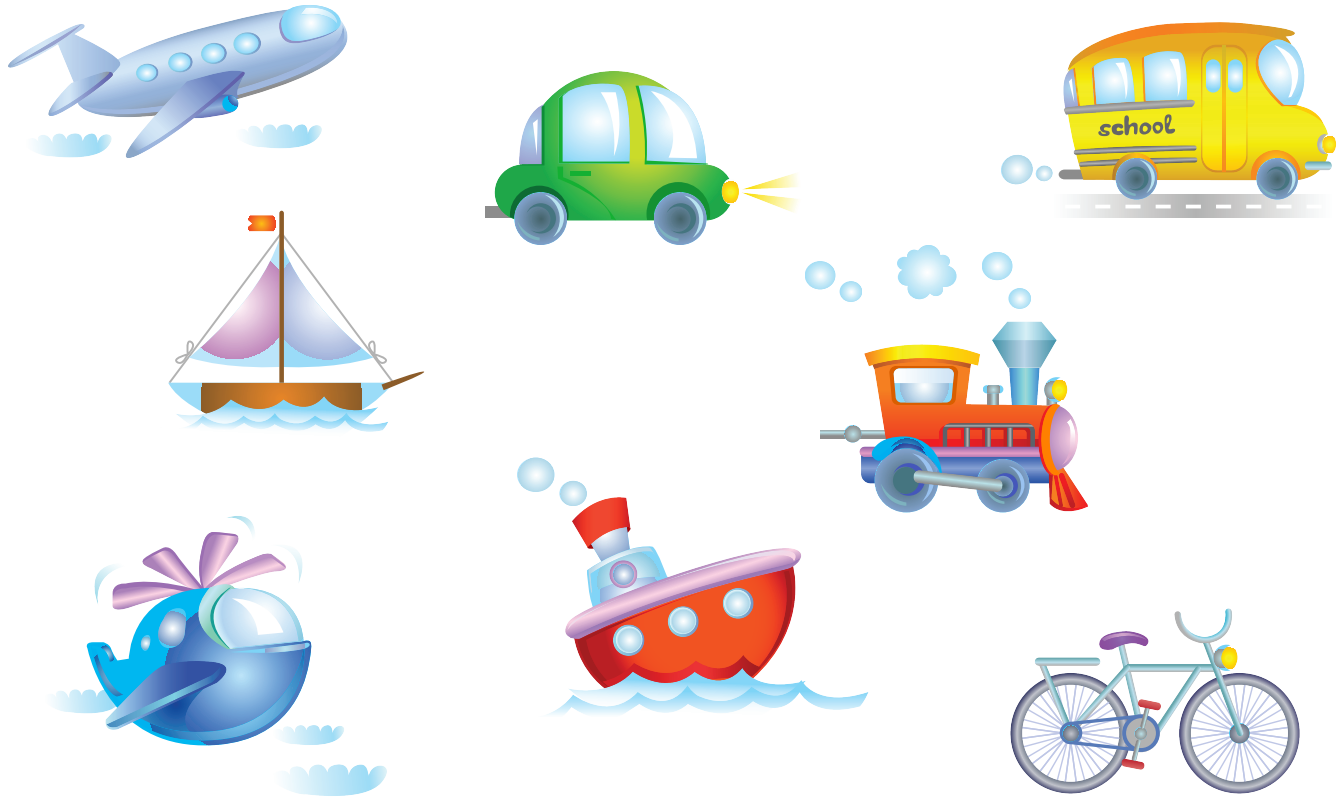

Look at the objects and answer the questions below.

How Many?

Have wheels? _____

Can fly? _____

Can float in the water? _____

Have engines? _____

Are green? _____

Are yellow? _____

© ThuVienTiengAnh.Com

Count and Classify!

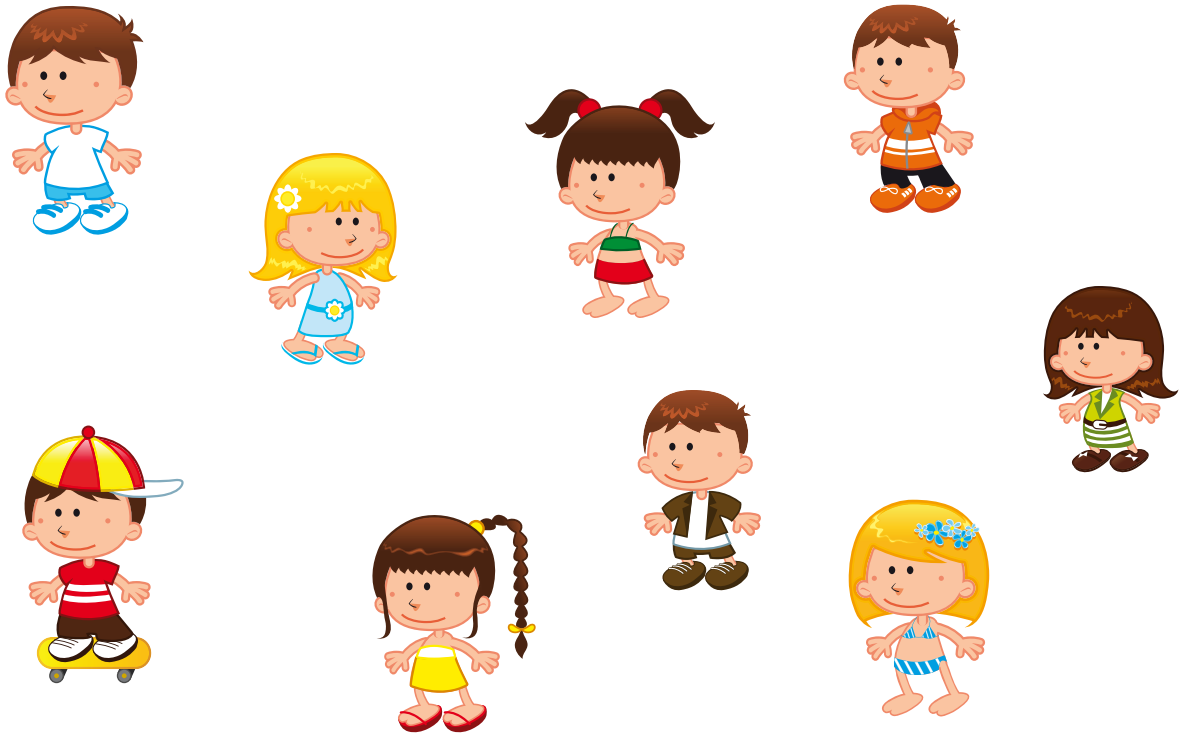

Look at the children and answer the questions below.

How Many?

Are girls? _____

Are boys? _____

Have blonde hair? _____

Have brown hair? _____

Are barefoot? _____

Are wearing shoes? _____

© ThuVienTiengAnh.Com

Count and Classify!

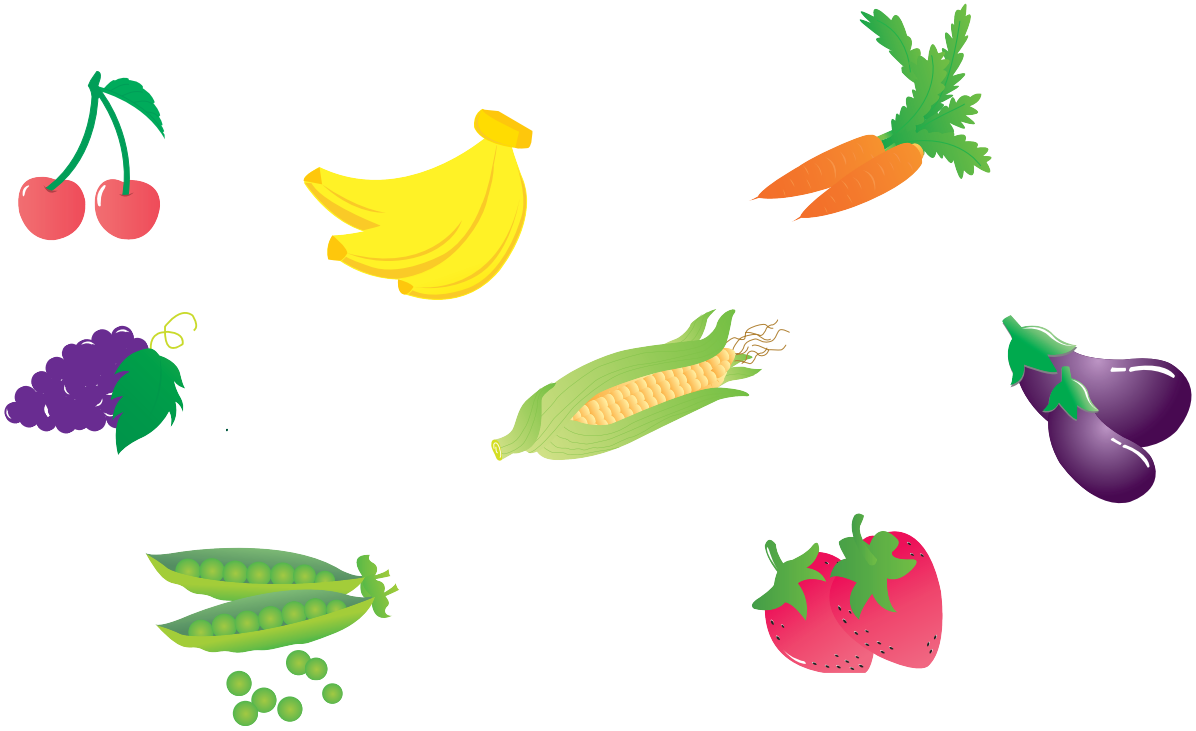

Look at the food and answer the questions below.

How Many?

Are fruits? _____

Are vegetables? _____

Are purple? _____

Are yellow? _____

Are orange? _____

Grow on trees? _____

© ThuVienTiengAnh.Com

Count and Classify!

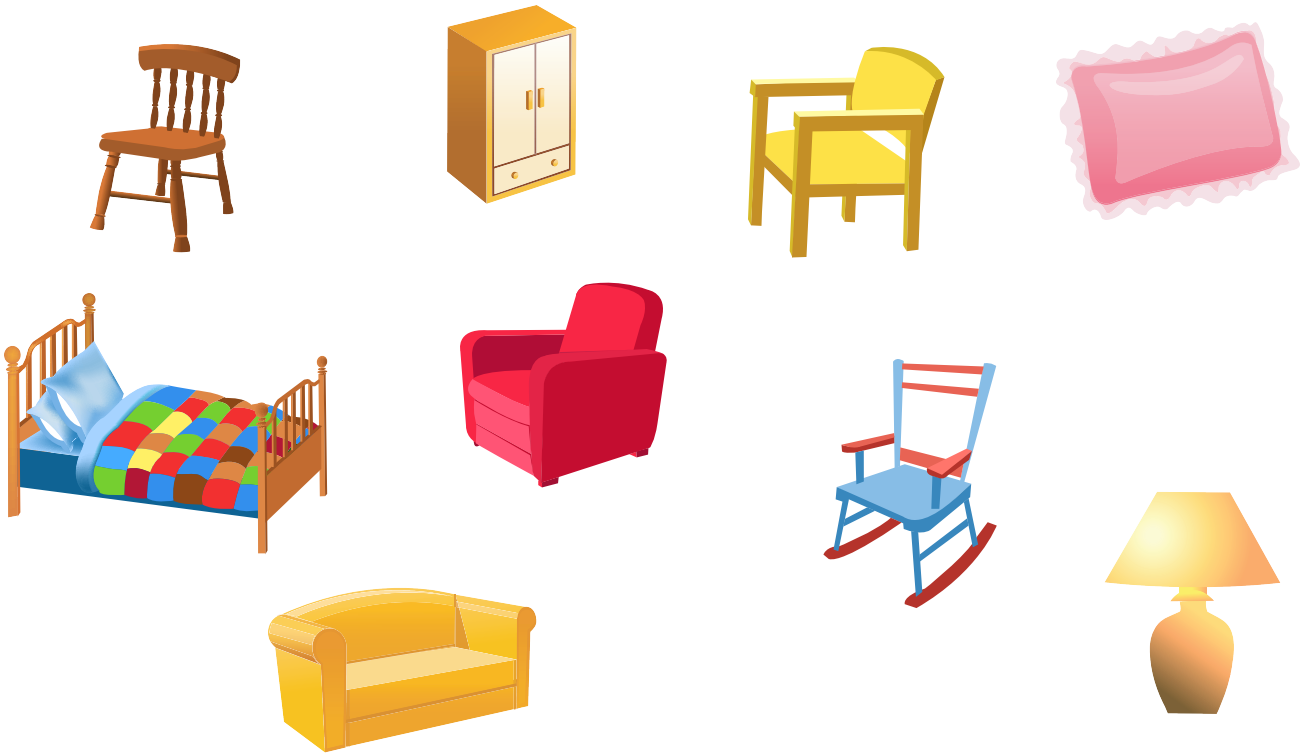

Look at the furniture and answer the questions below.

How Many?

Are for sitting? _____

Are for sleeping? _____

Are soft? _____

Are hard? _____

Are yellow? _____

Have red on them? _____

© ThuVienTiengAnh.Com

Count and Classify!

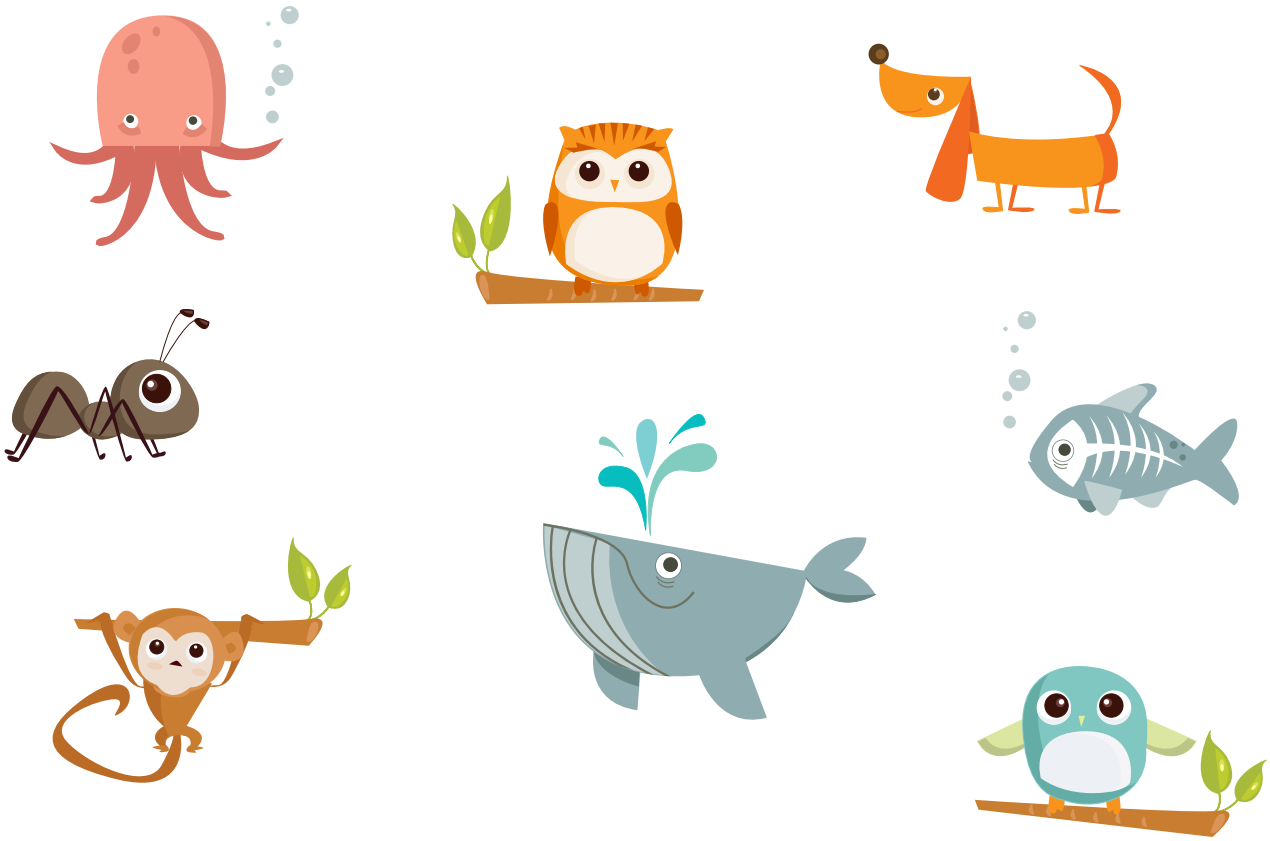

Look at the animals and answer the questions below.

How Many?

Live in the water? _____

Can fly? _____

Cannot fly? _____

Are pets? _____

Are wild? _____

Spend time in trees? _____

© ThuVienTiengAnh.Com

Count and Classify!

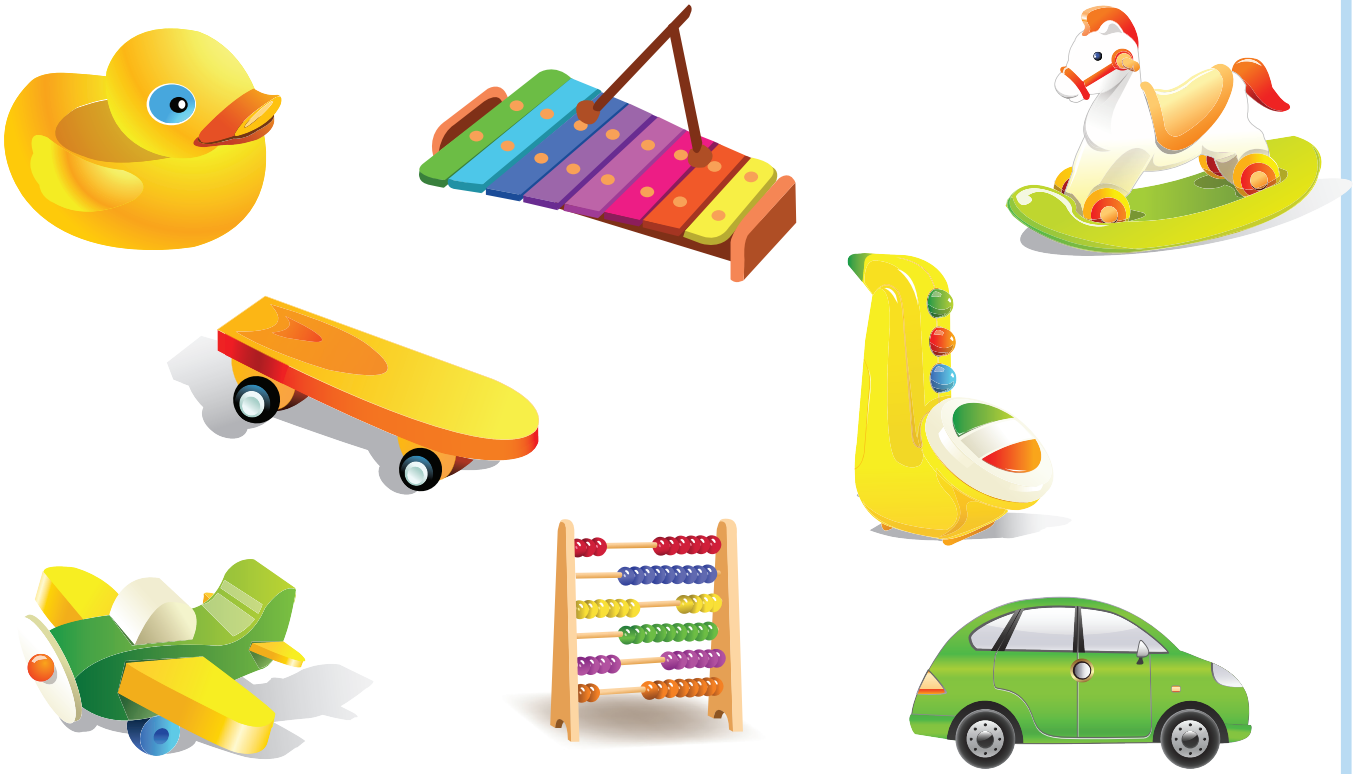

Look at the toys and answer the questions below.

How Many?

Have wheels? _____

Don't have wheels? _____

Make music? _____

Are animals? _____

Are not animals? _____

Are for the water? _____

© ThuVienTiengAnh.Com

Count and Classify!

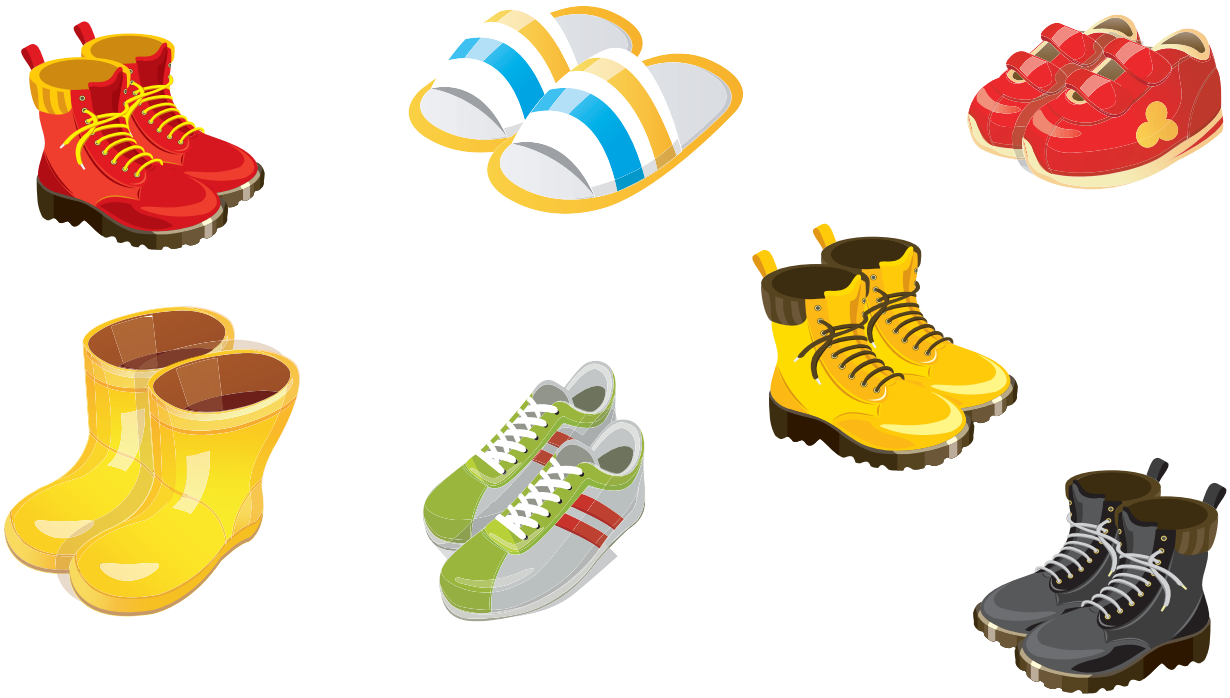

Look at the shoes and answer the questions below.

How Many?

Are boots? _____

Are slippers? _____

Are yellow? _____

Are red? _____

Have laces? _____

Are sneakers? _____

© ThuVienTiengAnh.Com

Math
Numbers

Amy's Sweet Shop

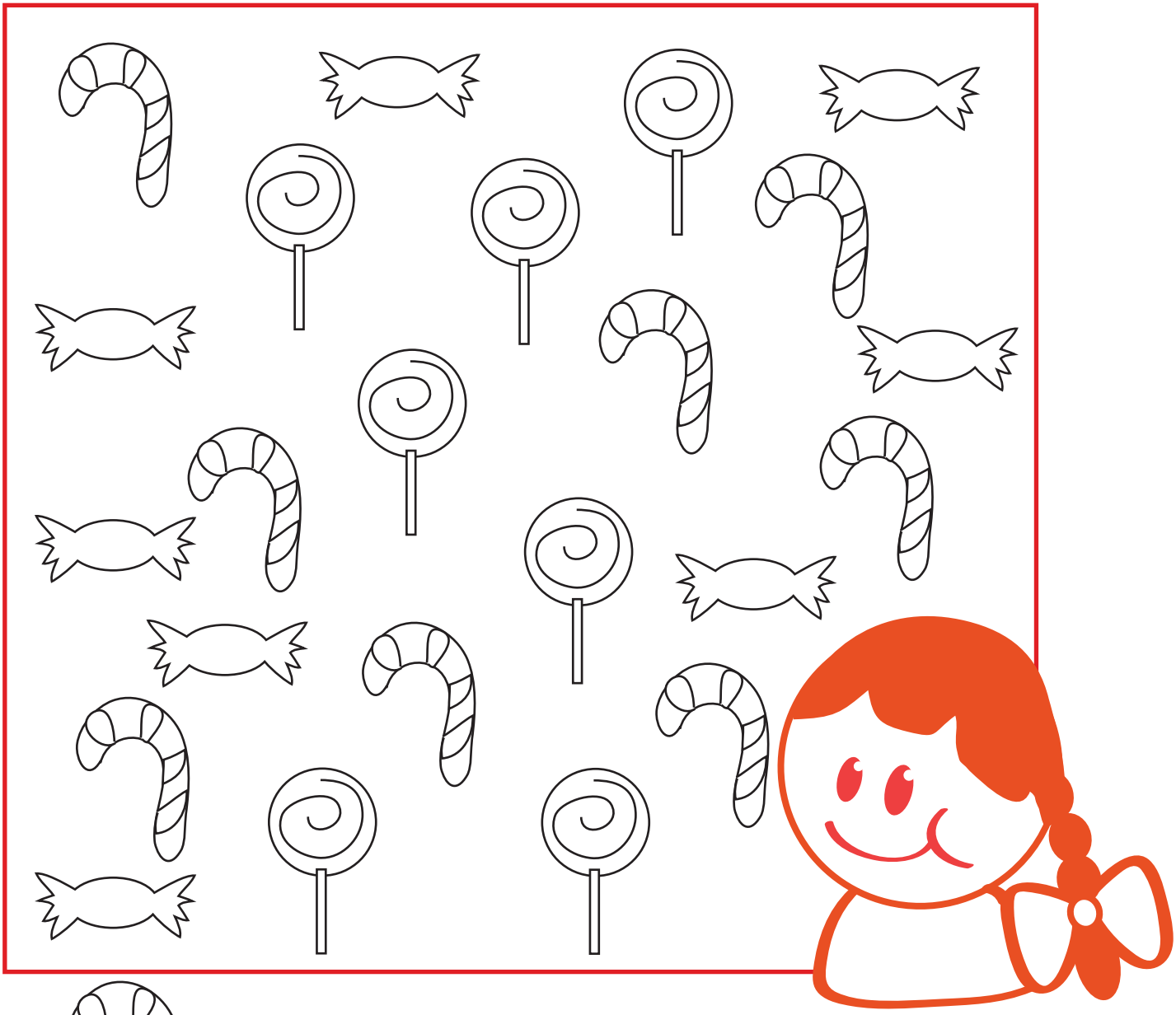

Help Amy color and count the sweets in her shop.

Color the 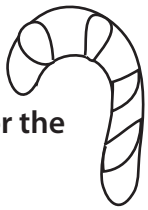 pink. Color 6 of the 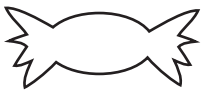 orange. Color 4 of the 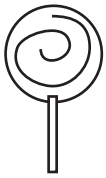 yellow.

How many sweets are there in total?

How many 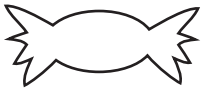 are there?

How many 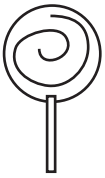 are there?

© ThuVienTiengAnh.Com

Traffic Jam!

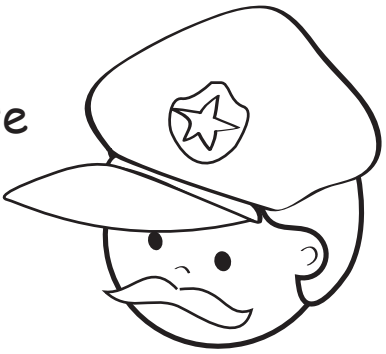

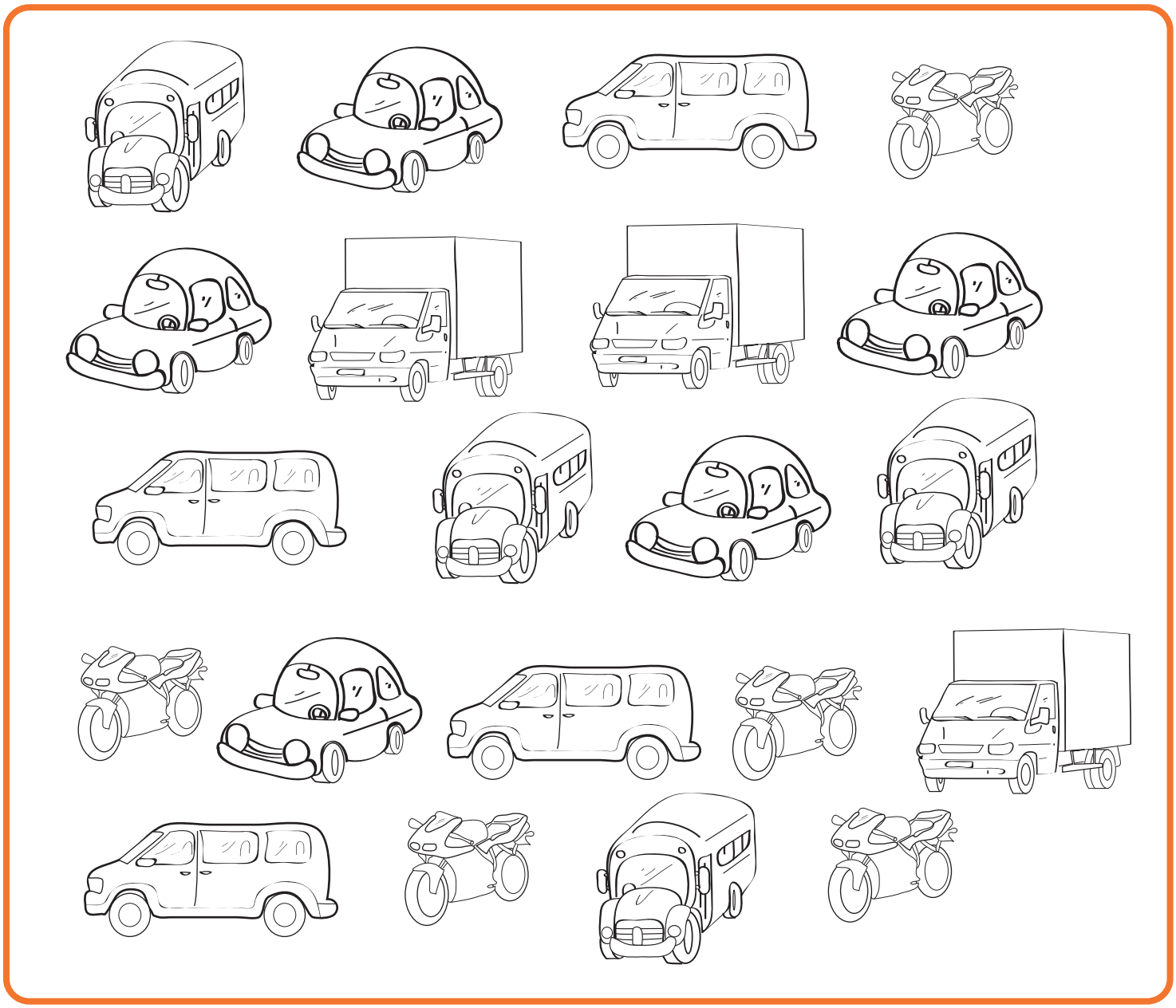

This police officer needs help recording all the different cars. Count each type and use your numbers to fill in the graph on the next page.

© ThuVienTiengAnh.Com

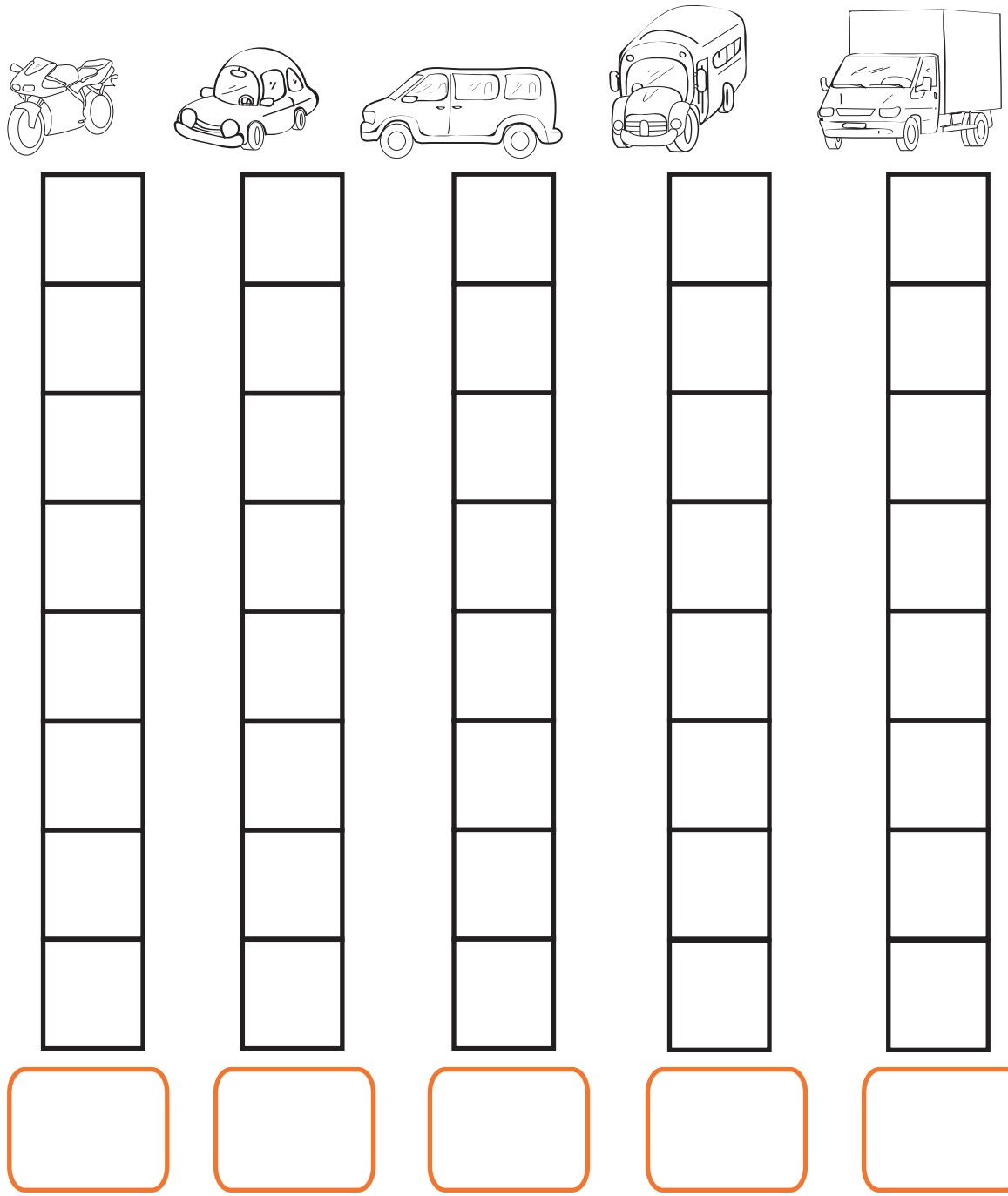

Color a square for each car of that type that appears on the previous page. Then fill the total in the box below.

Which type has the most number of cars?

Which type has the least number of cars?

© ThuVienTiengAnh.Com

Ski Shop Challenge

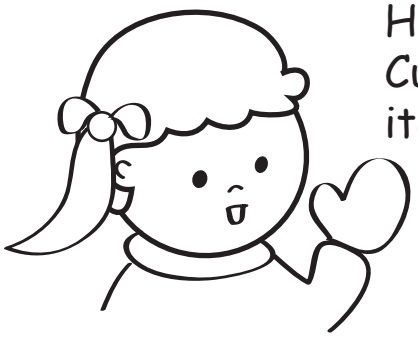

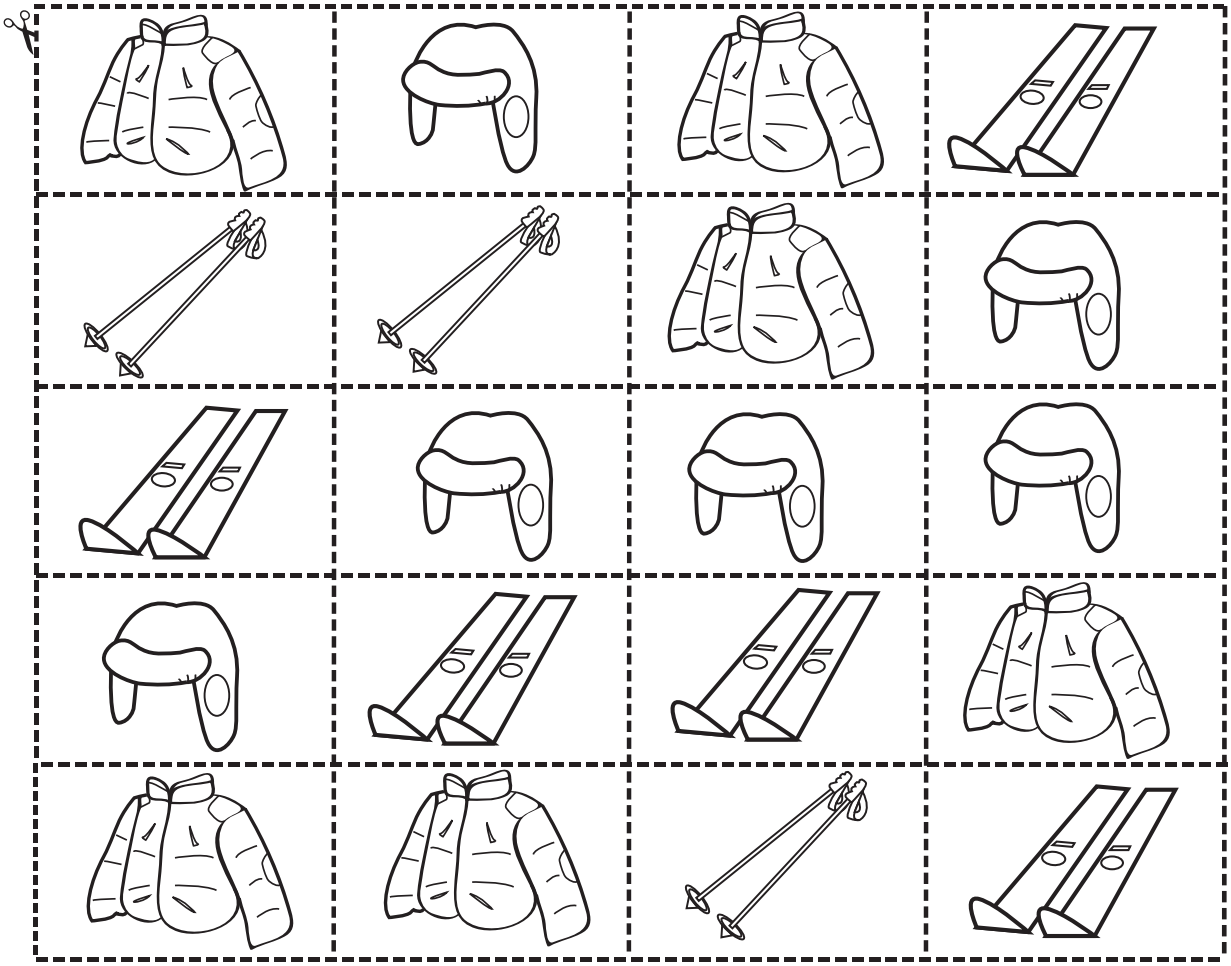

Help Susie organize the inventory in her ski shop. Cut out each item and paste them under the matching item in the table on the next page. Put the total in the box below.

© ThuVienTiengAnh.Com

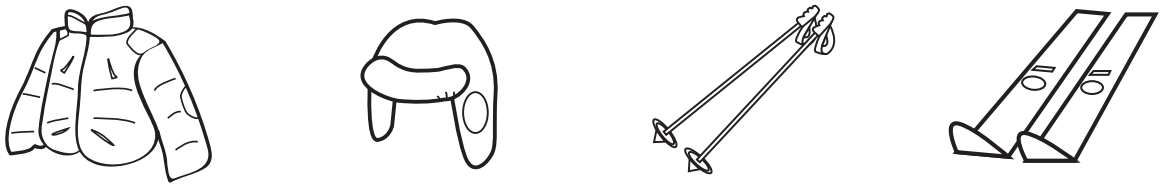

Paste the items that match in a vertical line. Then total up each type of item.

What item does Suse have the least of ?

© ThuVienTiengAnh.Com

Beach Shop Challenge

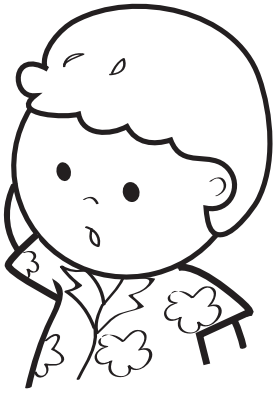

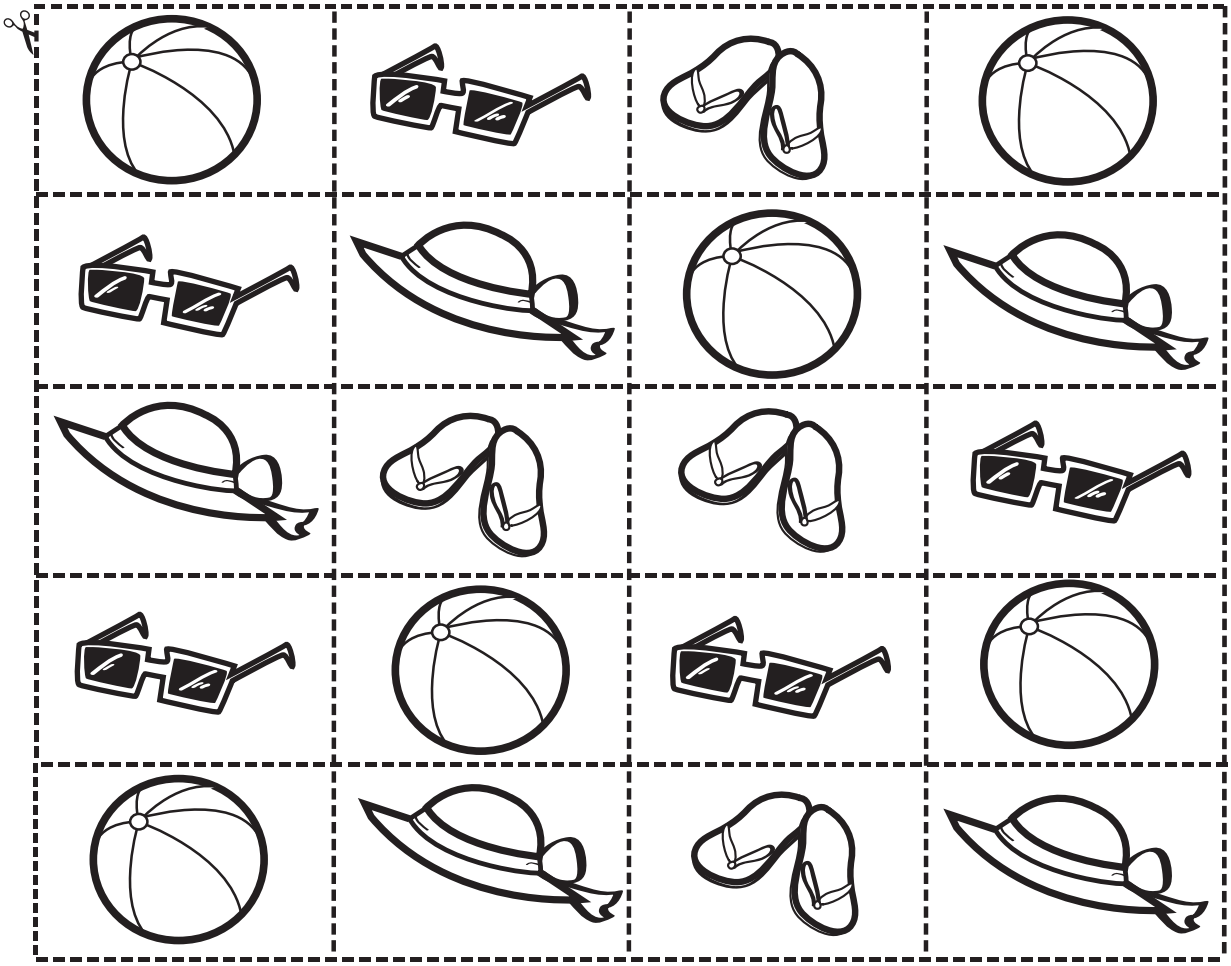

Help Tony organize the inventory in his beach shop. Cut out each item and paste them under the matching item in the table on the next page. Put the total in the box below.

© ThuVienTiengAnh.Com

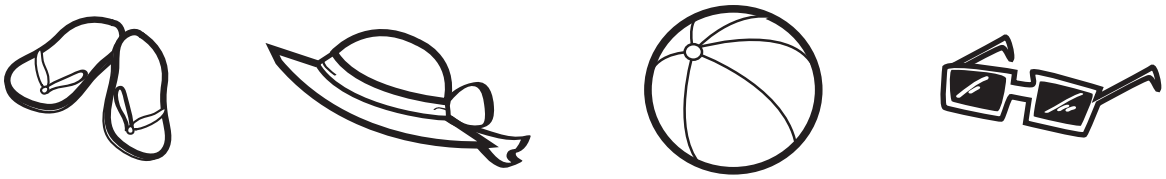

Paste the items that match in a vertical line. Then total up each type of item.

What item does Tony have the most of ?

© ThuVienTiengAnh.Com

Sort and Count at the Party

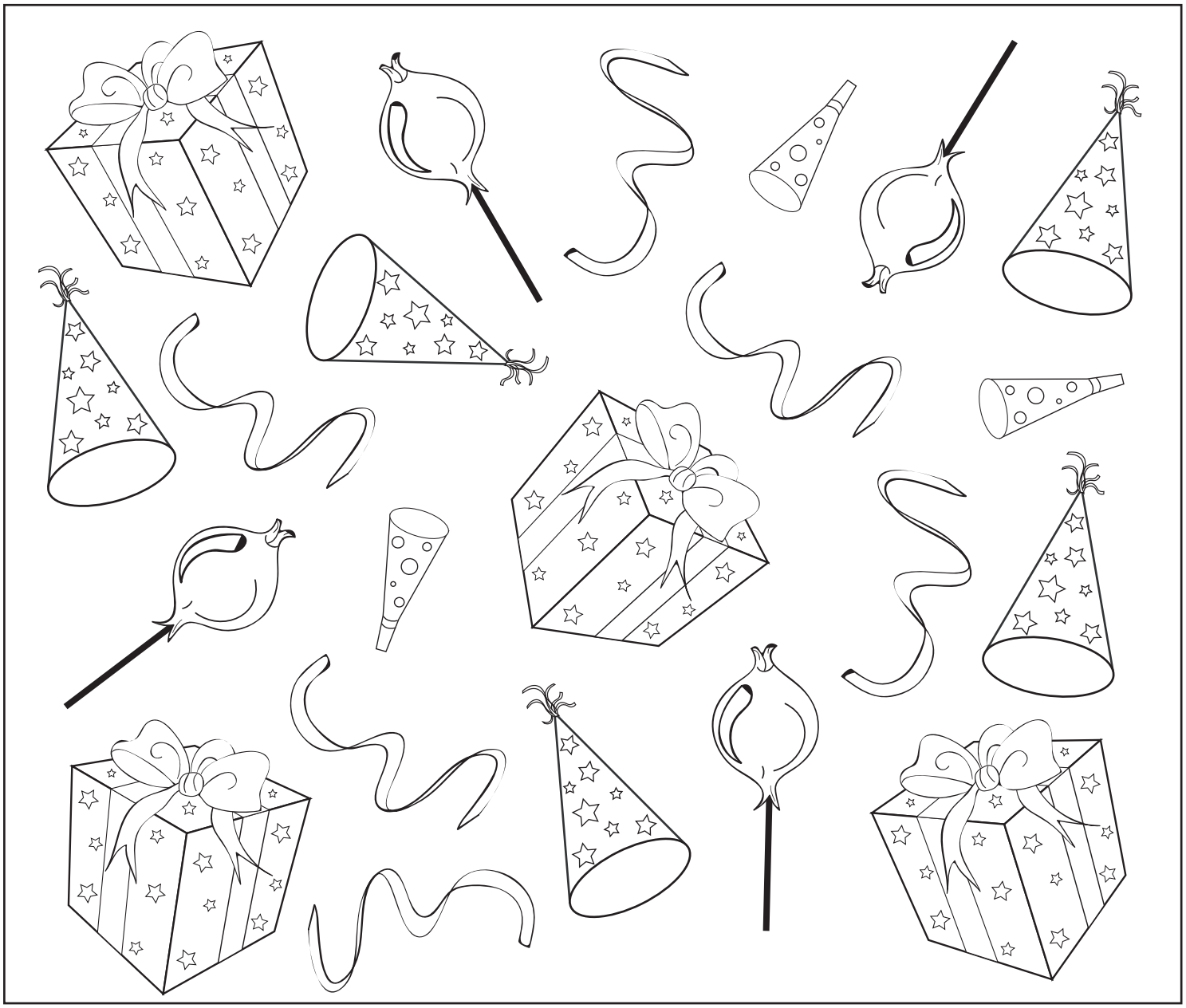

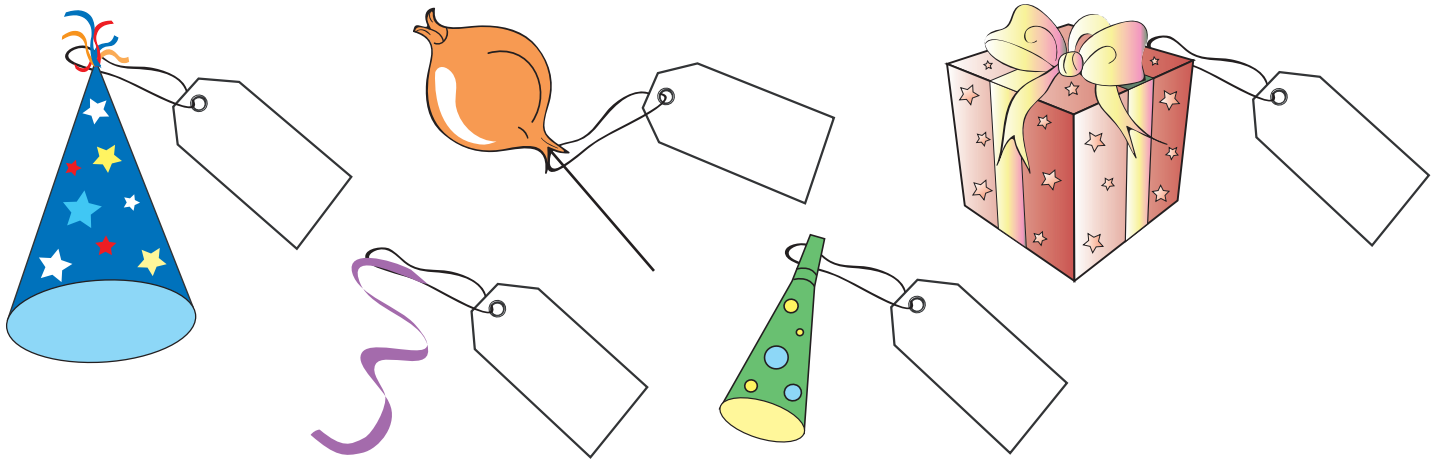

All the party decorations are mixed up. Can you help sort them out by coloring the same decoration in a single color? Then count each type of party favor on the page and write the numbers on the tags.

Parent tip: Ask your child to cross out each party decoration as they count.

© ThuVienTiengAnh.Com

Math
Counting

Animal Jumble

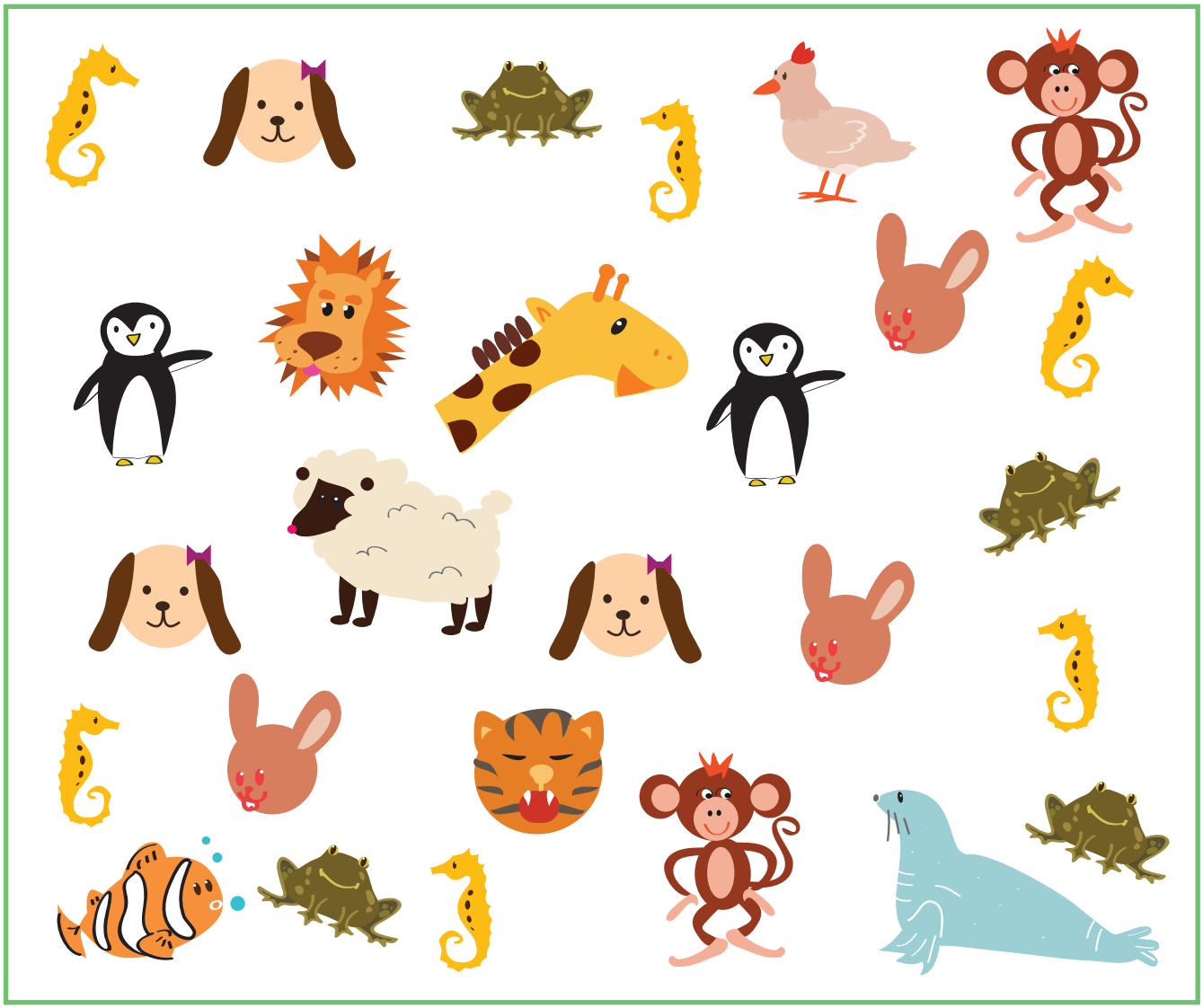

Look at the pictures, then follow the directions below.

1. Draw circles around the rabbits.
2. Draw squares around the monkeys.
3. Cross out the toads.
4. How many dogs are there?
5. How many penguins are there?
6. How many lions are there?
7. How many animals are there in all?

© ThuVienTiengAnh.Com

Great job!

_____

is an ThuVienTiengAnh.Com math superstar