Week 1

1st grade

Independent Study Packet

© ThuVienTiengAnh.Com

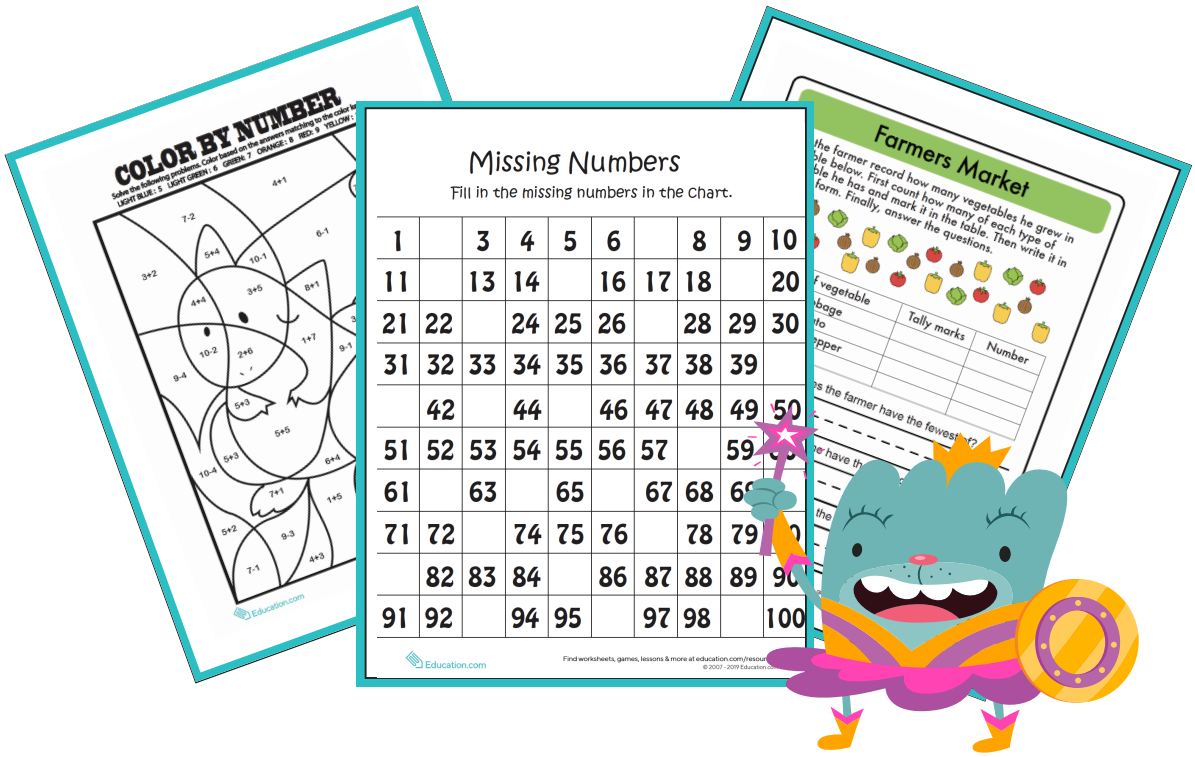

5 Days of Independent Activities in Reading, Writing, and Math

ANSWER KEYS INCLUDED

Helpful Hints for Students and Families

Materials You Will Need:

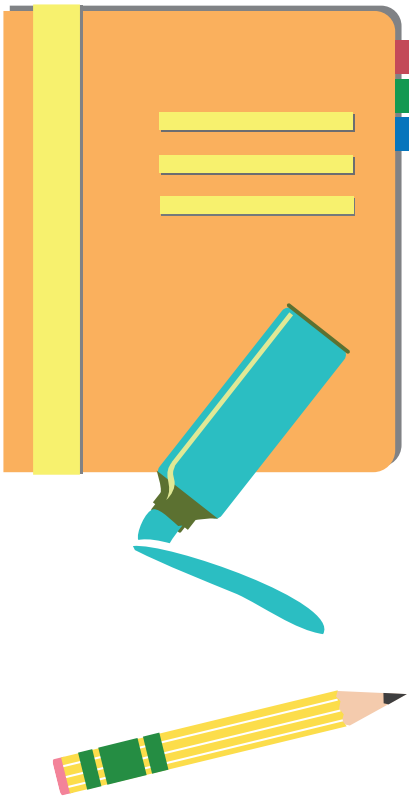

- Pencils
- Extra paper or a notebook/journal. (Everything can go in one place.)
- Colored pencils, markers, or crayons for some of the activities
- You will also need scissors and tape or a glue stick.
- You will also need some books to read!

Directions & Tips

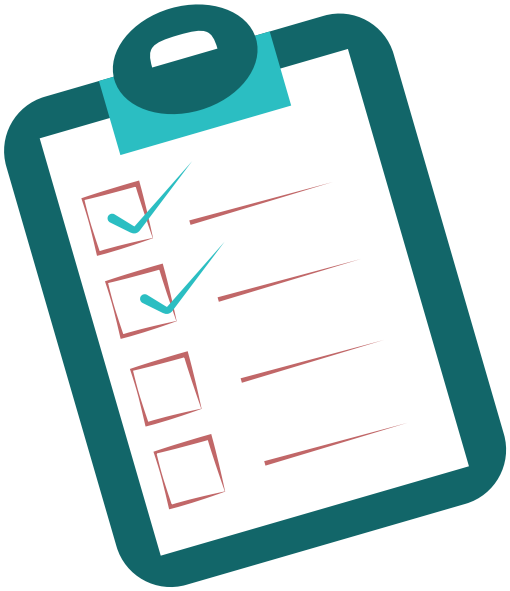

- You may complete the activities in any order.
- Check off each of the activities when you finish them on the menu.
- Make sure an adult signs the activity menu before you bring it back to school.

© ThuVienTiengAnh.Com

Activity Menu

	Day 1	Day 2	Day 3	Day 4	Day 5
Reading	Read for 15 minutes each day and choose one activity from your Reading Log to do.				
Writing	Each day, write some news about what you did!				
Math	Ocean Math Adventure	Missing Numbers: Counting to 100	Color by Number	Farmers Market	Picture Graphs: Favorite Ice Cream
Other Fun Stuff	Reading a Map Creative Writing: Animals Feelings Word Search				

Parent/Guardian Signature: _____

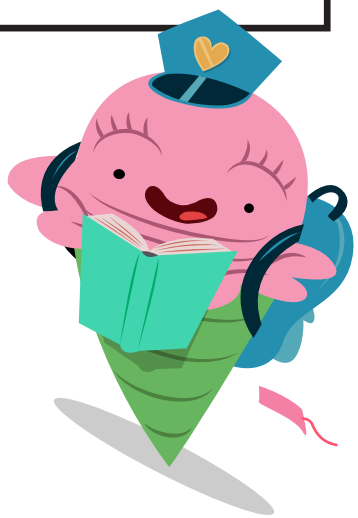

© ThuVienTiengAnh.Com

Reading Log to do

1. Read a book by yourself or with a grown-up.

2. Put your name and the title of the book at the top of a new page.

3. Choose one of the ideas and write one or two sentences about your book. Remember, not all of the questions make sense for every book.

4. Don't forget to tell why or how you know, or both if you can!

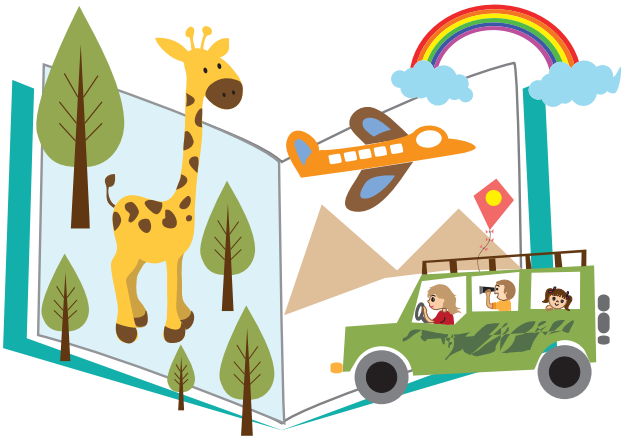

How did the story end?	Who is your favorite character? 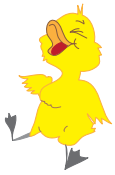	Is this book like any other book you have read? Which one?
How does the main character feel in this book?	Which words in the book were tricky?	Where does the story take place (the setting)?
What is your favorite part of the story? 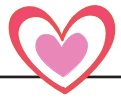	What is the big problem in the story? How is it solved?	What did you learn from reading this book?
What friend or family member might like this book?	When does the story take place (the setting)?	At the end, did any characters change from how they felt at the beginning?
What is your favorite picture in the book?	What did the author want you to learn?	What surprised you in the book?

© ThuVienTiengAnh.Com

Ocean Math Adventure

Help the divers find the ocean treasure!

You Will Need:

- Card Stock (or any thick paper)
- Scissors
- Tape or Glue

Directions:

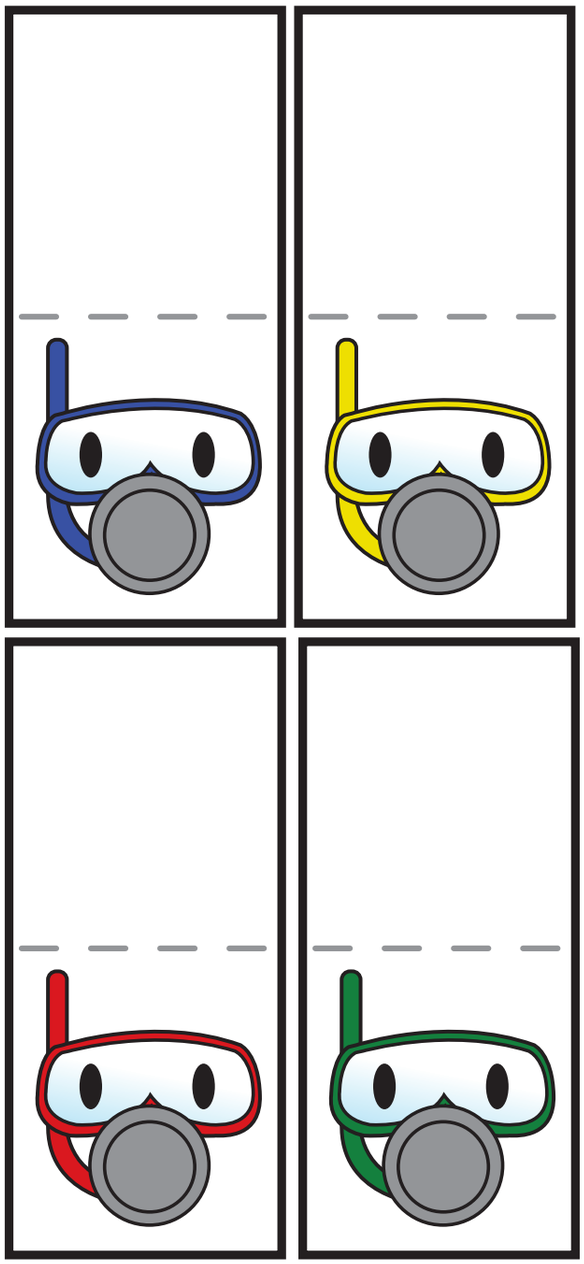

Cut out the game pieces below.
Have an adult help assemble the die.
Fold the player pieces on the dotted lines.
Tape or glue the game boards together.

How to Play:

The youngest child goes first. Roll the die. Is the number even or odd? If you are correct, move as many spaces as the number on the die. If you are wrong, you lose your turn. The first one to reach the treasure wins!

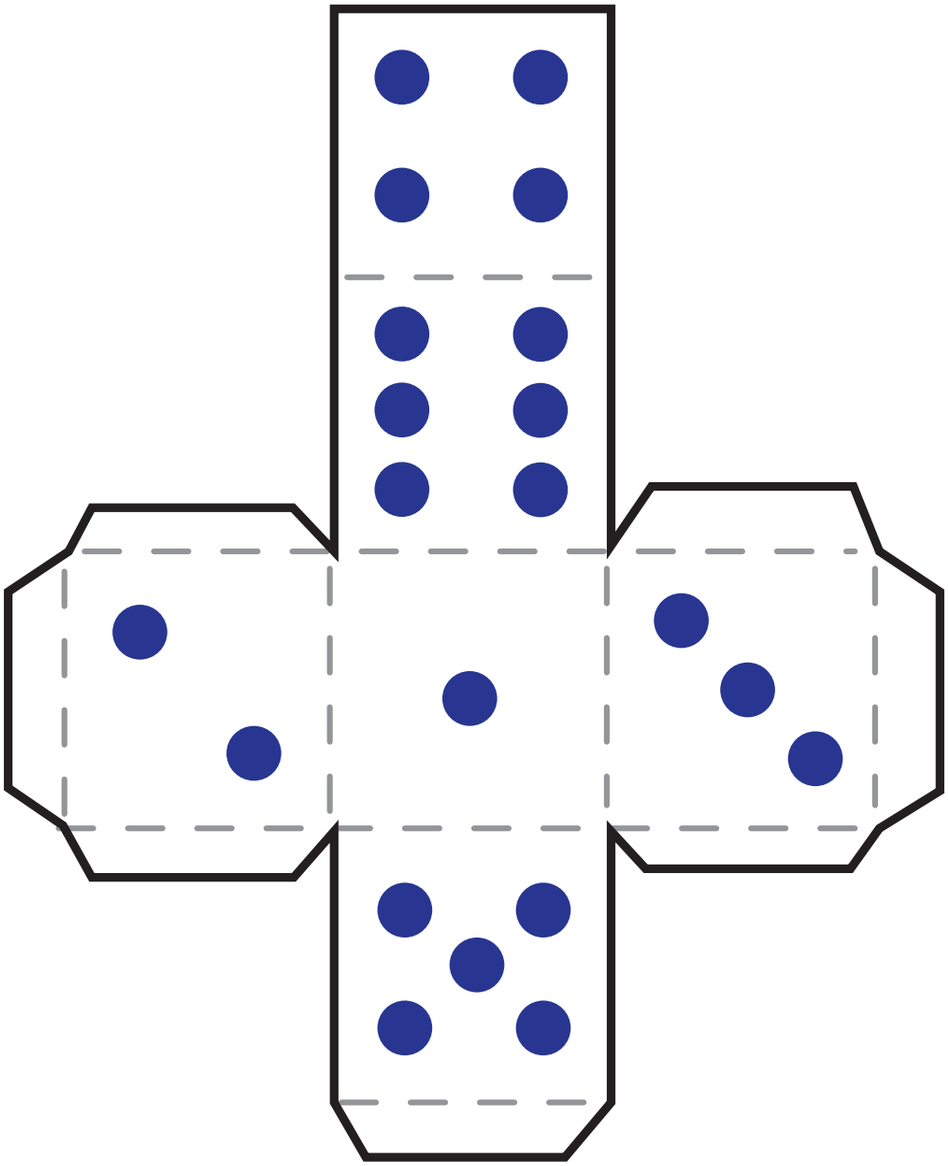

Die Directions:

Cut out on the **bold black** lines.
Fold on the dotted lines.
Glue or tape the tabs.

© ThuVienTiengAnh.Com

Ocean Math Adventure

Help the divers find the ocean treasure!

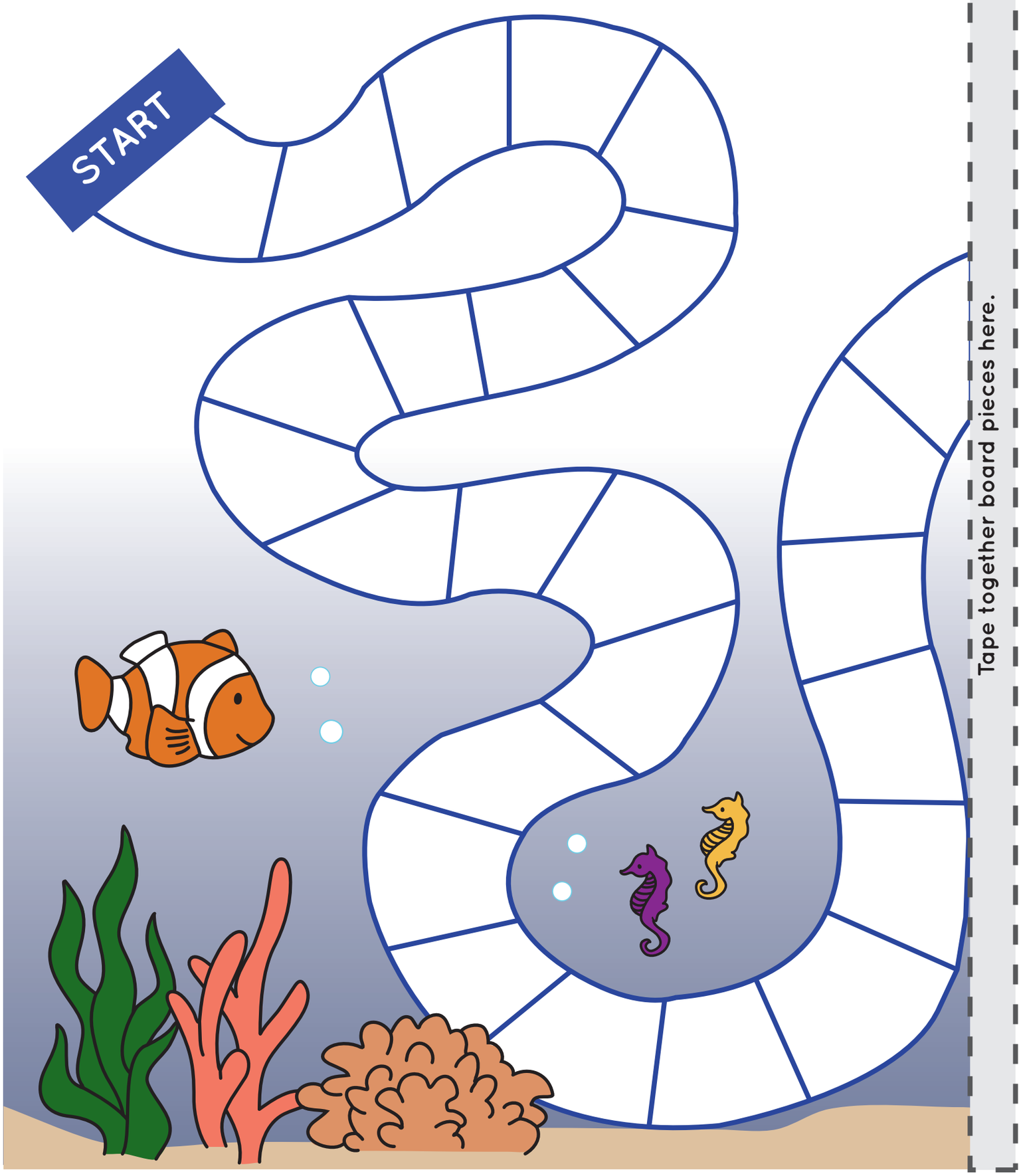

© ThuVienTiengAnh.Com

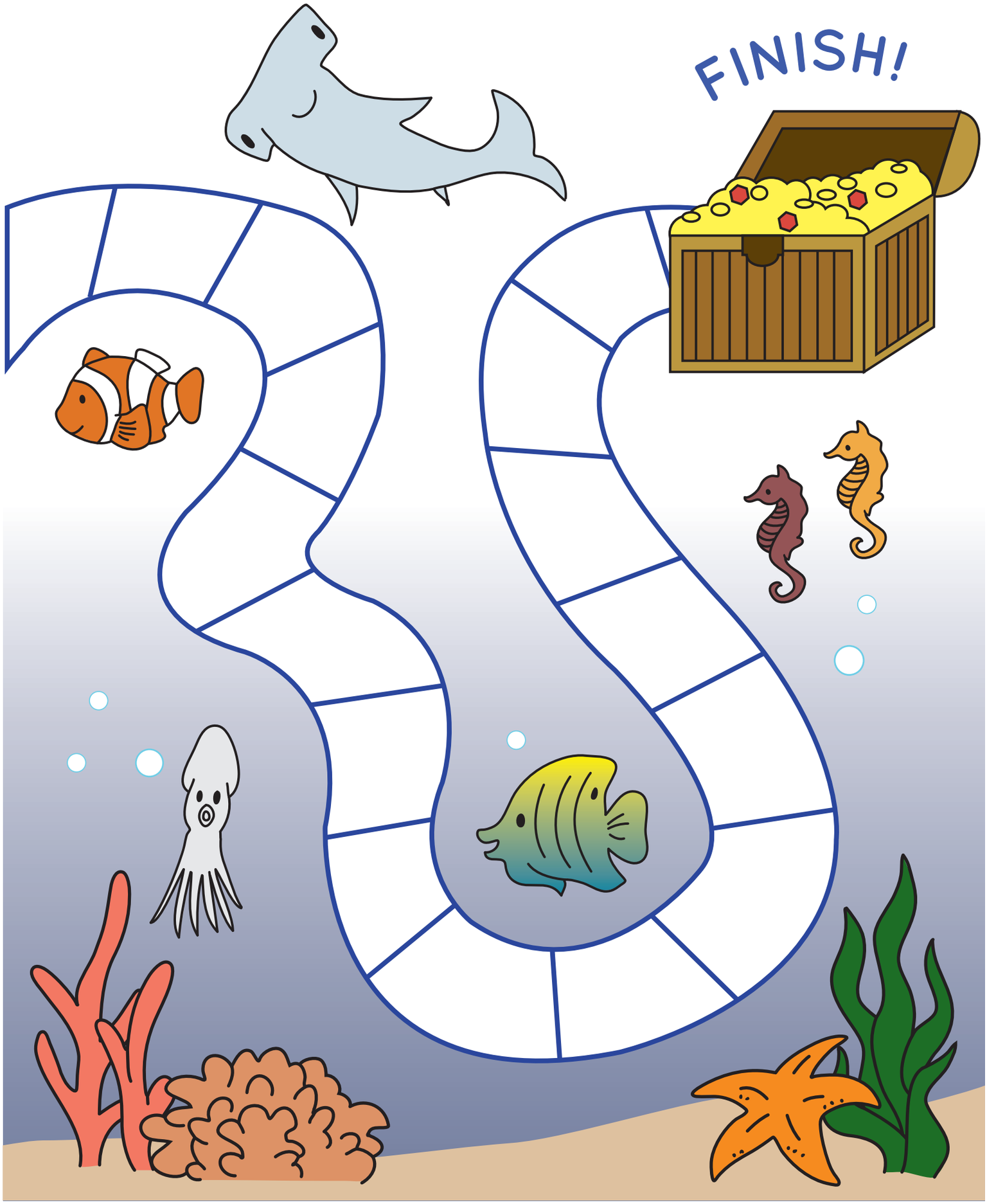

© ThuVienTiengAnh.Com

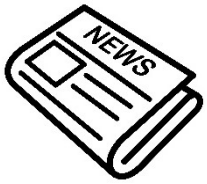

My Daily News

Some ways to start your Daily News:

Today I
I went
I learned
I saw

Or, pick your own way to start!

© ThuVienTiengAnh.Com

Missing Numbers

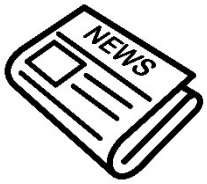

Fill in the missing numbers in the chart.

1		3	4	5	6		8	9	10
11		13	14		16	17	18		20
21	22		24	25	26		28	29	30
31	32	33	34	35	36	37	38	39	
	42		44		46	47	48	49	50
51	52	53	54	55	56	57		59	60
61		63		65		67	68	69	
71	72		74	75	76		78	79	80
	82	83	84		86	87	88	89	90
91	92		94	95		97	98		100

© ThuVienTiengAnh.Com

My Daily News

Some ways to start your Daily News:

Today I
I went
I learned
I saw

Or, pick your own way to start!

© ThuVienTiengAnh.Com

COLOR BY NUMBER

Solve the following problems. Color based on the answers matching to the color key.

LIGHT BLUE : 5 LIGHT GREEN : 6 GREEN: 7 ORANGE : 8 RED: 9 YELLOW : 10

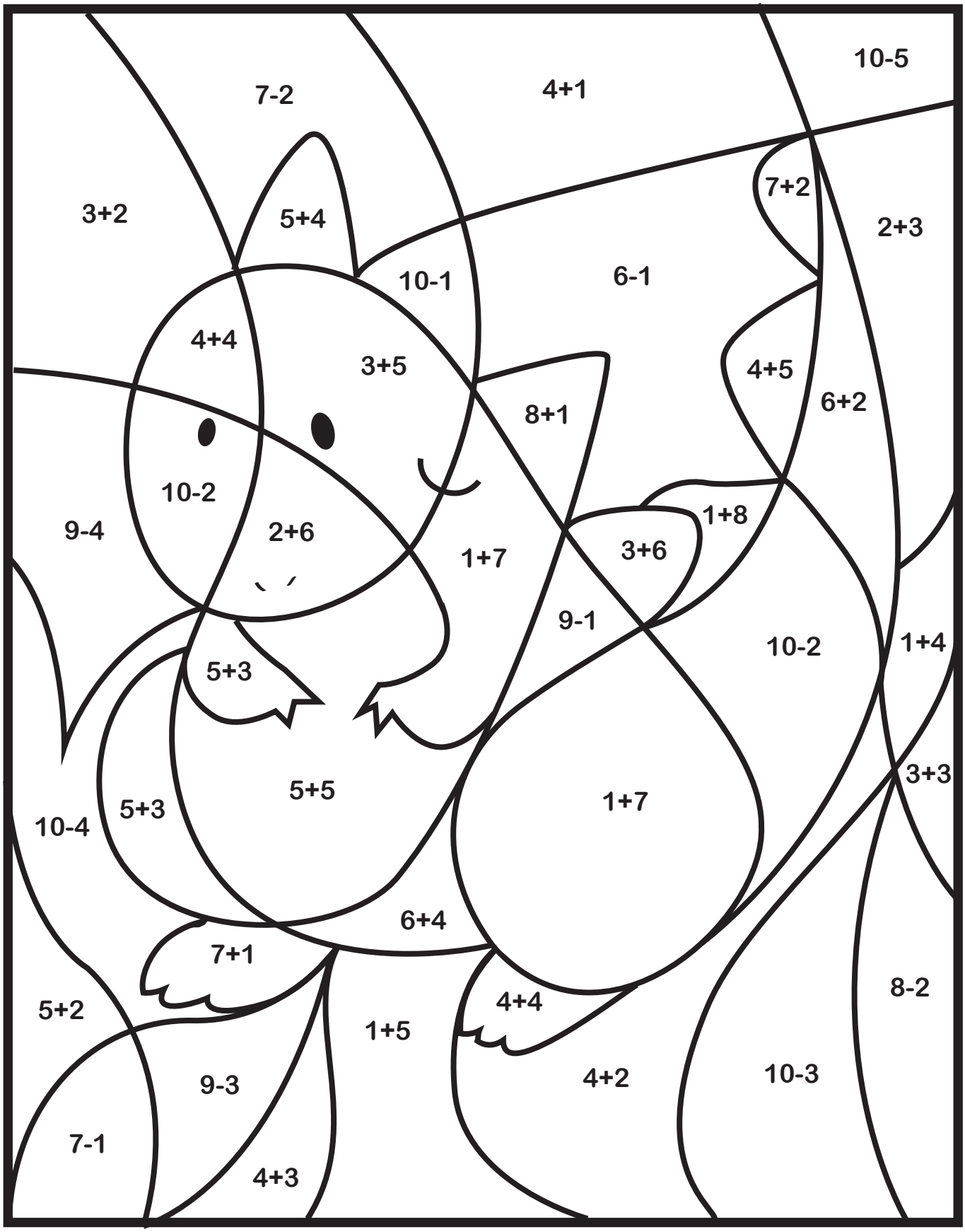

© ThuVienTiengAnh.Com

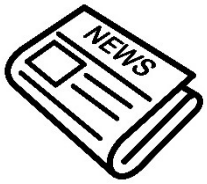

My Daily News

Some ways to start your Daily News:

Today I
I went
I learned
I saw

Or, pick your own way to start!

© ThuVienTiengAnh.Com

Farmers Market

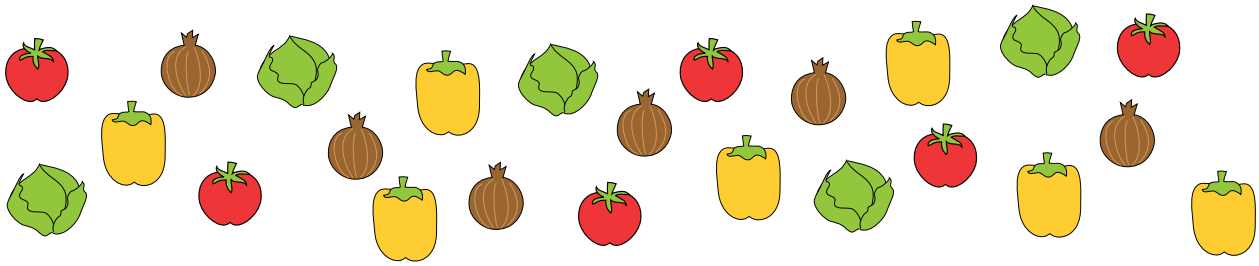

Help the farmer record how many vegetables he grew in the table below. First count how many of each type of vegetable he has and mark it in the table. Then write it in number form. Finally, answer the questions.

Type of vegetable	Tally marks	Number
Cabbage		
Tomato		
Bell pepper		
Onion		

1. What vegetable does the farmer have the fewest of?

2. What vegetables does he have the most of?

3. How many vegetables does the farmer have in total?

© ThuVienTiengAnh.Com

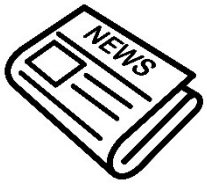

My Daily News

Some ways to start your Daily News:

Today I
I went
I learned
I saw

Or, pick your own way to start!

© ThuVienTiengAnh.Com

Picture Graphs: Favorite Ice Cream

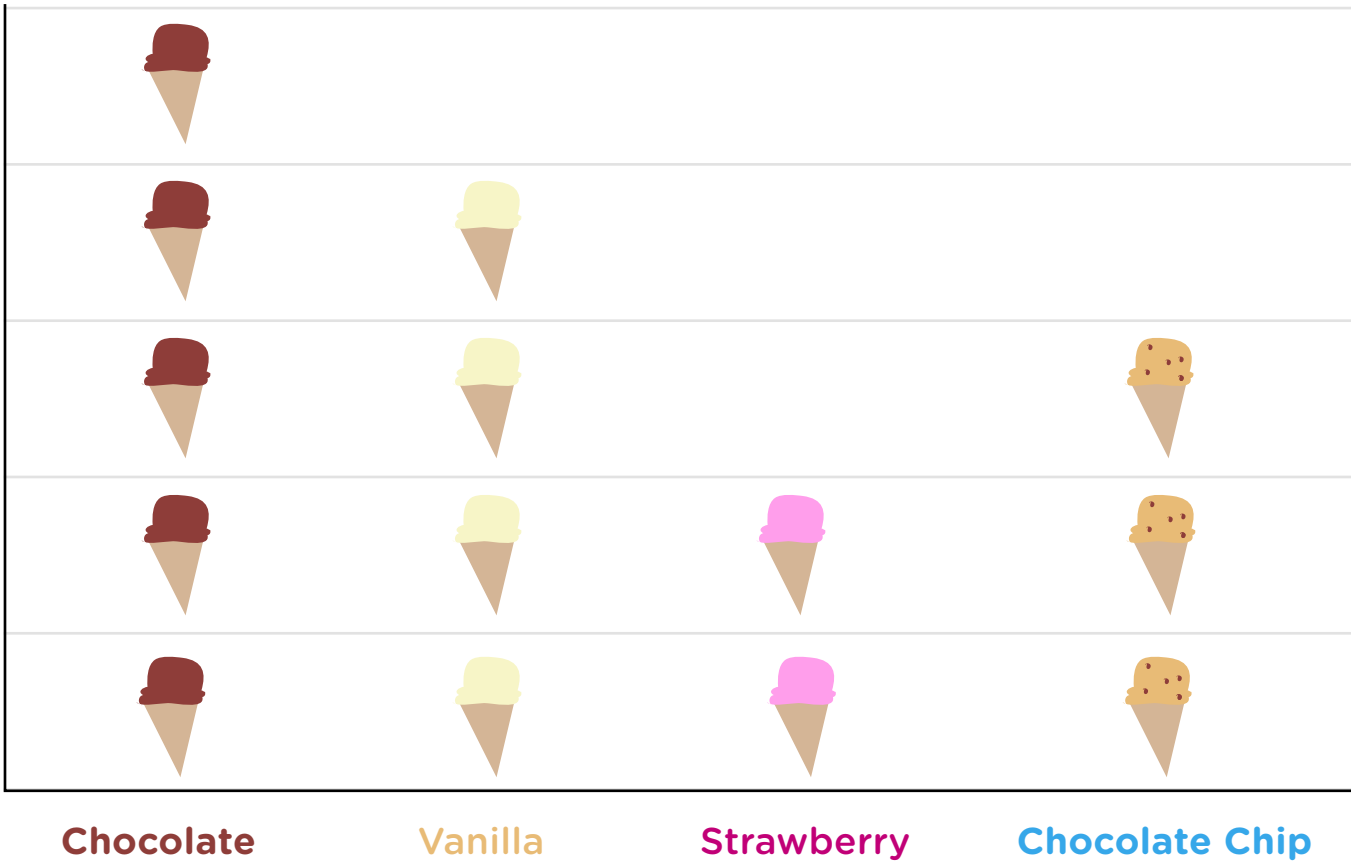

Read the picture graph to find out how many people like different kinds of ice cream!

1. How many people like chocolate ice cream? _____

2. How many people like strawberry ice cream? _____

3. How many people like vanilla ice cream? _____

4. How many people like chocolate chip ice cream? _____

5. What is the least popular ice cream? _____

5. What is the most popular ice cream? _____

© ThuVienTiengAnh.Com

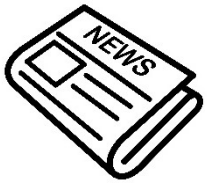

My Daily News

Some ways to start your Daily News:

Today I
I went
I learned
I saw

Or, pick your own way to start!

© ThuVienTiengAnh.Com

Reading a Map

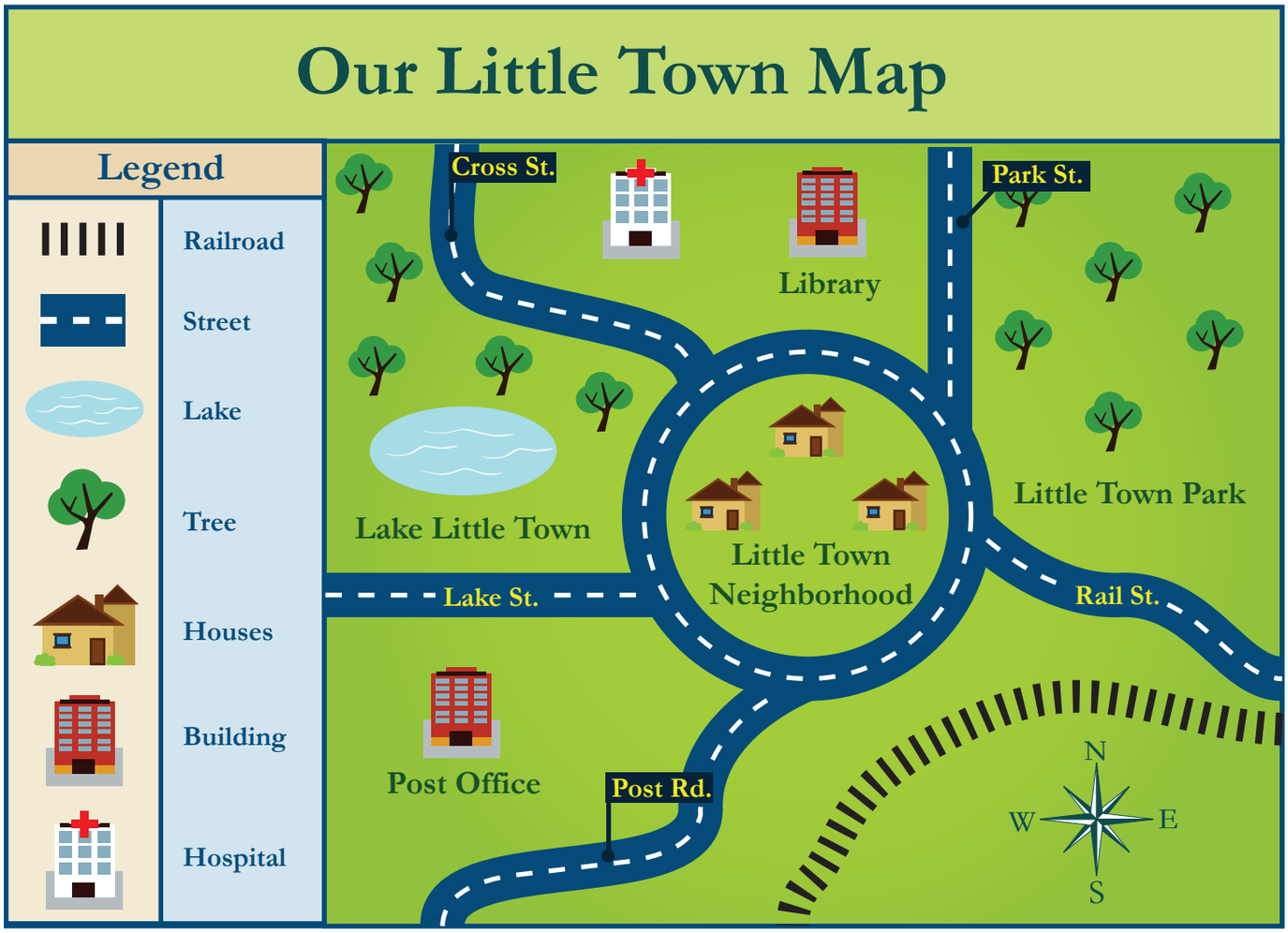

Study the map and use it to answer the questions below.

1. What is the title of this map?

_____

2. From the post office, is the lake north or south?

_____

3. If you are at the library, which direction do you go to the town neighborhood?

_____

4. What is west of Little Town Neighborhood?

_____

5. What building is east of the hospital?

_____

© ThuVienTiengAnh.Com

Creative Writing

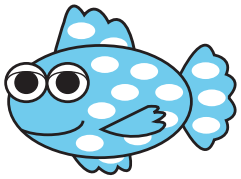

Animals

Complete the sentences below.

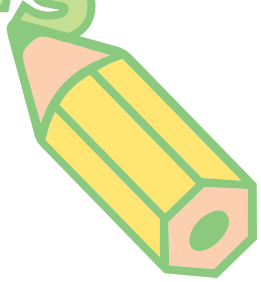

1. My favorite animal is _____ because

_____

2. My favorite animal loves to eat _____

_____

3.

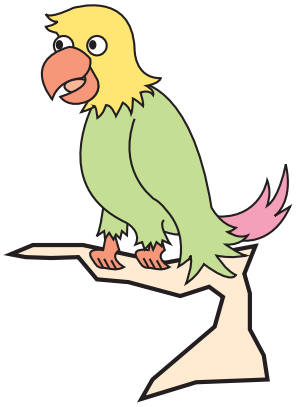

My favorite animal lives in _____

_____

4. The colors of my favorite animal are _____

_____

5. The coolest thing my favorite animal can do is _____

_____

6. I like to visit the zoo with _____

_____

7. One activity I can do with a pet is _____

_____

© ThuVienTiengAnh.Com

Feelings Word Search

HOW ARE YOU FEELING?

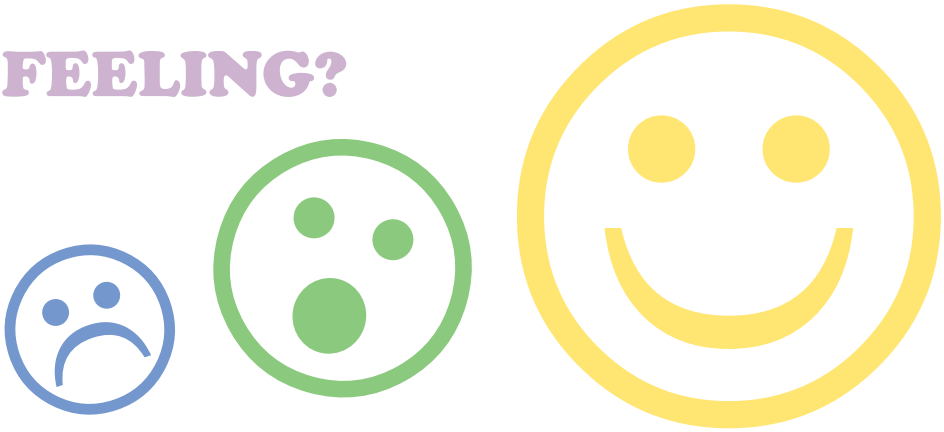

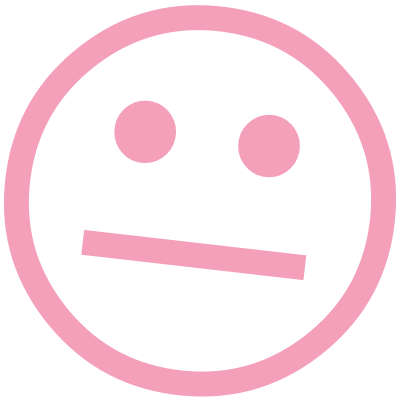

Find and circle all of the words in the list below.

B	T	Z	R	A	N	G	R	Y	G
O	K	L	T	H	R	Q	N	M	L
E	X	C	I	T	E	D	A	T	A
H	S	U	R	P	R	I	S	E	D
D	B	C	E	R	A	F	H	K	G
S	V	A	D	O	N	E	Y	O	J
A	C	L	A	U	H	A	P	P	Y
D	X	M	B	D	K	L	Z	S	W

HAPPY
SAD
SHY
TIRED
EXCITED

GLAD
PROUD
CALM
SURPRISED
ANGRY

© ThuVienTiengAnh.Com

Week 1

Independent Study Packet

ANSWER KEYS

Use these answer keys to check your work!

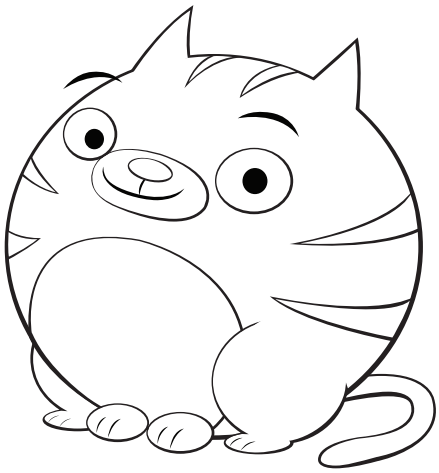

© ThuVienTiengAnh.Com

Missing Numbers

Fill in the missing numbers in the chart. Answer Key

1	2	3	4	5	6	7	8	9	10
11	12	13	14	15	16	17	18	19	20
21	22	23	24	25	26	27	28	29	30
31	32	33	34	35	36	37	38	39	40
41	42	43	44	45	46	47	48	49	50
51	52	53	54	55	56	57	58	59	60
61	62	63	64	65	66	67	68	69	70
71	72	73	74	75	76	77	78	79	80
81	82	83	84	85	86	87	88	89	90
91	92	93	94	95	96	97	98	99	100

© ThuVienTiengAnh.Com

COLOR BY NUMBER

Answer Key

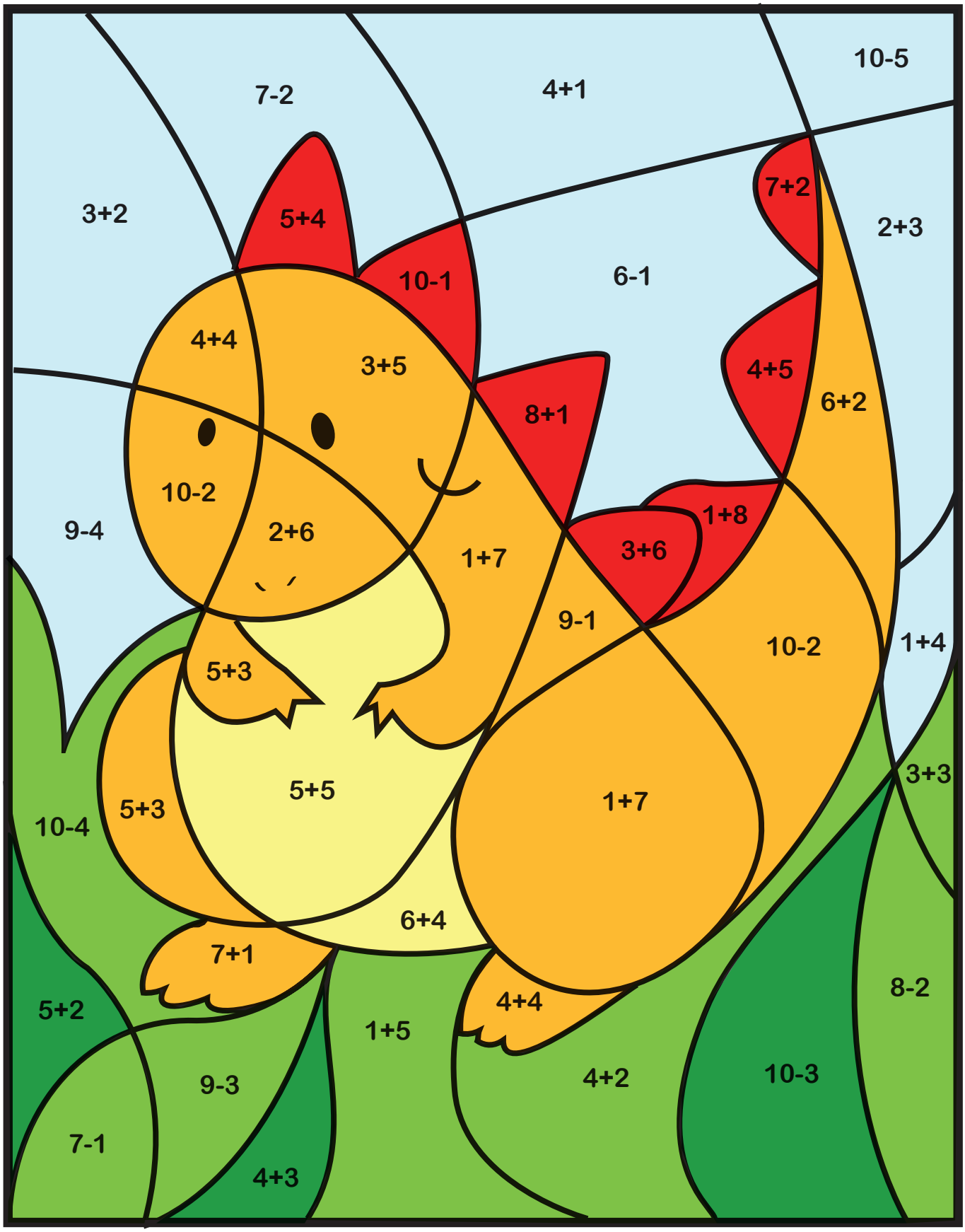

Solve the following problems. Color based on the answers matching to the color key.

LIGHT BLUE : 5 LIGHT GREEN : 6 GREEN: 7 ORANGE : 8 RED: 9 YELLOW : 10

© ThuVienTiengAnh.Com

Farmers Market Answer Key

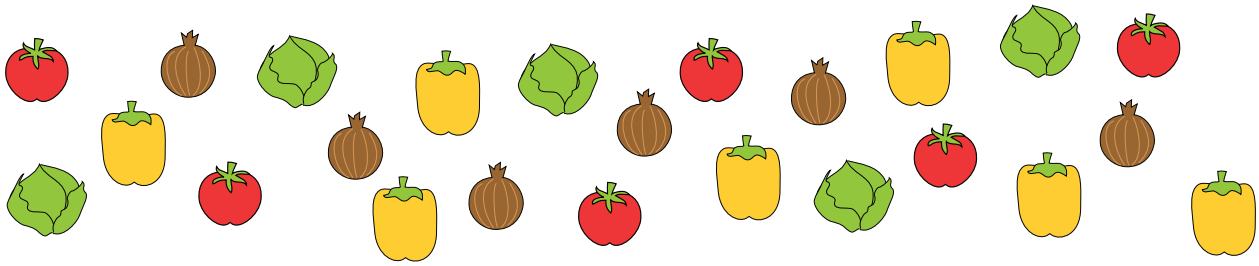

Help the farmer record how many vegetables he grew in the table below. First count how many of each type of vegetable he has and mark it in the table. Then write it in number form. Finally, answer the questions.

Type of vegetable	Tally marks	Number
Cabbage	𝍸	5
Tomato	𝍸 I	6
Bell pepper	𝍸 II	7
Onion	𝍸 I	6

1. What vegetable does the farmer have the fewest of?

Cabbage

2. What vegetables does he have the most of?

Bell pepper

3. How many vegetables does the farmer have in total?

24

© ThuVienTiengAnh.Com

Answer Key

Picture Graphs: Favorite Ice Cream

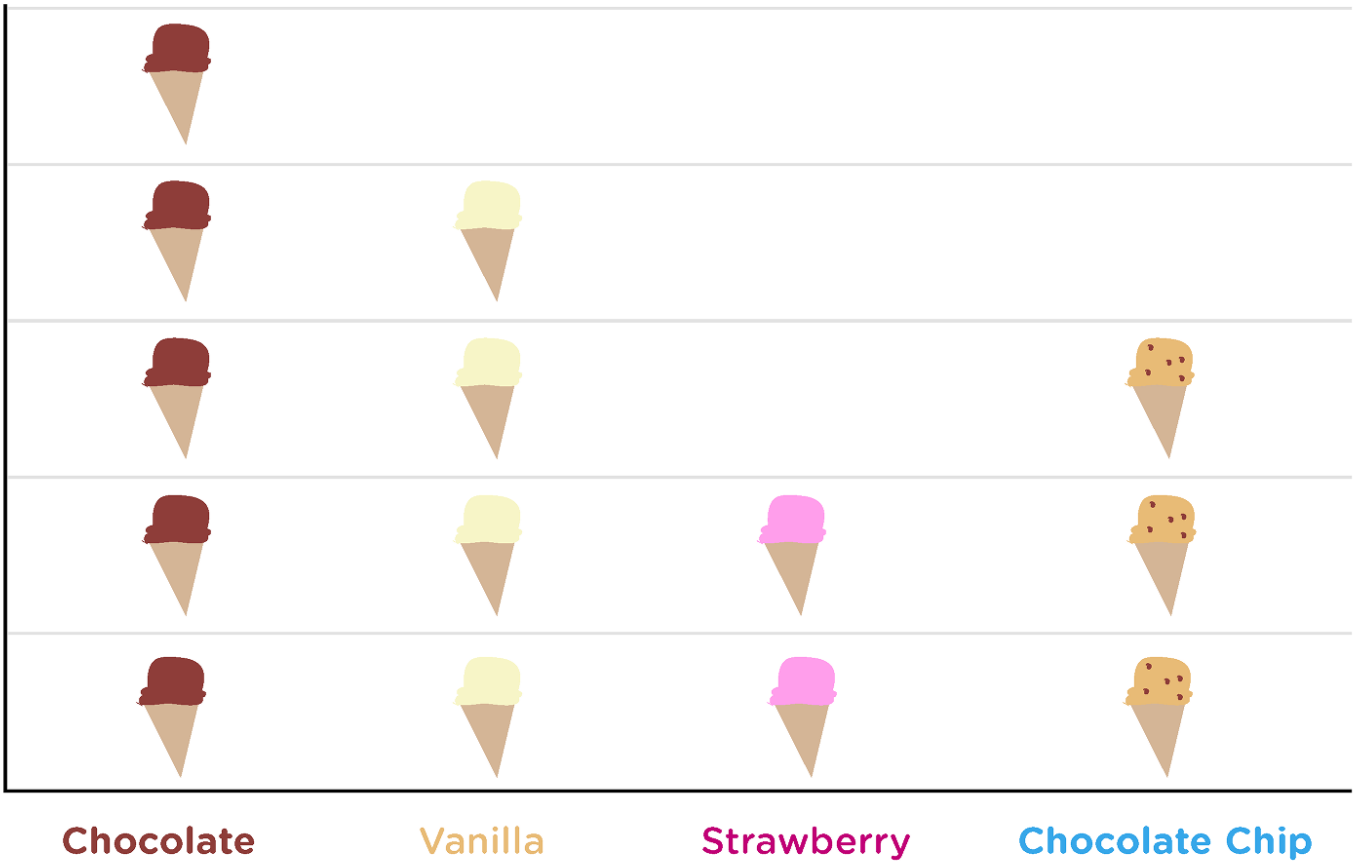

Read the picture graph to find out how many people like different kinds of ice cream!

1. How many people like chocolate ice cream? 5

2. How many people like strawberry ice cream? 2

3. How many people like vanilla ice cream? 4

4. How many people like chocolate chip ice cream? 3

5. What is the least popular ice cream? Strawberry

5. What is the most popular ice cream? Chocolate

© ThuVienTiengAnh.Com

Reading a Map

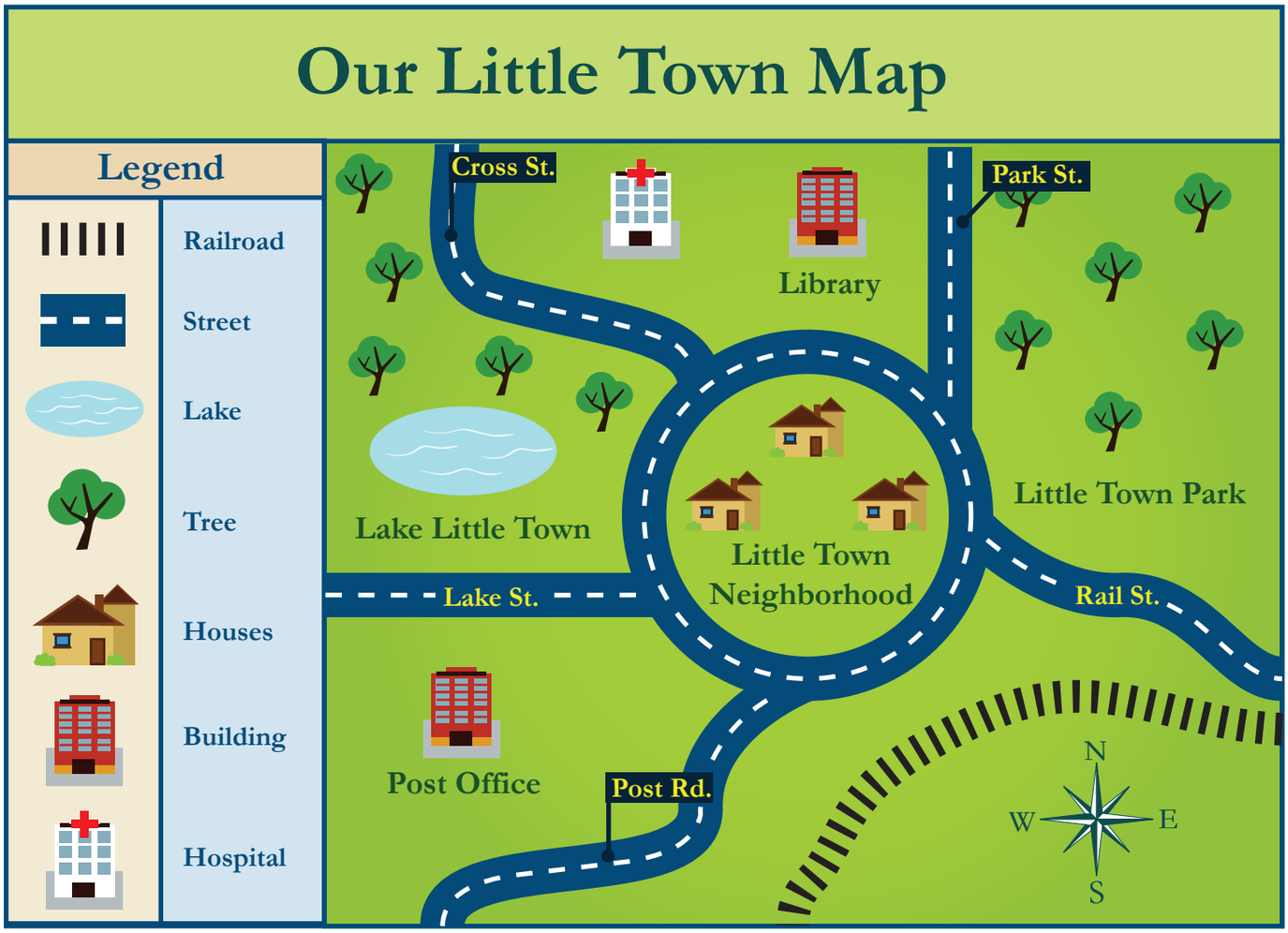

Study the map and use it to answer the questions below. **Answer Key**

1. What is the title of this map?
   Our Little Town Map

2. From the post office, is the lake north or south?
   North

3. If you are at the library, which direction do you go to the town neighborhood?
   South

4. What is west of Little Town Neighborhood?
   Lake Little Town

5. What building is east of the hospital?
   The library

© ThuVienTiengAnh.Com

Answer Key

Feelings Word Search

HOW ARE YOU FEELING?

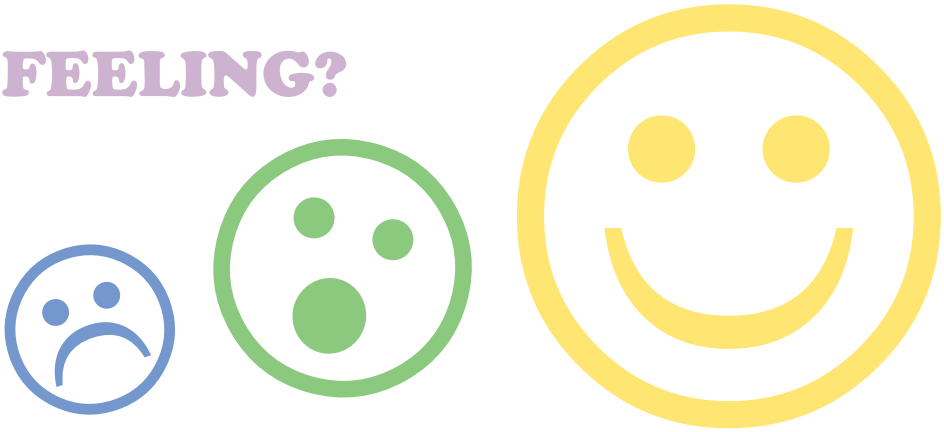

Find and circle all of the words in the list below.

B	T	Z	R	A	N	G	R	Y	G
O	K	L	T	H	R	Q	N	M	L
E	X	C	I	T	E	D	A	T	A
H	S	U	R	P	R	I	S	E	D
D	B	C	E	R	A	F	H	K	G
S	V	A	D	O	N	E	Y	O	J
A	C	L	A	U	H	A	P	P	Y
D	X	M	B	D	K	L	Z	S	W

HAPPY
SAD
SHY
TIRED
EXCITED

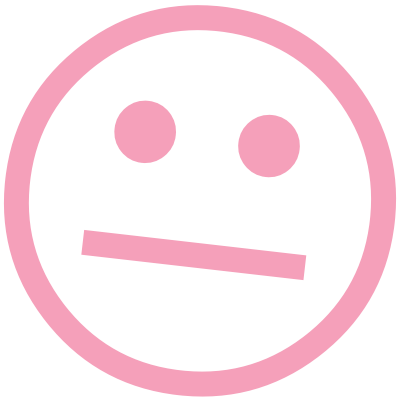

GLAD
PROUD
CALM
SURPRISED
ANGRY

© ThuVienTiengAnh.Com